ORDERING FRACTIONS

Name _____

Score _____

CO:39

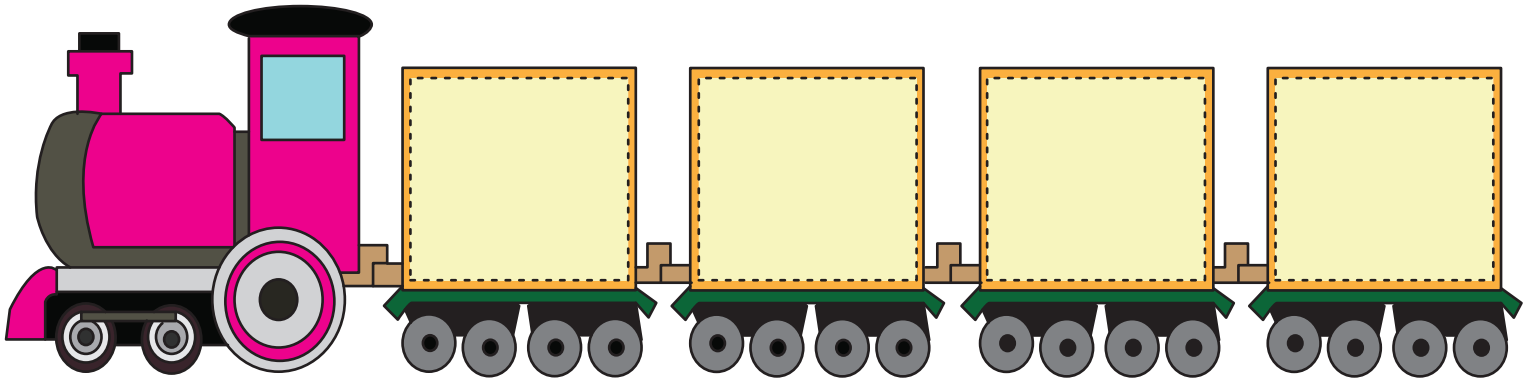

Cut the fractions given below each train and paste it on each compartment in increasing order.

$\frac{5}{6}$ $\frac{2}{3}$ $\frac{3}{4}$ $\frac{1}{2}$

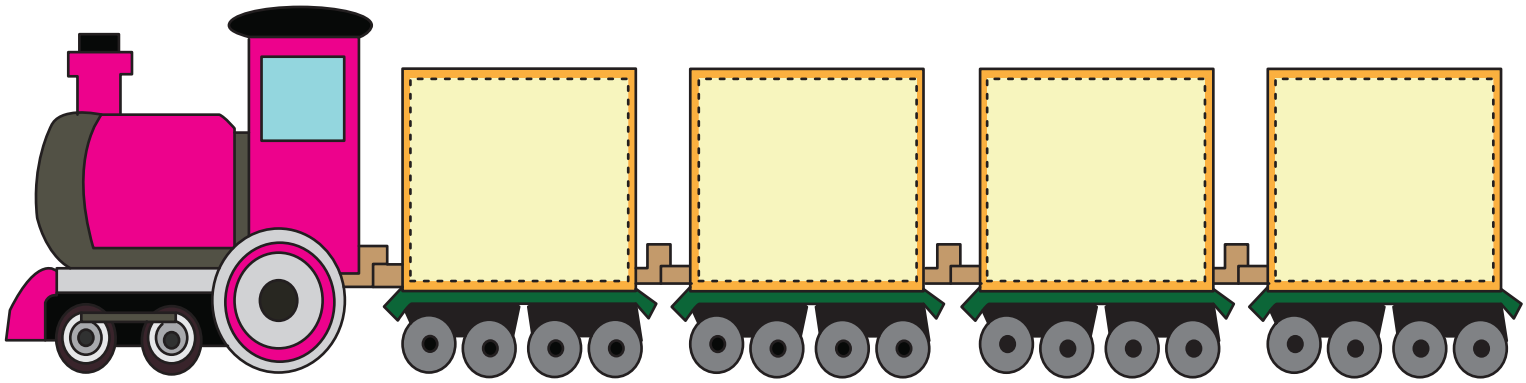

Cut the fractions given below each train and paste it on each compartment in decreasing order.

$\frac{11}{13}$ $\frac{5}{13}$ $\frac{9}{13}$ $\frac{12}{13}$

ORDERING FRACTIONS

Name _____

Score _____

Answer key

CO:39

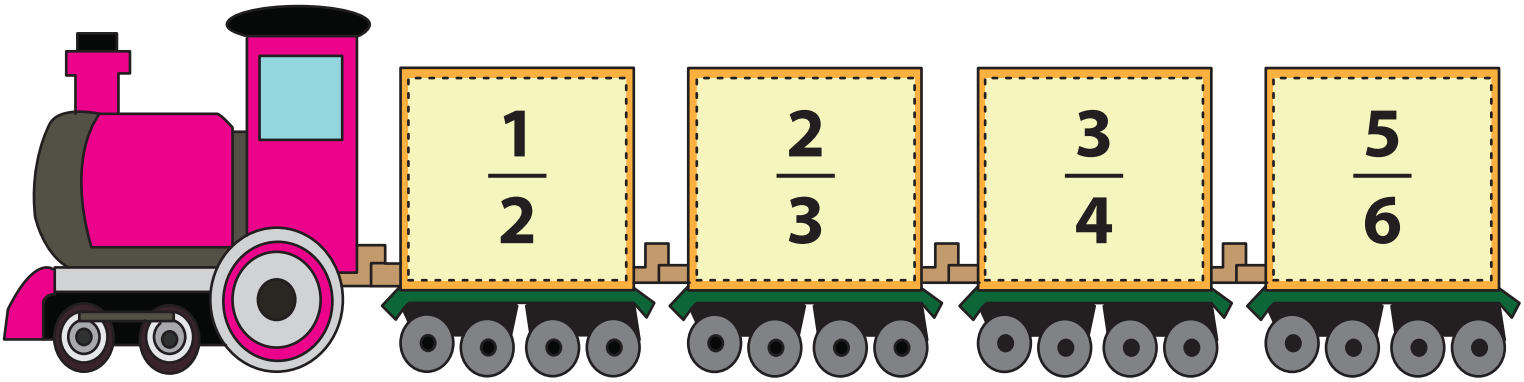

Cut the fractions given below each train and paste it on each compartment in increasing order.

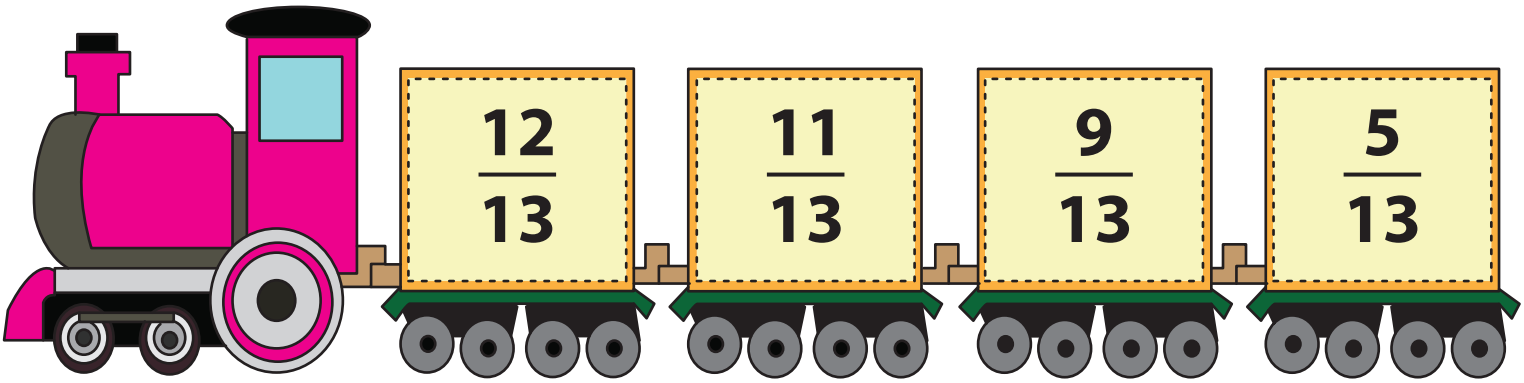

Cut the fractions given below each train and paste it on each compartment in decreasing order.