ORDERING FRACTIONS

Name _____

Score _____

CO:32

Look at the shaded part in each pie. Write the fraction (shaded part), order them and number from 1- 4 in increasing order.

1)

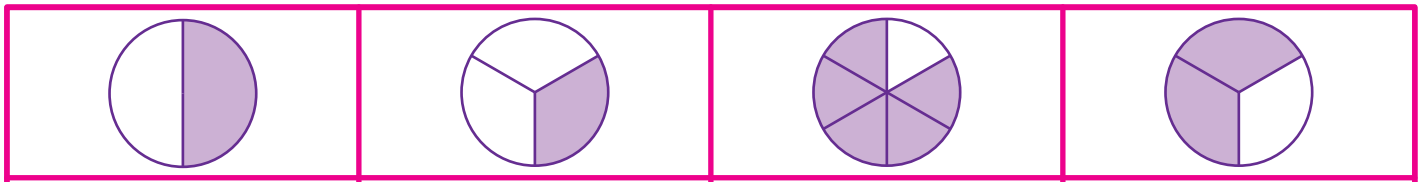

2	1	4	3

2)

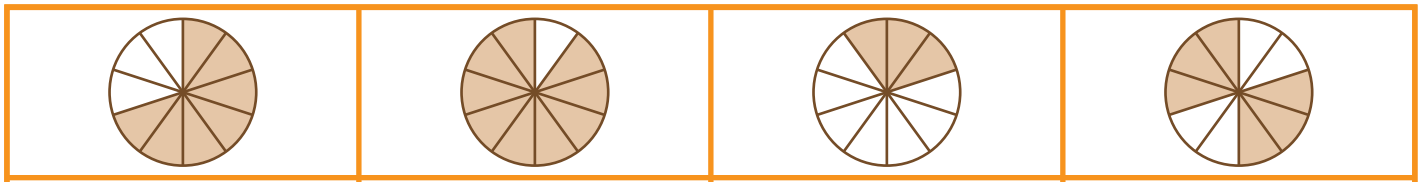

3)

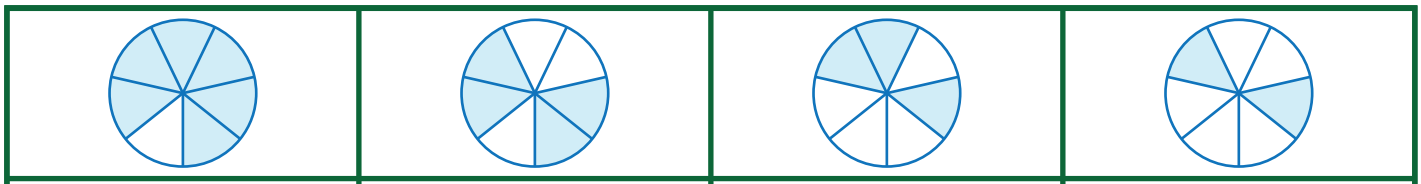

Look at the shaded part in each pie. Write the fraction (shaded part), order them and number from 1- 4 in decreasing order.

1)

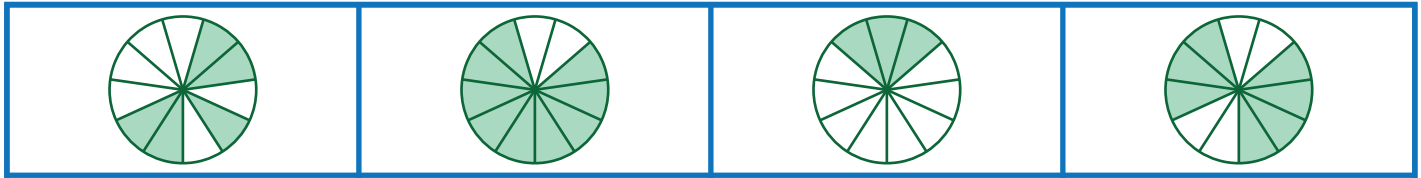

2)

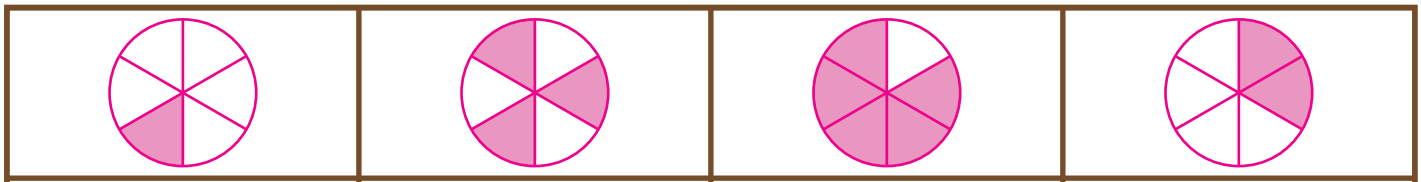

3)

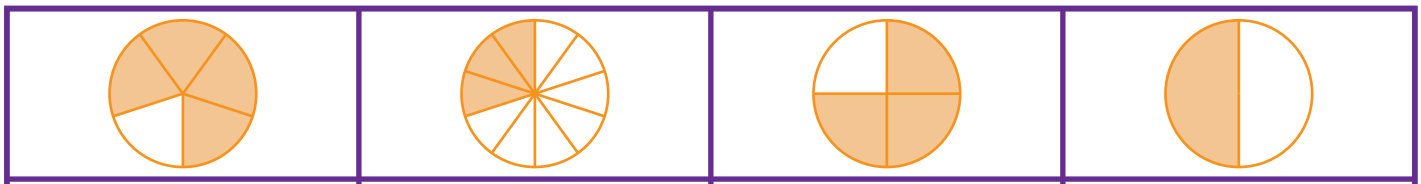

ORDERING FRACTIONS

Name _____

Score _____

Answer key

CO:32

Look at the shaded part in each pie. Write the fraction (shaded part), order them and number from 1- 4 in increasing order.

1)

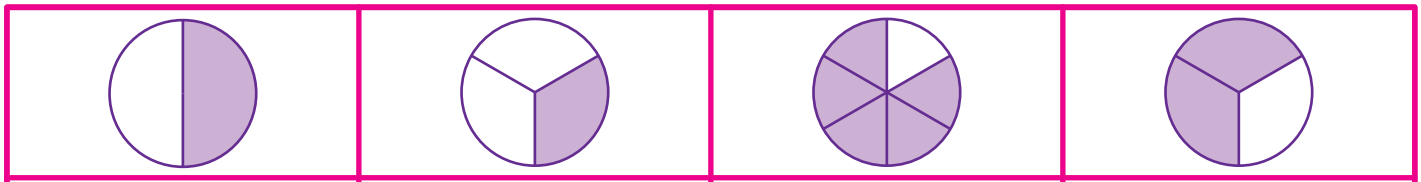

2	1	4	3

2)

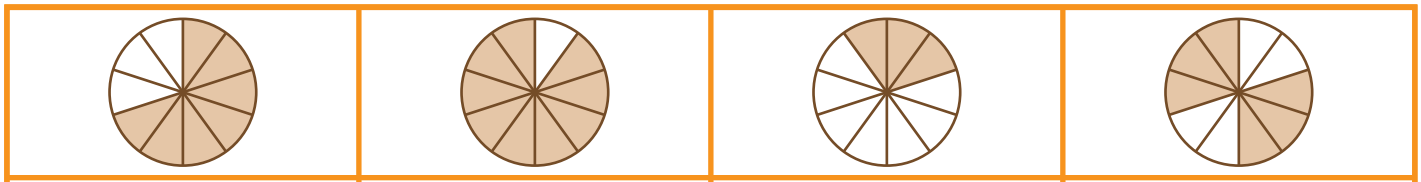

3	4	1	2

3)

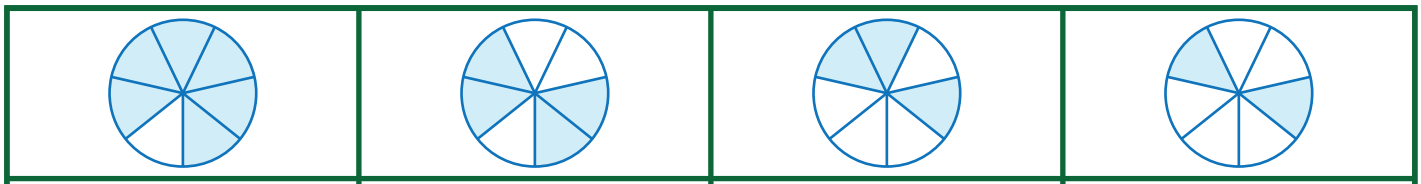

4	3	2	1

Look at the shaded part in each pie. Write the fraction (shaded part), order them and number from 1- 4 in decreasing order..

1)

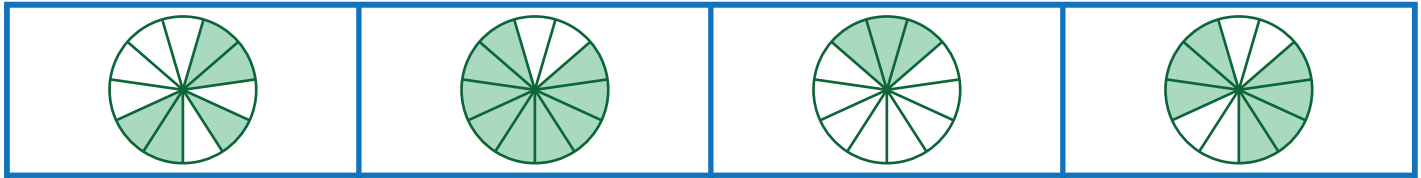

3	1	4	2

2)

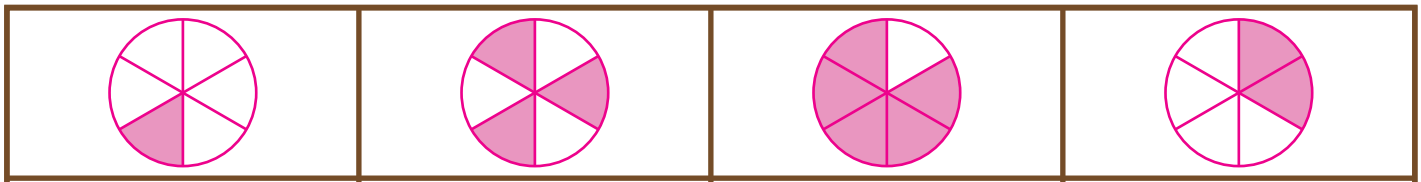

4	2	1	3

3)

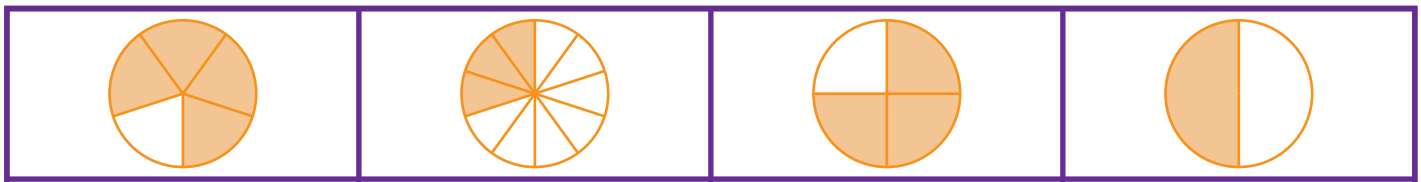

1	4	2	3