TYPES OF ANGLES

Name _____

Score _____

AT:25

Count the of types of angles in each shape.

Shapes	Number of acute angles	Number of right angles	Number of obtuse angles
1) 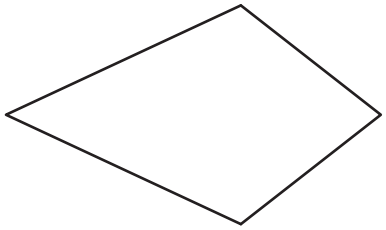			
2) 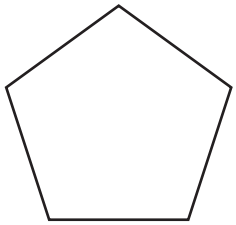			
3) 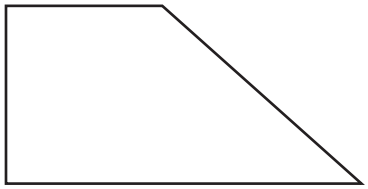			

Identify the type of angle in each shape.

1)

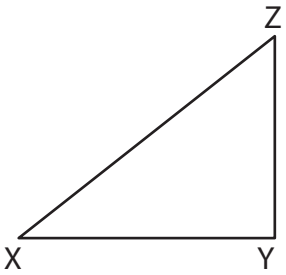

∠XYZ = _____

2)

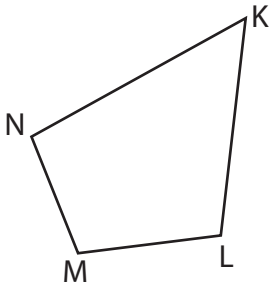

∠NKL = _____

3)

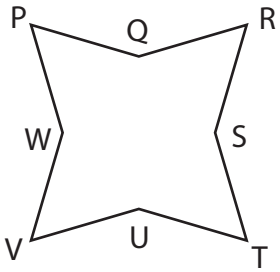

∠PQR = _____

4)

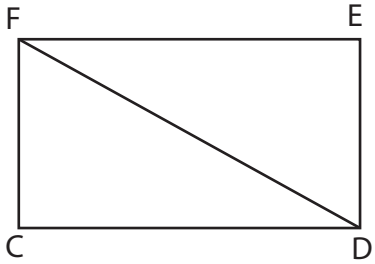

∠CDF = _____

TYPES OF ANGLES

Name _____

Score _____

Answer key

AT:25

Count the of types of angles in each shape.

Shapes	Number of acute angles	Number of right angles	Number of obtuse angles
1) 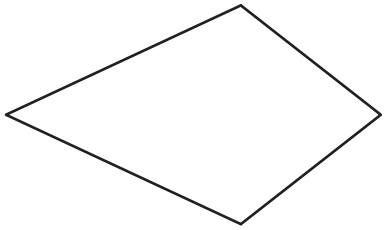	**2**	**Nil**	**2**
2) 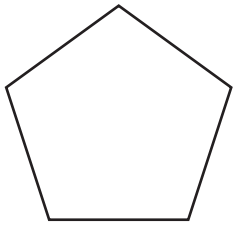	**Nil**	**Nil**	**5**
3) 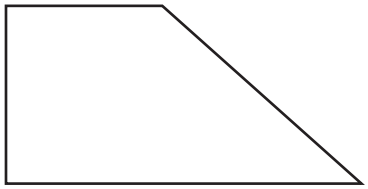	**1**	**2**	**1**

Identify the type of angle in each shape.

1) 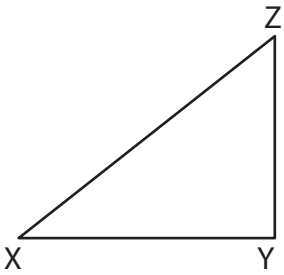

∠XYZ = **Right angle**

2) 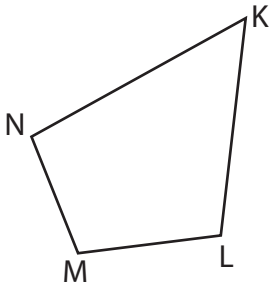

∠NKL = **Acute angle**

3) 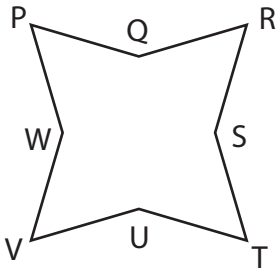

∠PQR = **Obtuse angle**

4) 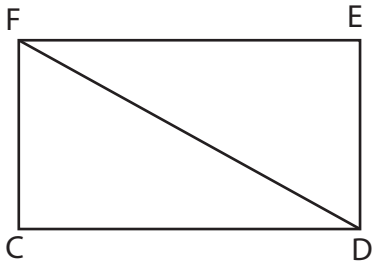

∠CDF = **Acute angle**