TYPES OF ANGLES

Name: _____

Score: _____

AT:20

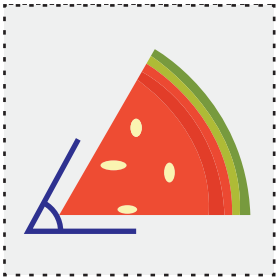

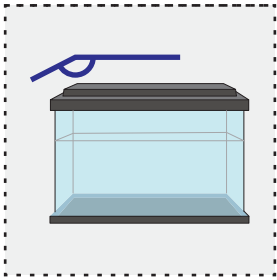

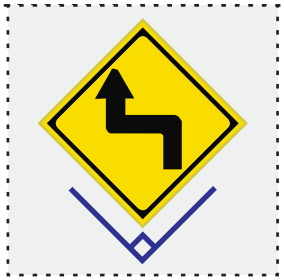

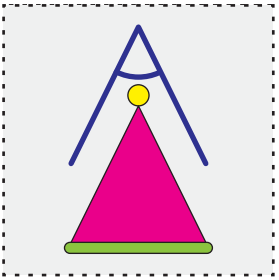

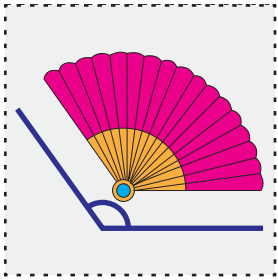

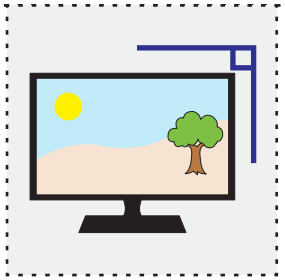

Cut the images given below and glue them in the appropriate place boards based on the types of angles.

ACUTE ANGLE

RIGHT ANGLE

OBTUSE ANGLE

TYPES OF ANGLES

Answer key

Name: _____

Score: _____

AT:20

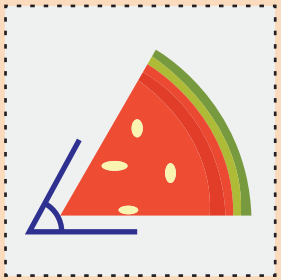

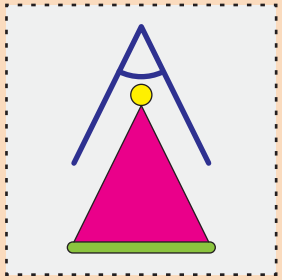

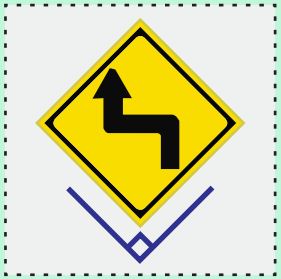

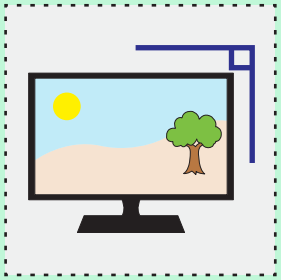

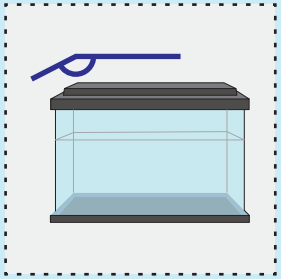

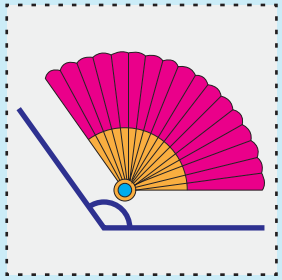

Cut the images given below and glue them in the appropriate place boards based on the types of angles.

ACUTE ANGLE

RIGHT ANGLE

OBTUSE ANGLE