Abacus Addition

Name _____

Score _____

AS:V:09

Count the beads on the abacus and find the sum.

1)

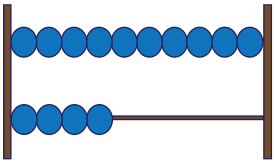

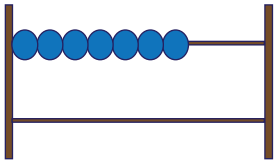

☐ + ☐ = ☐

2)

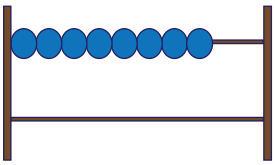

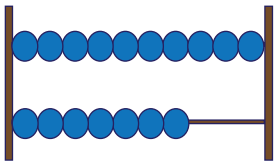

☐ + ☐ = ☐

3)

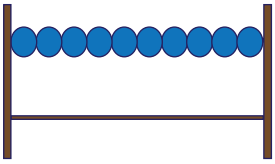

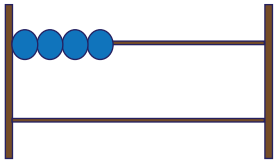

☐ + ☐ = ☐

4)

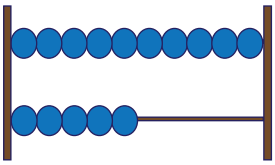

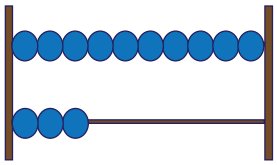

☐ + ☐ = ☐

5)

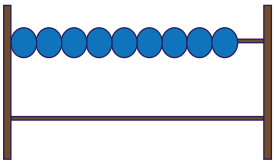

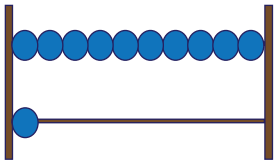

☐ + ☐ = ☐

Abacus Addition

Name _____

Score _____

Answer key

AS:V:09

Count the beads on the abacus and find the sum.

1)

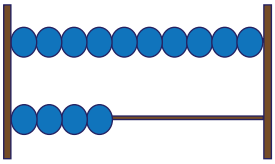

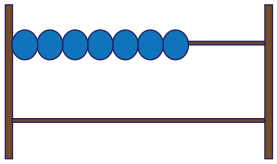

14 + **7** = **21**

2)

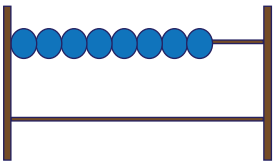

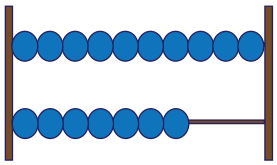

8 + **17** = **25**

3)

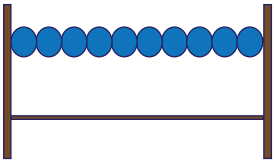

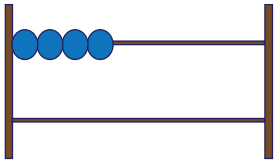

10 + **4** = **14**

4)

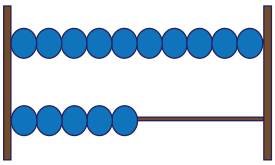

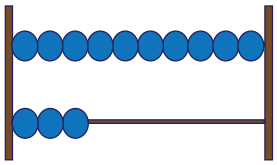

15 + **13** = **28**

5)

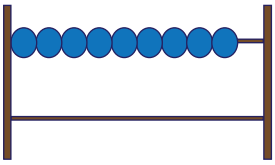

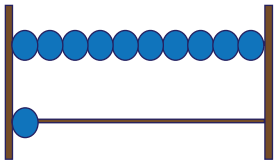

9 + **11** = **20**