Dice Addition

Name _____

Score _____

AS:III:09

Count the dots on each die, write them down and sum up.

1) 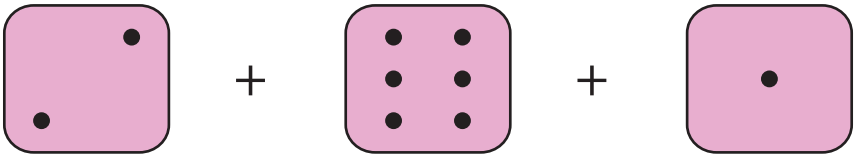

2 + 6 + 1 = 9

2) 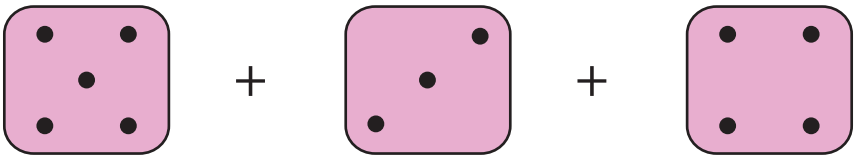

_____ + _____ + _____ = _____

3) 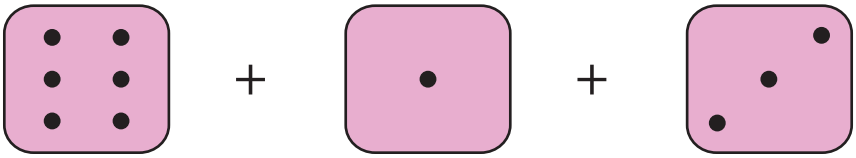

_____ + _____ + _____ = _____

4) 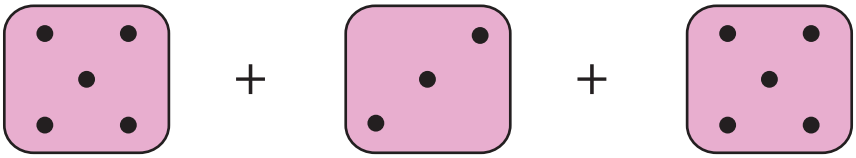

_____ + _____ + _____ = _____

5) 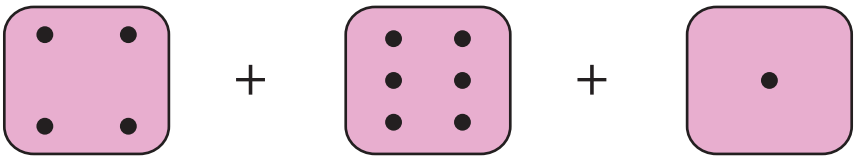

_____ + _____ + _____ = _____

Dice Addition

Name _____

Score _____

Answer key

AS:III:09

Count the dots on each die, write them down and sum up.

1) 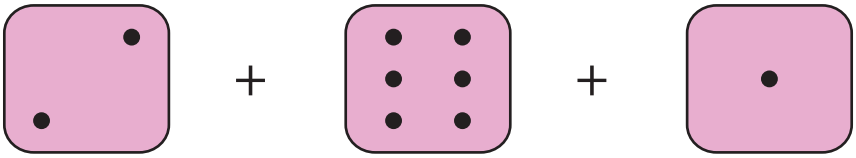

2 + 6 + 1 = 9

2) 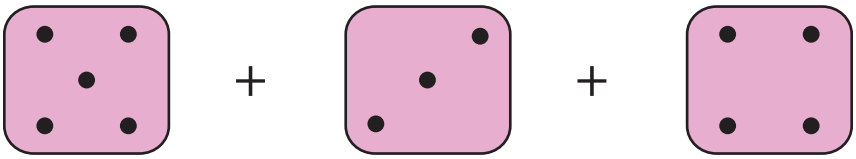

5 + 3 + 4 = 12

3) 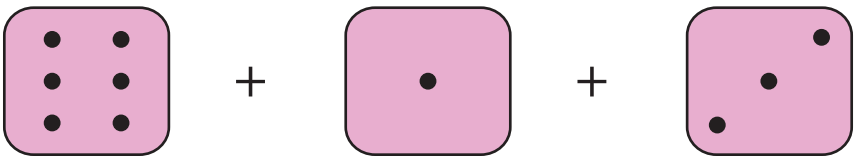

6 + 1 + 3 = 10

4) 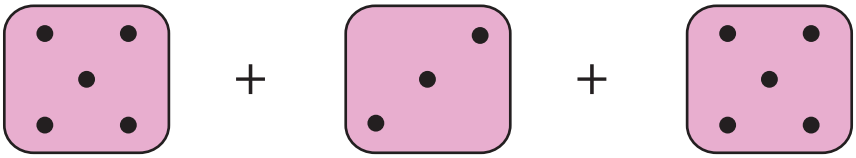

5 + 3 + 5 = 13

5) 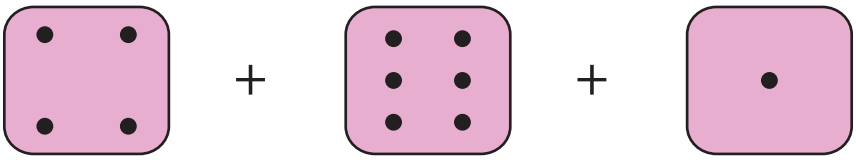

4 + 6 + 1 = 11