Picture Addition

Name _____

Score _____

AS:III:06

Count the pictures, write them down and sum up.

1)

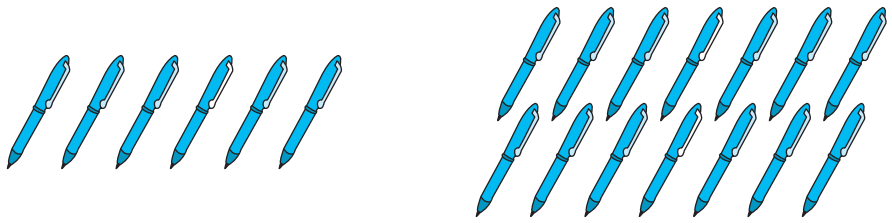

☐ + ☐ = ☐

2)

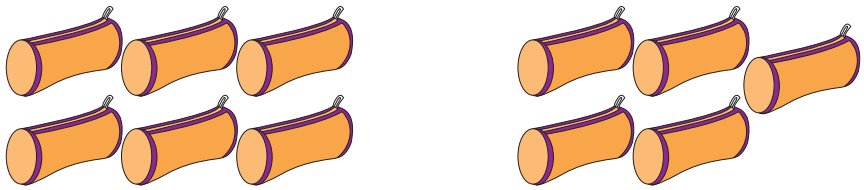

☐ + ☐ = ☐

3)

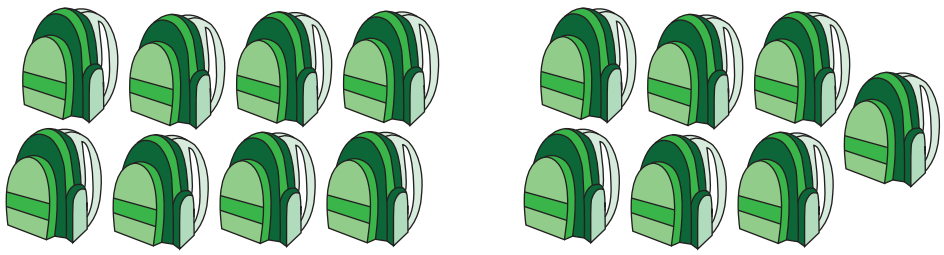

☐ + ☐ = ☐

4)

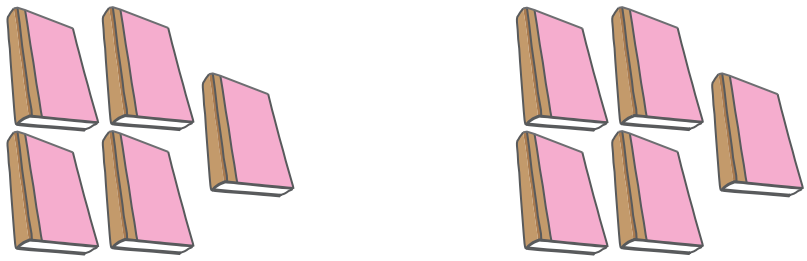

☐ + ☐ = ☐

Picture Addition

Name _____

Score _____

Answer key

AS:III:06

Count the pictures, write them down and sum up.

1)

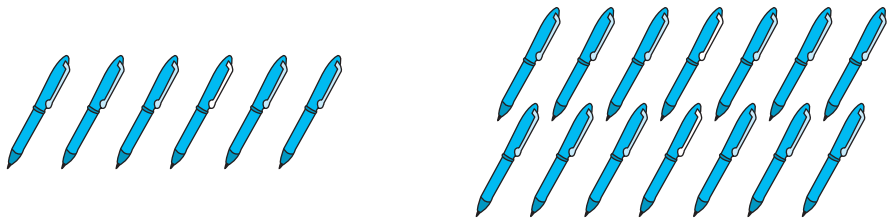

6 + 14 = 20

2)

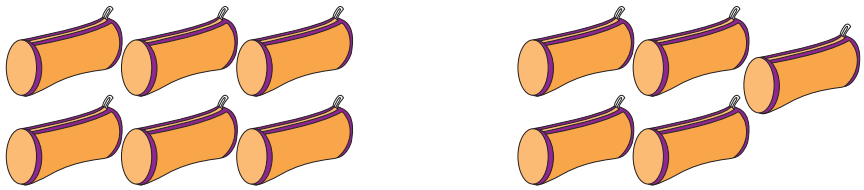

6 + 5 = 11

3)

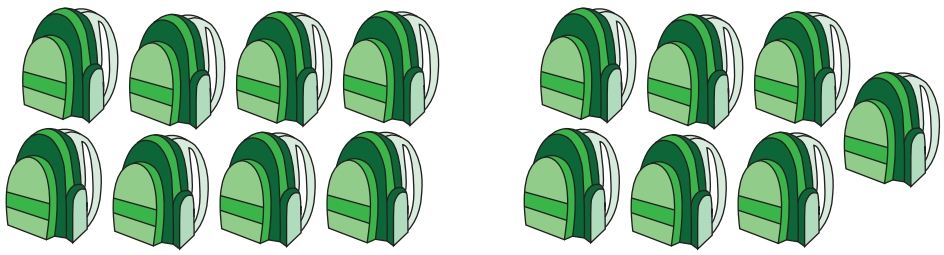

8 + 7 = 15

4)

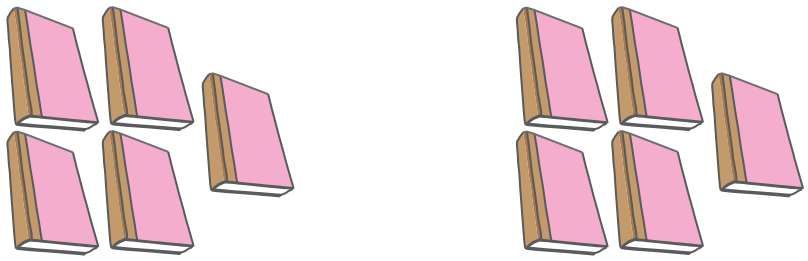

5 + 5 = 10