Area of Squares

Name _____

Score _____

AS:14

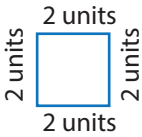

Find the side length and area of each square.

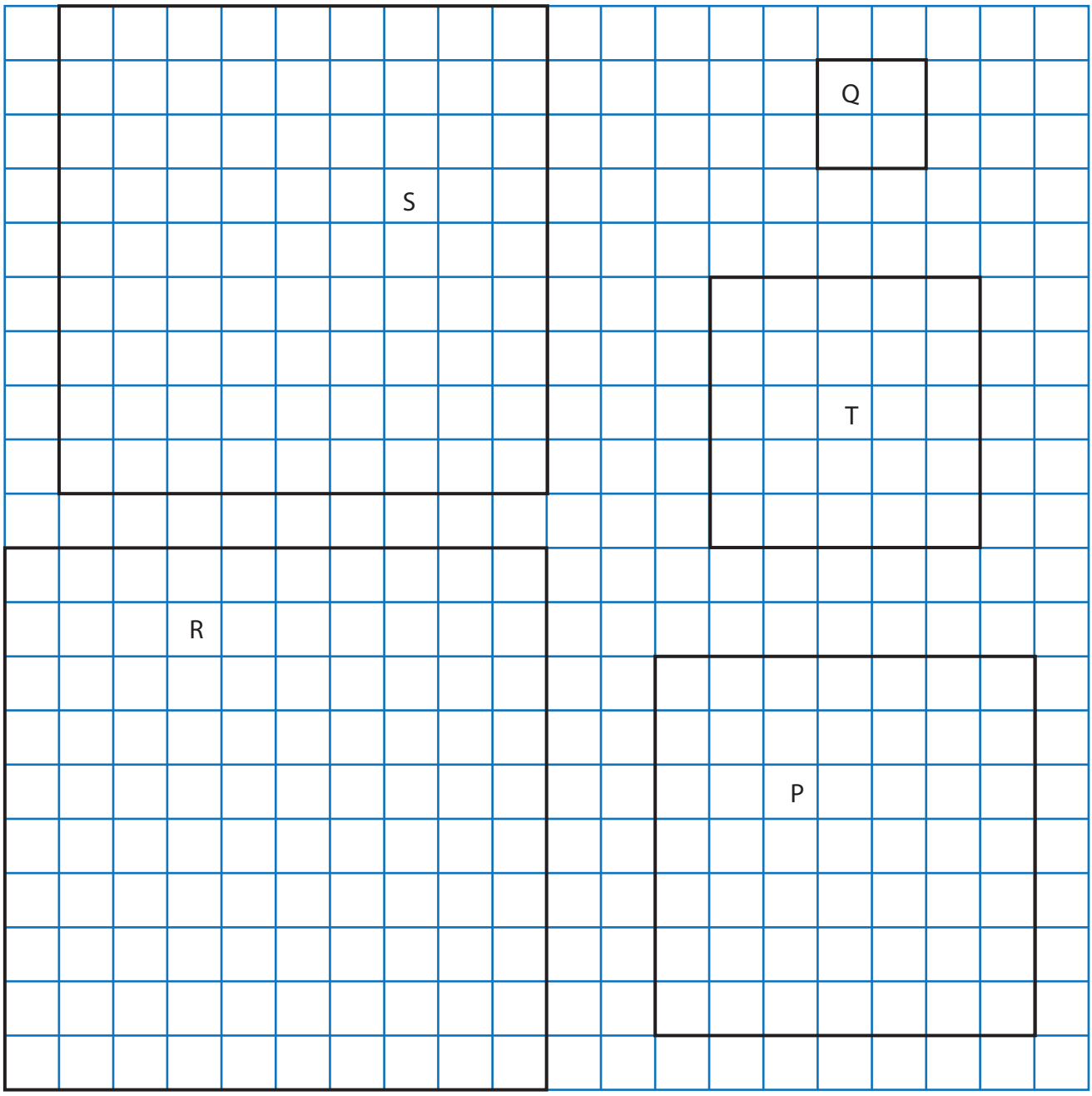

	Square P	Square Q	Square R	Square S	Square T
Side Length					
Area					

Area of Squares

Answer key

Name _____

Score _____

AS:14

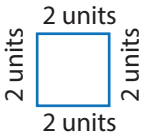

Find the side length and area of each square.

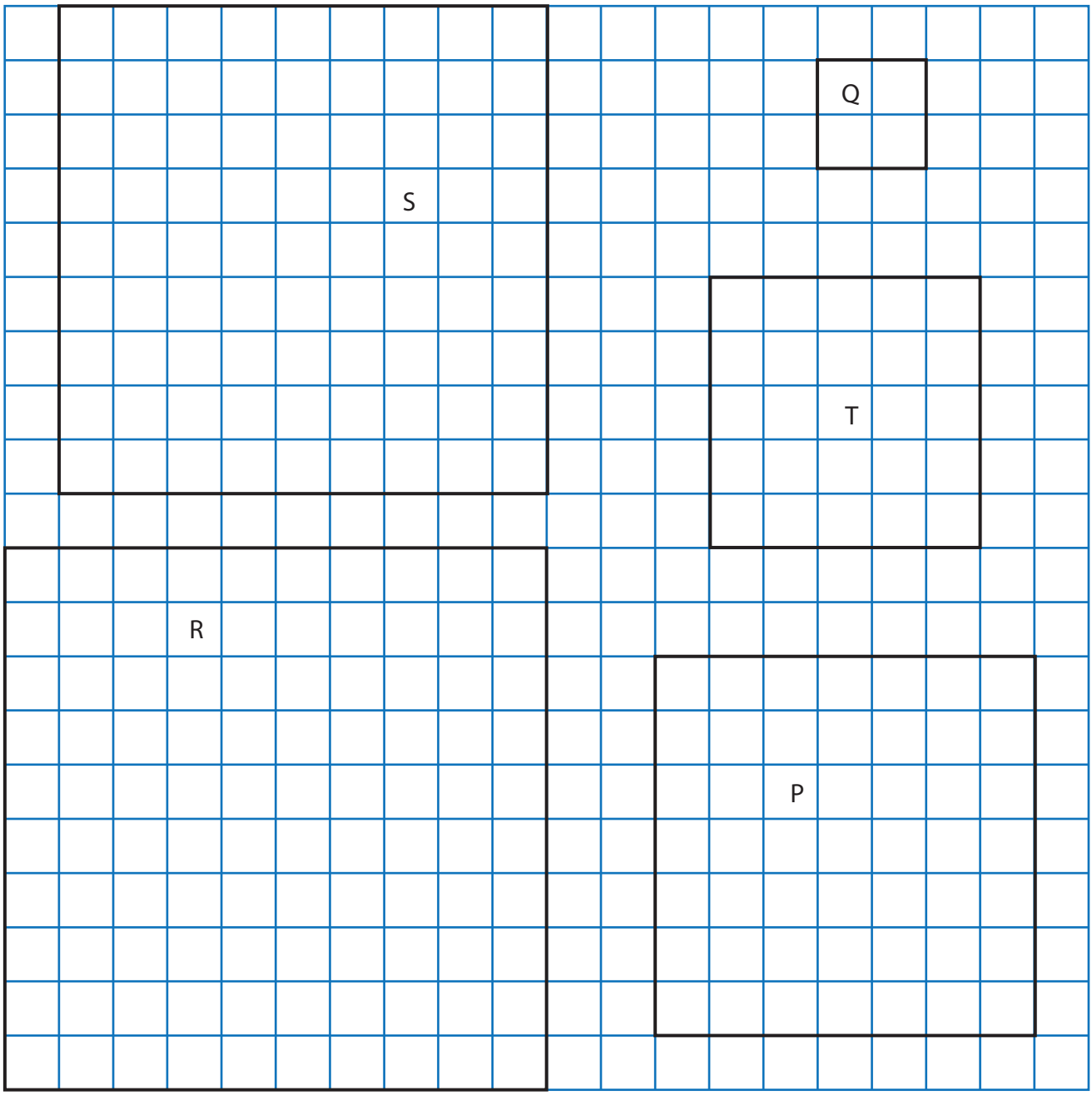

	Square P	Square Q	Square R	Square S	Square T
Side Length	**14 units**	**4 units**	**20 units**	**18 units**	**10 units**
Area	**196 sq.units**	**16 sq.units**	**400 sq.units**	**324 sq.units**	**100 sq.units**