Area of Squares

Name _____

Score _____

AS:13

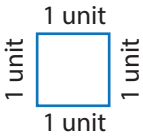

Find the side length and area of each square.

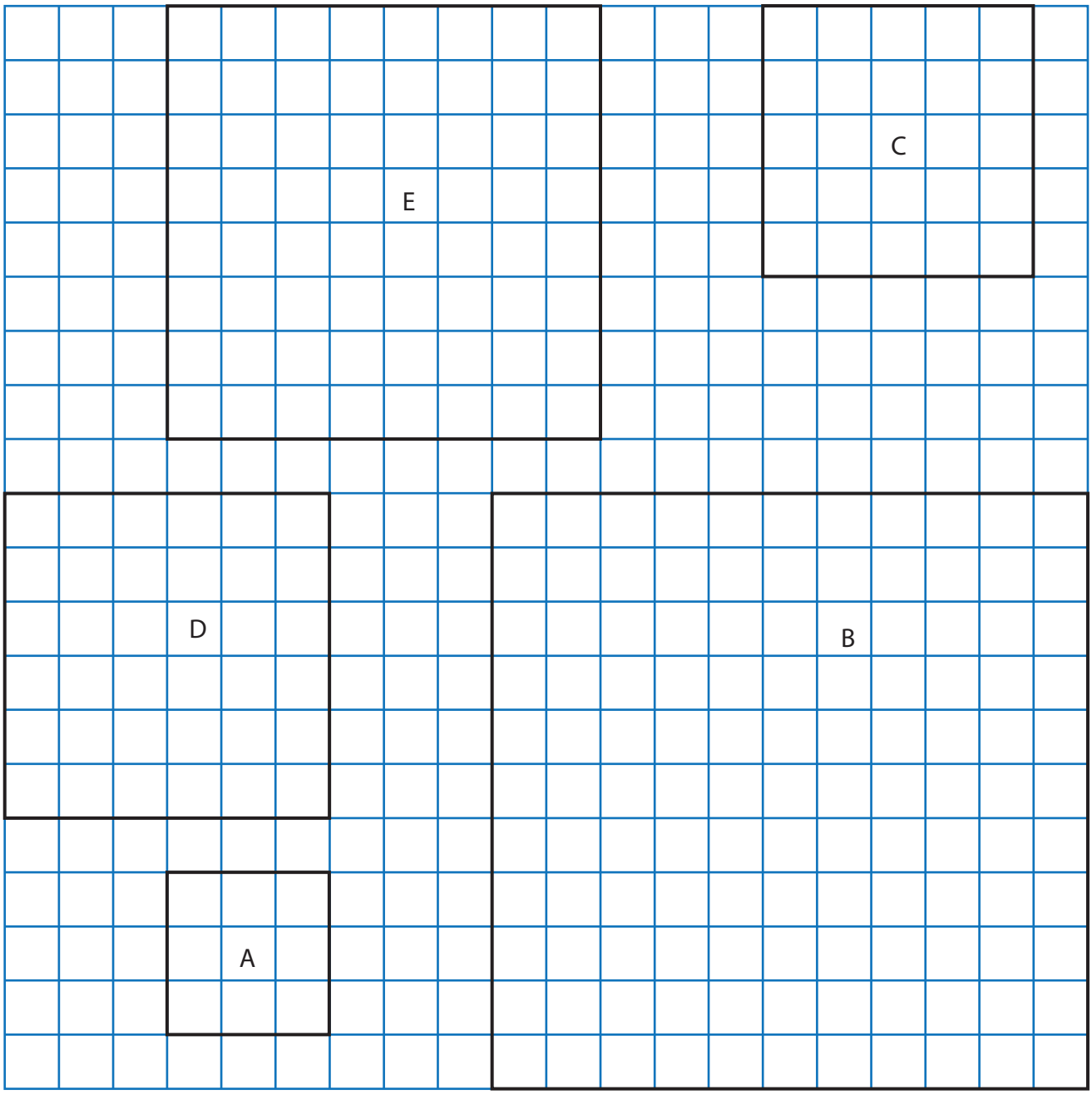

	Square A	Square B	Square C	Square D	Square E
Side Length					
Area					

Area of Squares

Answer key

Name _____

Score _____

AS:13

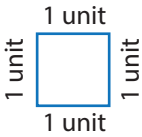

Find the side length and area of each square.

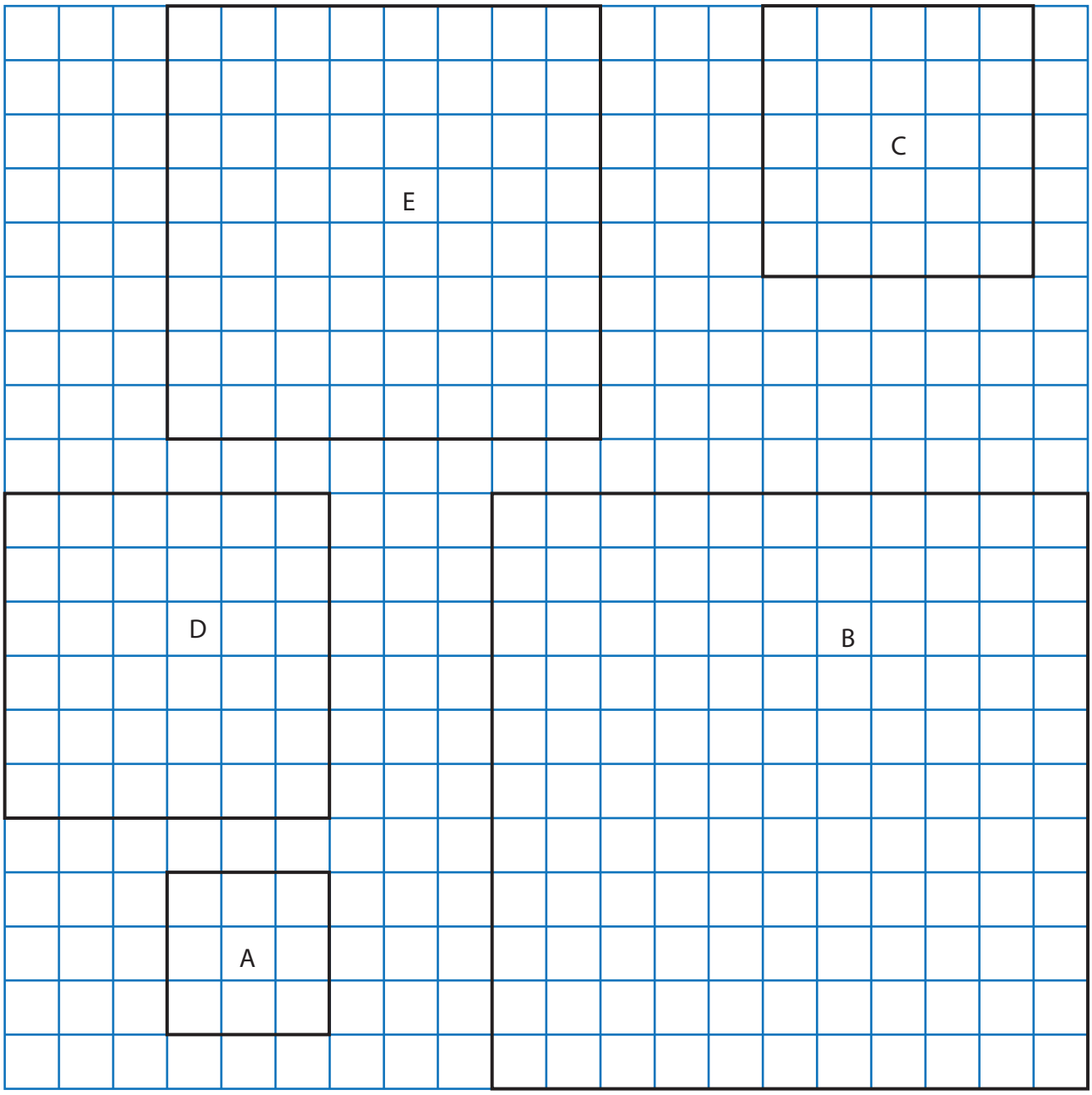

	Square A	Square B	Square C	Square D	Square E
Side Length	**3 units**	**11 units**	**5 units**	**6 units**	**8 units**
Area	**9 sq.units**	**121 sq.units**	**25 sq.units**	**36 sq.units**	**64 sq.units**