Area of Quadrilateral

Name _____

Score _____

AQ:01

Find the area of each quadrilateral.

1)

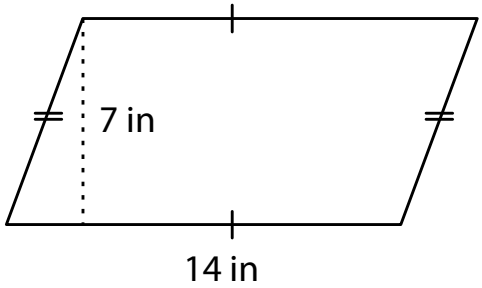

Area = _____

2)

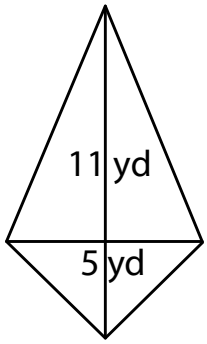

Area = _____

3)

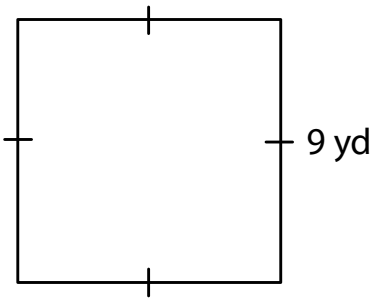

Area = _____

4)

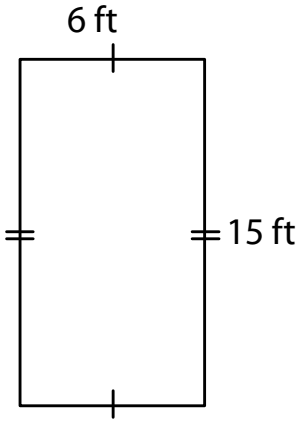

Area = _____

5)

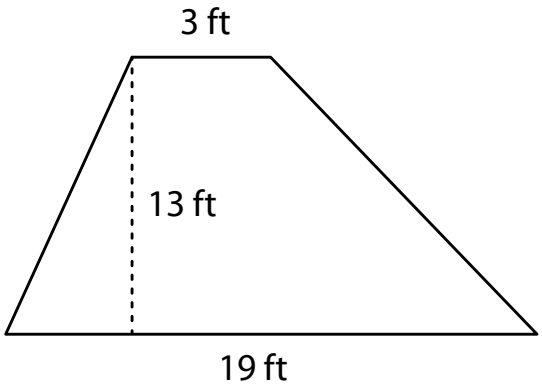

Area = _____

6)

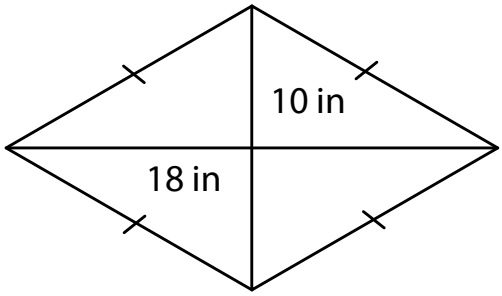

Area = _____

Area of Quadrilateral

Name _____

Score _____

Answer key

AQ:01

Find the area of each quadrilateral.

1)

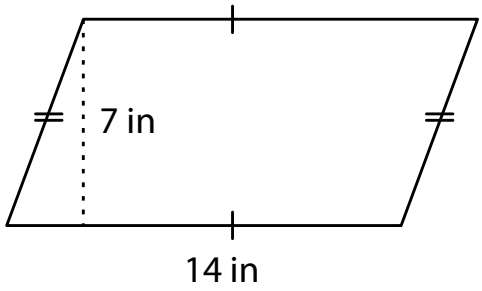

Area = **98 in²**

2)

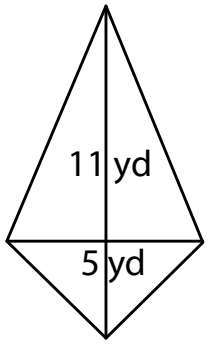

Area = **27.5 yd²**

3)

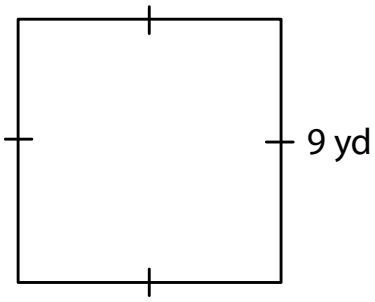

Area = **81 yd²**

4)

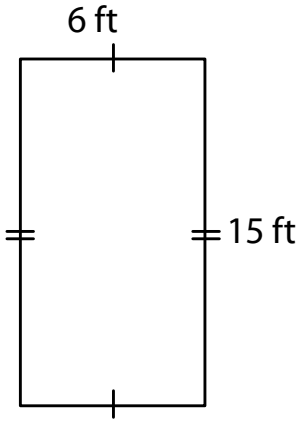

Area = **90 ft²**

5)

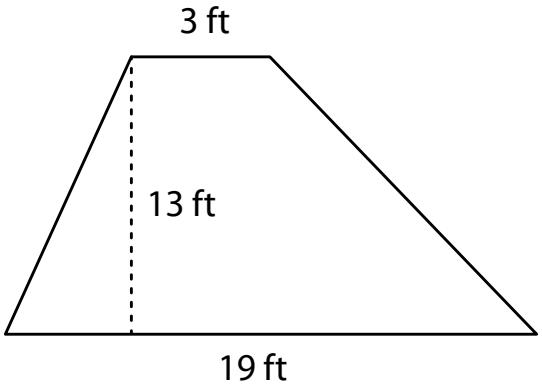

Area = **143 ft²**

6)

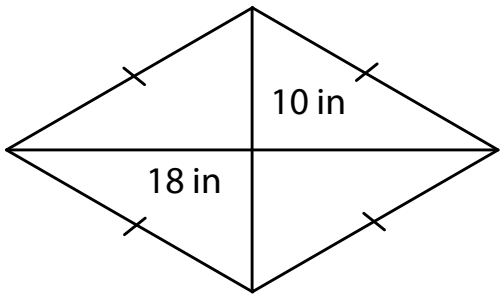

Area = **90 in²**