NAMING ANGLES

Name _____

Score _____

AN:14

Mention the points as interior or exterior of the angle.

1)

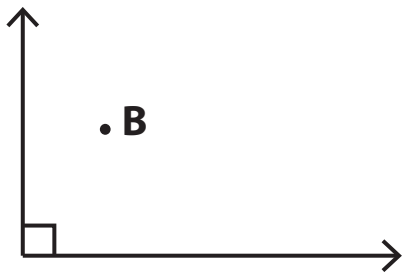

_____

2)

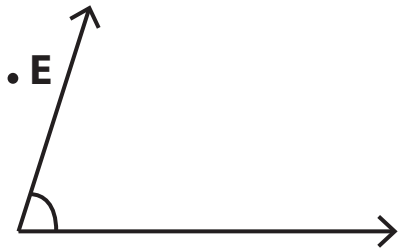

_____

3)

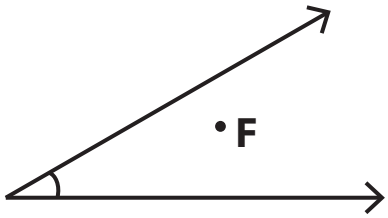

_____

4)

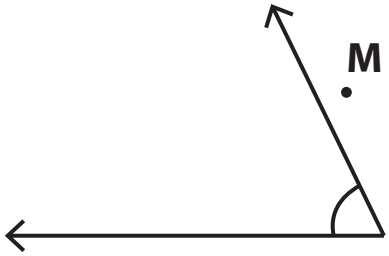

_____

1) Draw an angle with points A and B in the interior.

2) Draw an angle with a point L in the exterior.

NAMING ANGLES

Name _____

Score _____

Answer key

AN:14

Mention the points as interior or exterior of the angle.

1)

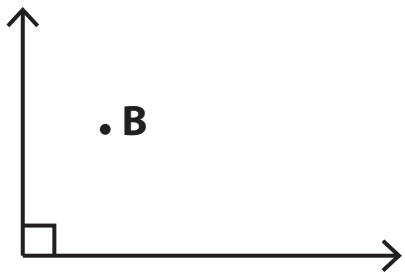

B - interior

2)

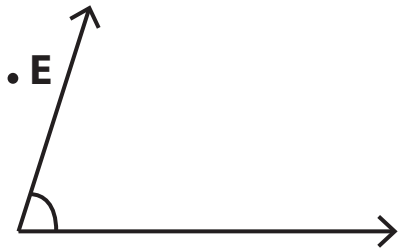

E - exterior

3)

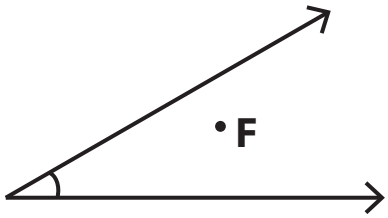

F - interior

4)

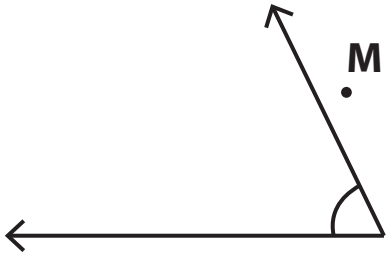

M - exterior

1)

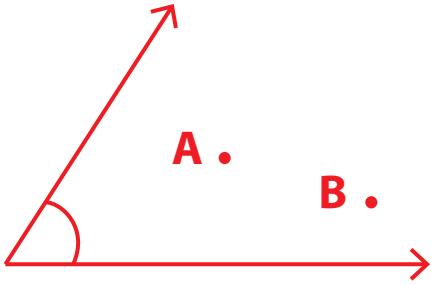

Draw an angle with points A and B in the interior.

2)

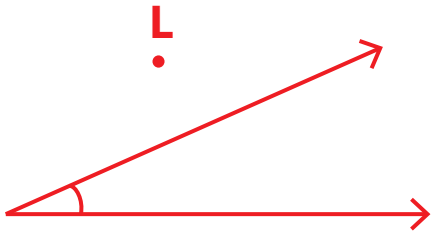

Draw an angle with a point L in the exterior.