NAMING ANGLES

Name _____

Score _____

AN:13

Mention the points as interior or exterior of the angle.

1)

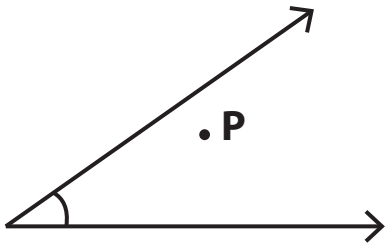

_____

2)

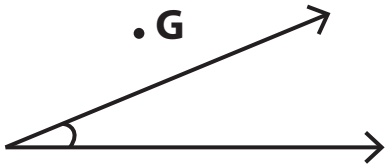

_____

3)

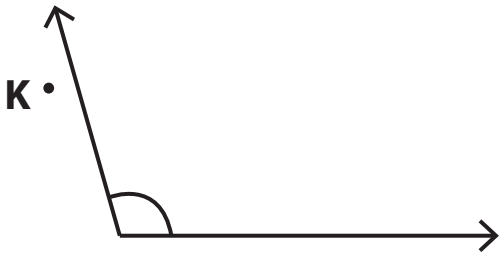

_____

4)

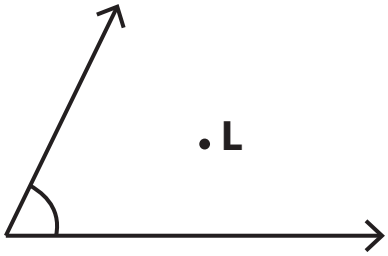

_____

1) Draw an angle with a point G in the interior.

2) Draw an angle with points M and N in the exterior.

NAMING ANGLES

Name _____

Score _____

Answer key

AN:13

Mention the points as interior or exterior of the angle.

1)

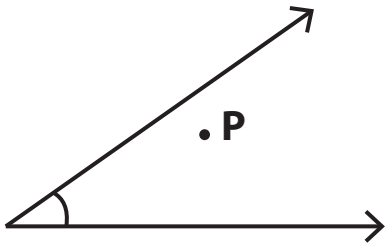

P - interior

2)

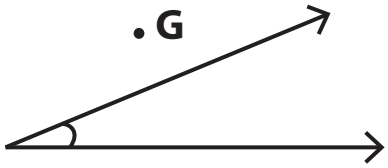

G - exterior

3)

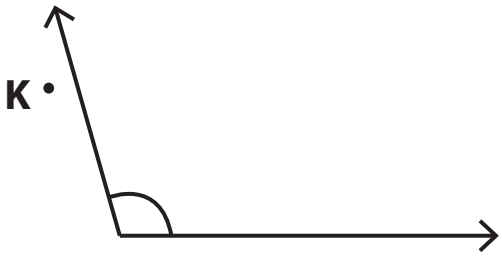

K - exterior

4)

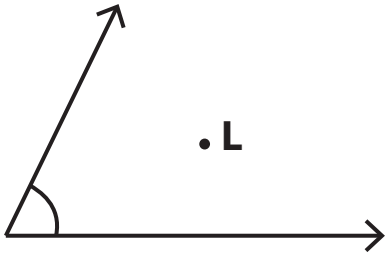

L - interior

1)

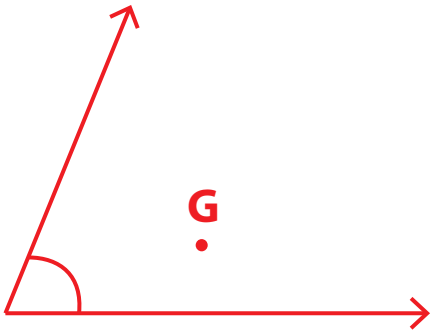

Draw an angle with a point G in the interior.

2)

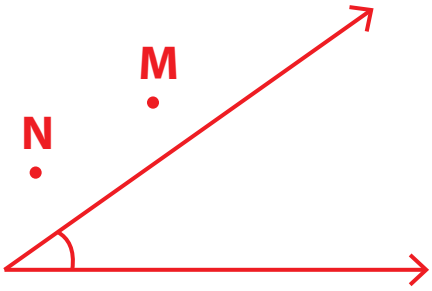

Draw an angle with points M and N in the exterior.