Area of Circles

Name _____

Score _____

AC:14

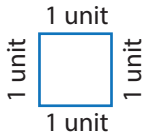

Find the radius and area of each circle. (Use $\pi = \frac{22}{7}$ or 3.14)

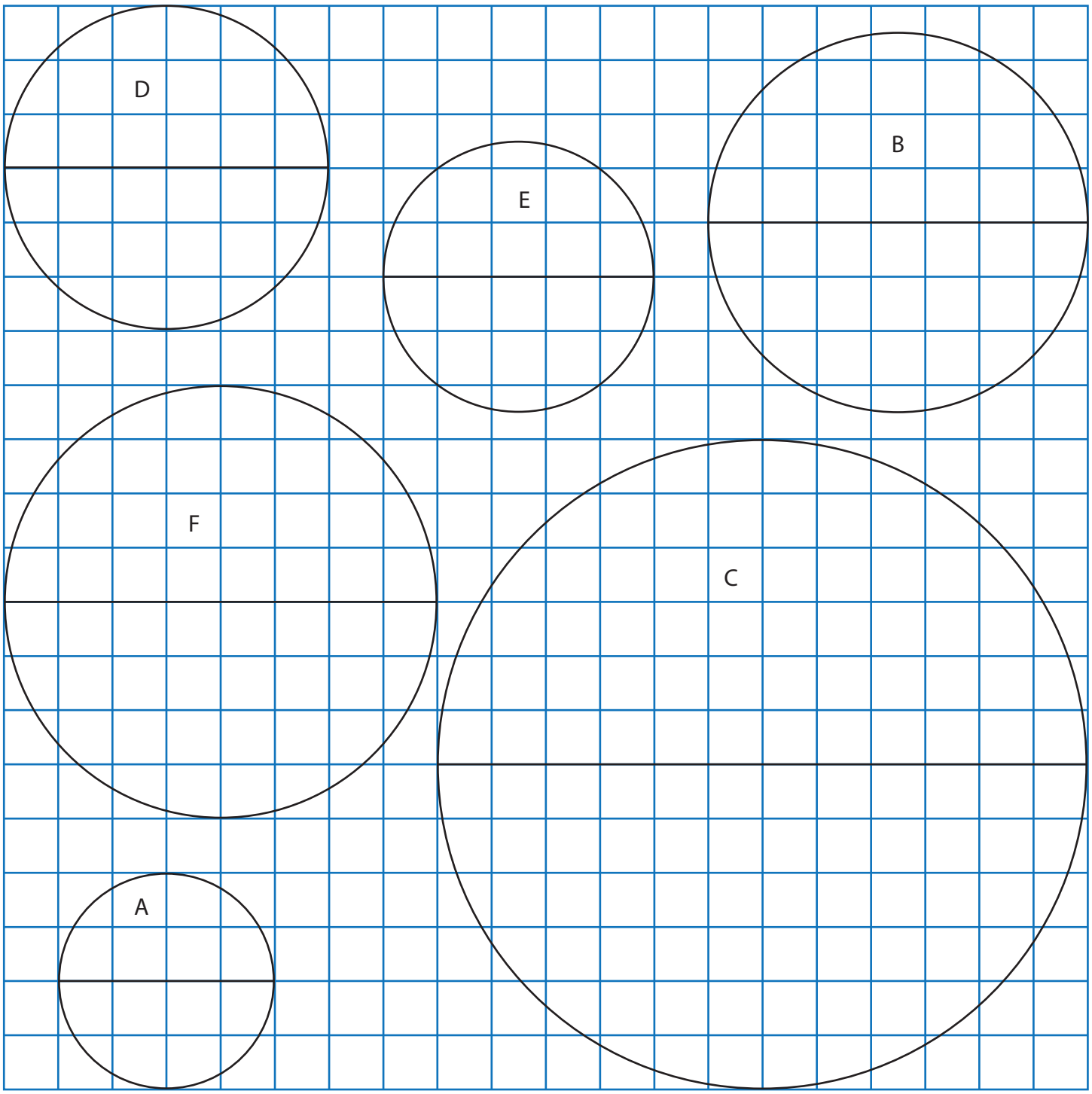

Circle	Radius	Area	Circle	Radius	Area
A			D		
B			E		
C			F		

Area of Circles

Name _____

Score _____

Answer key

AC:14

1 unit

1 unit 1 unit

1 unit

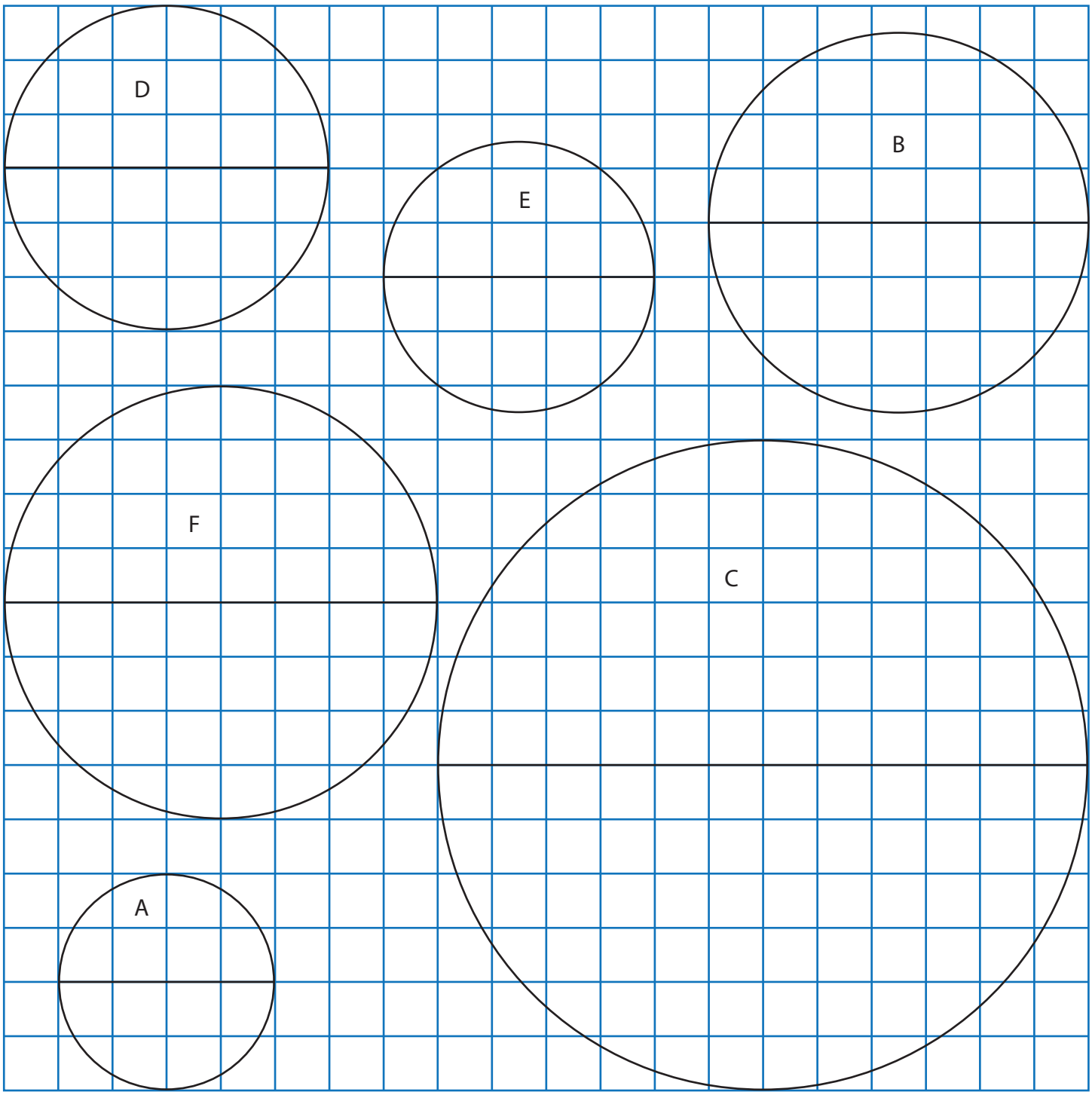

Find the radius and area of each circle. (Use $\pi = \frac{22}{7}$ or 3.14)

Circle	Radius	Area	Circle	Radius	Area
A	**2 units**	**12.56 sq.units**	D	**3 units**	**28.26 sq.units**
B	**3.5 units**	**38.465 sq.units**	E	**2.5 units**	**19.625 sq.units**
C	**6 units**	**113.04 sq.units**	F	**4 units**	**50.24 sq.units**