KINDERGARTEN

ADDITION & SUBTRACTION

WORKBOOK 3

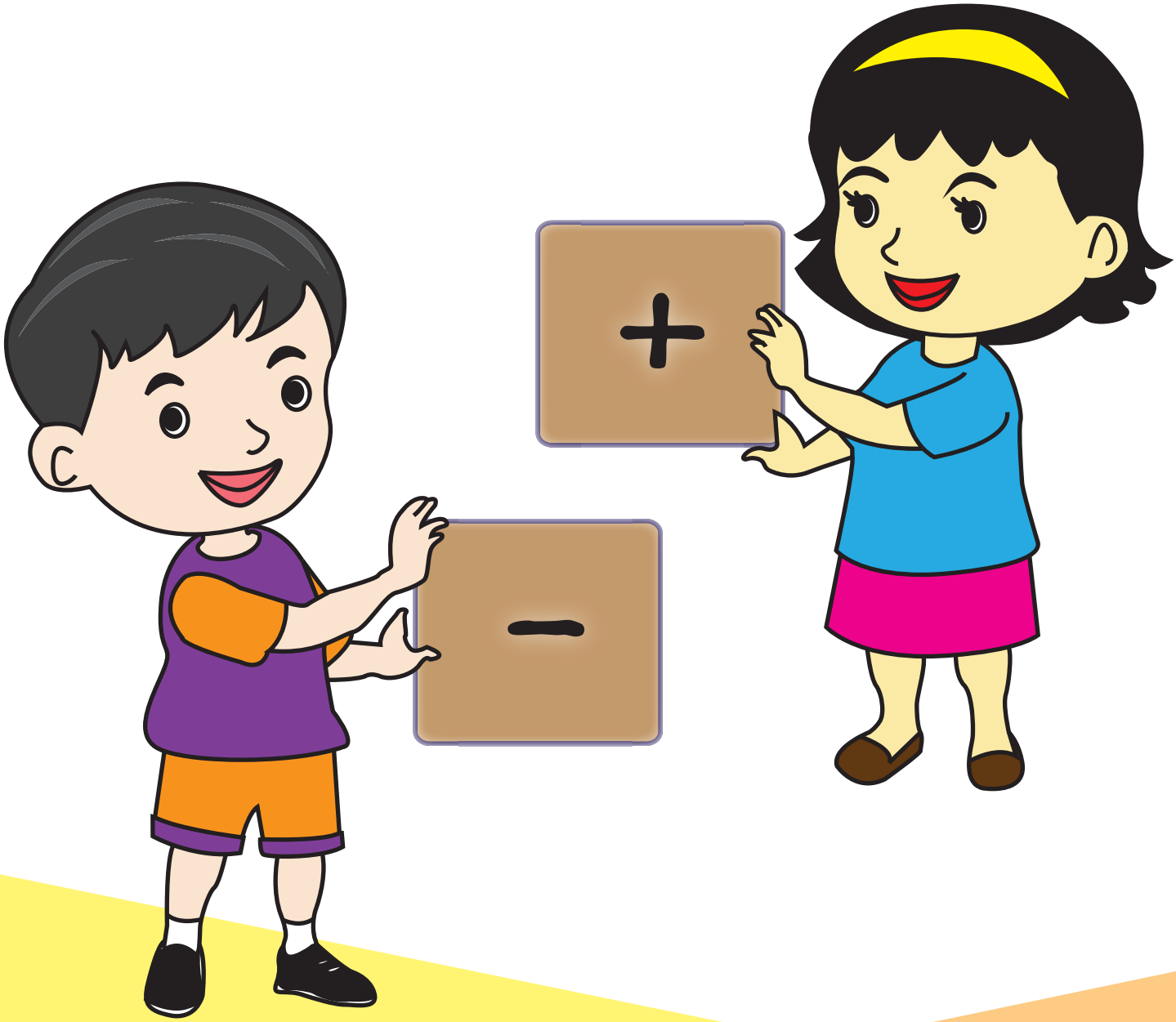

Color By Addition

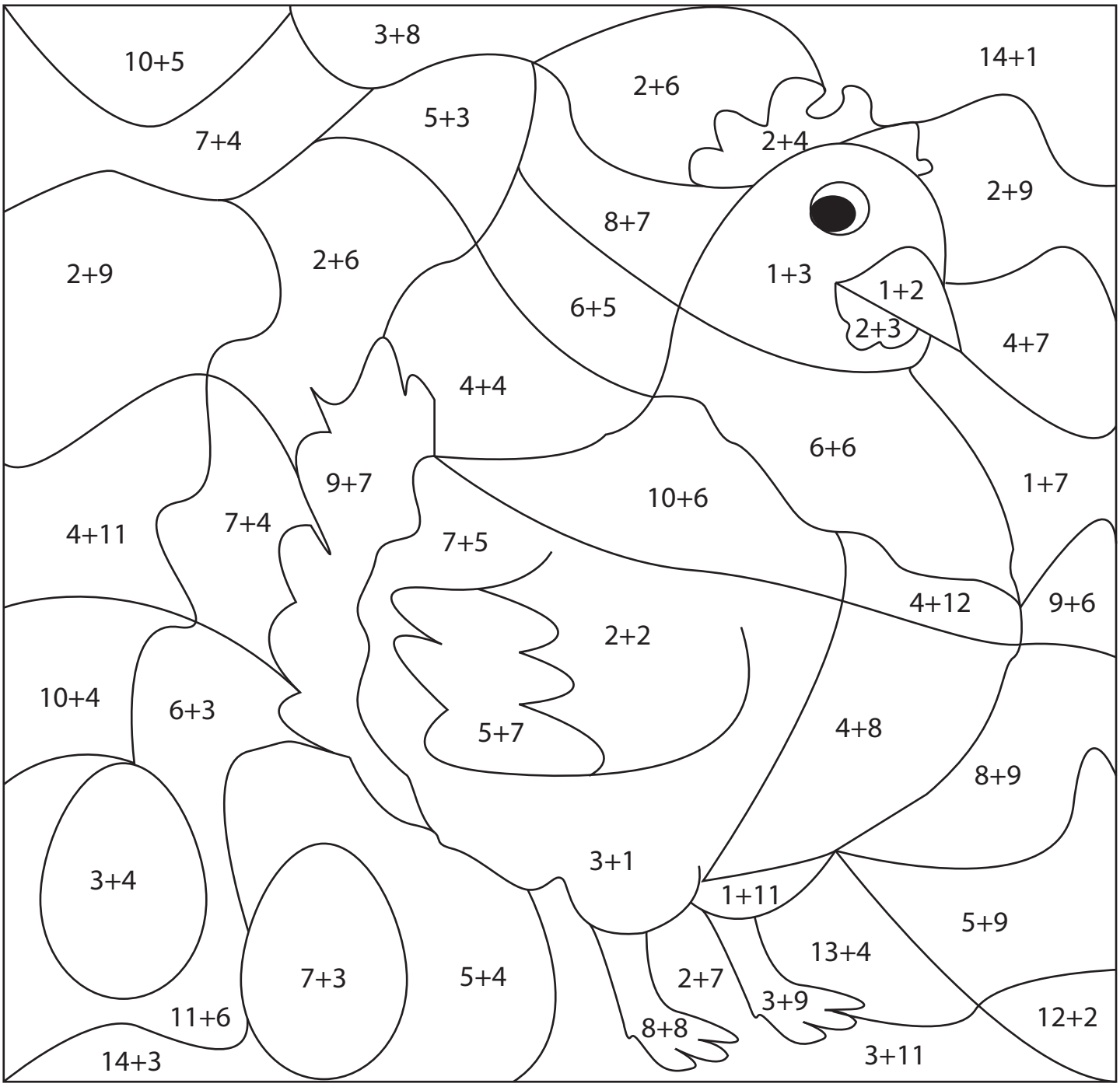

Date _____

Add the numbers and color the picture using the color key given below.

Yellow	5, 3	Red	6
Blue	15, 11, 8	Green	14, 9, 17
White	7, 10	Brown	4, 12, 16

www.mathfunworksheets.com

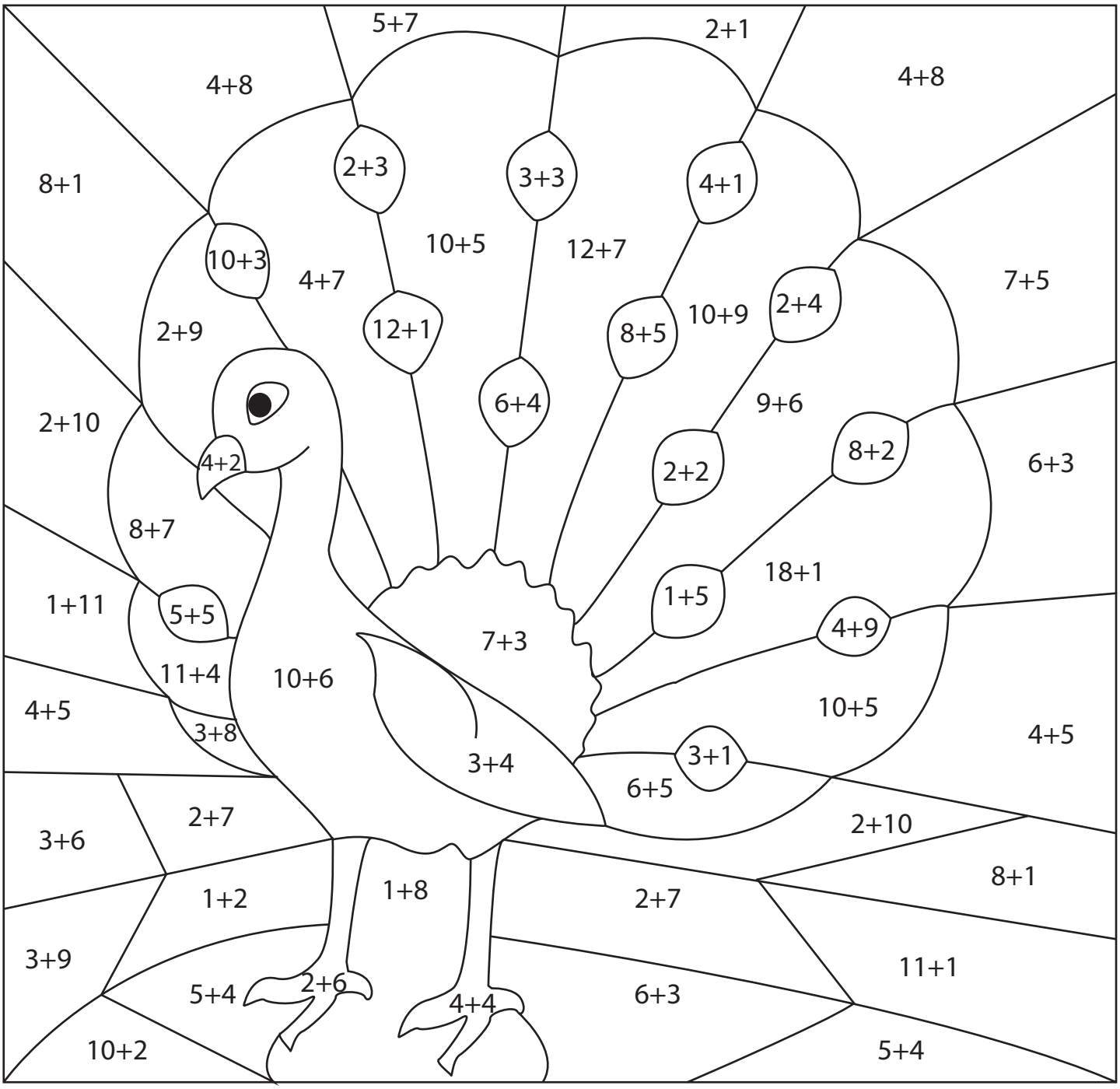

Date _____

Add the numbers and color the picture using the color key given below.

Orange	16, 7	Pink	6, 13
Blue	3, 9, 12	Green	11, 15, 19
Purple	4, 5, 10	Brown	8

www.mathfunworksheets.com

Match the Sum

Date _____

Add the numbers on the mother dinosaurs and help them to find their hatchlings.

1)

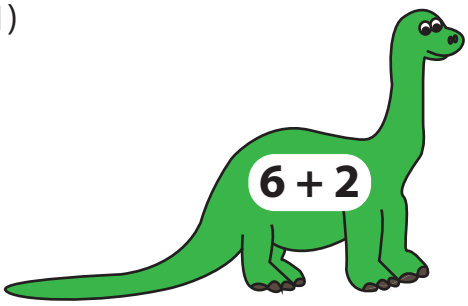

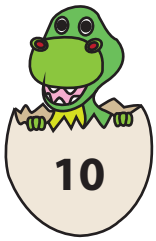

2)

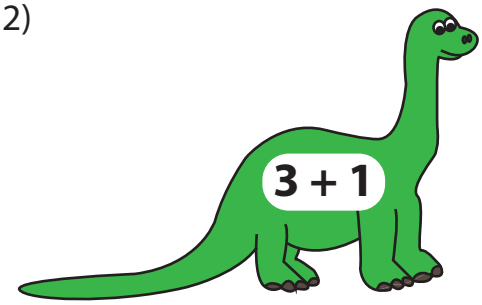

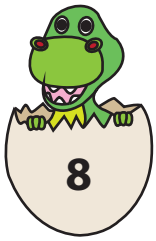

3)

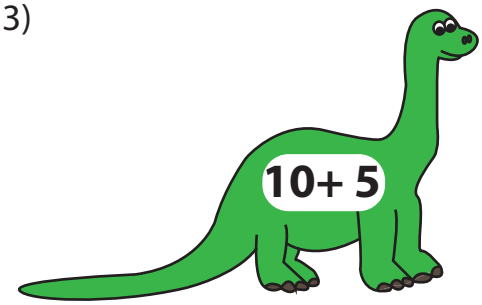

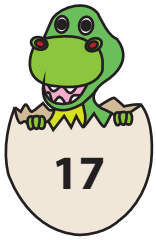

4)

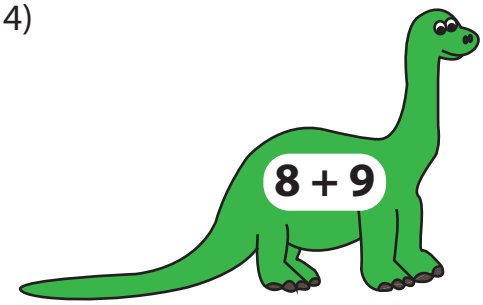

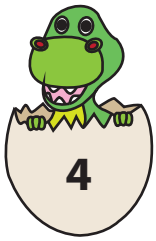

5)

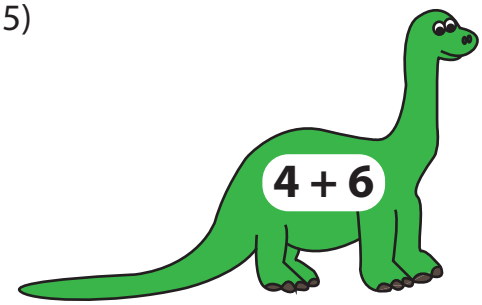

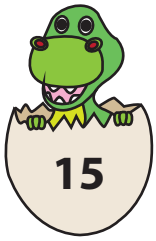

Date _____

Add the numbers on the butterfly and match it with the correct sum on the flowers.

1) 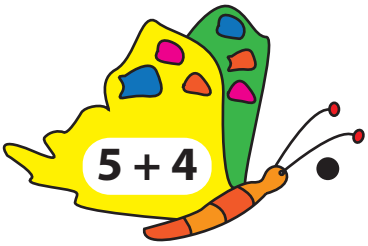

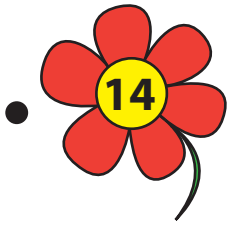

2) 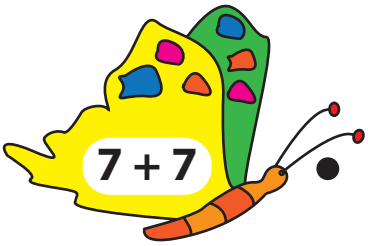

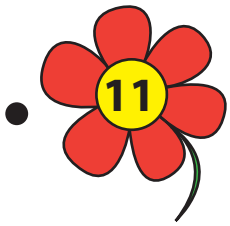

3) 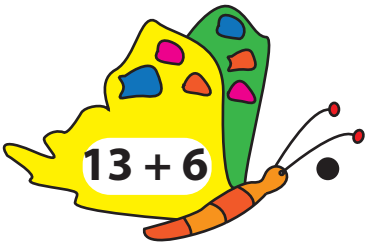

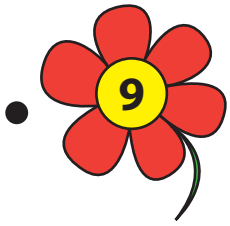

4) 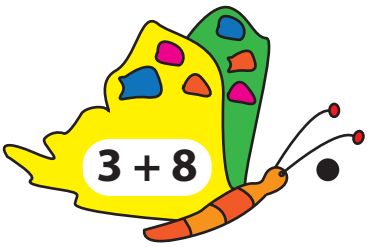

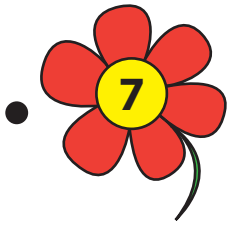

5) 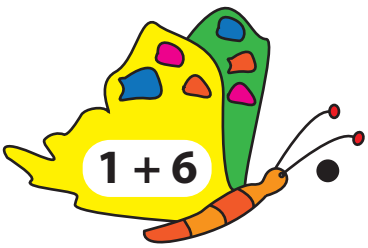

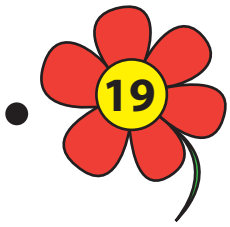

Circle the Sum

Date _____

Circle the two numbers which gives the sum shown on the penquine's hat.

1)

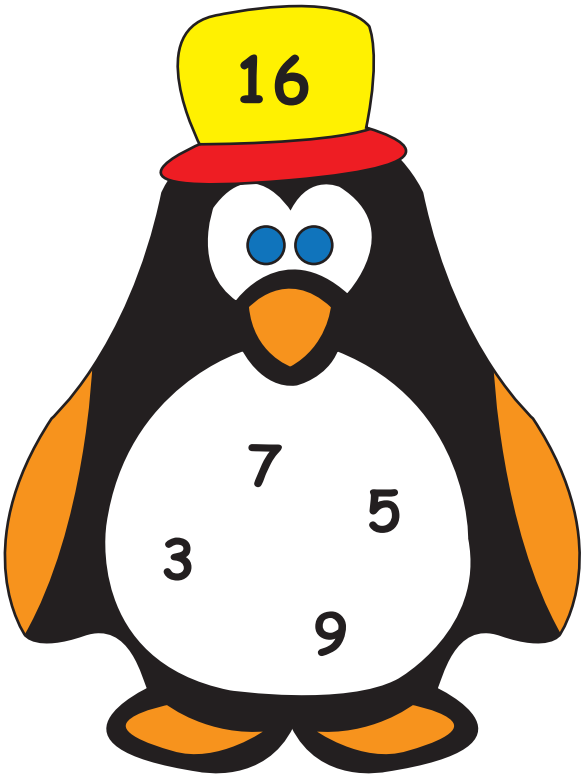

2)

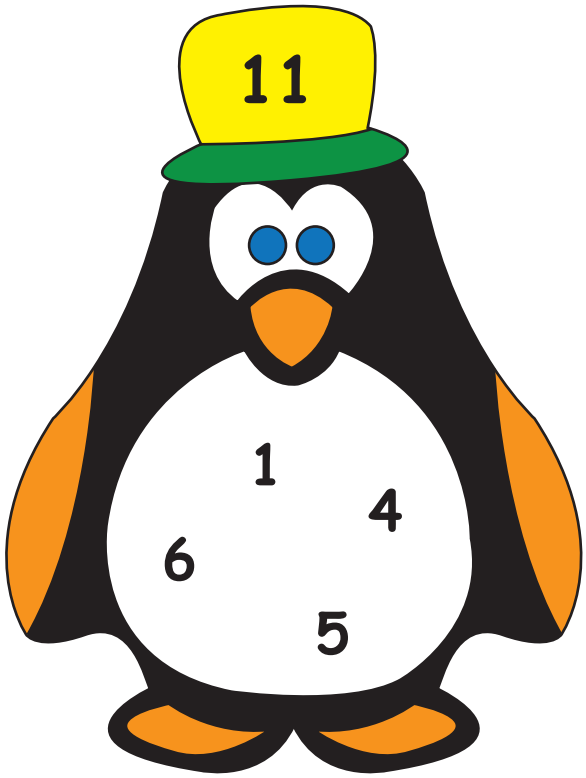

3)

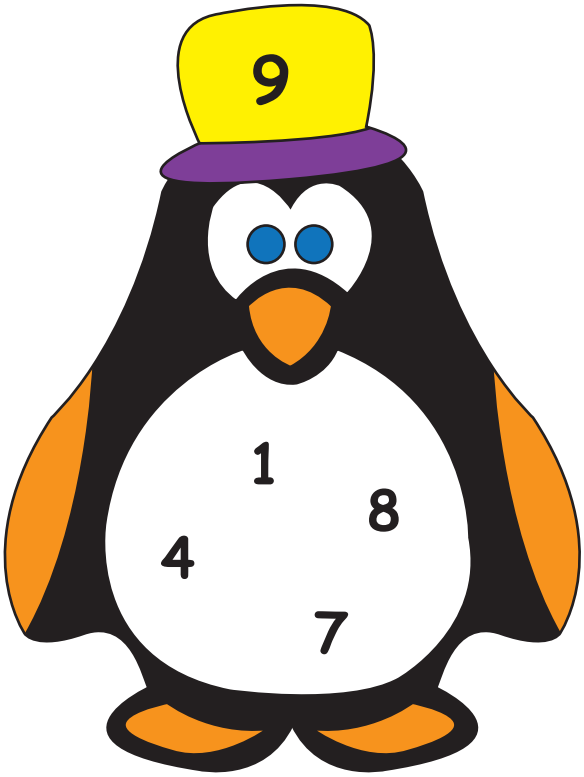

4)

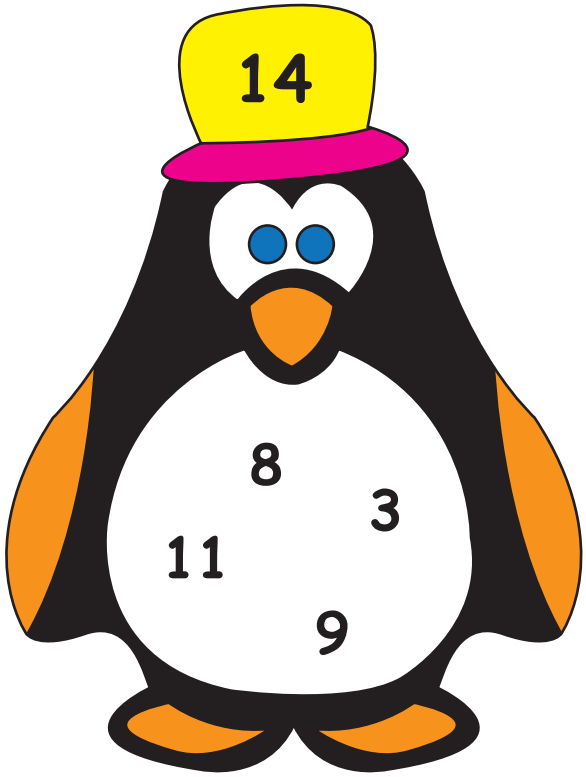

Date _____

Circle the two numbers which gives the sum shown on the penquine's hat.

1)

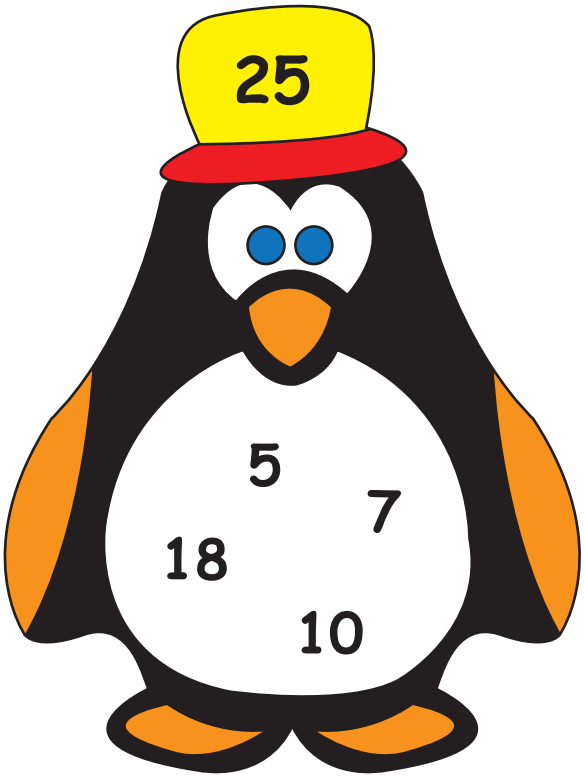

2)

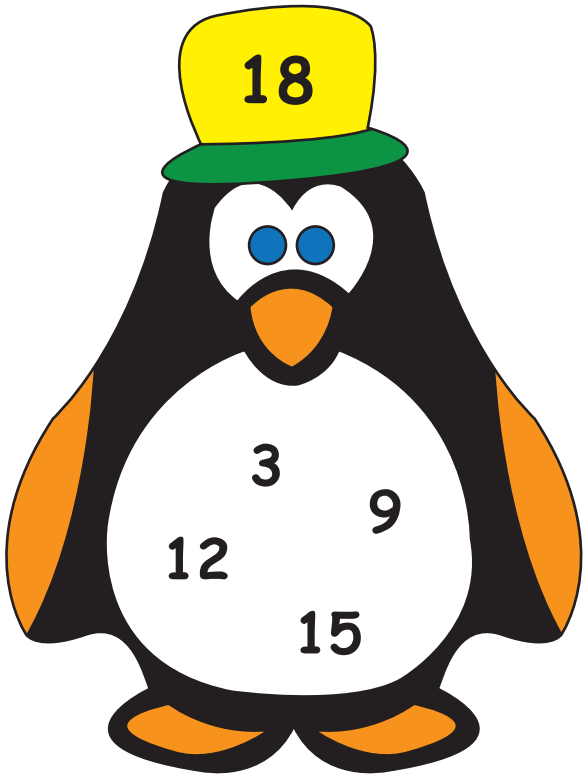

3)

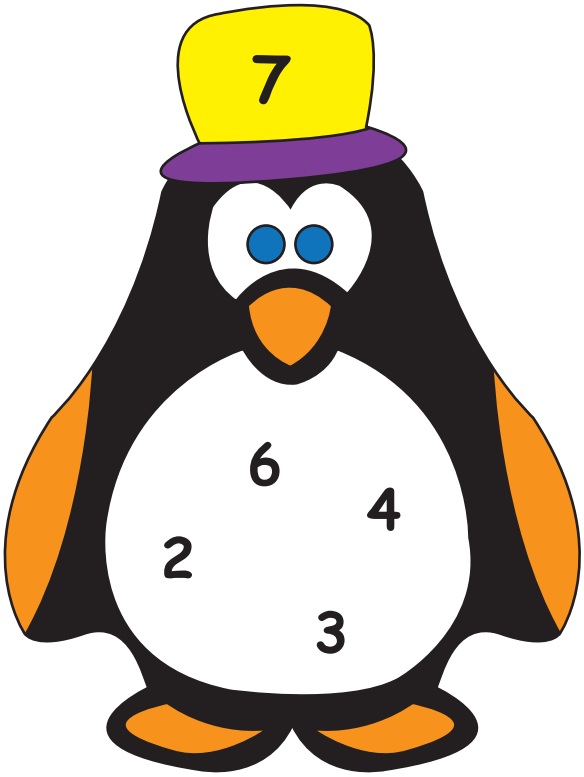

4)

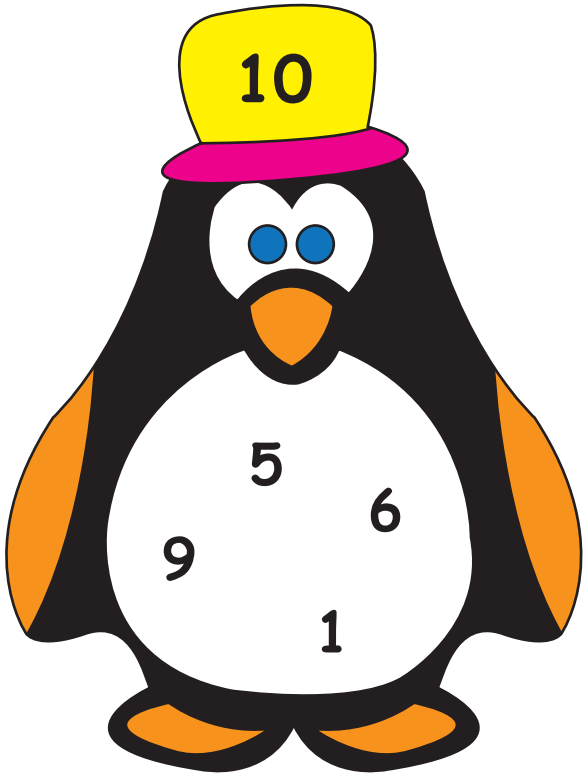

Circle the Sum

Date _____

Add the numbers and circle the correct sum the choices given on the right side.

1) 11 + 5 — 14 16 15

2) 7 + 4 — 11 10 12

3) 16 + 3 — 18 20 19

4) 5 + 12 — 16 17 18

5) 14 + 6 — 21 19 20

6) 8 + 15 — 23 21 22

7) 4 + 1 — 7 6 5

8) 10 + 5 — 14 15 13

Date _____

Add the numbers and circle the correct sum the choices given on the right side.

1) 18 + 2 — 20 22 23

2) 4 + 9 — 12 13 15

3) 7 + 16 — 19 21 23

4) 15 + 3 — 17 19 18

5) 4 + 6 — 10 11 12

6) 11 + 4 — 14 15 17

7) 7 + 2 — 10 8 9

8) 13 + 3 — 16 18 19

Abacus Addition

Date _____

Count the beads on the abacus and find the sum.

1)

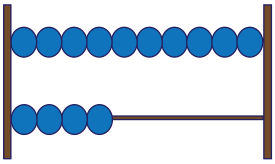

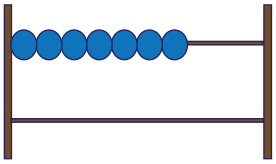

☐ + ☐ = ☐

2)

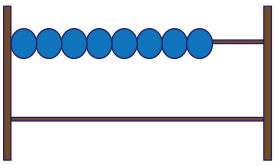

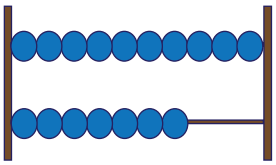

☐ + ☐ = ☐

3)

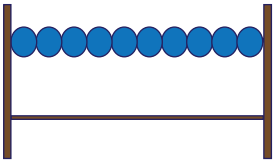

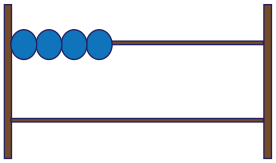

☐ + ☐ = ☐

4)

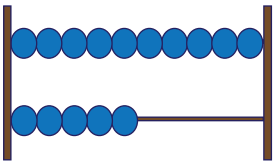

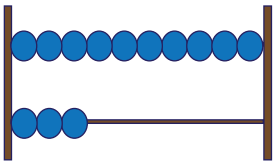

☐ + ☐ = ☐

5)

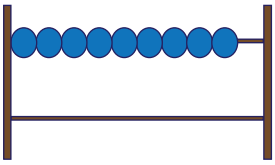

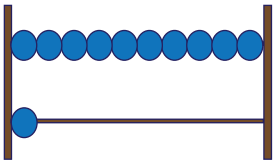

☐ + ☐ = ☐

Date _____

Count the beads on the abacus and find the sum.

1)

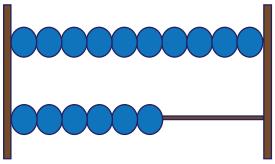

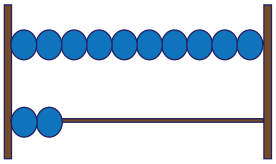

☐ + ☐ = ☐

2)

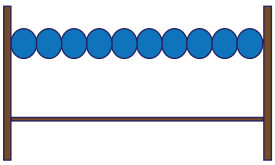

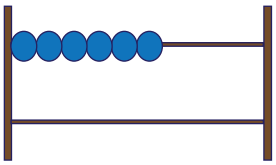

☐ + ☐ = ☐

3)

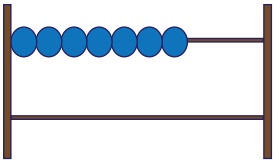

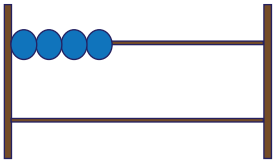

☐ + ☐ = ☐

4)

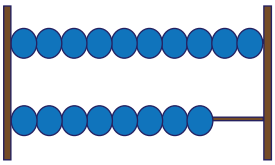

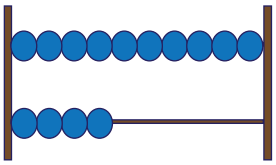

☐ + ☐ = ☐

5)

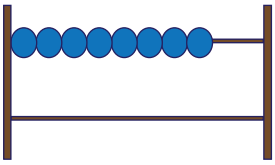

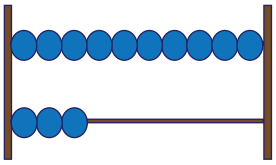

☐ + ☐ = ☐

Color by Subtraction

Date _____

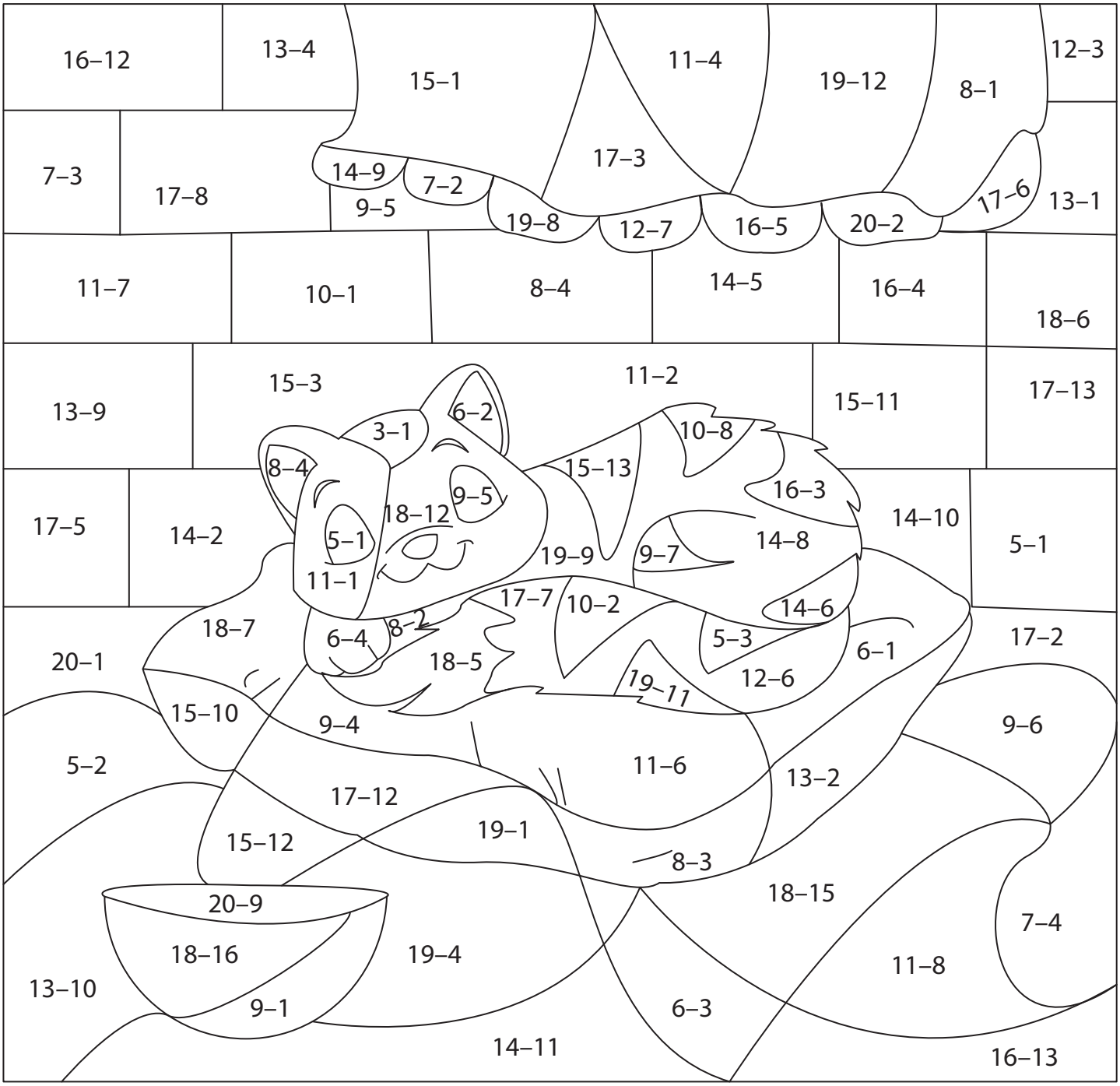

Color the picture using the color code.

Pink	4, 9, 12	Blue	10, 6
Grey	2, 13, 8	Yellow	11, 5, 18
Red	7, 14	Green	15, 3, 19

www.mathfunworksheets.com

Date _____

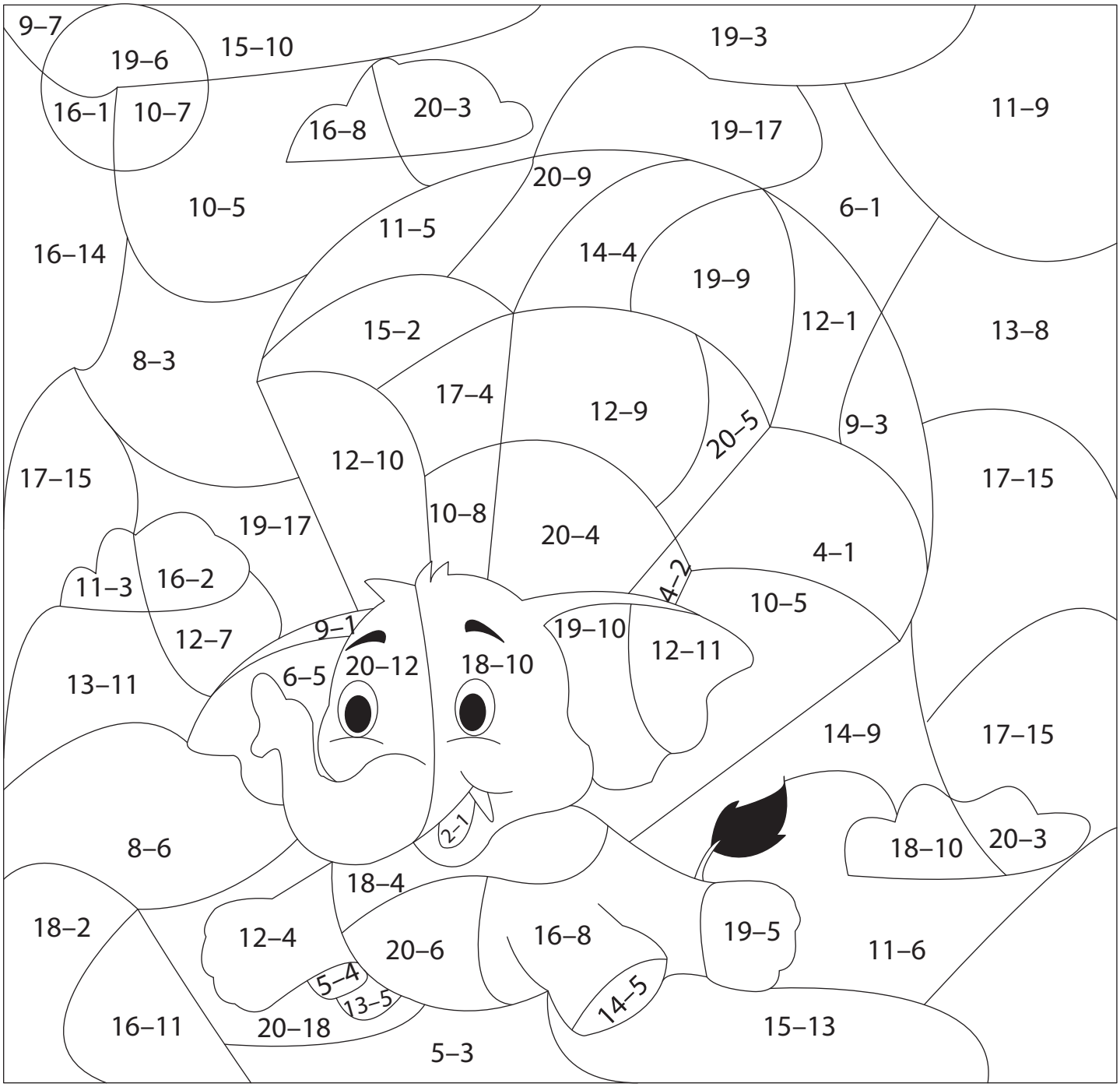

Color the picture using the color code.

Green	6, 11	Yellow	3, 13, 15
Red	10	Pink	1, 9
Grey	17, 14, 8	Blue	16, 2, 5

www.mathfunworksheets.com

Match the Difference

Date _____

Subtract the numbers given below and match it with its correct difference.

1)

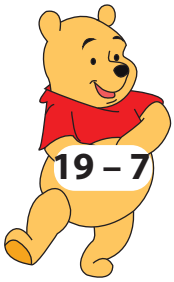

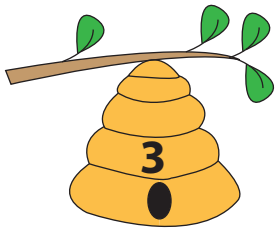

2)

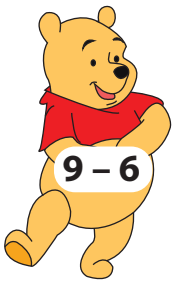

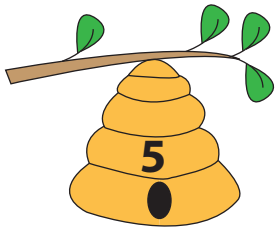

3)

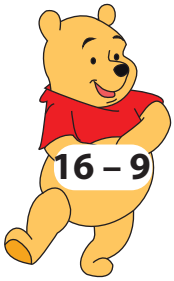

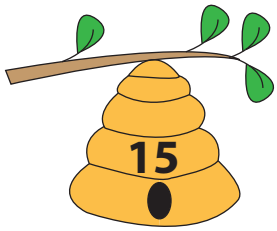

4)

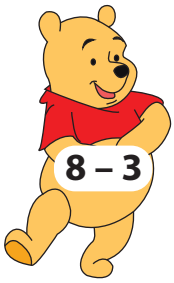

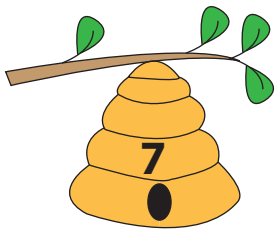

5)

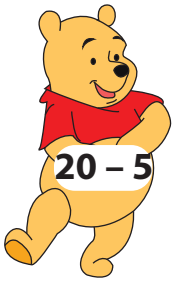

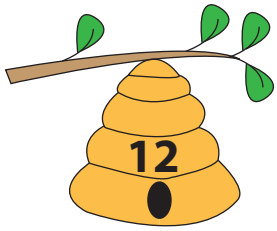

Date _____

Subtract the numbers given below and match it with its correct difference.

1)

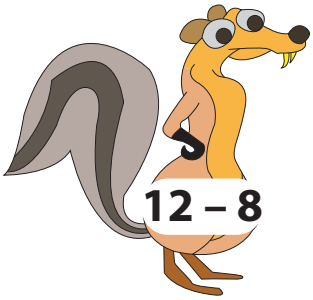

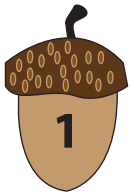

2)

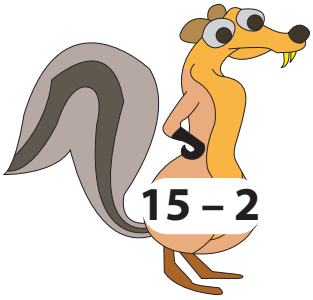

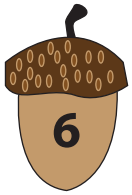

3)

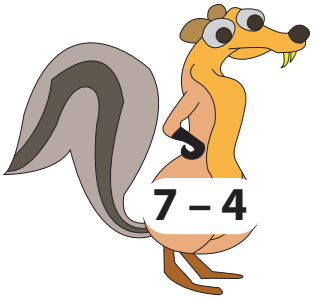

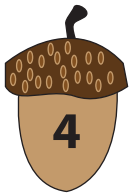

4)

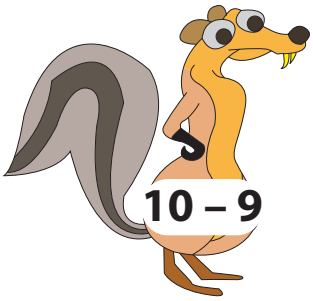

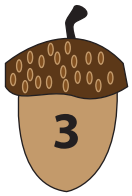

5)

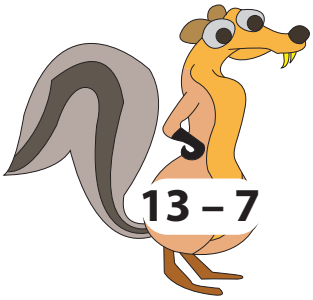

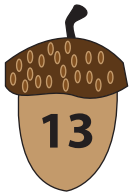

Circle the Difference

Date _____

Circle the two numbers that gives the difference shown on each cap.

1)

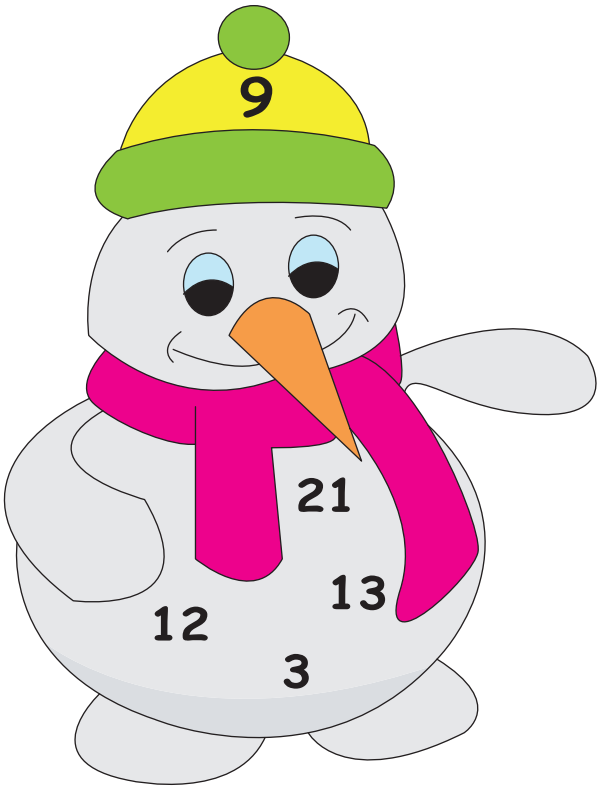

2)

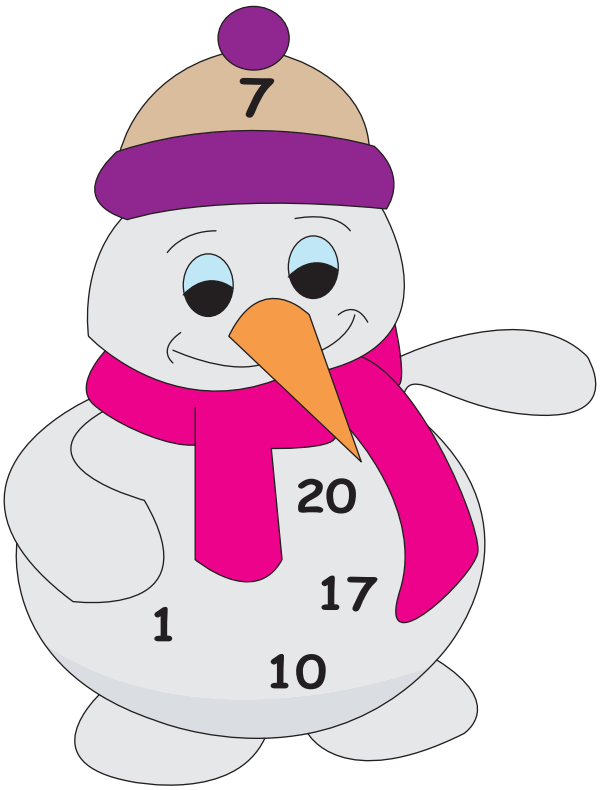

3)

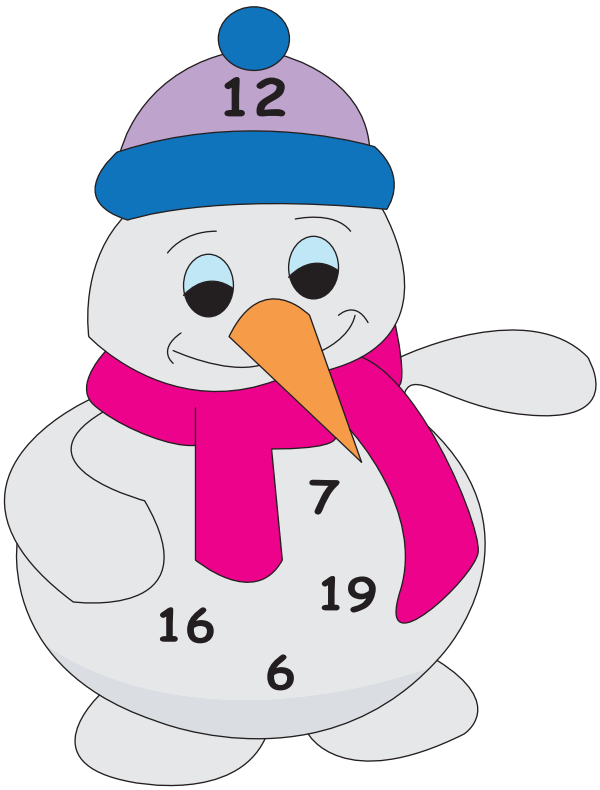

4)

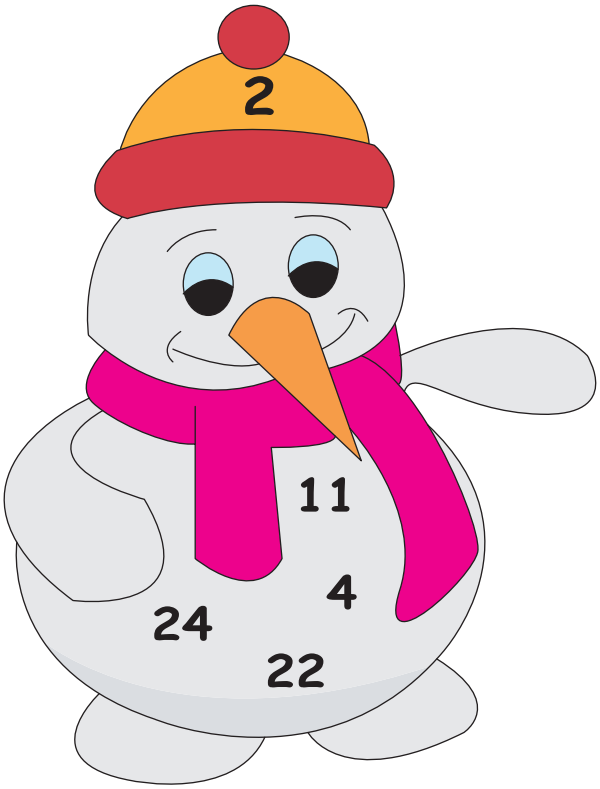

Date _____

Circle the two numbers that gives the difference shown on each cap.

1)

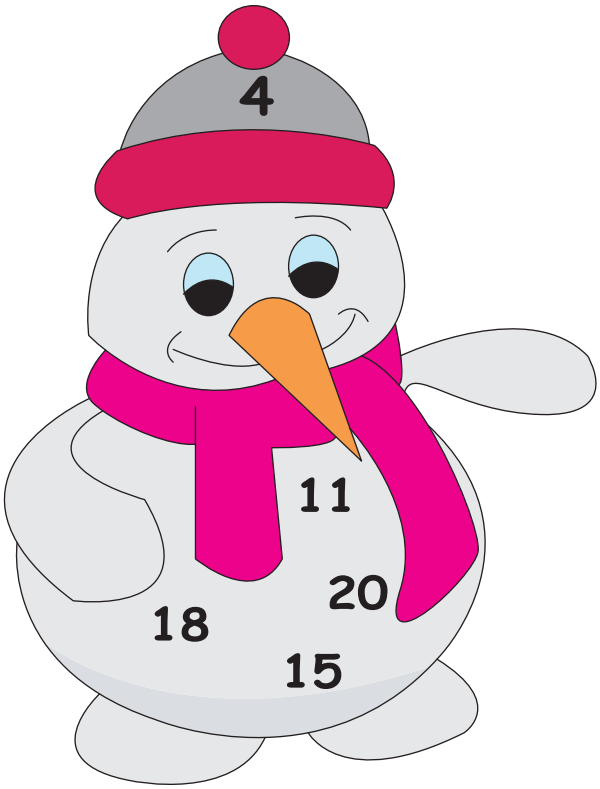

2)

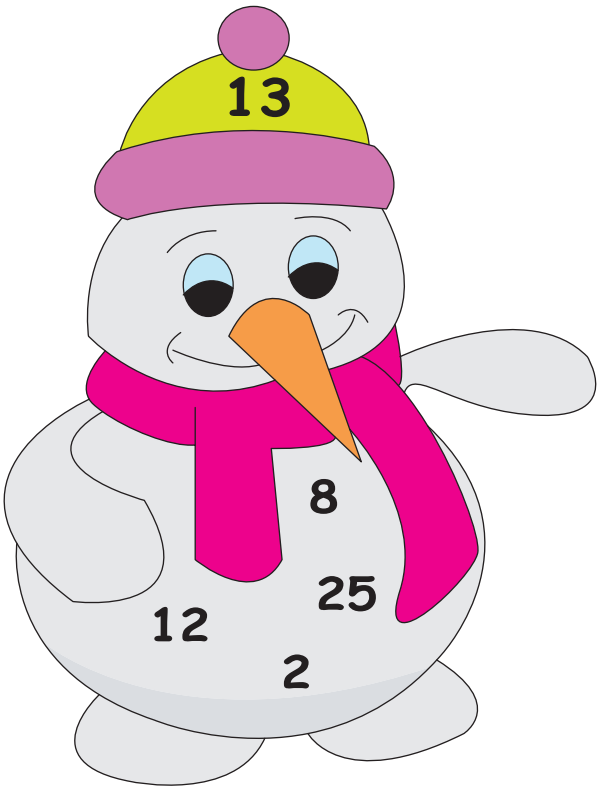

3)

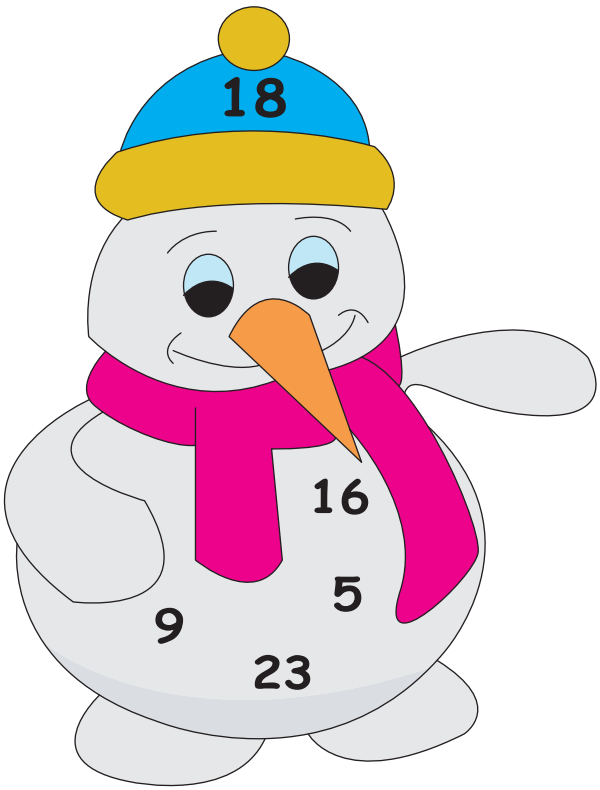

4)

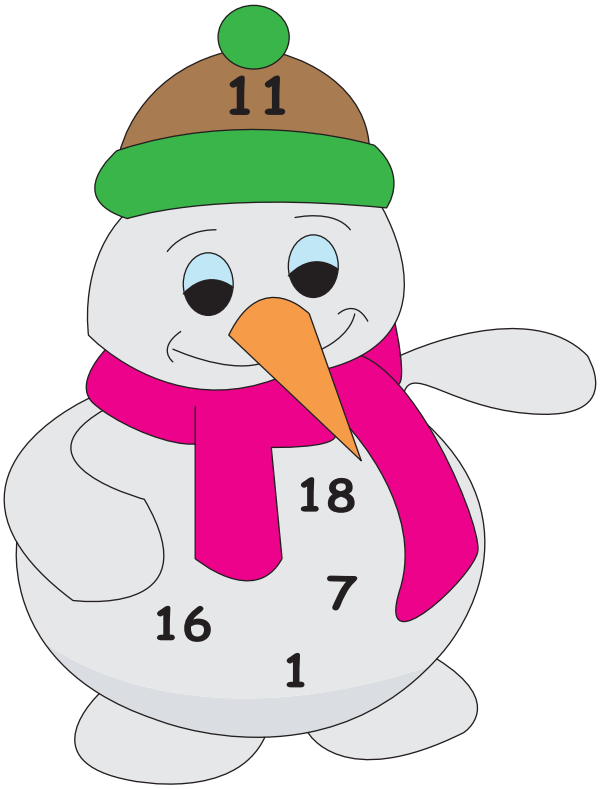

Cut-paste Activity

Date _____

1) 7 – 5 = ☐

2) 14 – 3 = ☐

3) 18 – 9 = ☐

4) 9 – 6 = ☐

5) 13 – 8 = ☐

6) 16 – 2 = ☐

9	5	14	11	3	2

www.mathfunworksheets.com

Cut-paste Activity

Date _____

1) 10 – 9 = ☐

2) 8 – 2 = ☐

3) 11 – 1 = ☐

4) 5 – 3 = ☐

5) 15 – 4 = ☐

6) 9 – 5 = ☐

10	4	11	6	1	2

www.mathfunworksheets.com

Date _____

1) 25 – 19 = ☐

2) 43 – 21 = ☐

3) 56 – 33 = ☐

4) 30 – 12 = ☐

5) 73 – 47 = ☐

6) 29 – 10 = ☐

22	6	23	18	19	26

Date _____

1) 35 – 18 = ☐

2) 62 – 42 = ☐

3) 17 – 13 = ☐

4) 44 – 25 = ☐

5) 51 – 36 = ☐

6) 28 – 15 = ☐

4	20	17	13	15	19