KINDERGARTEN

PICTURE SUBTRACTION

WORKBOOK 2

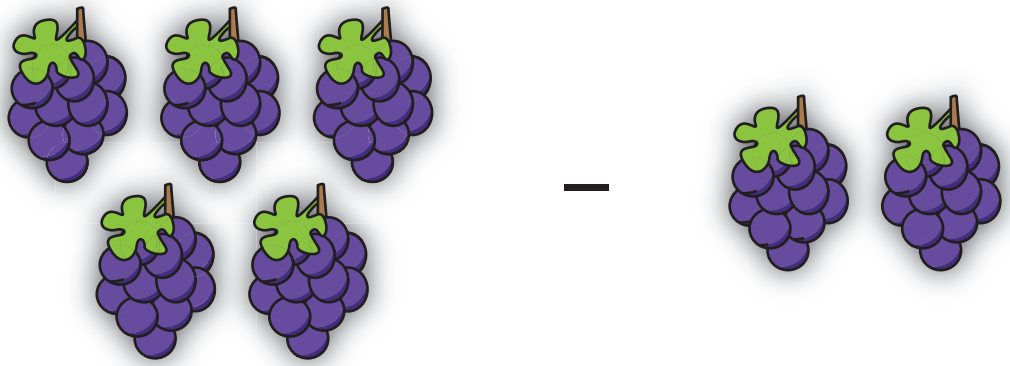

– = 3

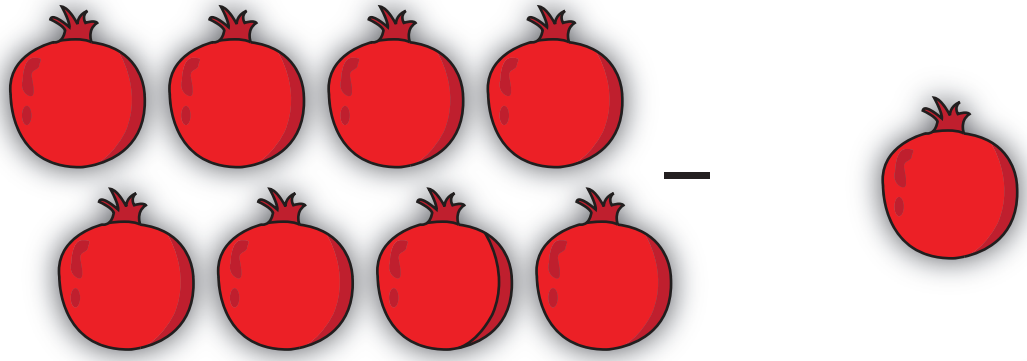

– = 7

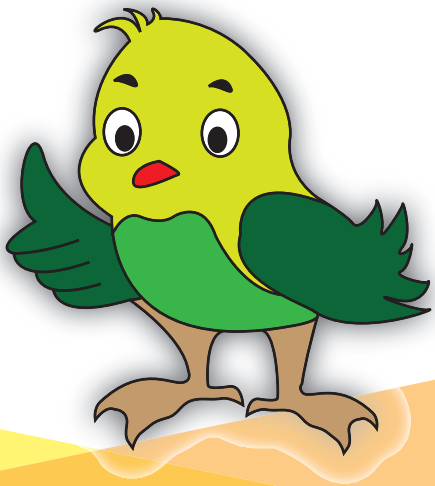

Picture Subtraction

Date _____

Count and subtract.

1)

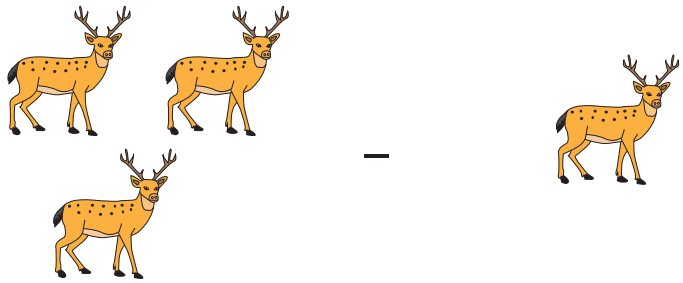

– = ☐

2)

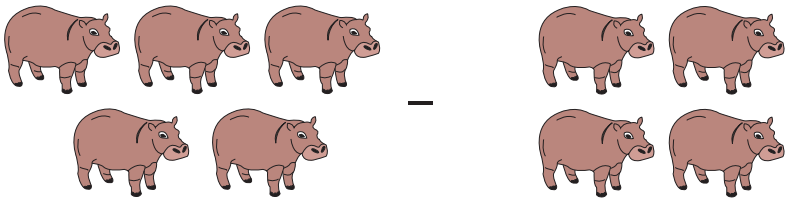

– = ☐

3)

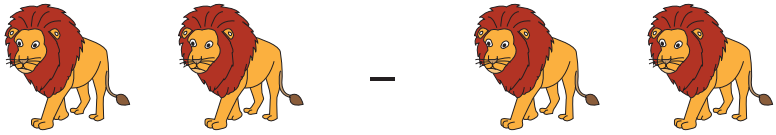

– = ☐

4)

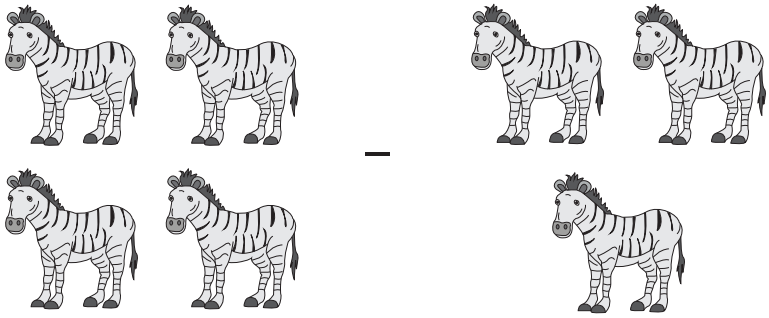

– = ☐

5)

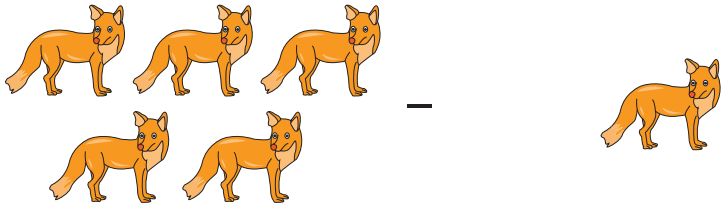

– = ☐

Date _____

Count and subtract.

1) 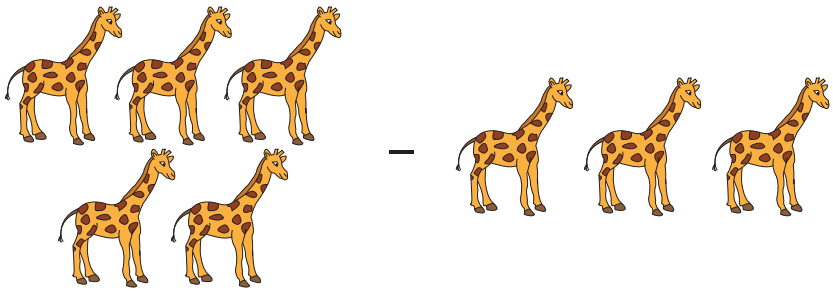

2) 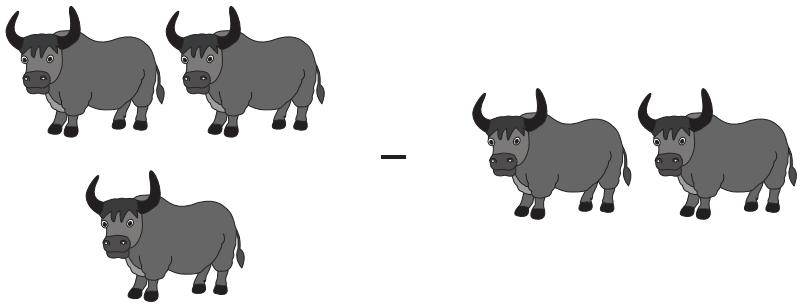

3) 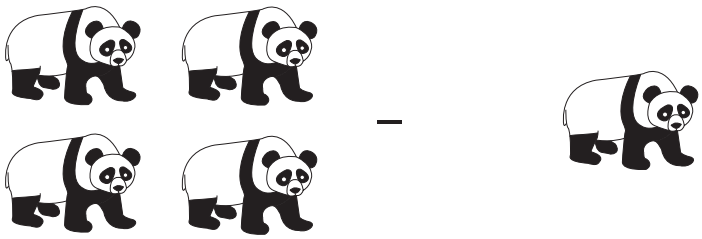

4) 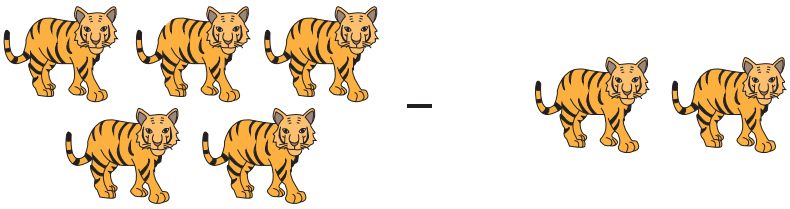

5) 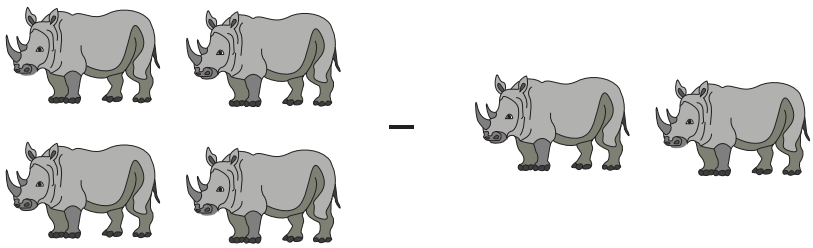

www.mathfunworksheets.com

Date _____

Count and subtract.

1)

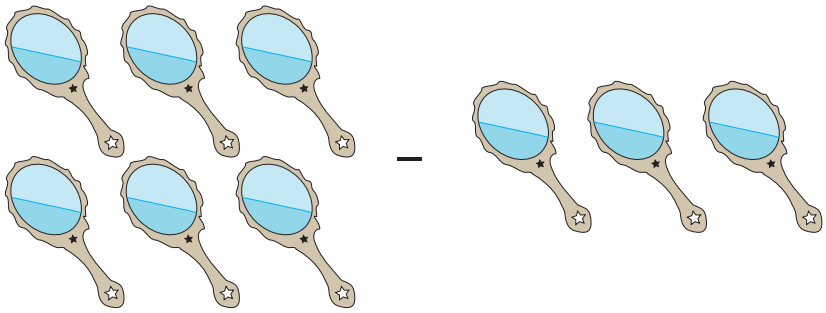

_ _ _ = ☐

2)

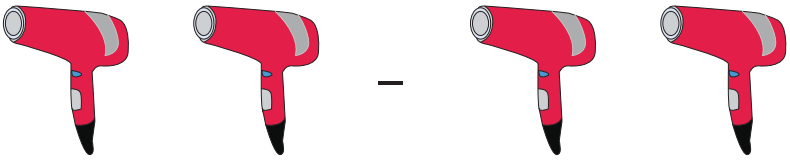

_ _ _ = ☐

3)

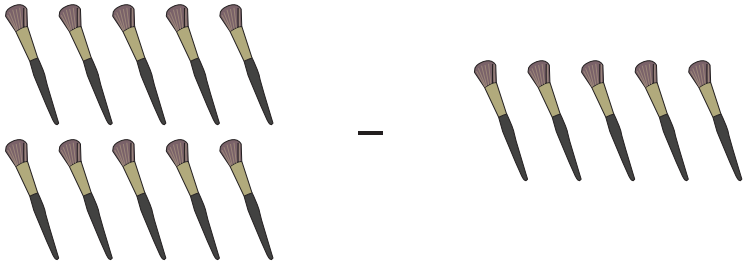

_ _ _ = ☐

4)

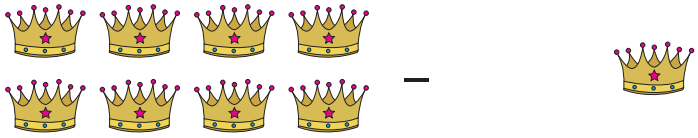

_ _ _ = ☐

5)

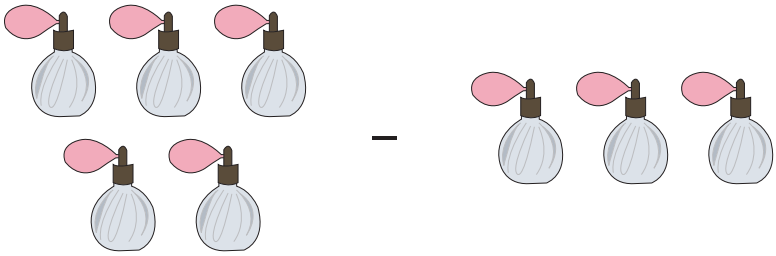

_ _ _ = ☐

Date _____

Count and subtract.

1)

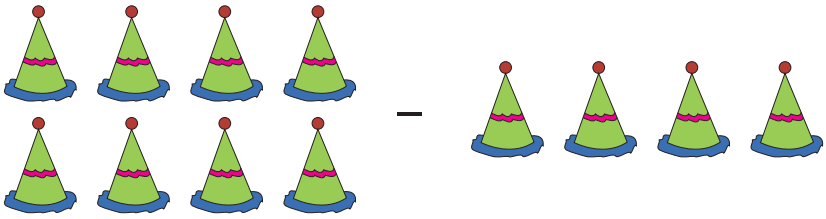

_ = ☐

2)

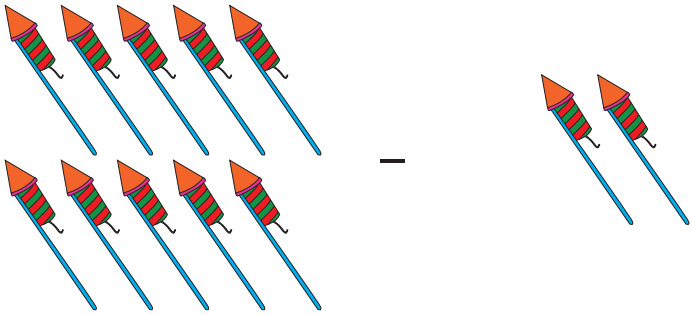

_ = ☐

3)

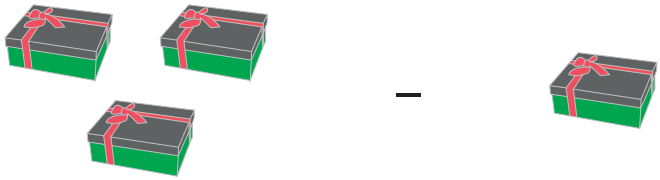

_ = ☐

4)

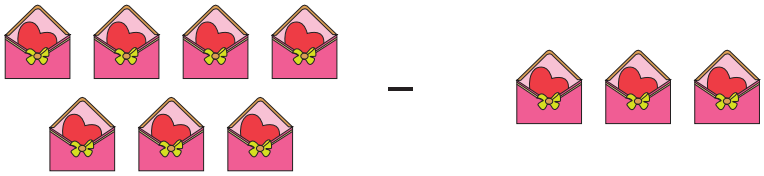

_ = ☐

5)

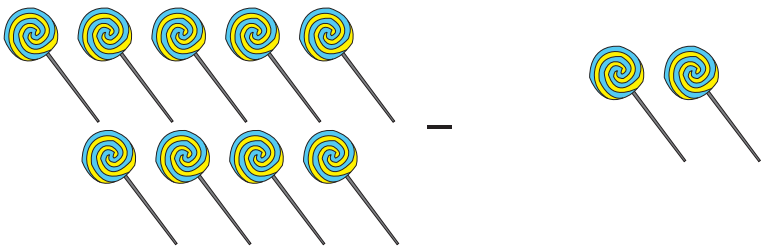

_ = ☐

Date _____

Count the pictures to find the difference.

1)

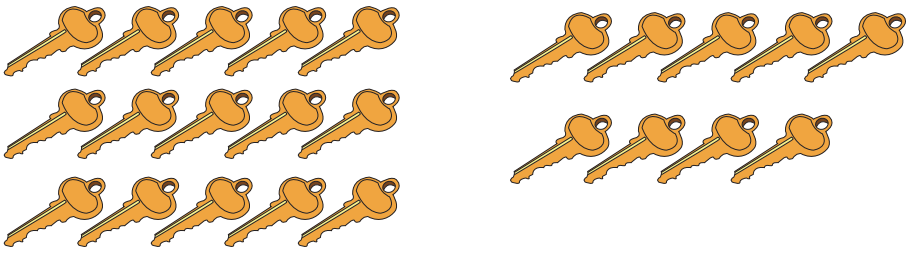

_____ – _____ = _____

2)

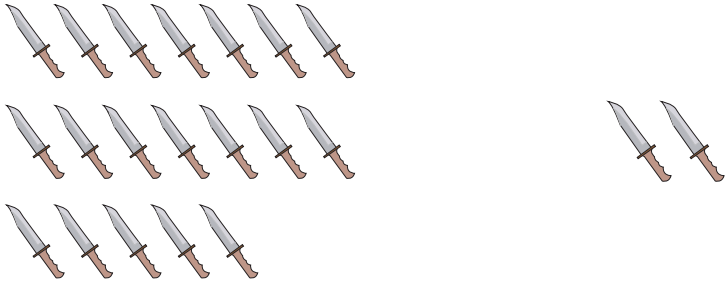

_____ – _____ = _____

3)

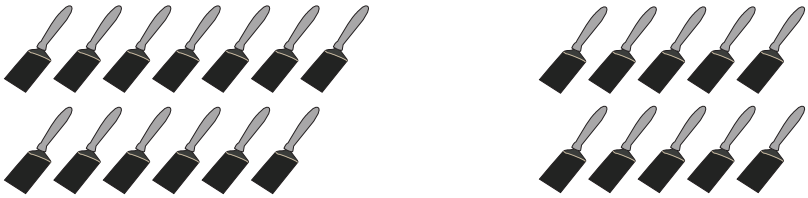

_____ – _____ = _____

4)

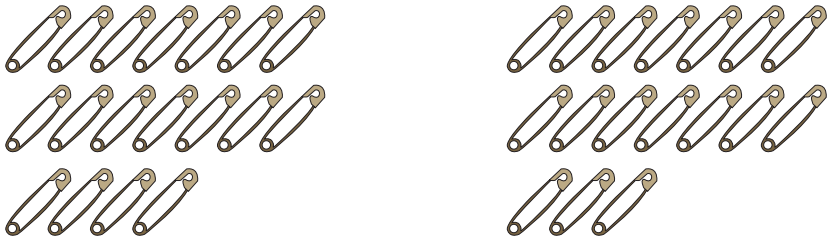

_____ – _____ = _____

Date _____

Count the pictures to find the difference.

1)

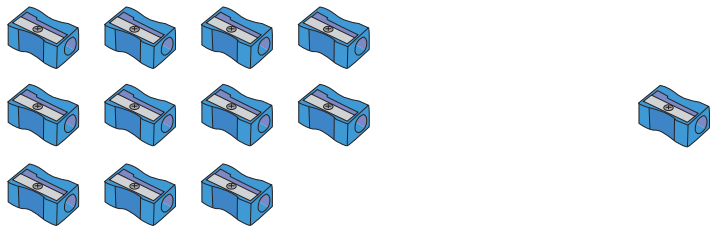

[ ] – [ ] = [ ]

2)

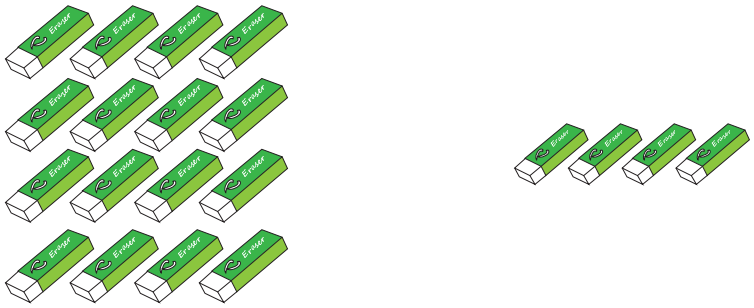

[ ] – [ ] = [ ]

3)

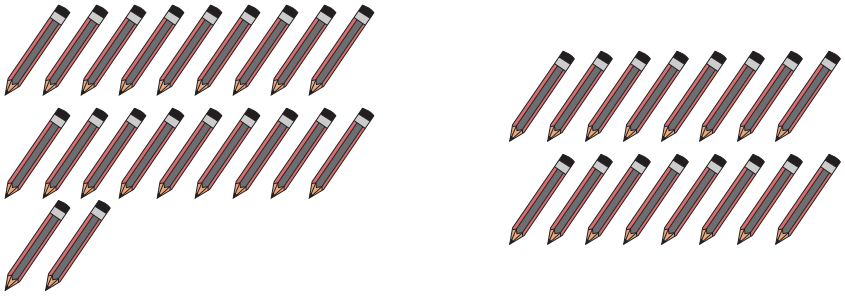

[ ] – [ ] = [ ]

4)

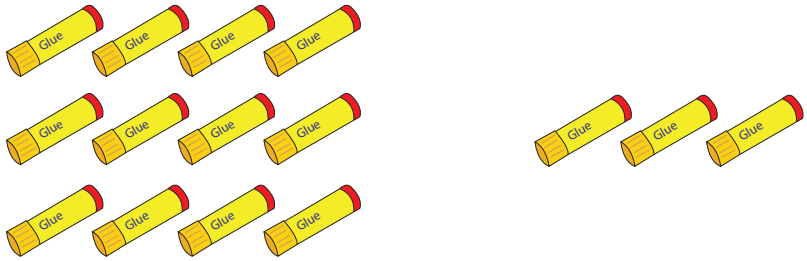

[ ] – [ ] = [ ]

MCQ - Subtraction

Date _____

Each rabbit should pick only one carrot from the basket. Help them to pick the correct carrot.

1)

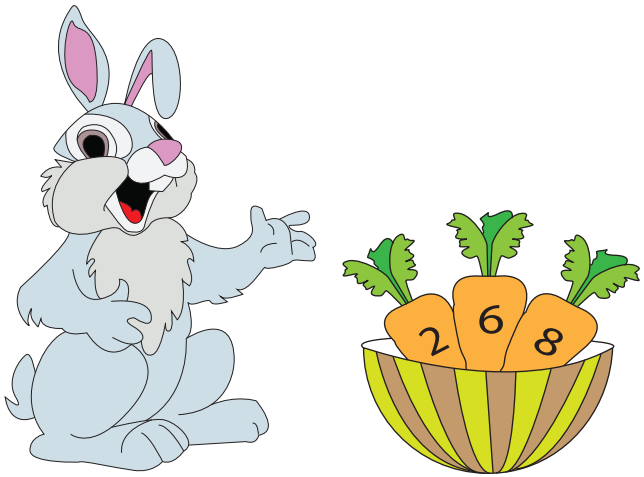

10 – 4 = _____

2)

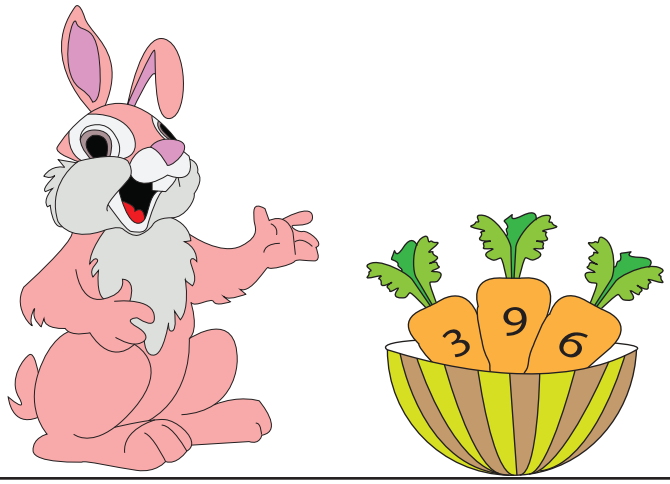

6 – 3 = _____

3)

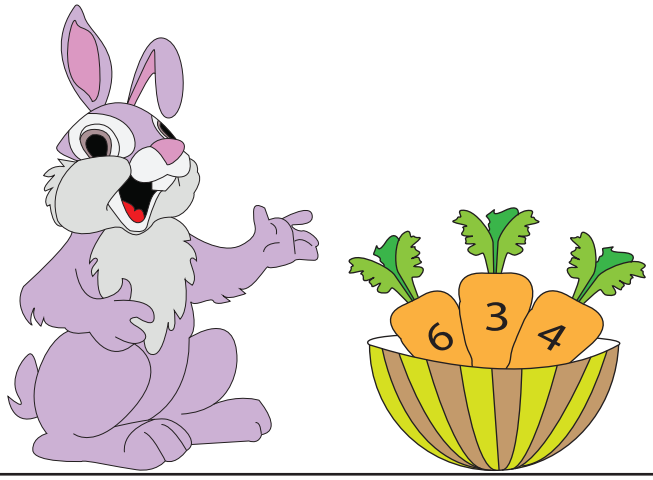

5 – 1 = _____

4)

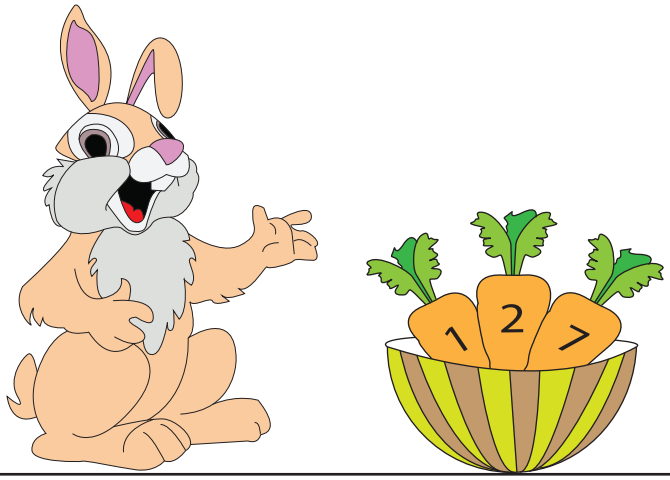

8 – 6 = _____

5)

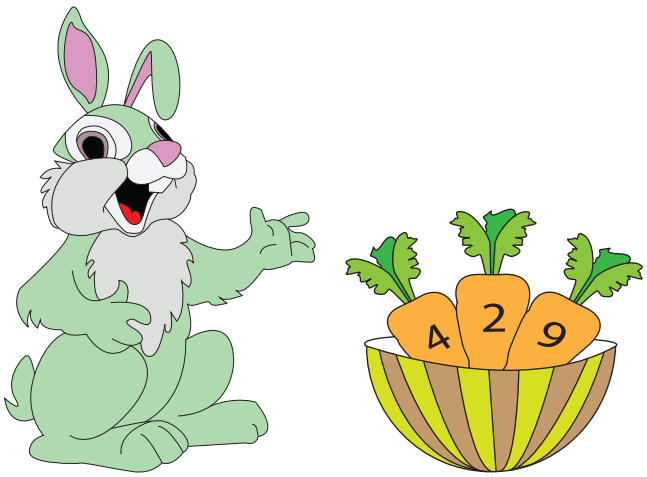

9 – 5 = _____

6)

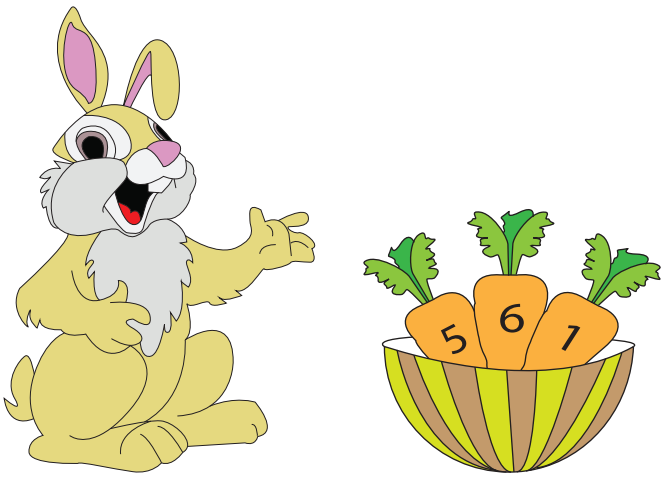

3 – 2 = _____

Date _____

Each seal should pick only one fish from the basket. Help them to pick the correct fish.

1)

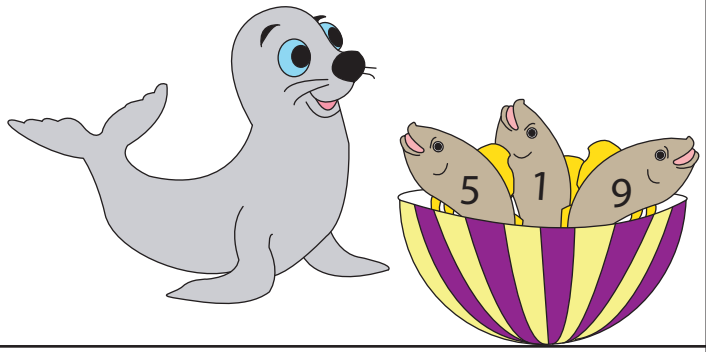

8 – 3 = _____

2)

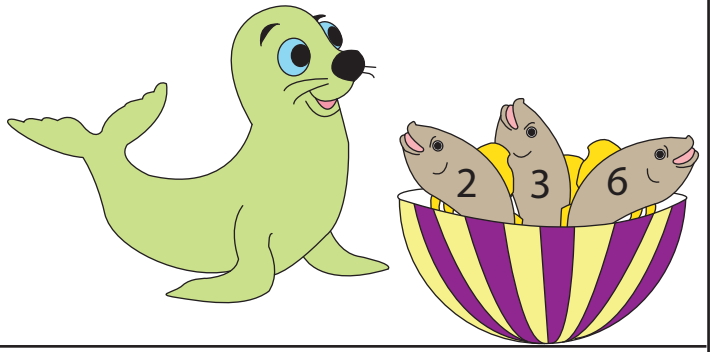

5 – 2 = _____

3)

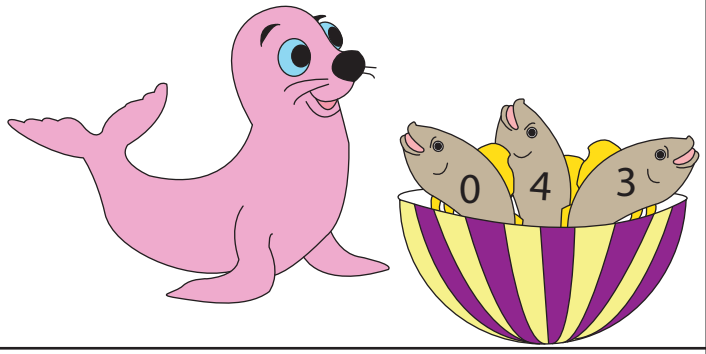

10 – 7 = _____

4)

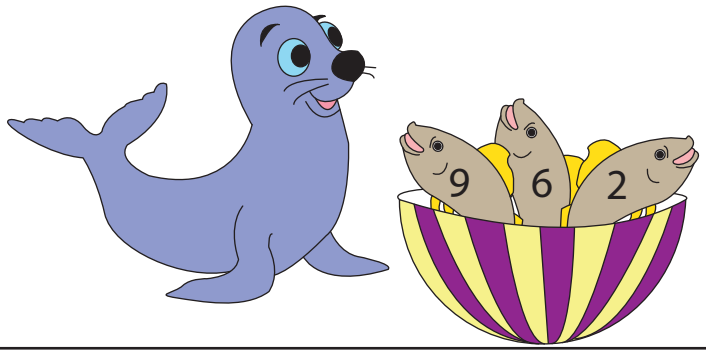

6 – 4 = _____

5)

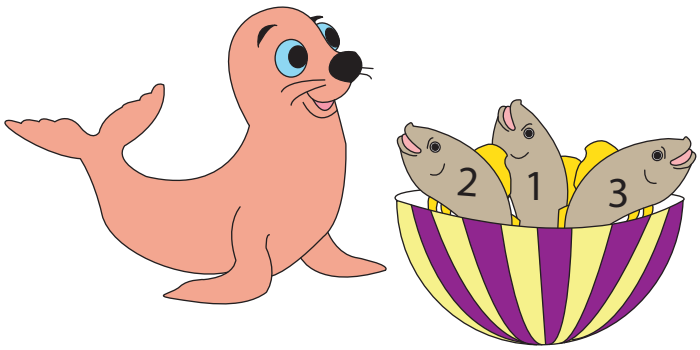

2 – 1 = _____

6)

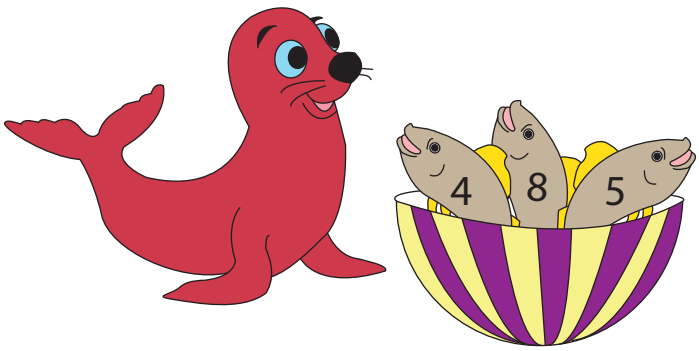

7 – 3 = _____

Subtraction using Cards

Date _____

1) 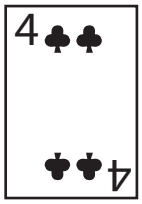 – 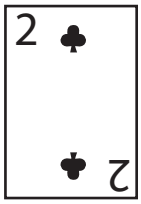 = ☐

2) 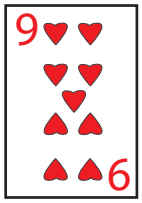 – 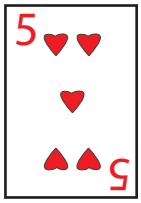 = ☐

3) 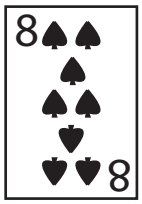 – 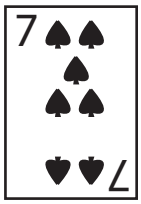 = ☐

4) 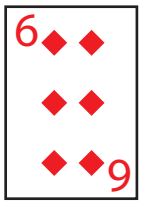 – 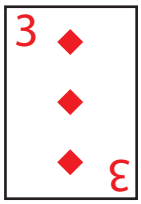 = ☐

5) 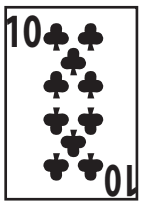 – 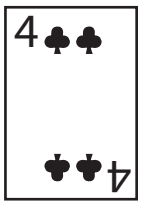 = ☐

Date _____

1) 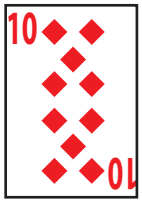 – 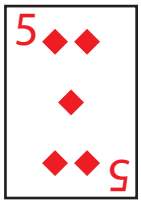 = ☐

2) 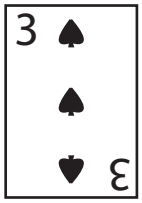 – 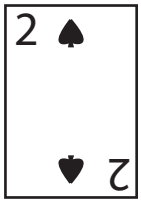 = ☐

3) 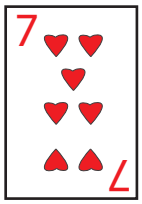 – 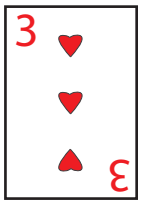 = ☐

4) 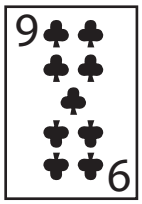 – 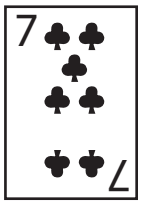 = ☐

5) 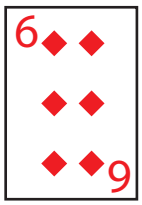 – 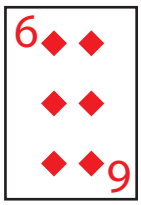 = ☐

Date _____

Count the shapes and find the difference.

1)

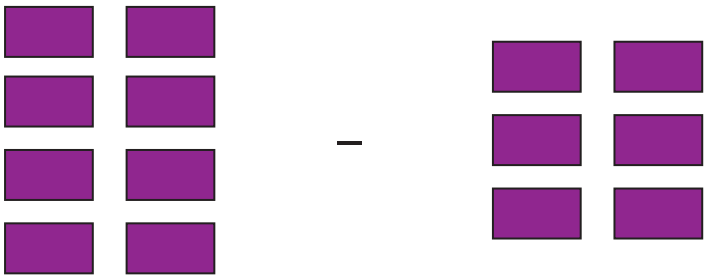

– = ☐

2)

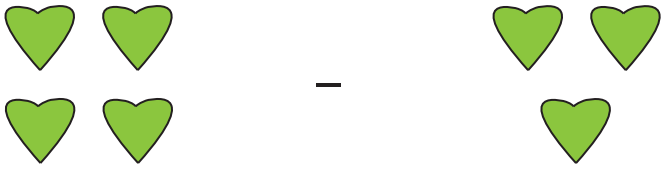

– = ☐

3)

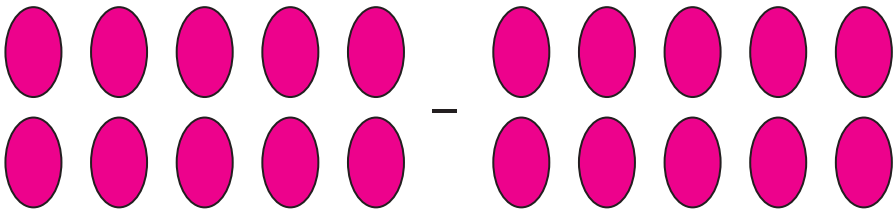

– = ☐

4)

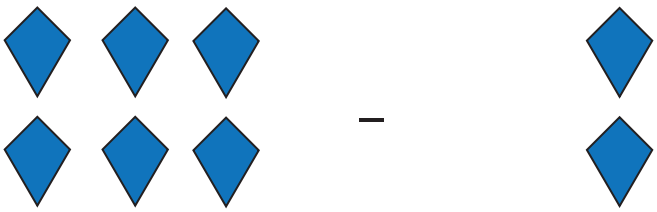

– = ☐

5)

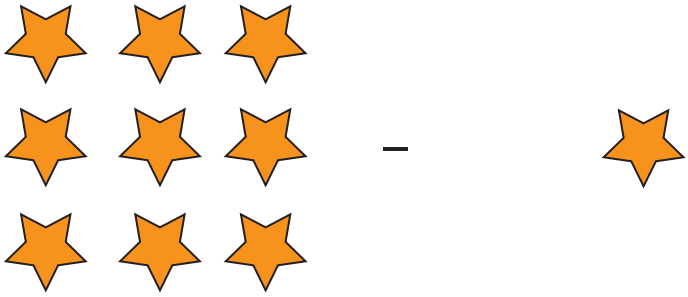

– = ☐

Subtraction using Shapes

Name _____
Date _____
Score _____

SS:III:12

Count the shapes and find the difference.

1)

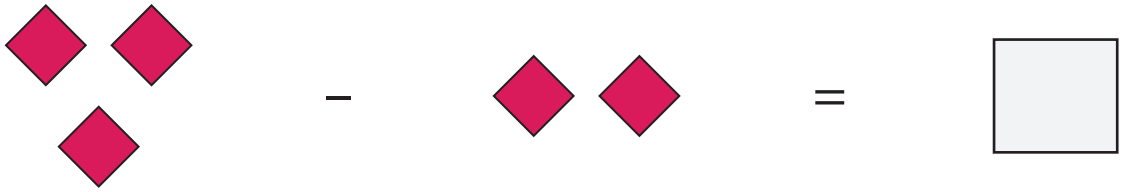

2)

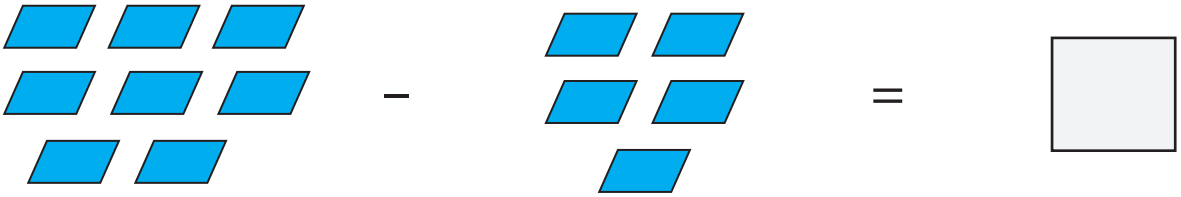

3)

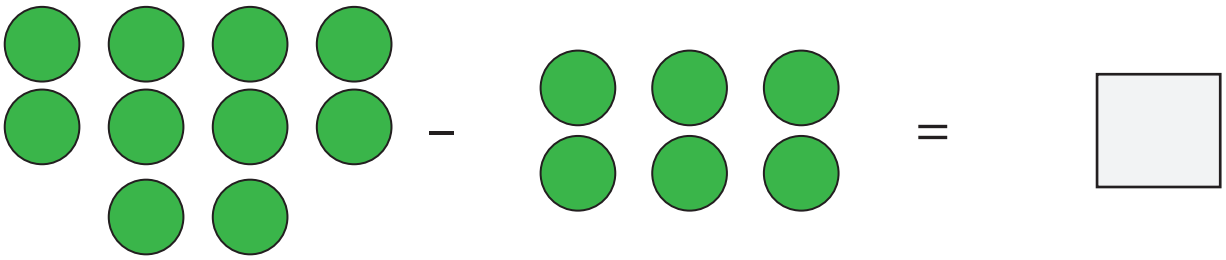

4)

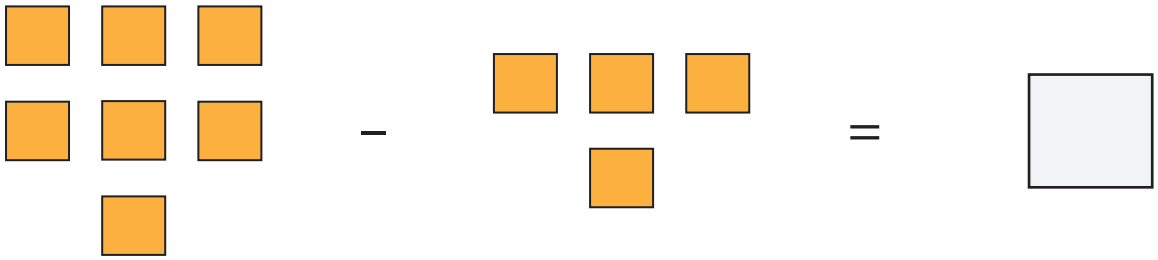

5)

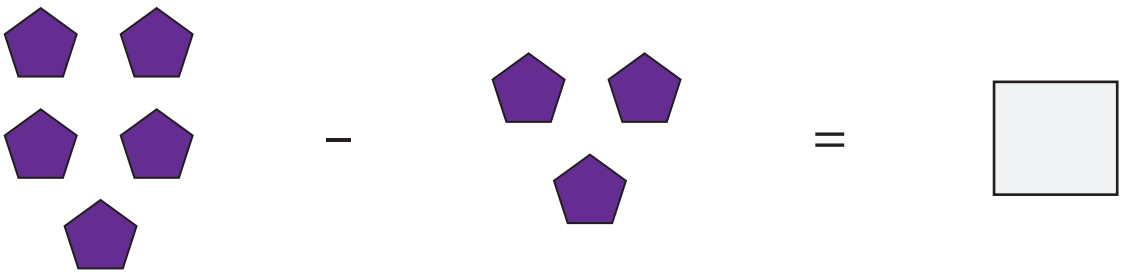

www.mathfunworksheets.com

Date _____

Count the shapes, write the count on the boxes given below and subtract .

1)

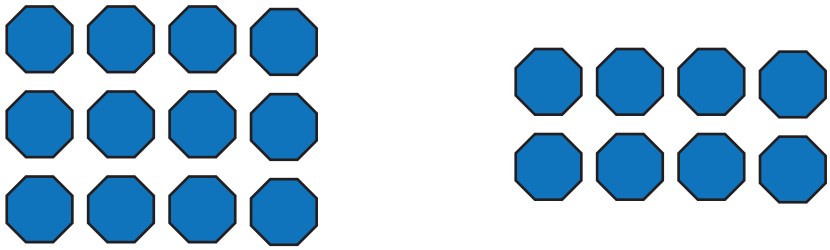

_ _ =

2)

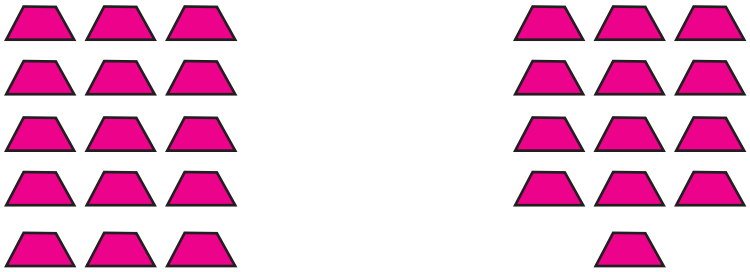

_ _ =

3)

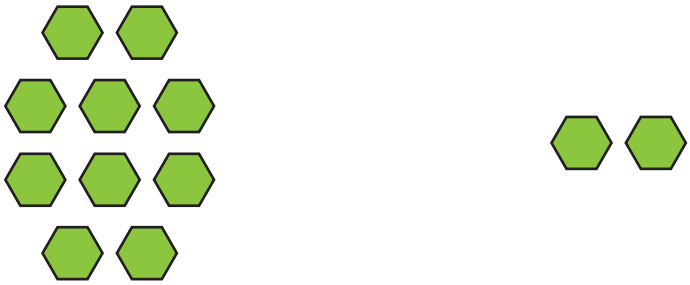

_ _ =

4)

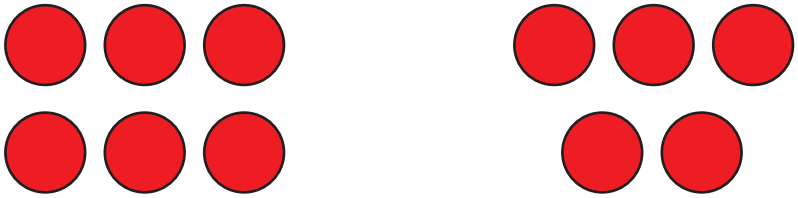

_ _ =

Date _____

Count the shapes, write the count on the boxes given below and subtract .

1)

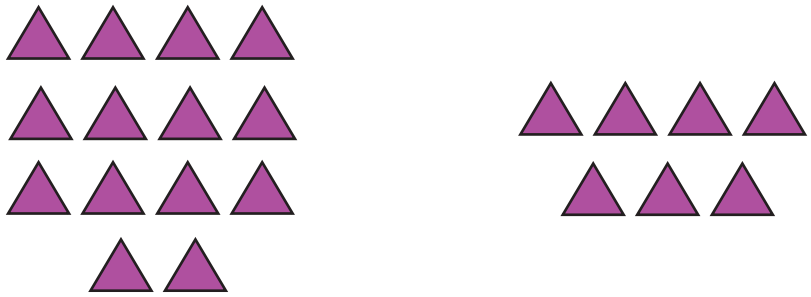

_ _ =

2)

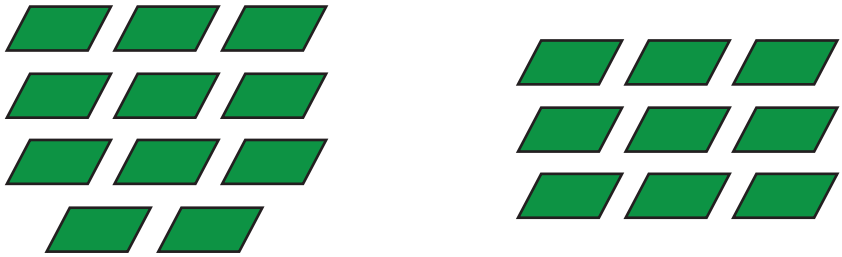

_ _ =

3)

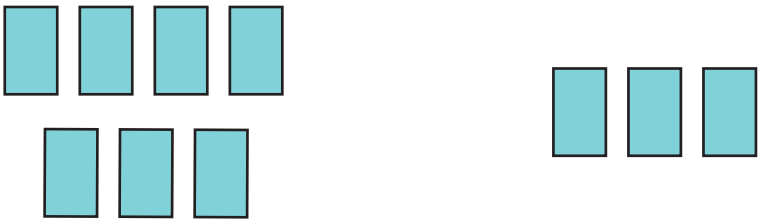

_ _ =

4)

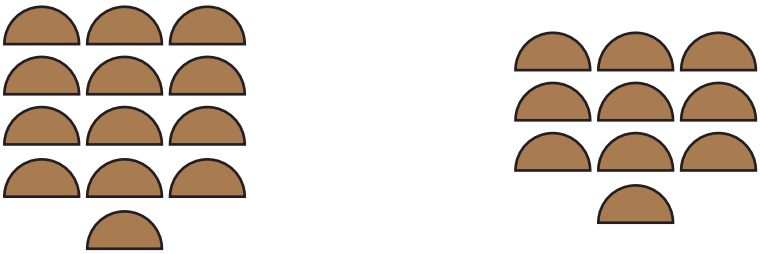

_ _ =

www.mathfunworksheets.com