KINDERGARTEN

PICTURE ADDITION

WORKBOOK 1

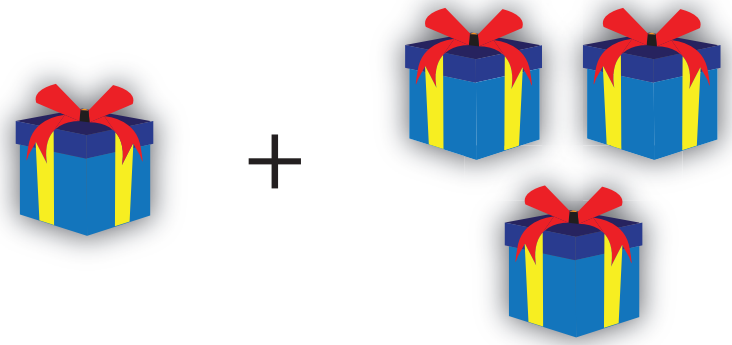

+ = 4

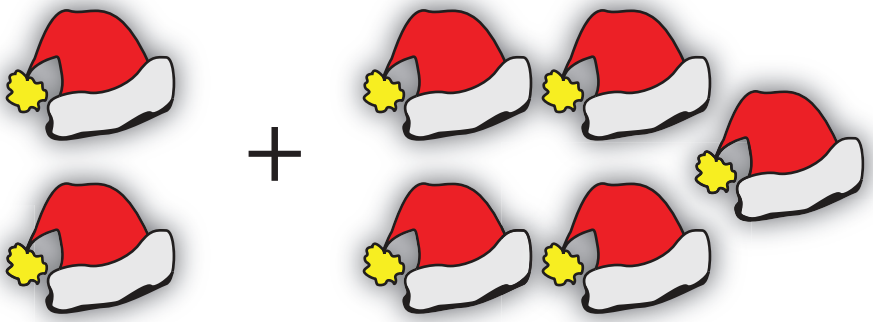

+ = 7

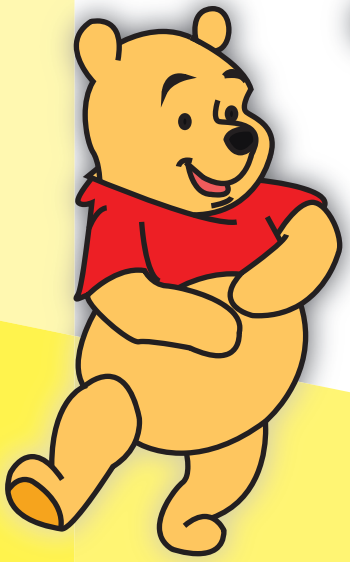

Picture Addition

Date _____

Count and add the pictures.

1) 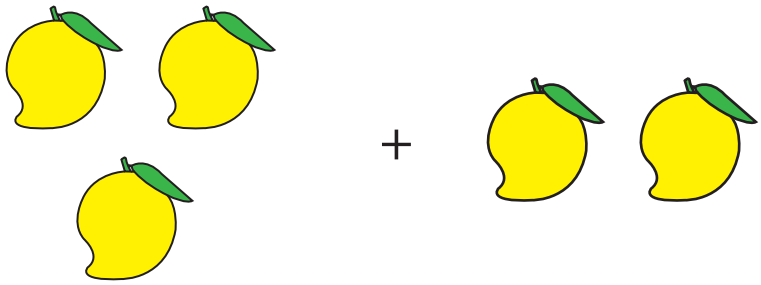 + = ☐

2) 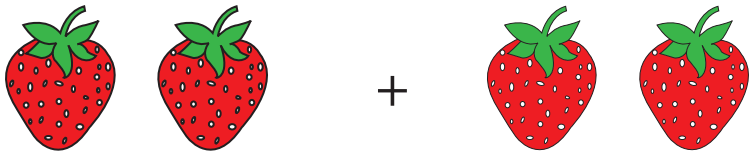 + = ☐

3) 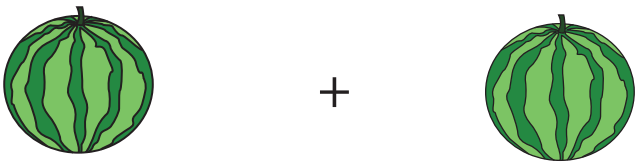 + = ☐

4) 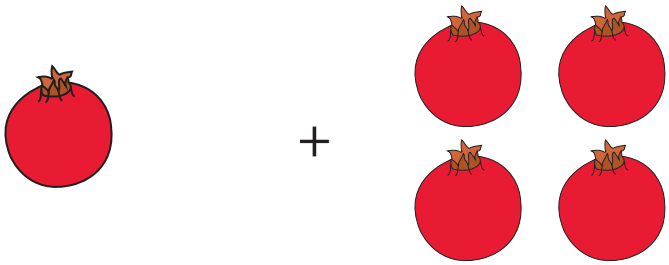 + = ☐

5) 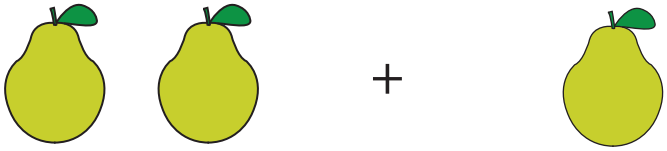 + = ☐

Date _____

Count and add the pictures.

1)

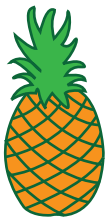 + 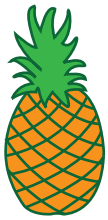 = ☐

2)

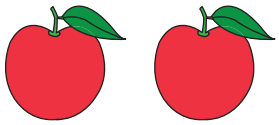 + 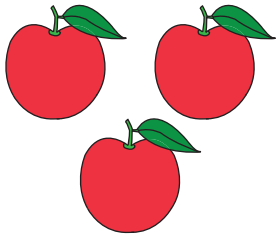 = ☐

3)

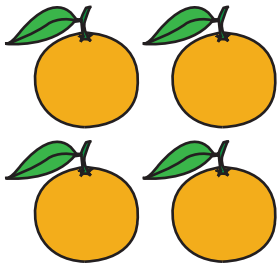 + 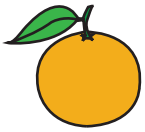 = ☐

4)

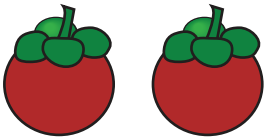 + 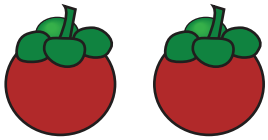 = ☐

5)

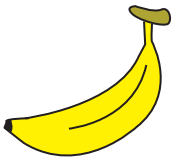 + 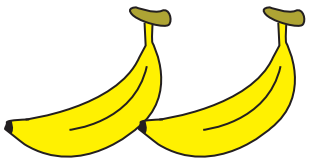 = ☐

Date _____

Count and add the pictures.

1) 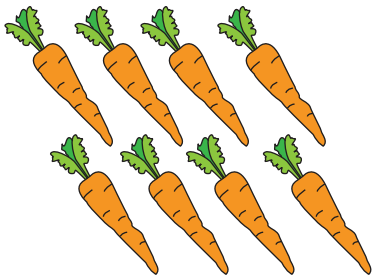 + 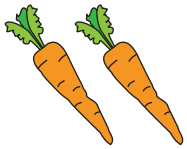 = ☐

2) 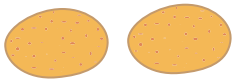 + 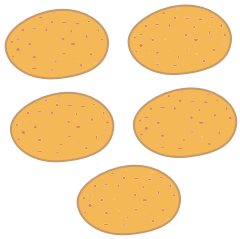 = ☐

3) 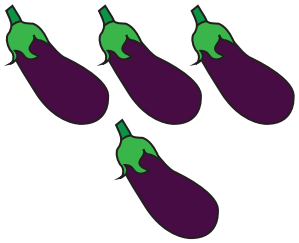 + 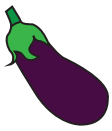 = ☐

4) 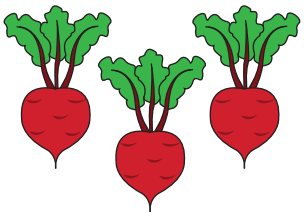 + 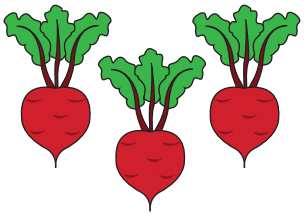 = ☐

5) 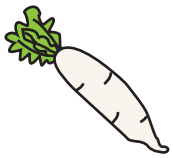 + 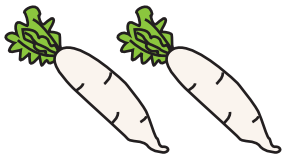 = ☐

Date _____

Count and add the pictures.

1)

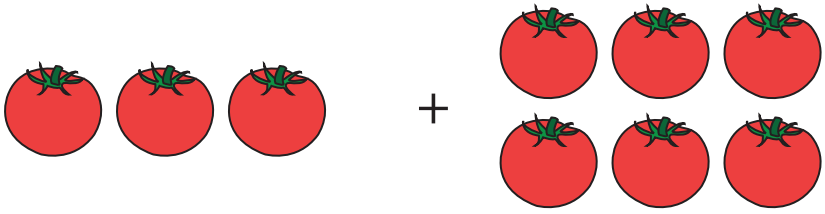

+ = ☐

2)

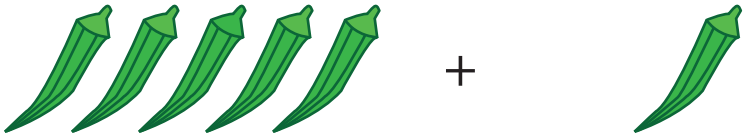

+ = ☐

3)

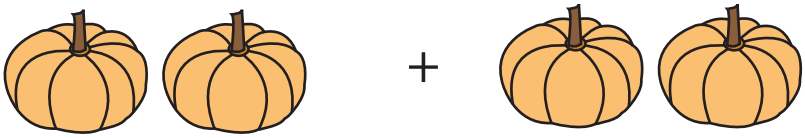

+ = ☐

4)

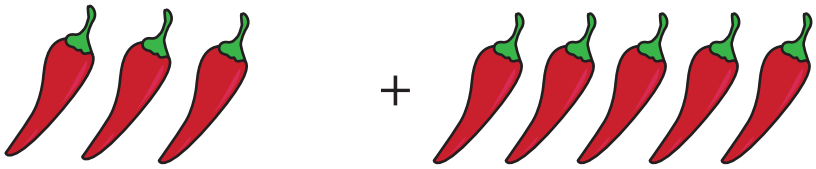

+ = ☐

5)

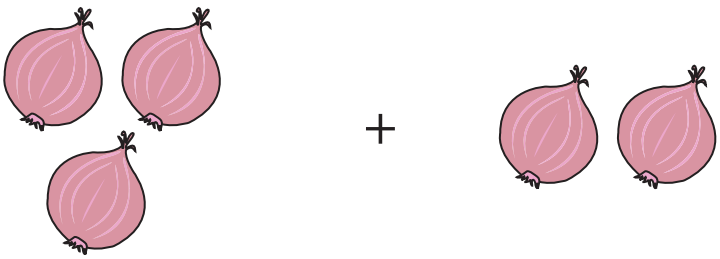

+ = ☐

Date _____

Count the pictures, write them down and sum up.

1)

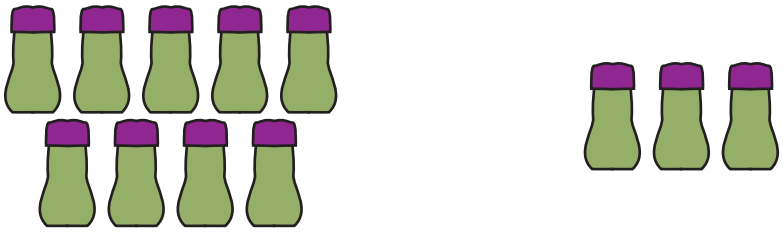

☐ + ☐ = ☐

2)

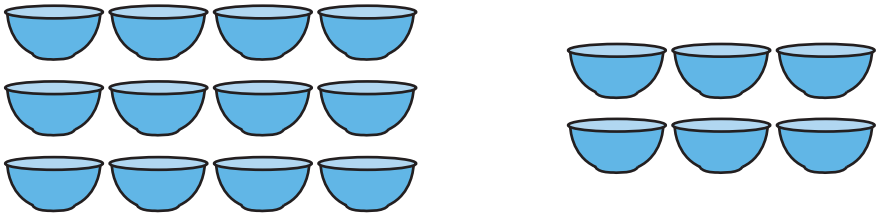

☐ + ☐ = ☐

3)

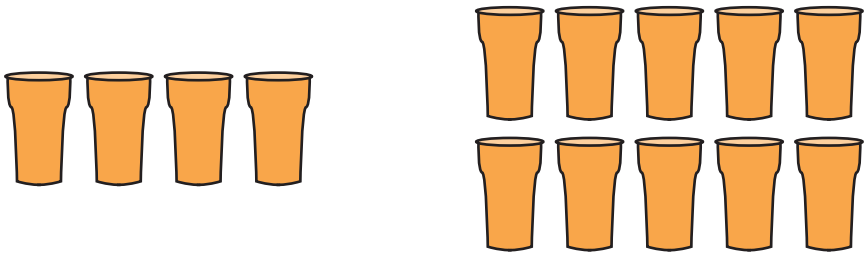

☐ + ☐ = ☐

4)

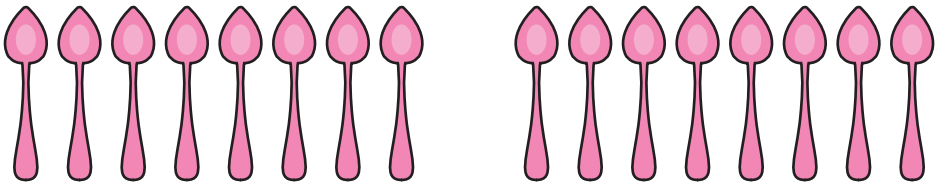

☐ + ☐ = ☐

Date _____

Count the pictures, write them down and sum up.

1)

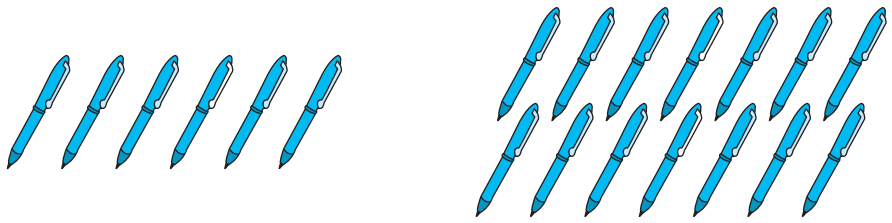

☐ + ☐ = ☐

2)

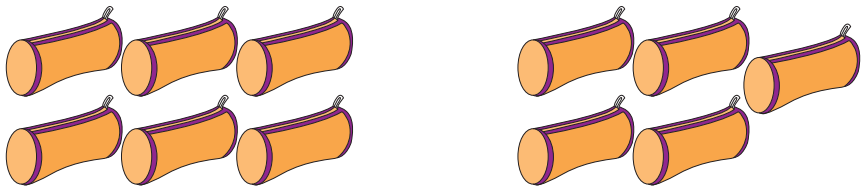

☐ + ☐ = ☐

3)

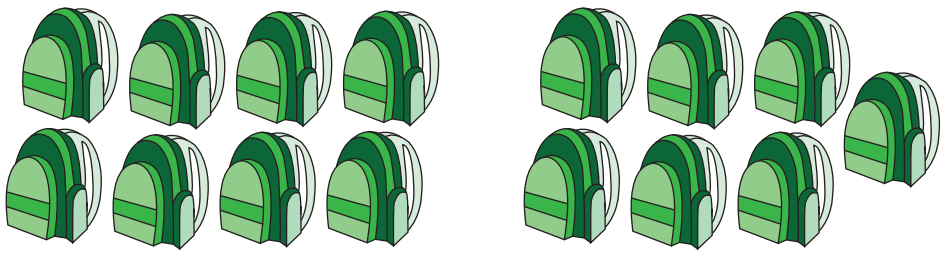

☐ + ☐ = ☐

4)

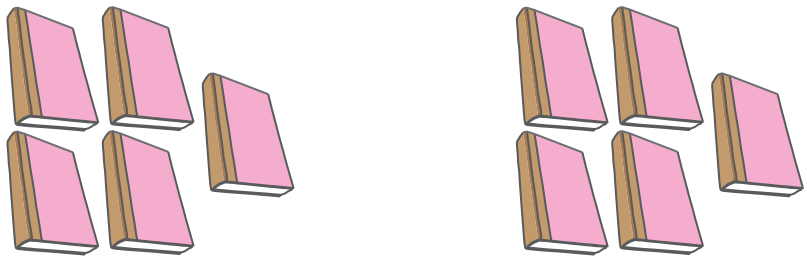

☐ + ☐ = ☐

Dice Addition

Date _____

Count the dots on each die and add them.

1) 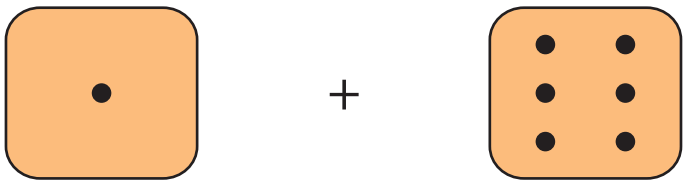 = 7

2) 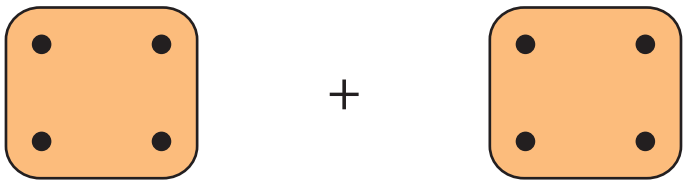 = ☐

3) 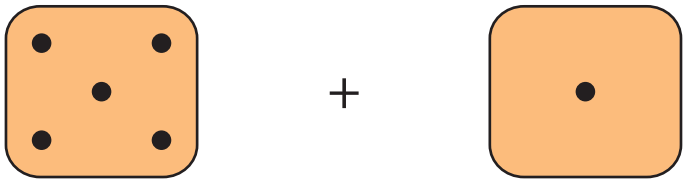 = ☐

4) 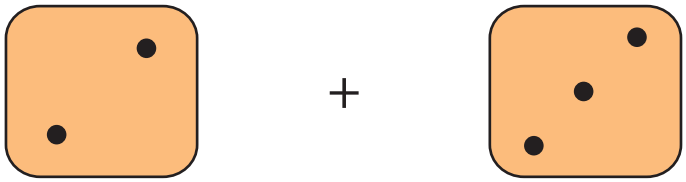 = ☐

5) 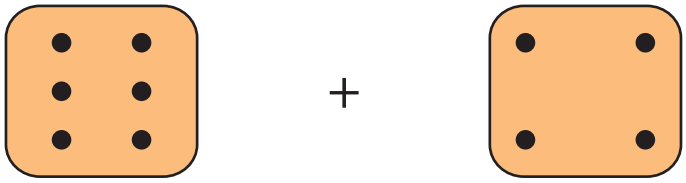 = ☐

6) 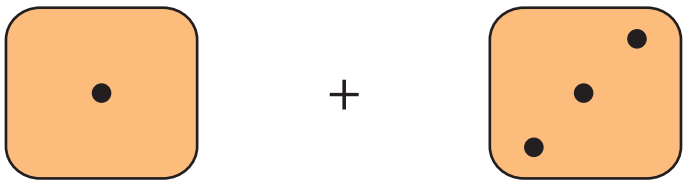 = ☐

Date _____

Count the dots on each die and add them.

1) 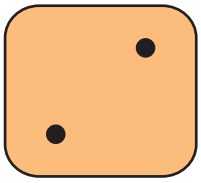 + 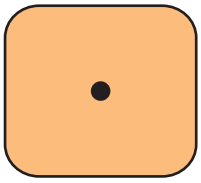 = **3**

2) 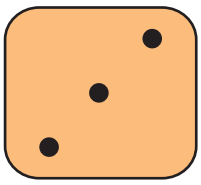 + 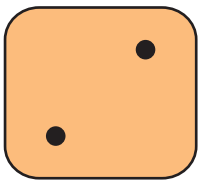 = ☐

3) 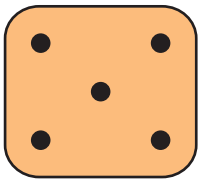 + 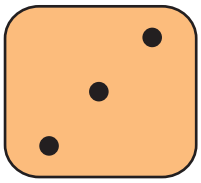 = ☐

4) 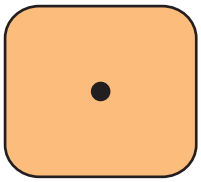 + 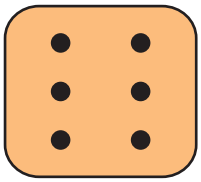 = ☐

5) 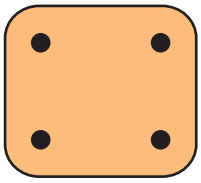 + 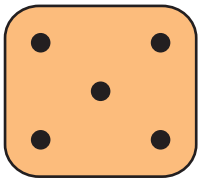 = ☐

6) 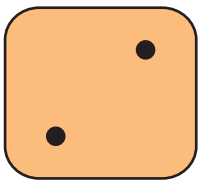 + 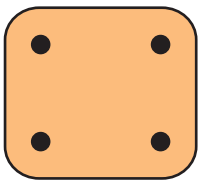 = ☐

Date _____

Count the dots on each die, write them down and sum up.

1) 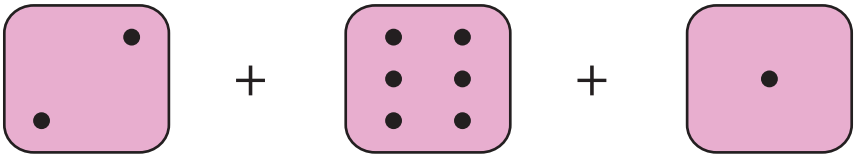

2 + 6 + 1 = 9

2) 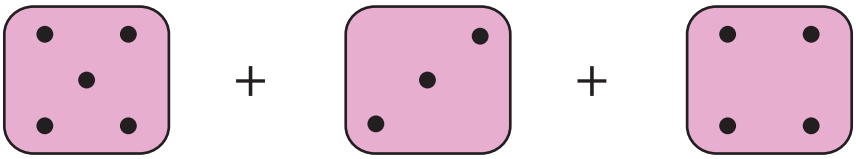

_____ + _____ + _____ = _____

3) 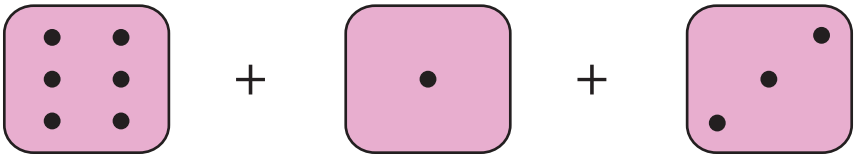

_____ + _____ + _____ = _____

4) 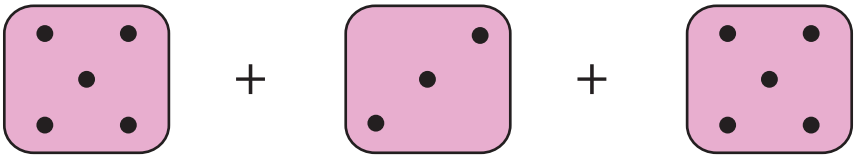

_____ + _____ + _____ = _____

5) 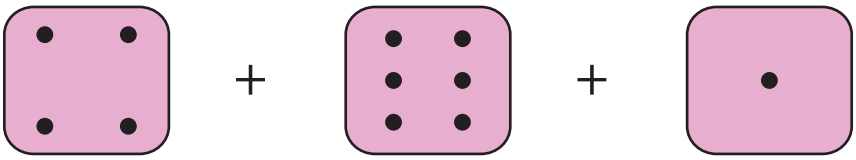

_____ + _____ + _____ = _____

Date _____

Count the dots on each die, write them down and sum up.

1) 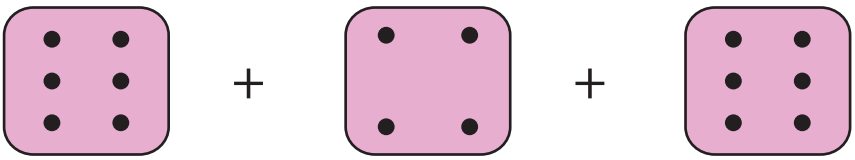 + +

6 + 4 + 6 = 16

2) 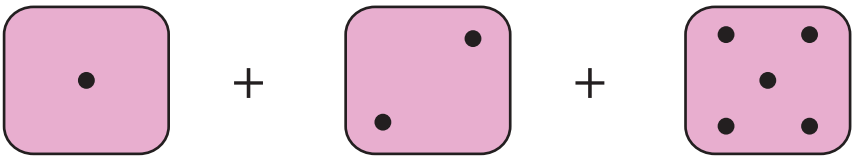 + +

_____ + _____ + _____ = _____

3) 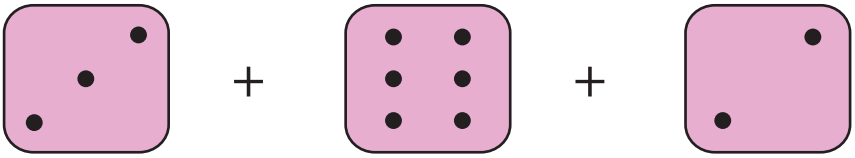 + +

_____ + _____ + _____ = _____

4) 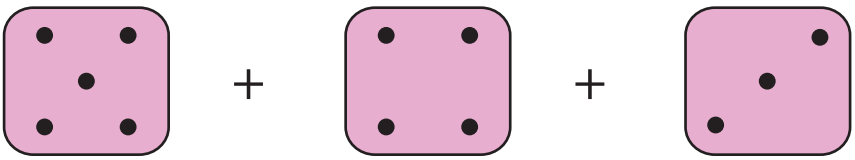 + +

_____ + _____ + _____ = _____

5) 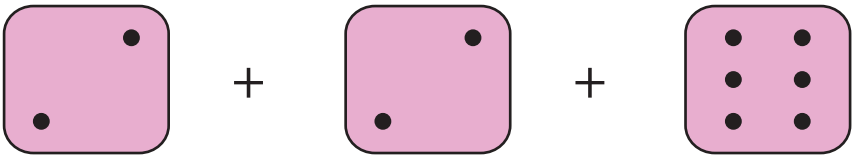 + +

_____ + _____ + _____ = _____

Card Addition

Date _____

Count the numbers written on each card and fill the boxes.

1) 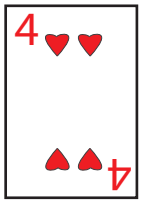 + 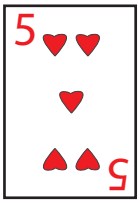 = **9**

2) 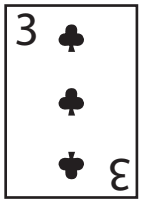 + 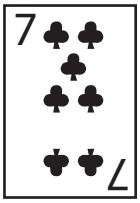 = ☐

3) 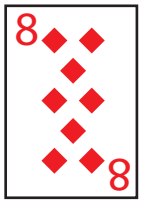 + 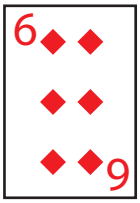 = ☐

4) 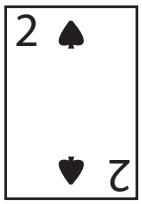 + 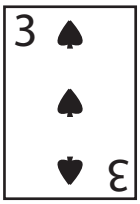 = ☐

5) 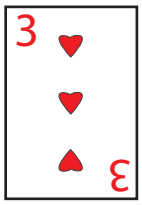 + 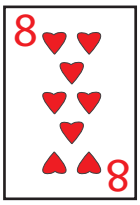 = ☐

Date _____

Count the numbers written on each card and fill the boxes.

1) 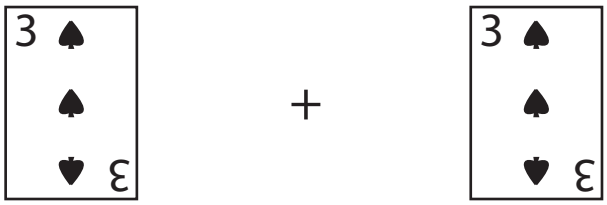 + = **6**

2) 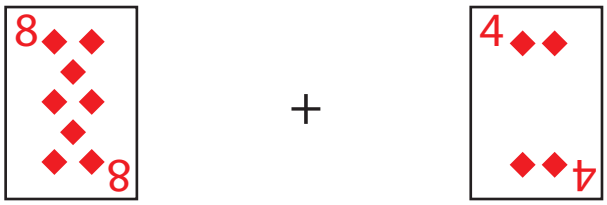 + = ☐

3) 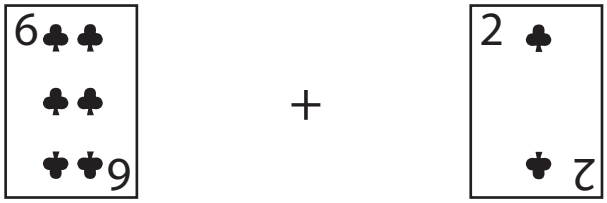 + = ☐

4) 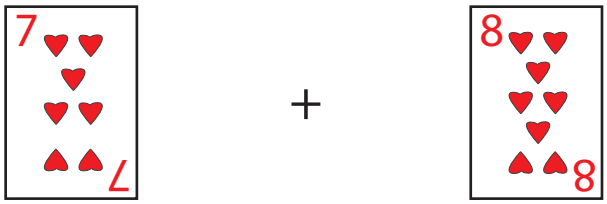 + = ☐

5) 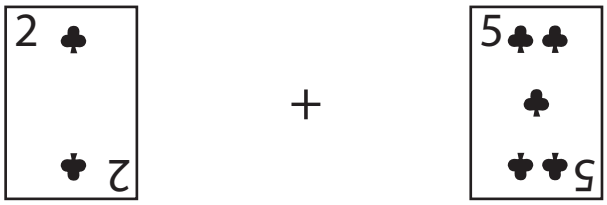 + = ☐

www.mathfunworksheets.com

Date _____

Count the shapes.

1)

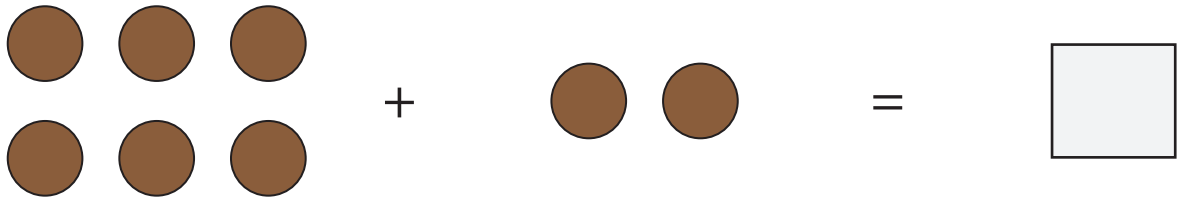

2)

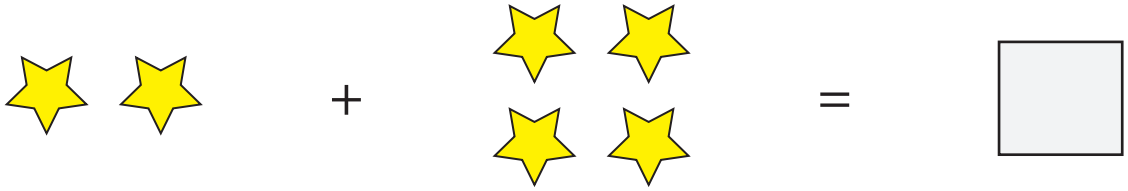

3)

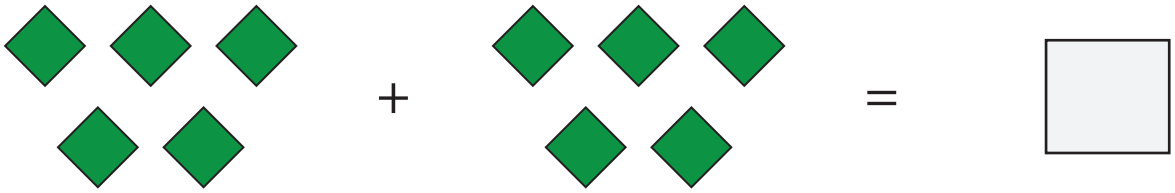

4)

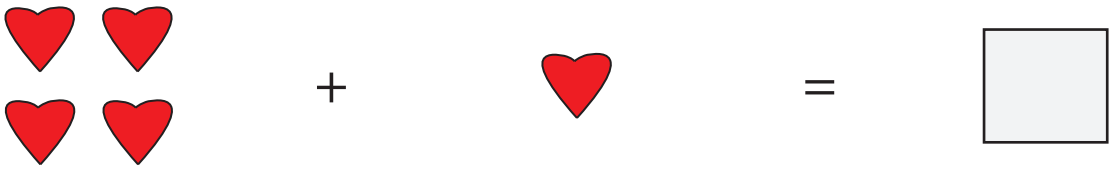

5)

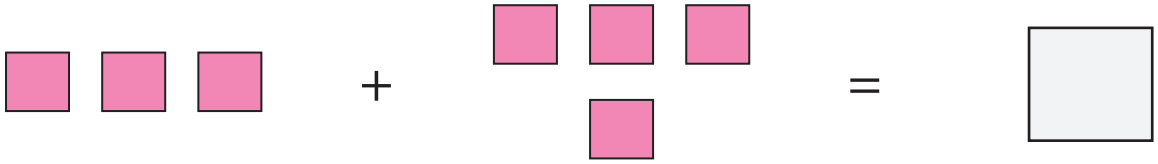

Date _____

Count and add the shapes.

1)

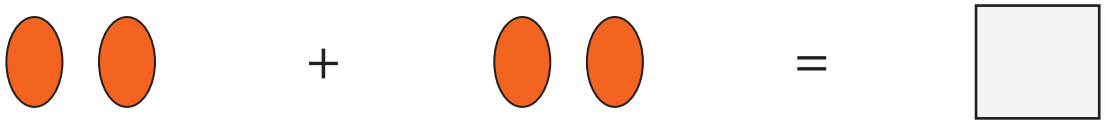

2)

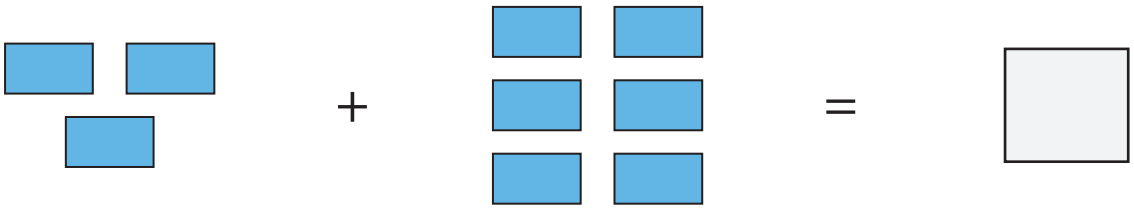

3)

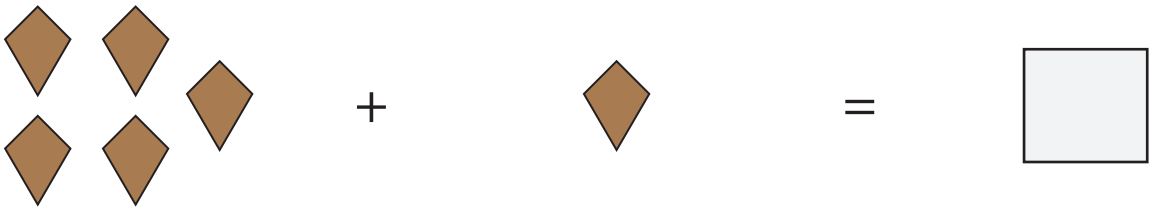

4)

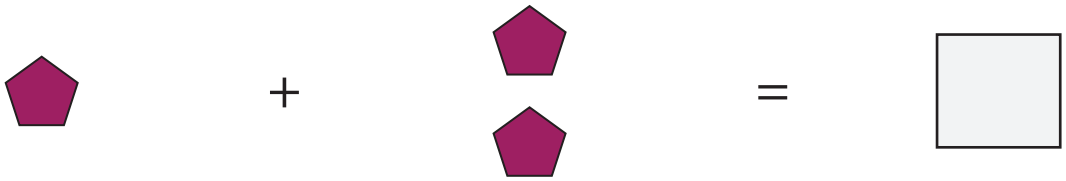

5)

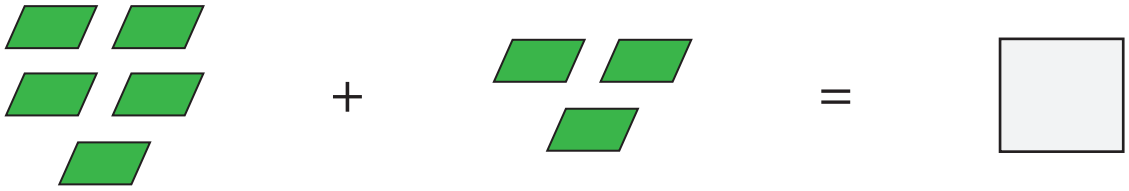

Date _____

Count and add the shapes.

1)

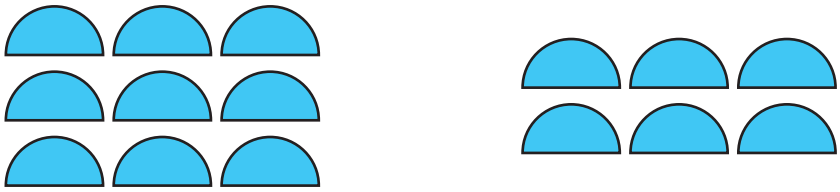

☐ + ☐ = ☐

2)

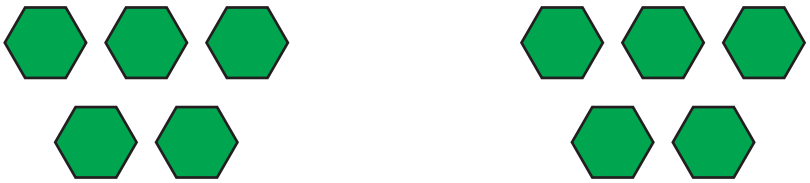

☐ + ☐ = ☐

3)

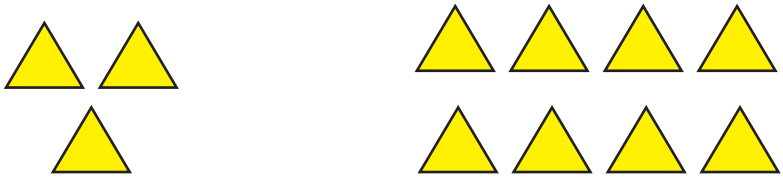

☐ + ☐ = ☐

4)

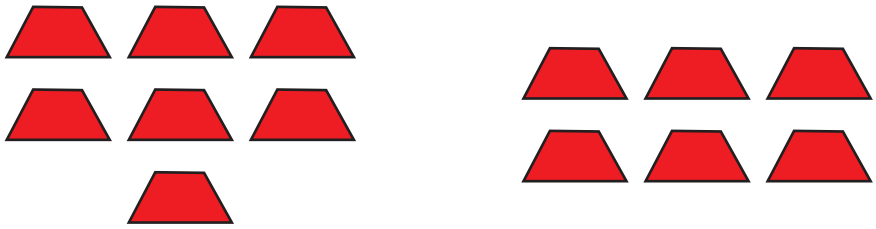

☐ + ☐ = ☐

Date _____

Count and add the shapes.

1)

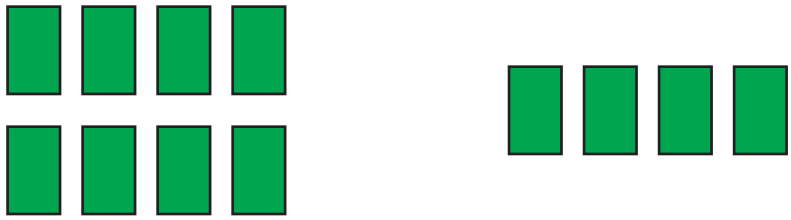

☐ + ☐ = ☐

2)

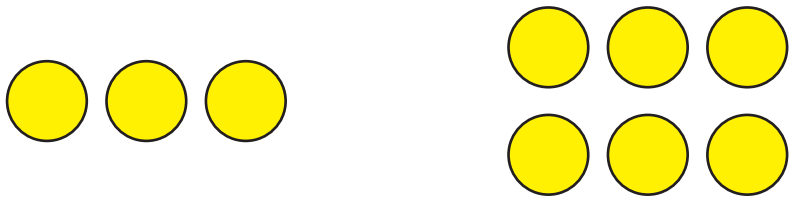

☐ + ☐ = ☐

3)

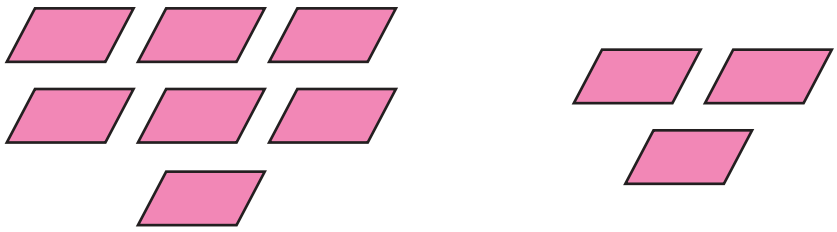

☐ + ☐ = ☐

4)

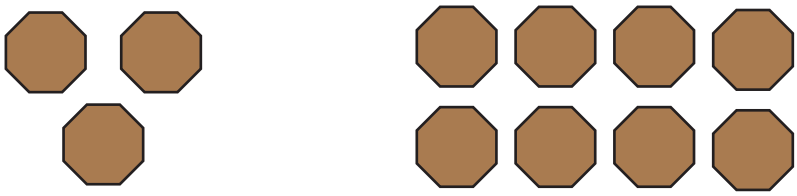

☐ + ☐ = ☐