KINDERGARTEN

DATA HANDLING

WORKBOOK 3

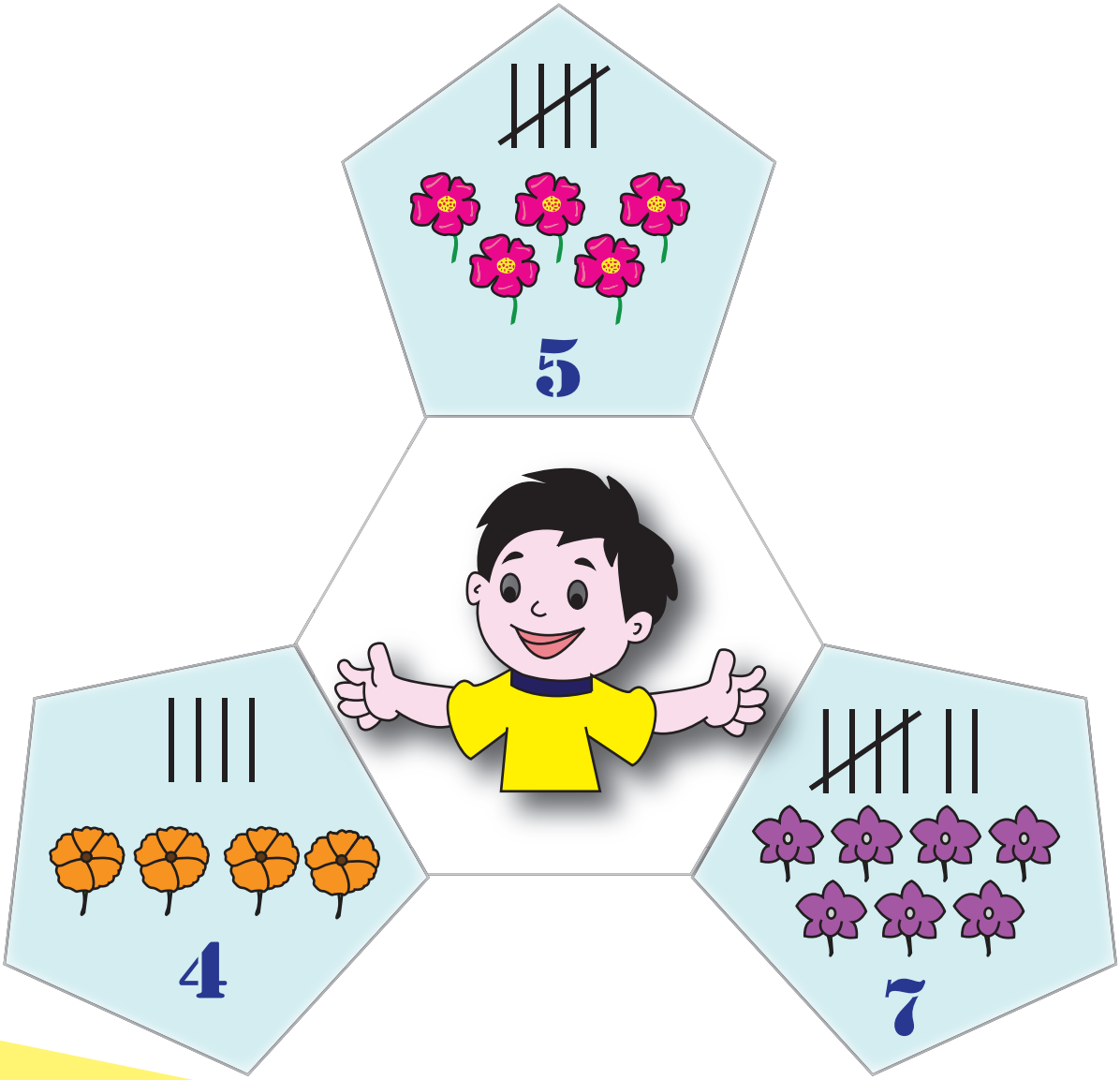

TALLY MARKS - CHART

Date _____

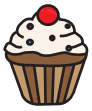	1	|
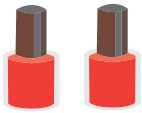	2	| |
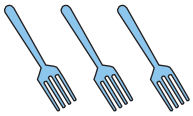	3	| | |
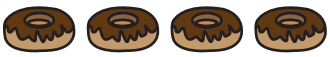	4	| | | |
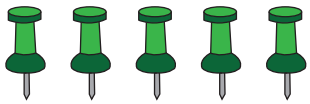	5	~~| | | |~~
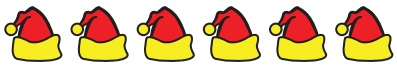	6	~~| | | |~~ |
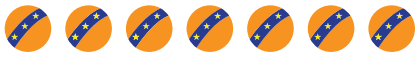	7	~~| | | |~~ | |
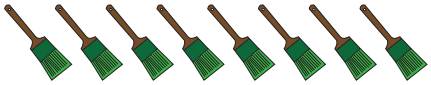	8	~~| | | |~~ | | |
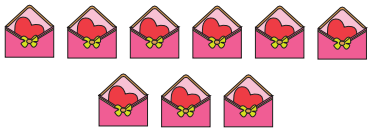	9	~~| | | |~~ | | | |
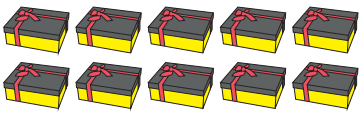	10	~~| | | |~~ ~~| | | |~~

www.mathfunworksheets.com

TALLY - COUNTING OBJECTS

Date _____

Count the number of objects and represent them using tally marks. Write the equivalent numbers.

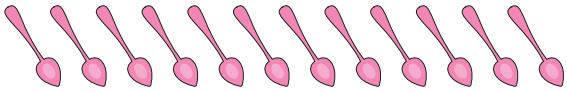		
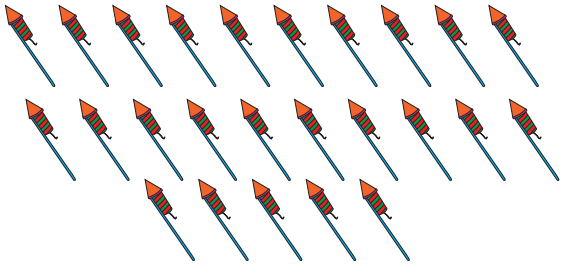		
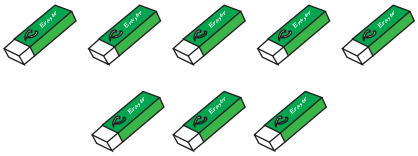		
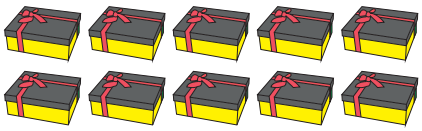		
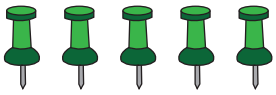		
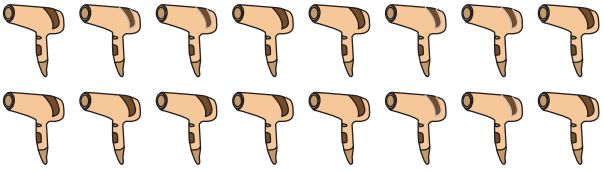		

www.mathfunworksheets.com

Date _____

Count the number of objects and represent them using tally marks. Write the equivalent numbers.

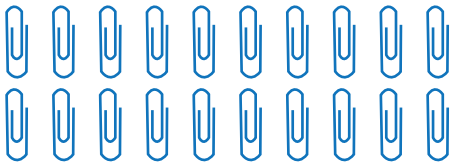		
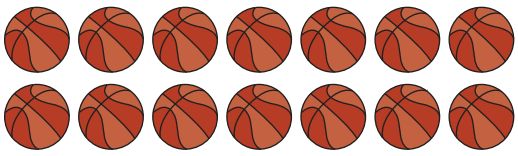		
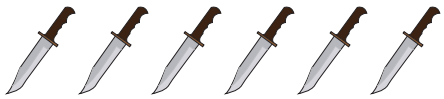		
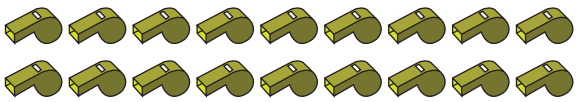		
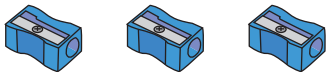		
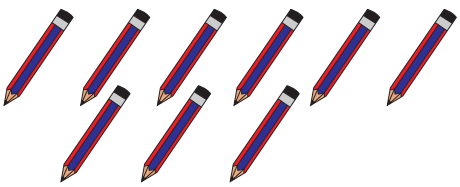		

Date _____

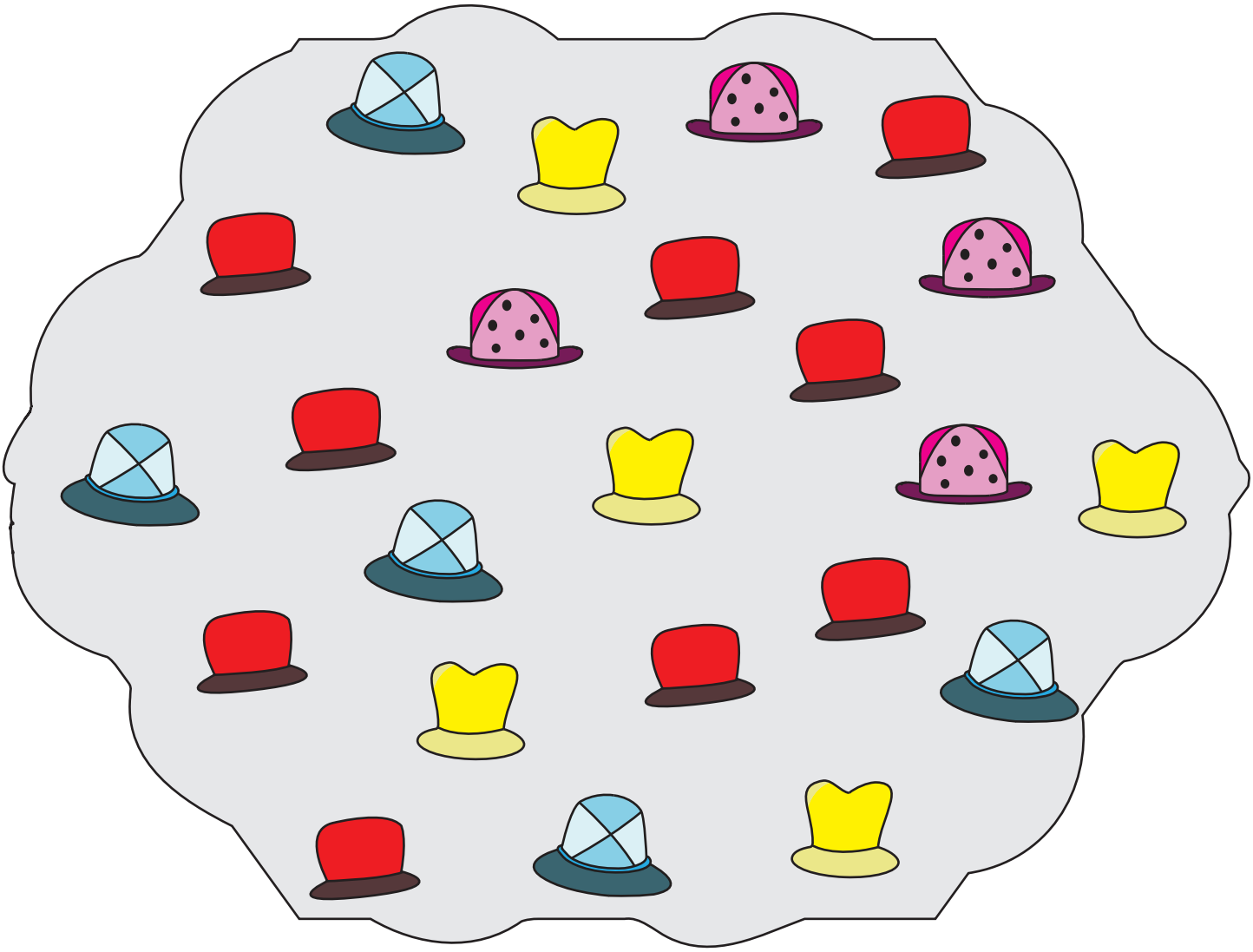

Count the number of hats in each kind, write the count and represent using tally marks.

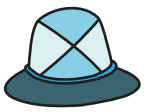		
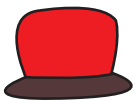		
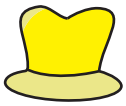		
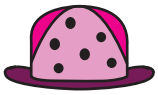		

Date _____

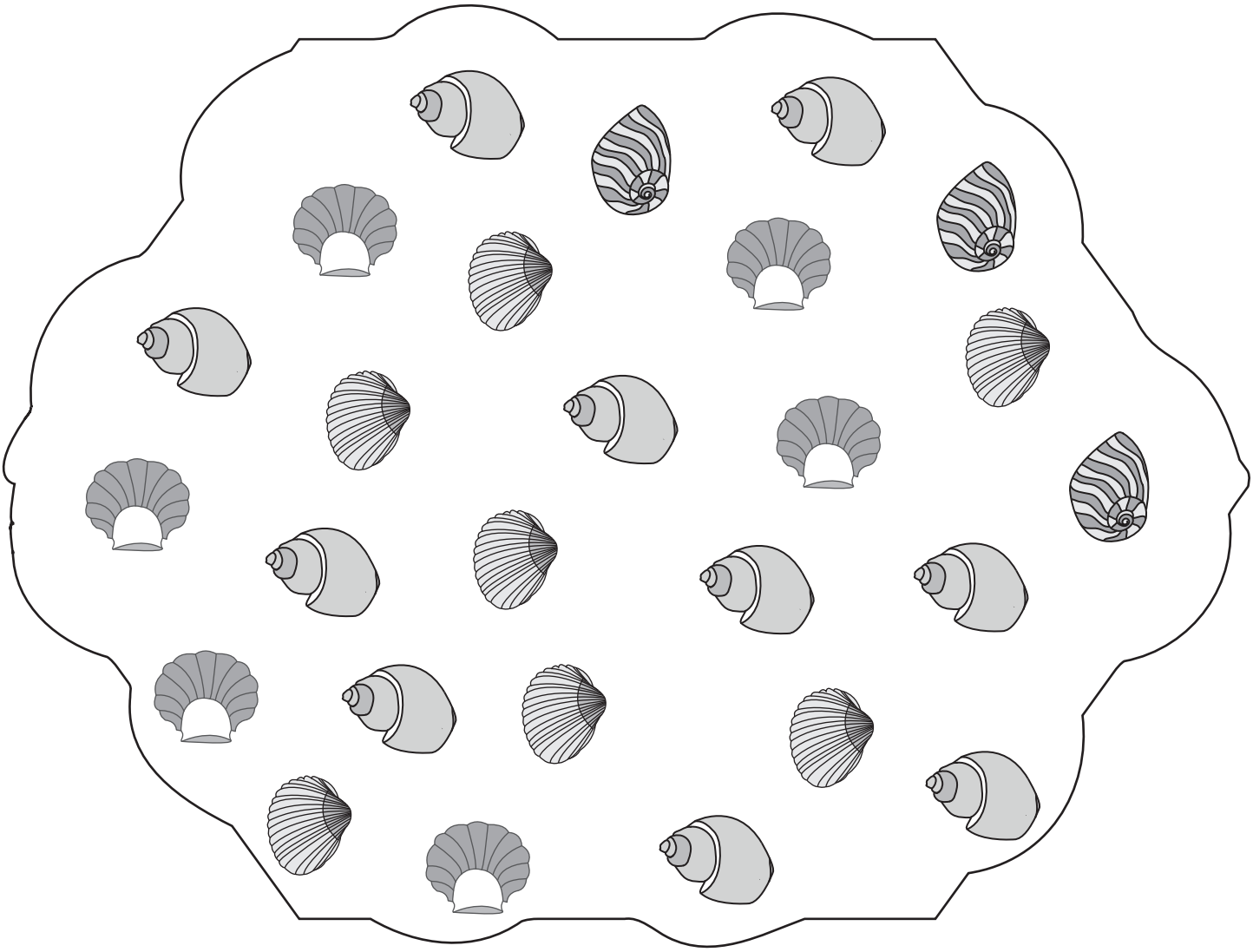

Count the number of shells in each kind, write the count and represent using tally marks.

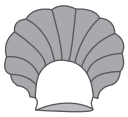		
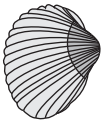		
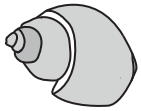		
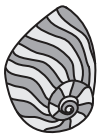		

Date _____

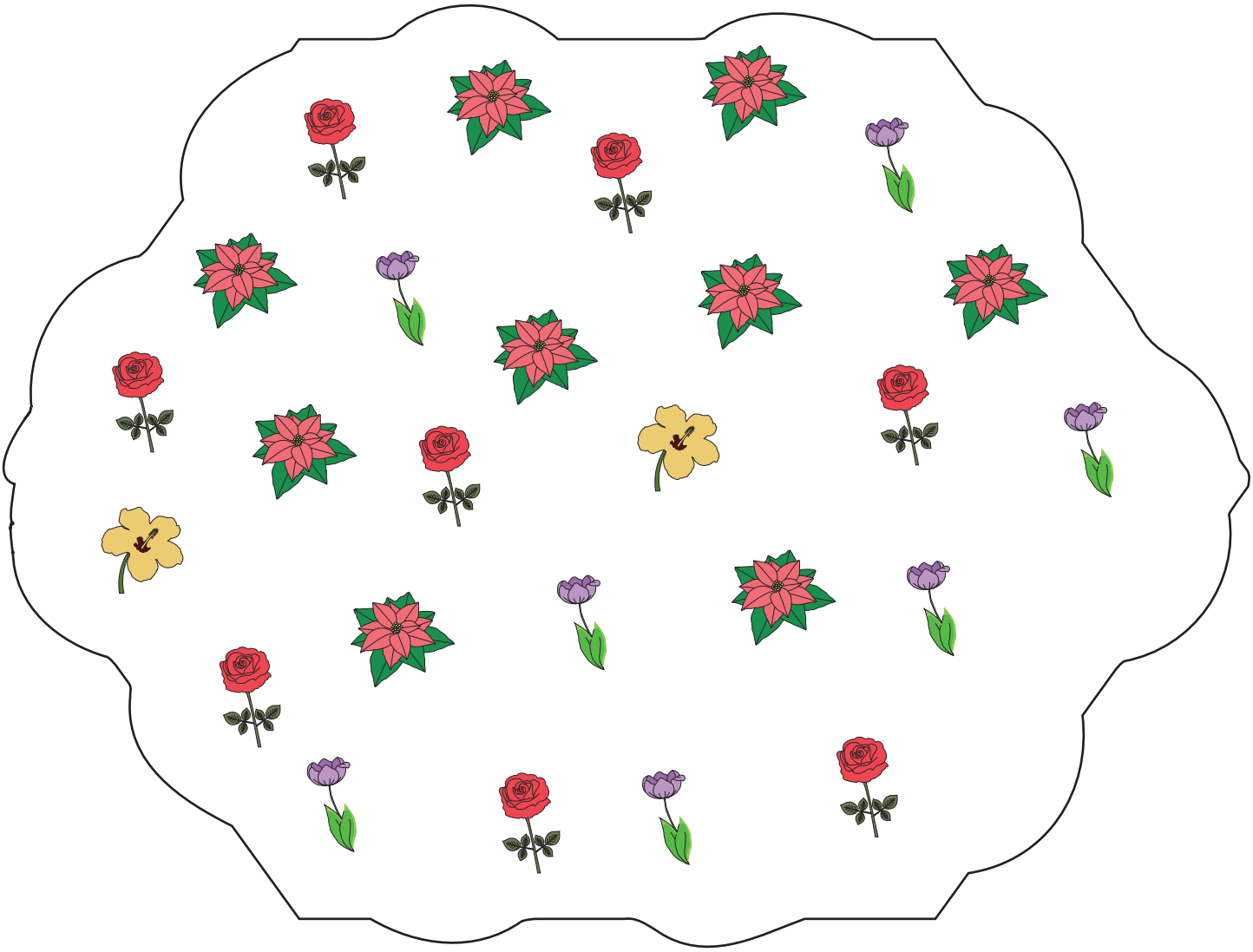

Count the number of flowers in each kind, write the count and represent using tally marks.

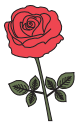		
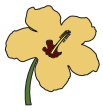		
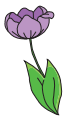		
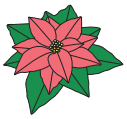		

Date _____

Count and draw the tally marks. Also circle the equivalent number from the choices shown below.

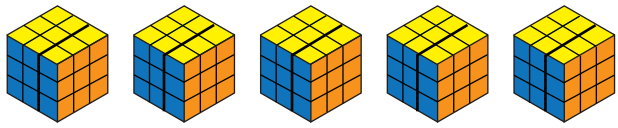

1 2 3 4 5

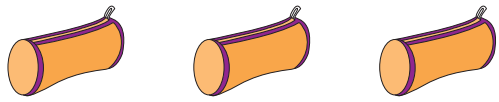

1 2 3 4 5

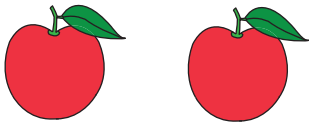

1 2 3 4 5

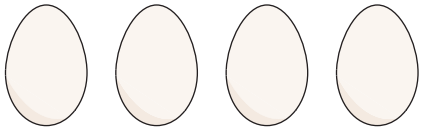

1 2 3 4 5

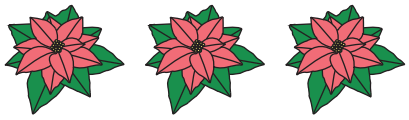

1 2 3 4 5

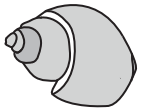

1 2 3 4 5

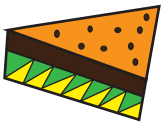

1 2 3 4 5

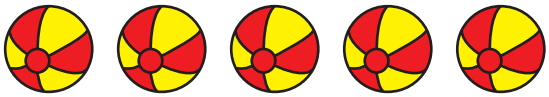

1 2 3 4 5

Date _____

Count and draw the tally marks. Also circle the equivalent number from the choices shown below.

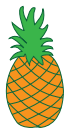

1 2 3 4 5

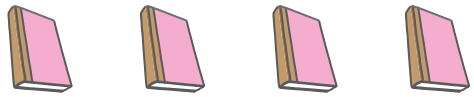

1 2 3 4 5

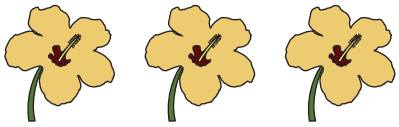

1 2 3 4 5

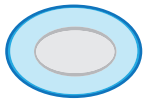

1 2 3 4 5

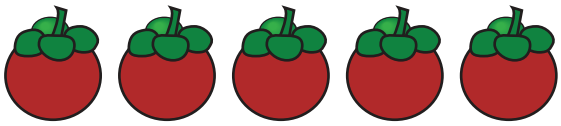

1 2 3 4 5

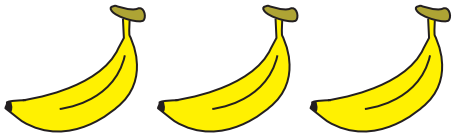

1 2 3 4 5

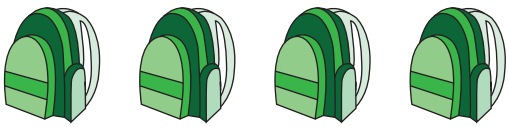

1 2 3 4 5

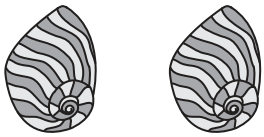

1 2 3 4 5

www.mathfunworksheets.com

Date _____

Count and draw the tally marks. Also circle the equivalent number from the choices shown below.

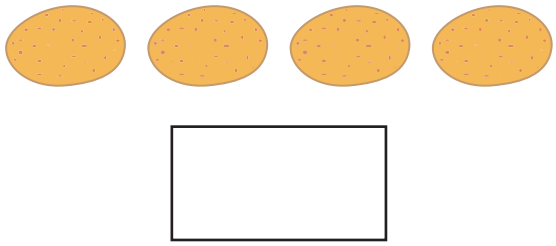

1 2 3 4 5

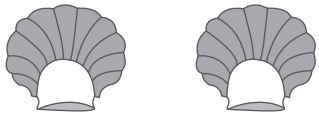

1 2 3 4 5

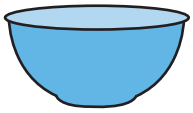

1 2 3 4 5

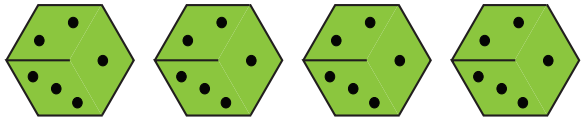

1 2 3 4 5

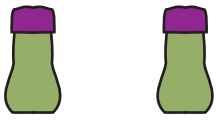

1 2 3 4 5

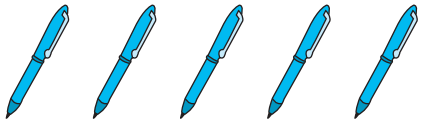

1 2 3 4 5

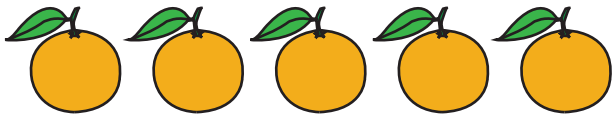

1 2 3 4 5

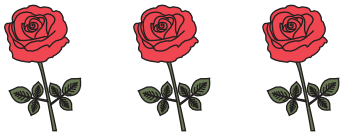

1 2 3 4 5

Date _____

Count the number of dots and draw tally marks. Also represent in numbers.

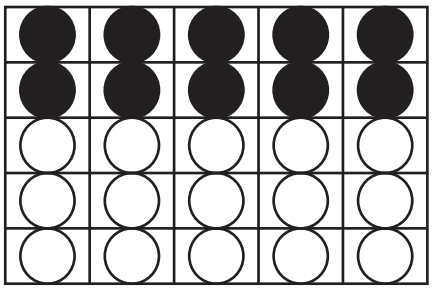		
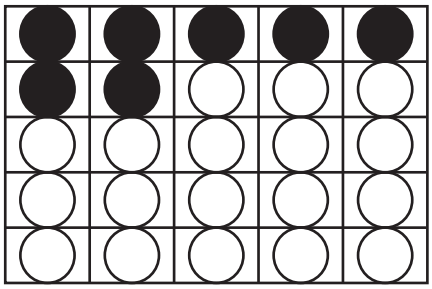		
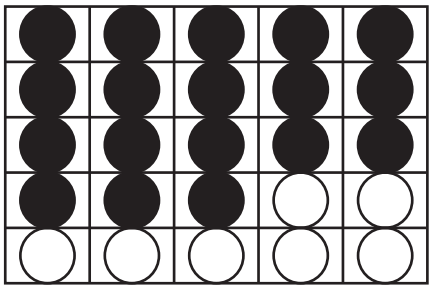		
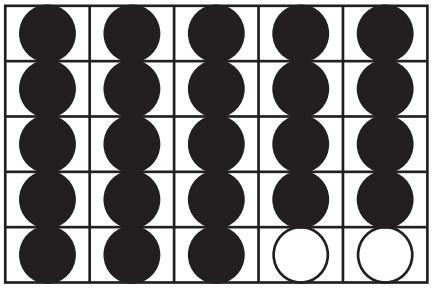		
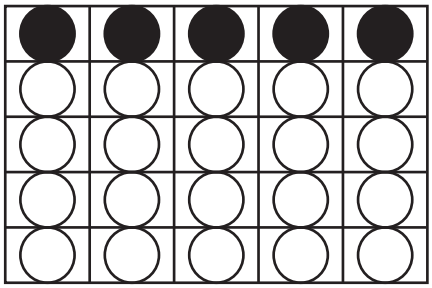		
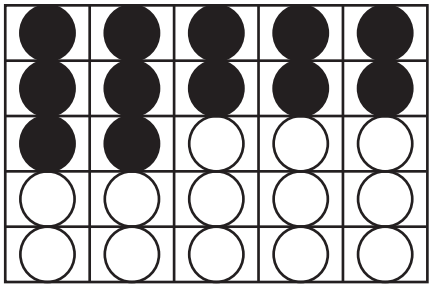		

www.mathfunworksheets.com

Date _____

Count the number of dots and draw tally marks. Also represent in numbers.

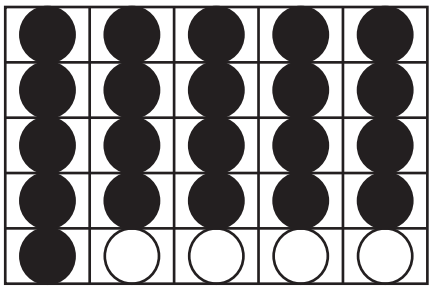		
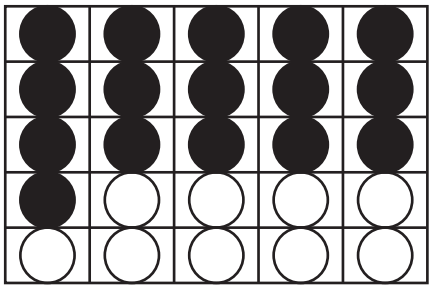		
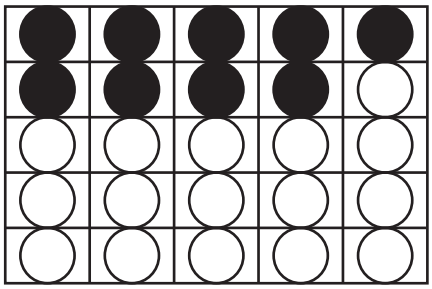		
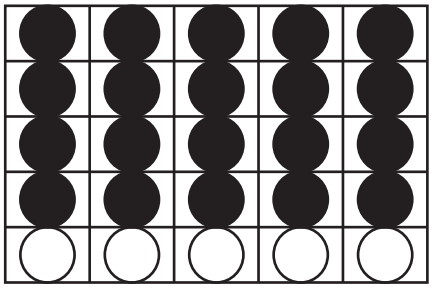		
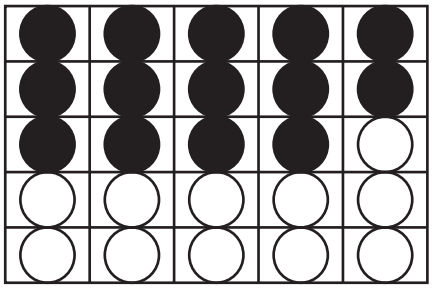		
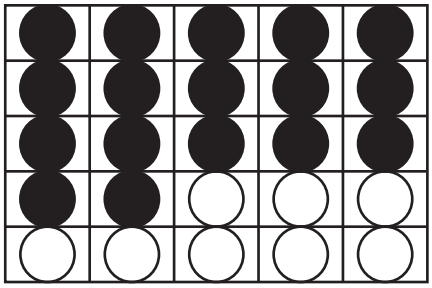		

www.mathfunworksheets.com

Date _____

Count the number of dots and draw tally marks. Also represent in numbers.

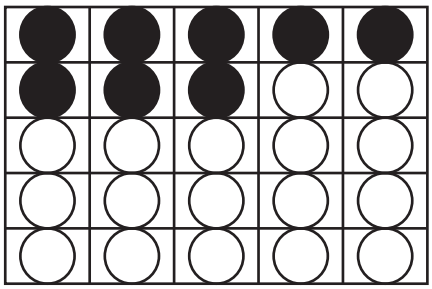		
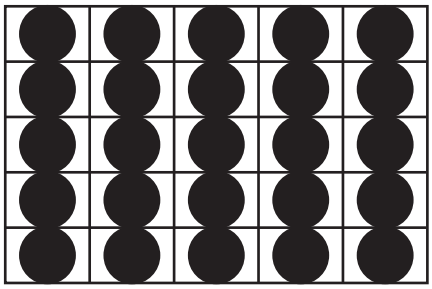		
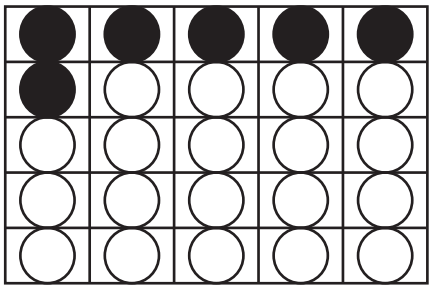		
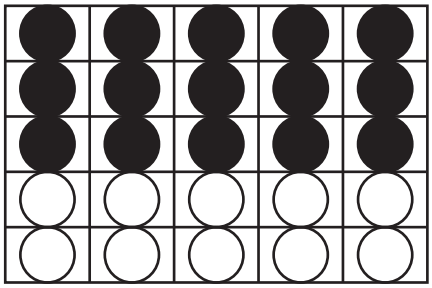		
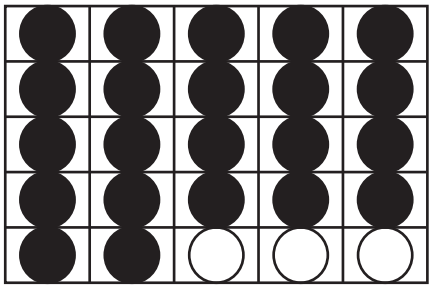		
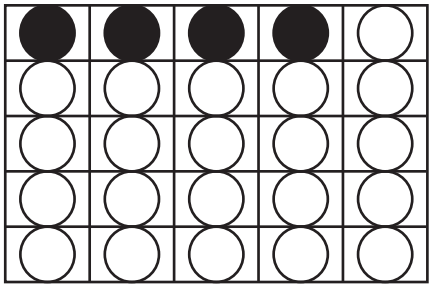		

www.mathfunworksheets.com

Date _____

Count the number of dots in each dice, represent them using tally marks and write them down in numbers.

Dice	Tally Marks	Total
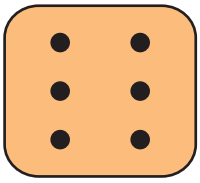		
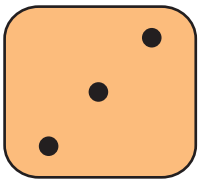		
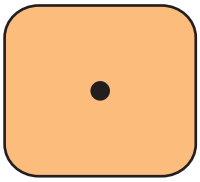		
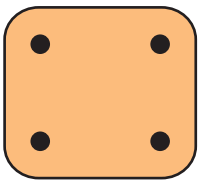		
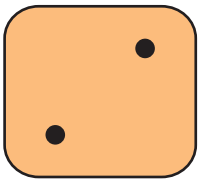		
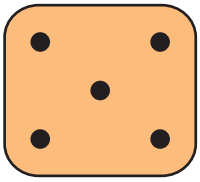		

Date _____

Count the number of dots in each dice, represent them using tally marks and write them down in numbers.

Dice	Tally Marks	Total
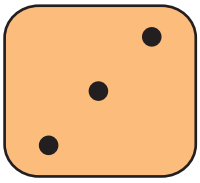		
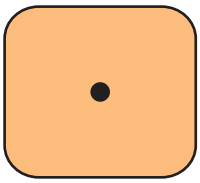		
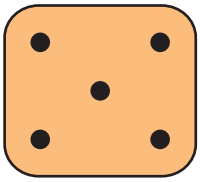		
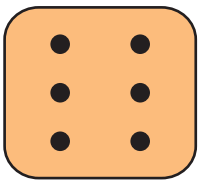		
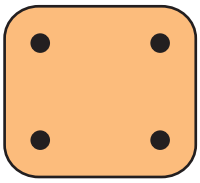		
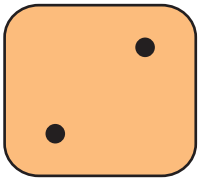		

Date _____

Count the number of dots in each dice, represent them using tally marks and write them down in numbers.

Dice	Tally Marks	Total
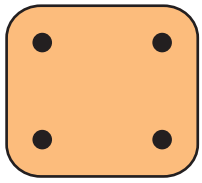		
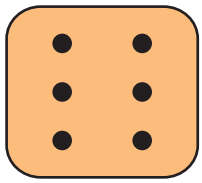		
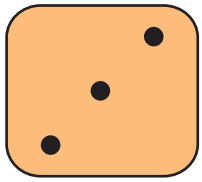		
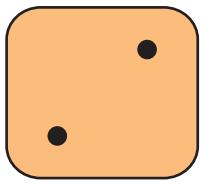		
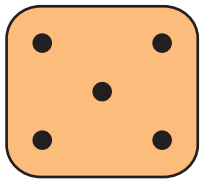		
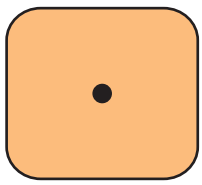		

Date _____

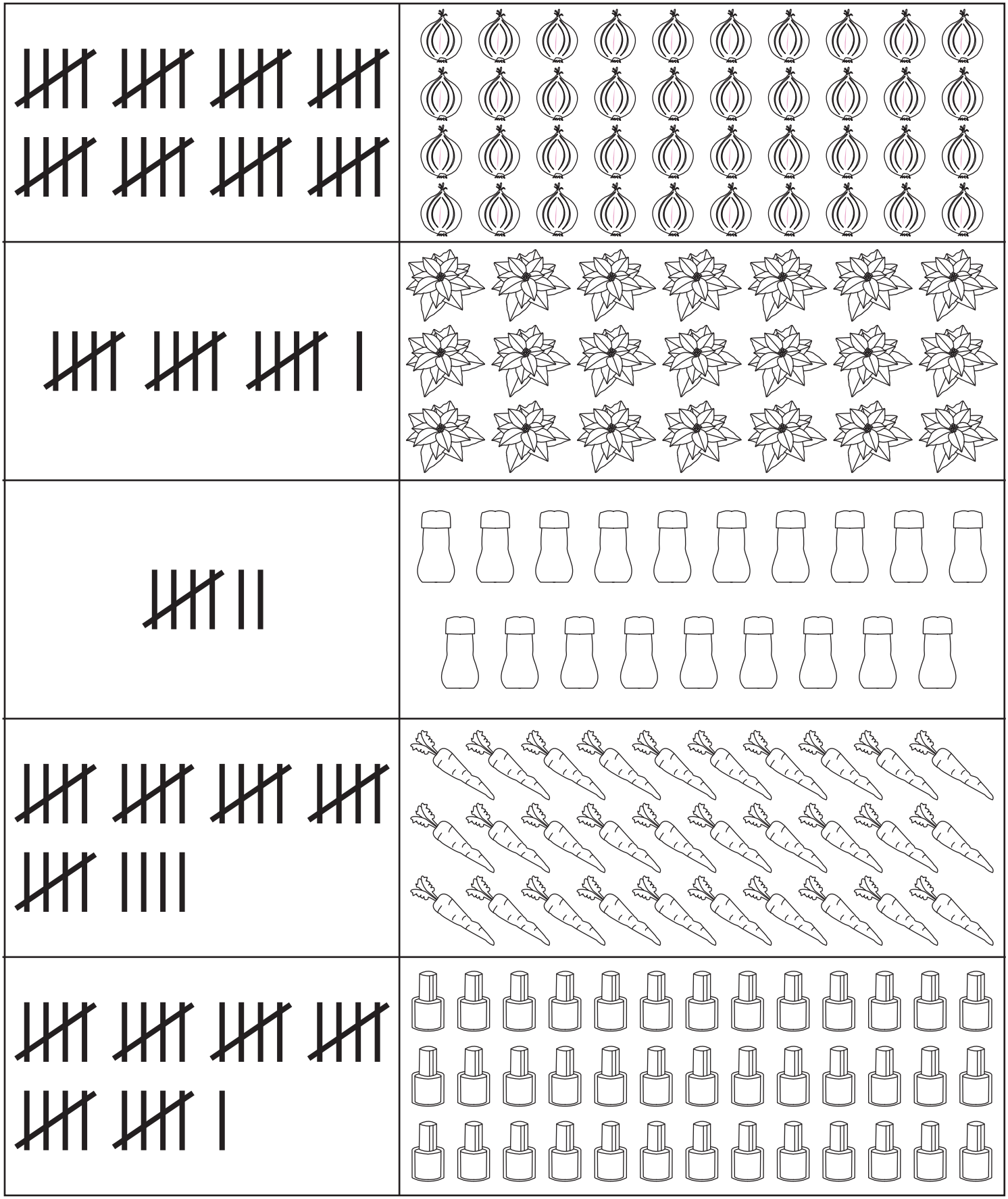

Count the tally marks and color the equivalent of objects.

Date _____

Count the tally marks and color the equivalent of objects.

𝍸 𝍸 I	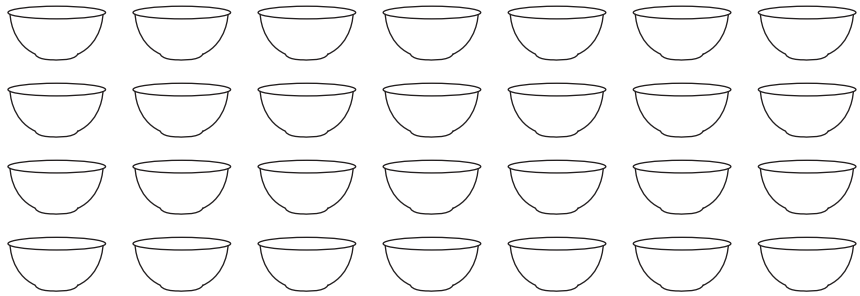
𝍸 𝍸 𝍸 𝍸 𝍸 𝍸 𝍸 II	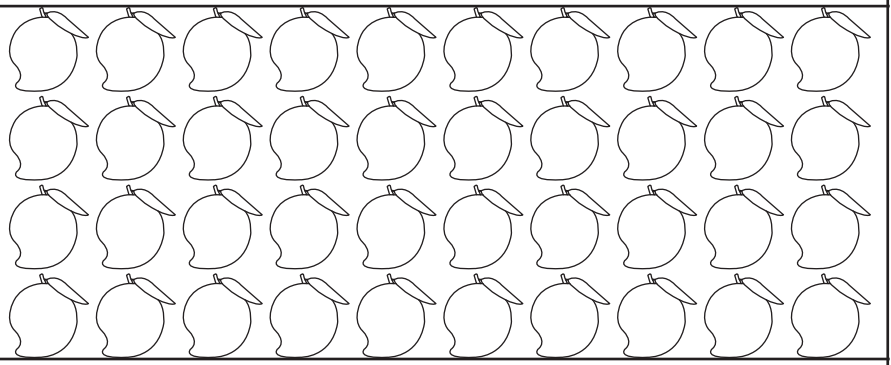
𝍸 𝍸 𝍸 𝍸	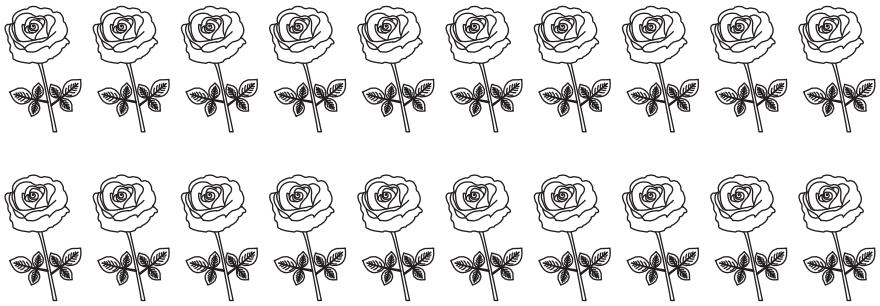
𝍸	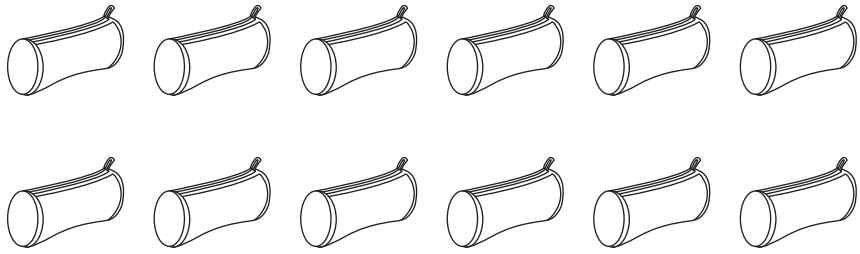
𝍸 𝍸 𝍸 𝍸 𝍸 II	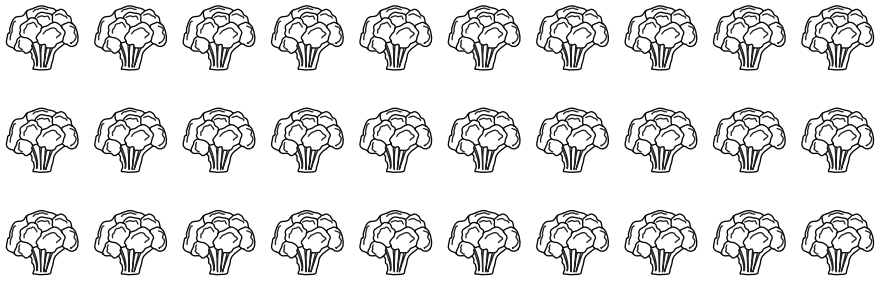

www.mathfunworksheets.com

Date _____

Count the tally marks and color the equivalent of objects.

𝍸 𝍸 𝍸

Date _____

Consider the following data:

17, 57, 34, 57, 17, 52, 34, 6, 52, 34, 57, 17, 57, 6, 52, 6, 57, 34, 52, 57, 17, 99, 57, 6, 52, 57, 17, 52, 34, 57, 17, 57, 6, 57, 34, 52, 17, 57, 17, 52, 6, 34, 52, 6, 52, 17, 57, 52, 34, 17, 57, 52, 6, 34, 52, 17.

Form a frequency table.

Number	**Tally Mark**	**Frequency**
6		
17		
34		
52		
57		
99		
	Total	

Date _____

Consider the following data:

78, 26, 11, 27, 26, 78, 27, 78, 26, 60, 27, 11, 78, 27, 27, 60, 78, 26, 9, 27, 11, 27, 78, 27, 26, 78, 27, 78, 26, 9, 27, 78, 27, 78, 26, 60, 26, 78, 27, 11, 27, 26, 78, 11, 27, 9, 26, 27.

Form a frequency table.

Number	**Tally Mark**	**Frequency**
9		
11		
26		
27		
60		
78		
	Total	

www.mathfunworksheets.com