DICE - TALLY

Name _____

Score _____

TS35

Count the number of dots in each dice, represent them using tally marks and write then down in numbers.

Dice	Tally Marks	Total
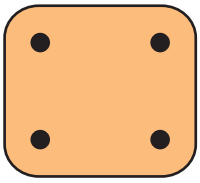		
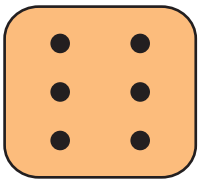		
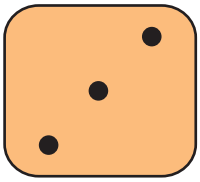		
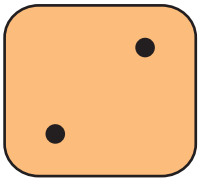		
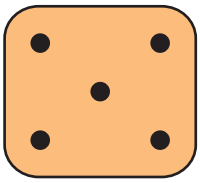		
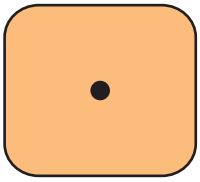		

Name _____

Score _____

DICE - TALLY

Answer key

TS35

Count the number of dots in each dice, represent them using tally marks and write then down in numbers.

Dice	Tally Marks	Total
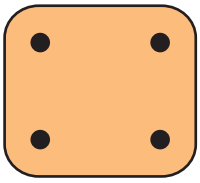	𝍸	4
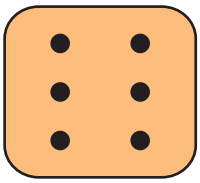	𝍸 𝍸 𝍸 𝍸 𝍸 𝍸	6
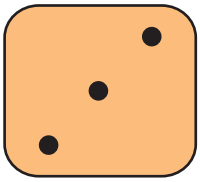	𝍸 𝍸 𝍸	3
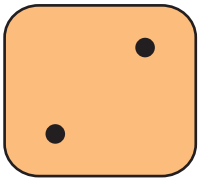	𝍸 𝍸	2
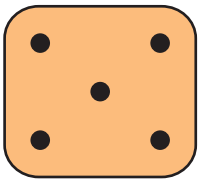	𝍸 𝍸 𝍸 𝍸	5
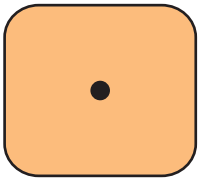	𝍸	1