DICE - TALLY

Name _____

Score _____

TS34

Count the number of dots in each dice, represent them using tally marks and write then down in numbers.

Dice	Tally Marks	Total
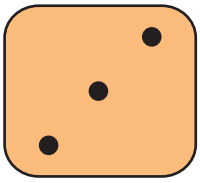		
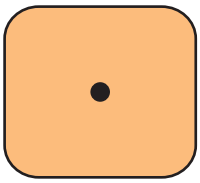		
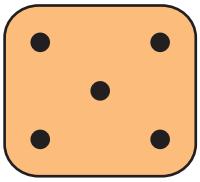		
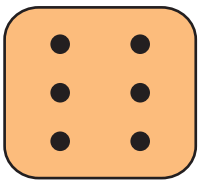		
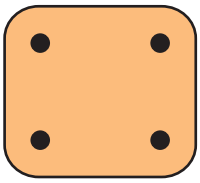		
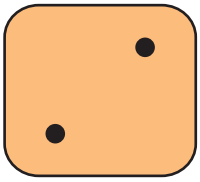		

DICE - TALLY

Answer key

Name _____

Score _____

TS34

Count the number of dots in each dice, represent them using tally marks and write then down in numbers.

Dice	Tally Marks	Total
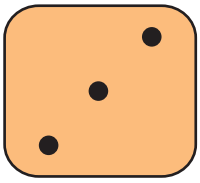	III	3
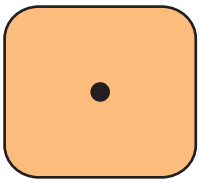	I	1
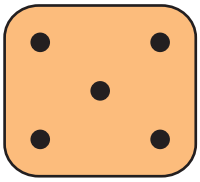	~~IIII~~	5
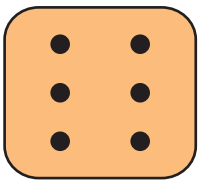	~~IIII~~ I	6
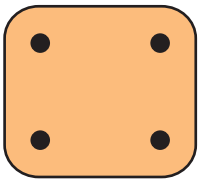	IIII	4
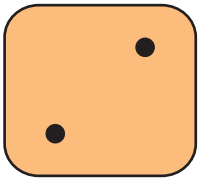	II	2