TALLY MARKS

Name _____

Score _____

TS32

Circle the correct answer.

Which tally marks represent number 3?

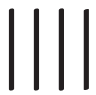	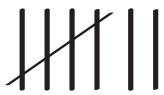	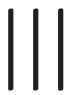

Which tally marks represent number 9?

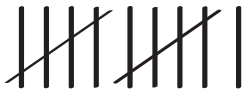	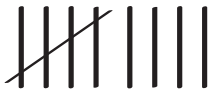	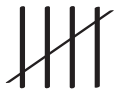

Which tally marks represent number 6?

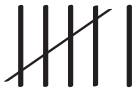	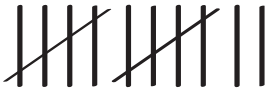	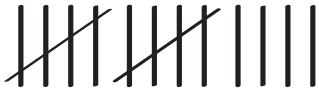

Which tally marks represent number 12?

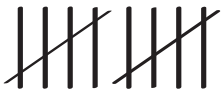	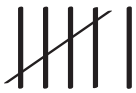	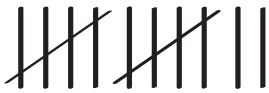

Which tally marks represent number 4?

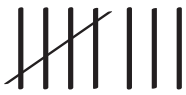	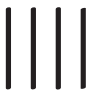	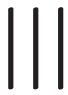

TALLY MARKS

Answer key

Name _____

Score _____

TS32

Circle the correct answer.

Which tally marks represent number 3?

𝍸	𝍸 𝍸	𝍸

Which tally marks represent number 9?

𝍸 𝍸 𝍸	𝍸 𝍸 𝍸 𝍸	𝍸 𝍸

Which tally marks represent number 6?

𝍸 𝍸	𝍸 𝍸 𝍸 𝍸	𝍸 𝍸 𝍸 𝍸 𝍸 𝍸

Which tally marks represent number 12?

𝍸 𝍸 𝍸 𝍸	𝍸 𝍸 𝍸	𝍸 𝍸 𝍸 𝍸 𝍸 𝍸 𝍸

Which tally marks represent number 4?

𝍸 𝍸 𝍸	𝍸 𝍸 𝍸 𝍸	𝍸 𝍸 𝍸