DRAWING TALLY MARKS

Name _____

Score _____

TS23

Draw the tally marks for the given Roman Numerals.

XXII	
XIV	
VII	
XX	
XII	
XVII	
XXV	
IV	

DRAWING TALLY MARKS

Name _____

Score _____

Answer key

TS23

Draw the tally marks for the given Roman Numerals.

XXII	卌 卌 卌 卌 II
XIV	卌 卌 IIII
VII	卌 II
XX	卌 卌 卌 卌
XII	卌 卌 II
XVII	卌 卌 卌 II
XXV	卌 卌 卌 卌 卌
IV	IIII