DRAWING TALLY MARKS

Name _____

Score _____

TS22

Draw the tally marks for the given Roman Numerals.

XVIII	
III	
XXI	
XXIII	
IX	
XIII	
VI	
XI	

DRAWING TALLY MARKS

Name _____

Score _____

Answer key

TS22

Draw the tally marks for the given Roman Numerals.

XVIII	𝍸 𝍸 𝍸 III
III	III
XXI	𝍸 𝍸 𝍸 𝍸 I
XXIII	𝍸 𝍸 𝍸 𝍸 III
IX	𝍸 IIII
XIII	𝍸 𝍸 III
VI	𝍸 I
XI	𝍸 𝍸 I