TALLY MARKS

Name _____

Score _____

TS17

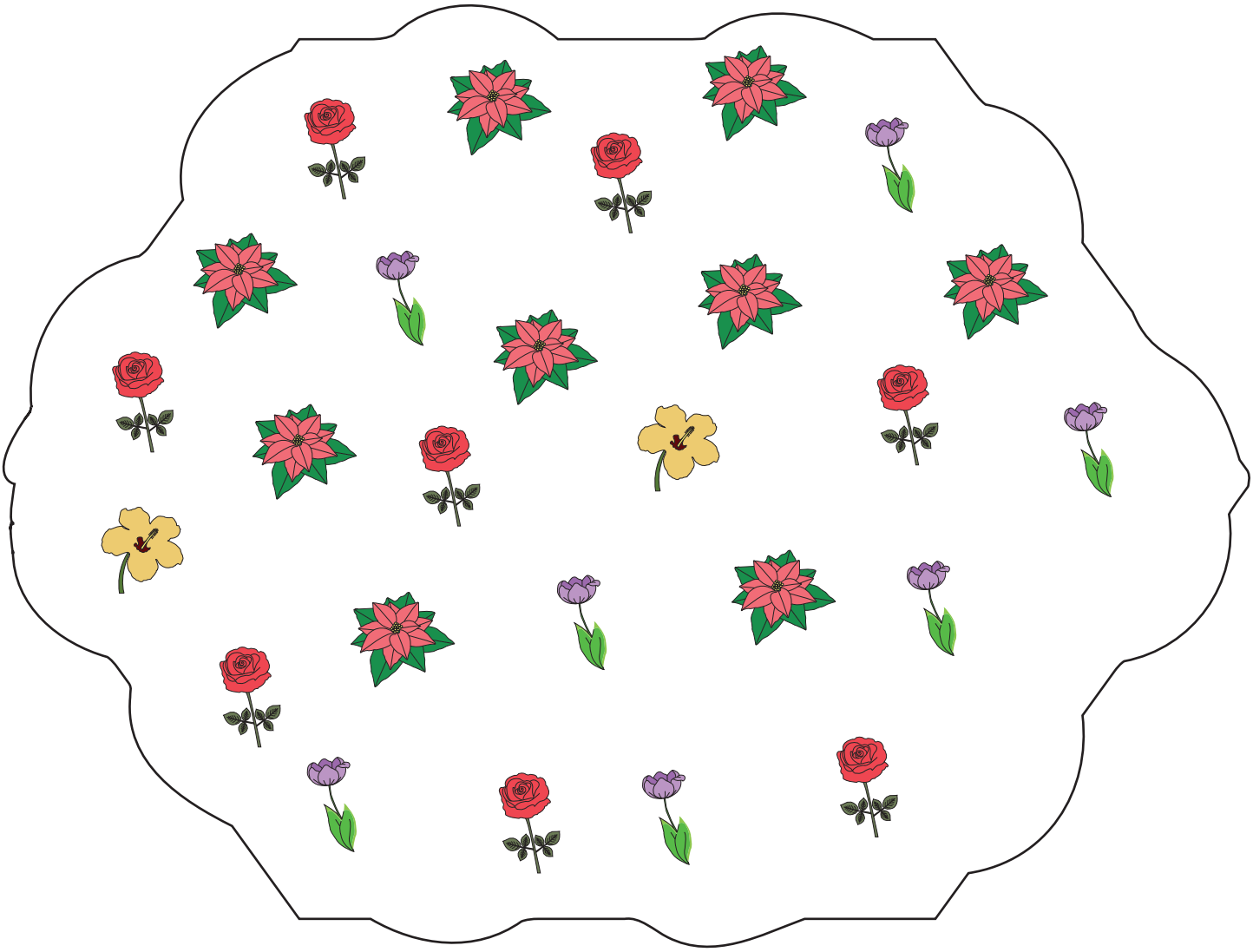

Count the number of flowers in each kind, write the count and represent using tally marks.

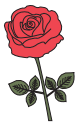		
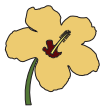		
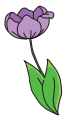		
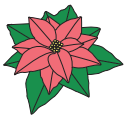		

TALLY MARKS

Name _____

Score _____

Answer key

TS17

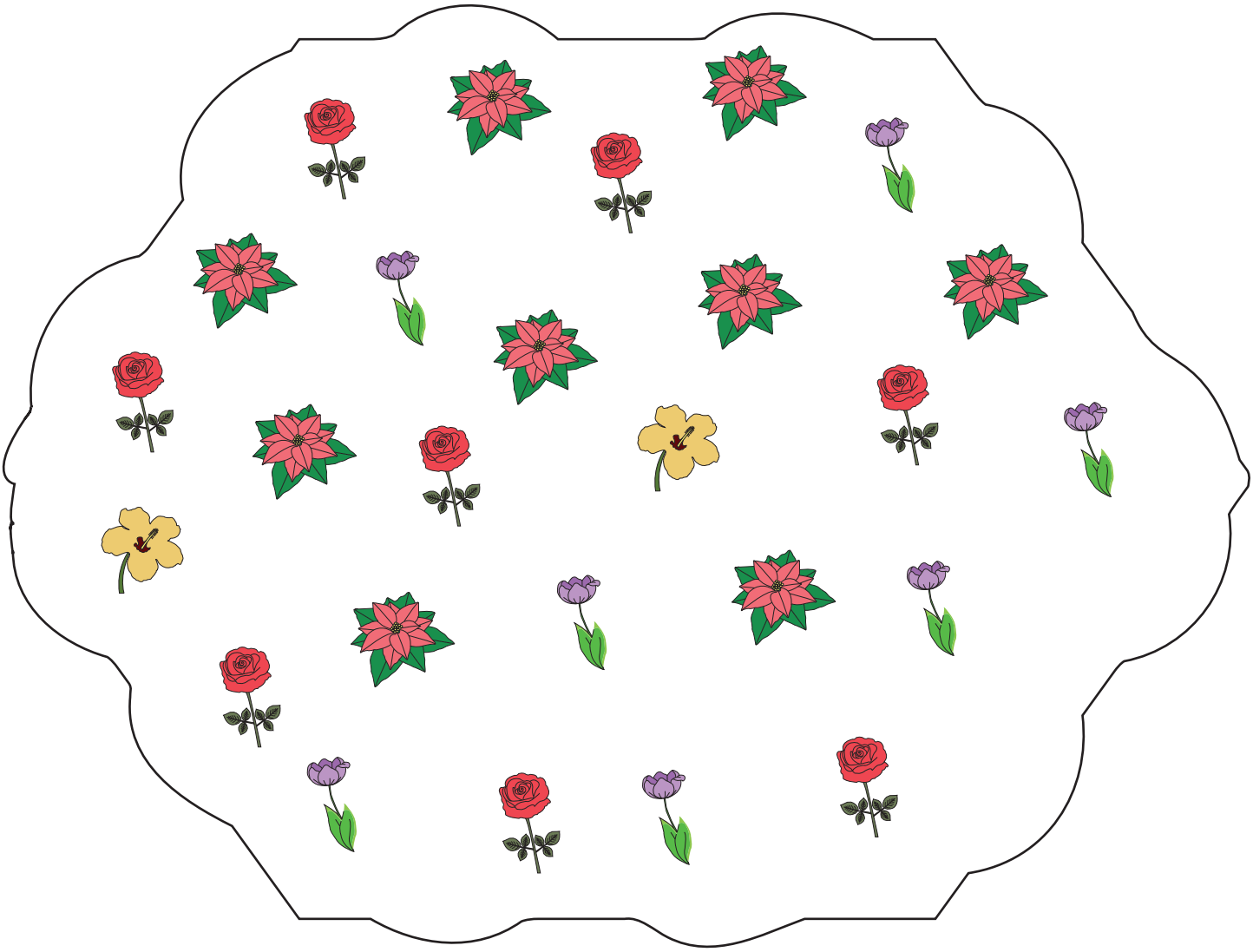

Count the number of flowers in each kind, write the count and represent using tally marks.

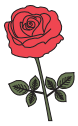	8	𝍸 III
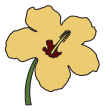	2	II
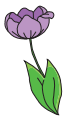	7	𝍸 II
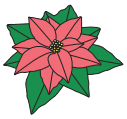	9	𝍸 IIII