Solving Two Step Equations - Maze

Name _____

Score _____

TS:16

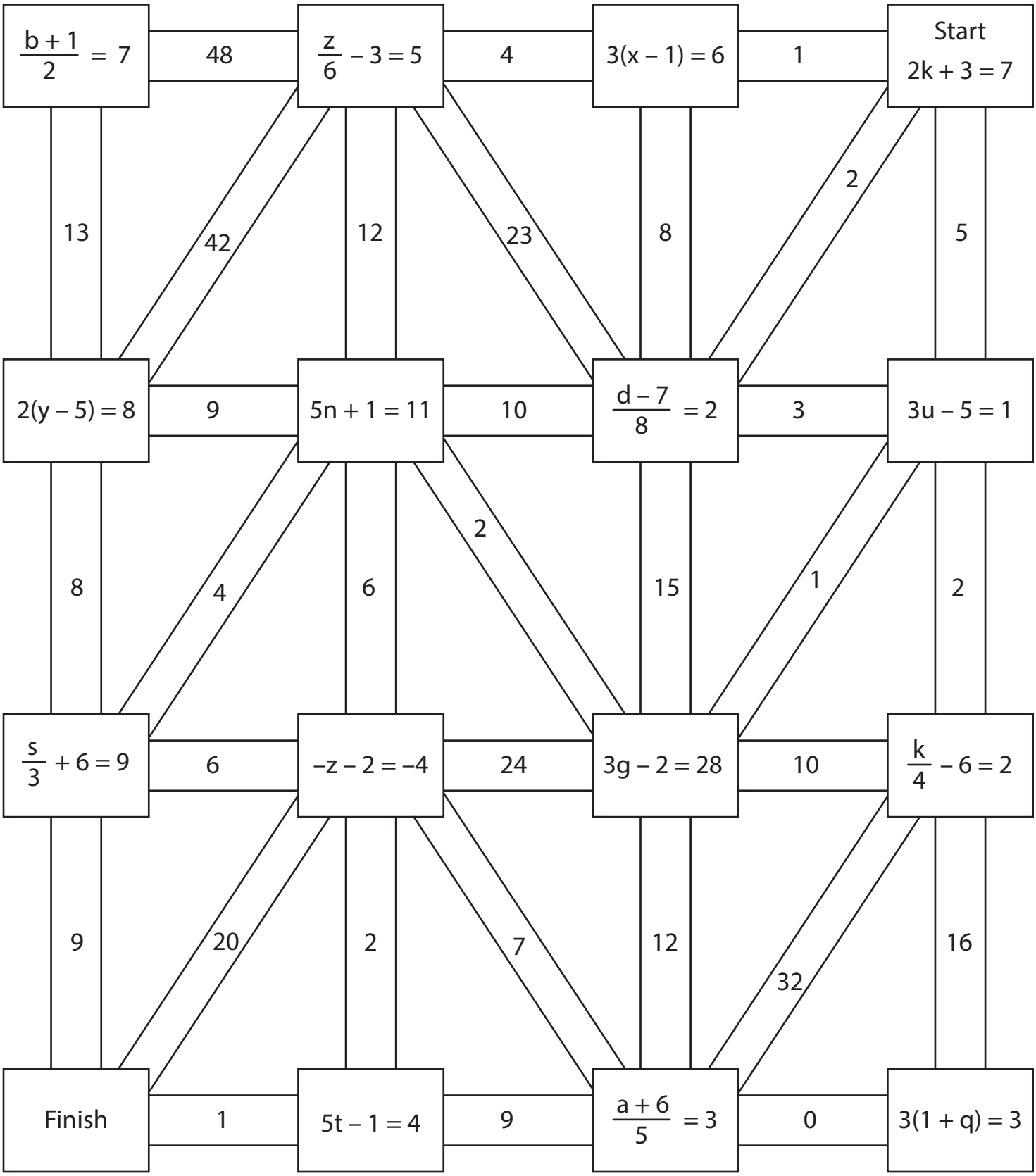

Solve each equation. Use your answers to draw a path from start to finish.

Solving Two Step Equations - Maze

Answer key

Name _____

Score _____

TS:16

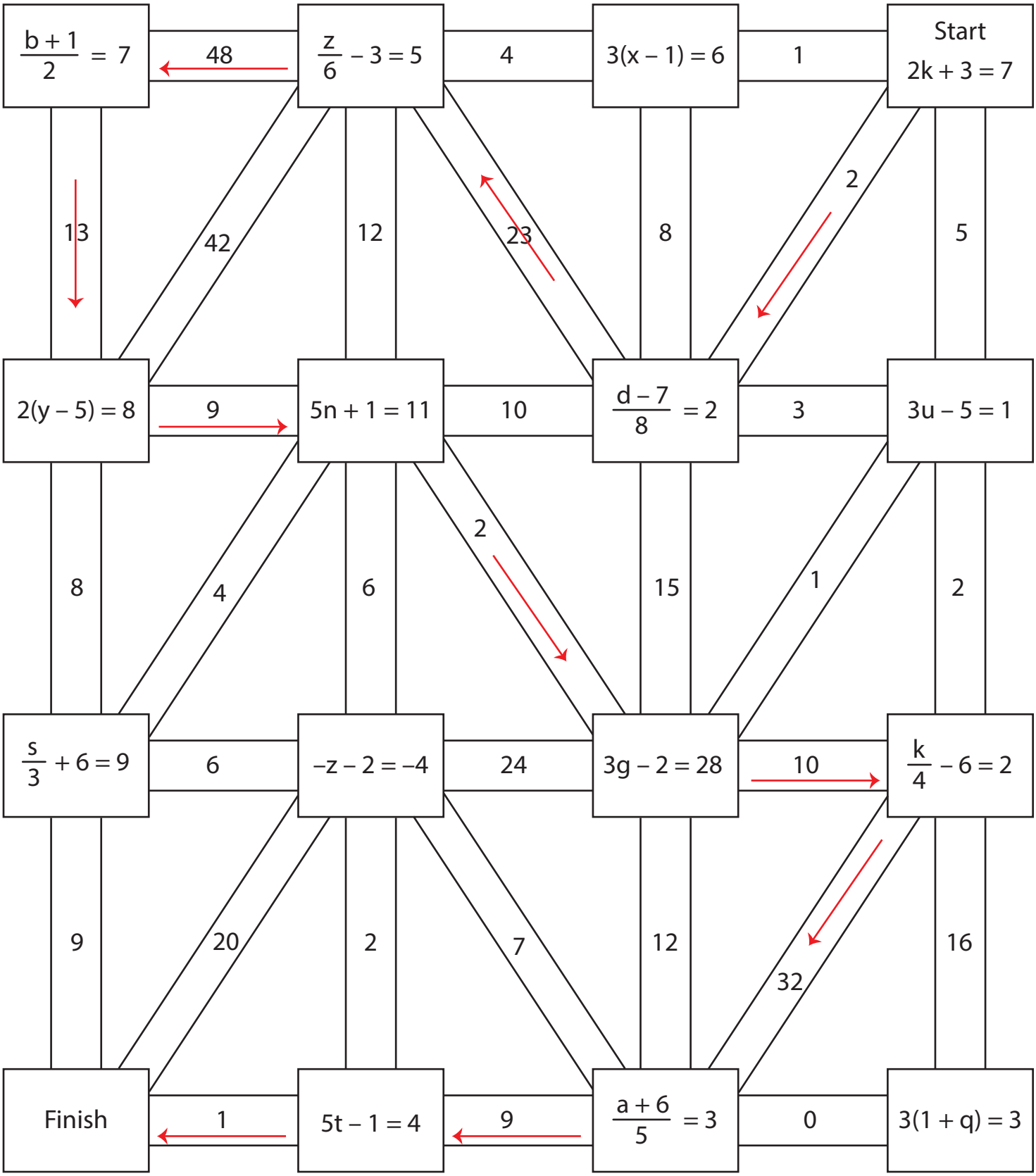

Solve each equation. Use your answers to draw a path from start to finish.