TALLY - DRAWING SHAPES

Name _____

Score _____

TS14

Count the tally marks and write them. Also draw the shape to represent the tally marks shown in each problem.

𝍸 𝍸 III	♡	
𝍸 𝍸 I	▱	
𝍸 IIII	⬡	
I	⬭	
IIII	◠	

TALLY - DRAWING SHAPES

Name _____

Score _____

Answer key

TS14

Count the tally marks and write them. Also draw the shape to represent the tally marks shown in each problem.

𝍸 𝍸 III 13		
𝍸 𝍸 I 11		
𝍸 IIII 9		
I 1		
IIII 4		