TALLY - DRAWING SHAPES

Name _____

Score _____

TS12

Count the tally marks and write them. Also draw the shape to represent the tally marks shown in each problem.

𝍸 𝍸	☆	
𝍸 I	▭	
𝍸 𝍸 IIII	○	
𝍸	⬠	
III	△	

TALLY - DRAWING SHAPES

Name _____

Score _____

Answer key

TS12

Count the tally marks and write them. Also draw the shape to represent the tally marks shown in each problem.

𝍸 𝍸 10	☆	☆ ☆ ☆ ☆ ☆ ☆ ☆ ☆ ☆ ☆
𝍸 I 6	▭	▭ ▭ ▭ ▭ ▭ ▭
𝍸 𝍸 IIII 14	○	○ ○ ○ ○ ○ ○ ○ ○ ○ ○ ○ ○ ○ ○
𝍸 5	⬠	⬠ ⬠ ⬠ ⬠ ⬠
III 3	△	△ △ △