COUNTING TALLY MARKS

Name _____

Score _____

TS03

Write the equivalent number for the tally marks shown.

𝍸 𝍸 𝍸	
IIII	
𝍸 III	
𝍸 𝍸 II	
𝍸 𝍸 𝍸 𝍸 I	
𝍸 𝍸	
III	
𝍸 𝍸 𝍸 III	

COUNTING TALLY MARKS

Name _____

Score _____

Answer key

TS03

Write the equivalent number for the tally marks shown.

𝍸 𝍸 𝍸	15
IIII	4
𝍸 III	8
𝍸 𝍸 II	12
𝍸 𝍸 𝍸 𝍸 I	21
𝍸 𝍸	10
III	3
𝍸 𝍸 𝍸 III	18