Reading Time: Minute

Name _____

Score _____

TMS:27

Write the time in two ways. (In words and digital representation)

1)

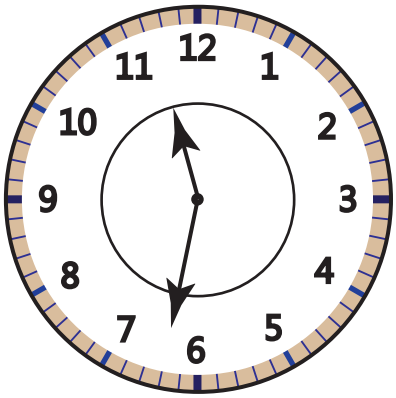

_____

_____

2)

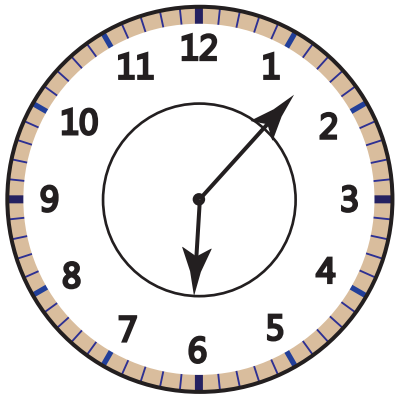

_____

_____

3)

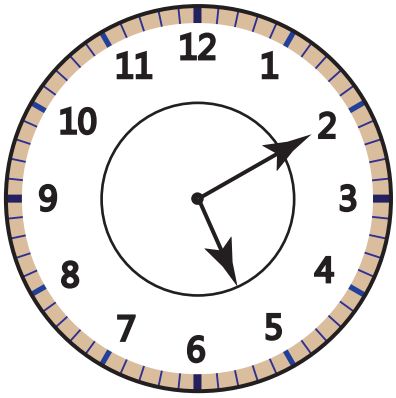

_____

_____

4)

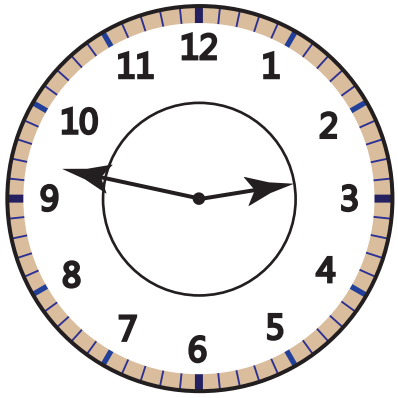

_____

_____

5)

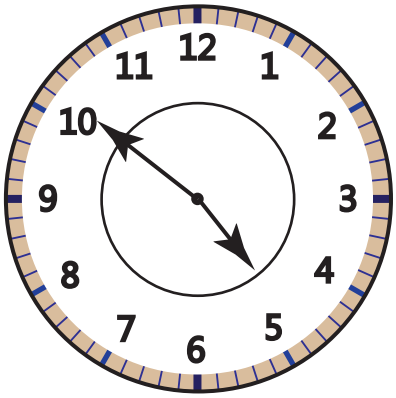

_____

_____

6)

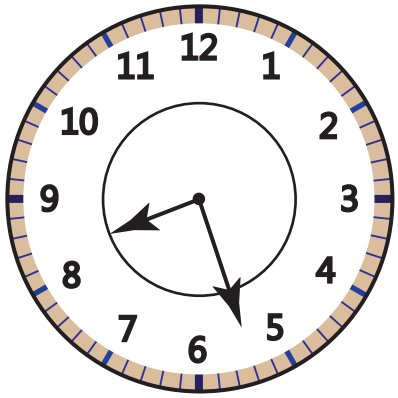

_____

_____

Reading Time: Minute

Name _____

Score _____

Answer key

TMS:27

Write the time in two ways. (In words and digital representation)

1)

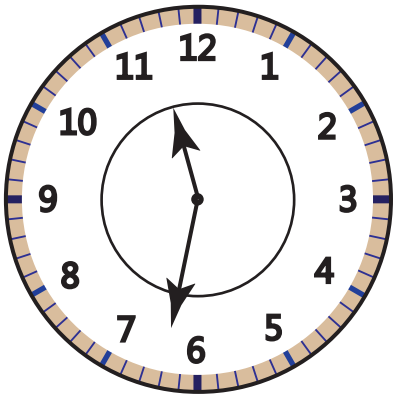

Twenty-eight to twelve

11:32

2)

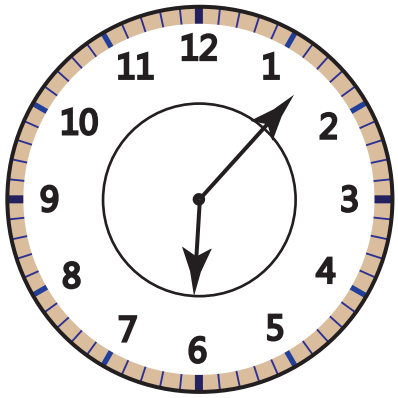

Seven past six

6:07

3)

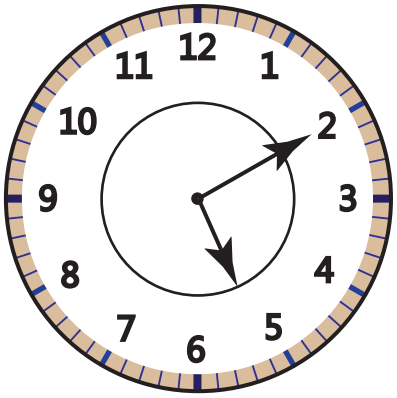

Ten past five

5:10

4)

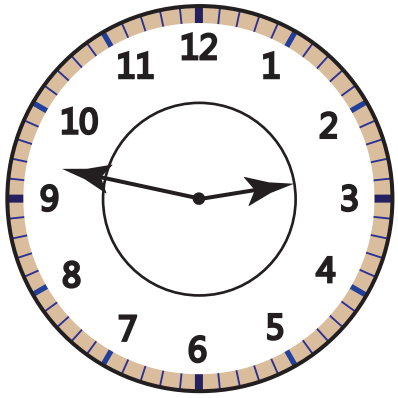

Thirteen to three

2:47

5)

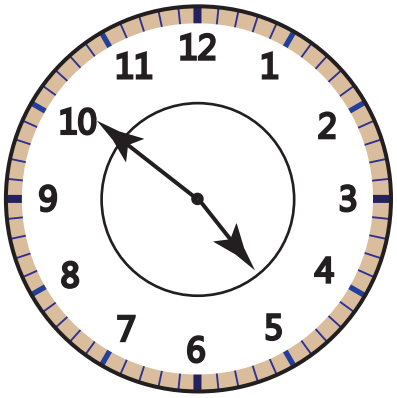

Nine to five

4:51

6)

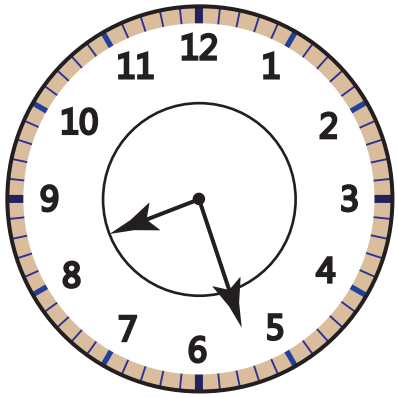

Twenty-seven past eight

8:27