Reading Time: Quarter

Name _____

Score _____

TMS:16

Read the clock and write the time.

1)

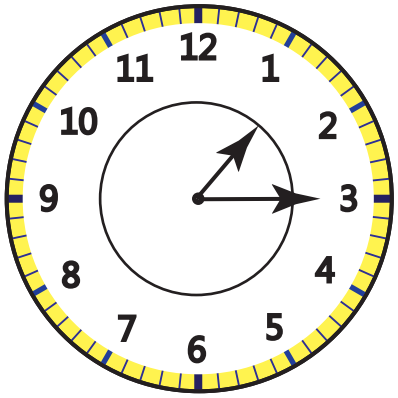

_____

2)

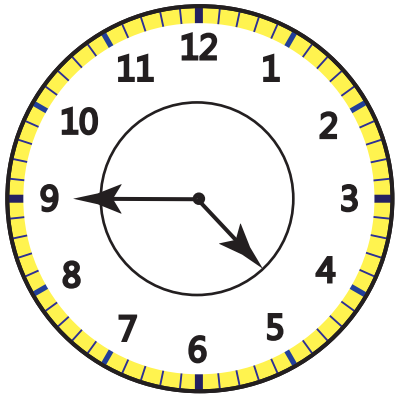

_____

3)

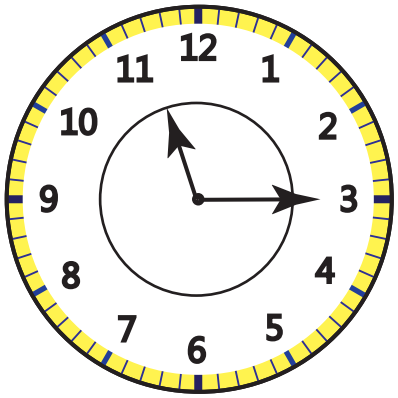

_____

4)

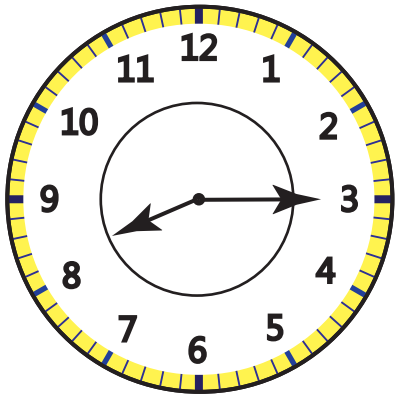

_____

5)

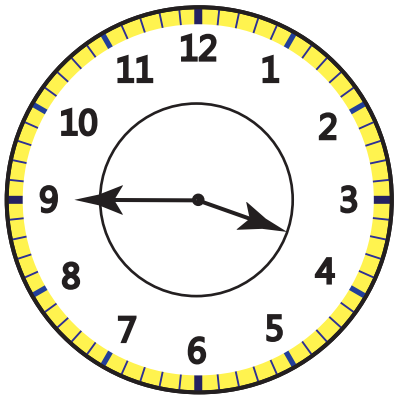

_____

6)

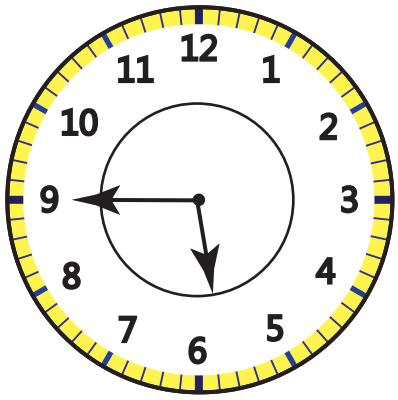

_____

Reading Time: Quarter

Name _____

Score _____

Answer key

TMS:16

Read the clock and write the time.

1)

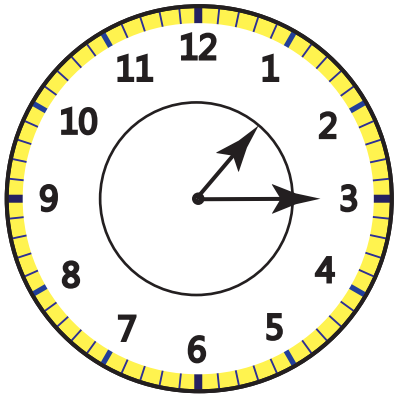

Quarter past one

2)

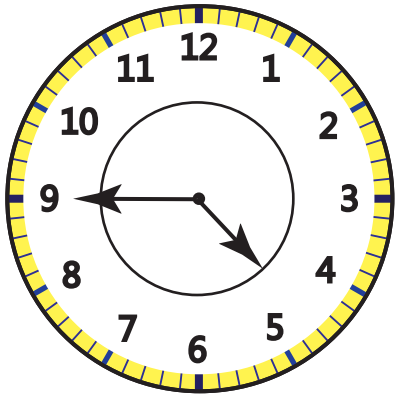

Quarter to five

3)

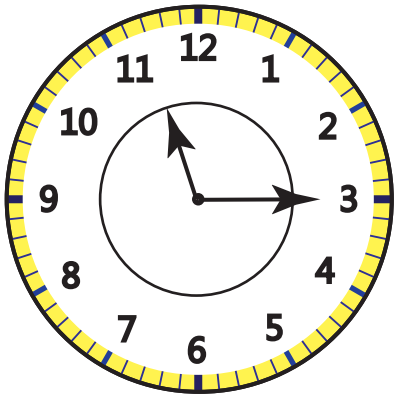

Quarter past eleven

4)

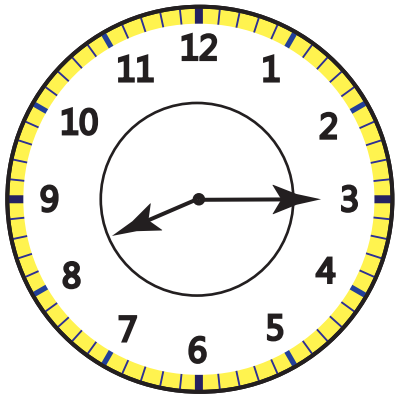

Quarter past eight

5)

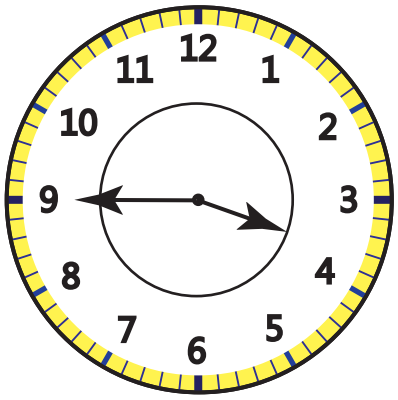

Quarter to four

6)

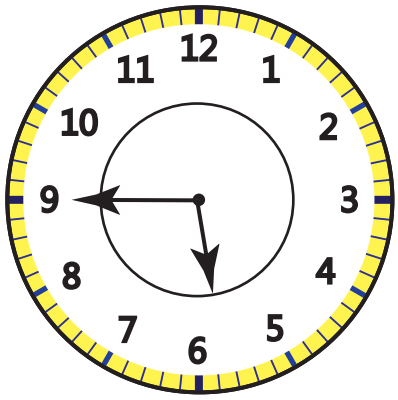

Quarter to six