Reading Time: Half Hour

Name _____

Score _____

TMS:11

Read the clock and write the time.

1)

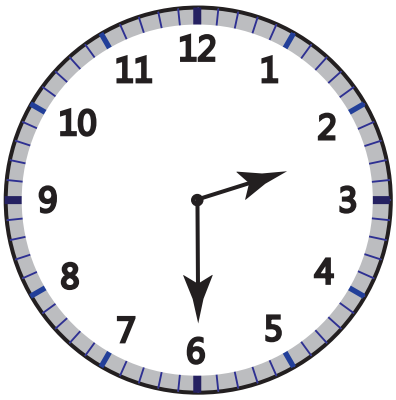

Half past _____

2)

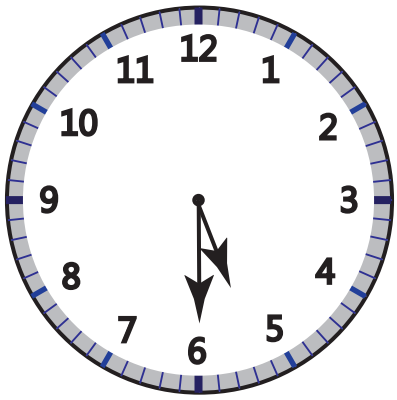

Half past _____

3)

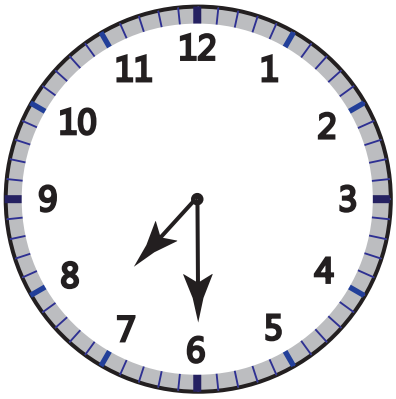

Half past _____

4)

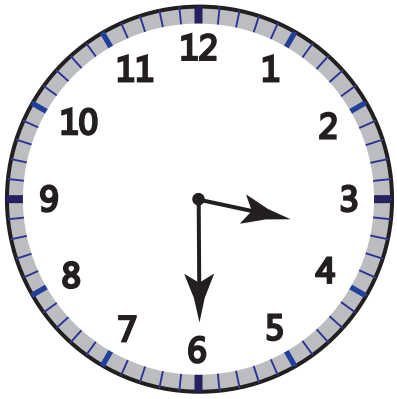

Half past _____

5)

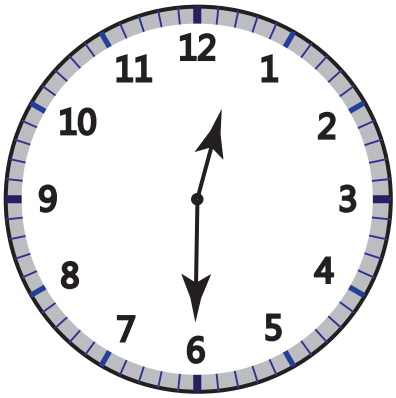

Half past _____

6)

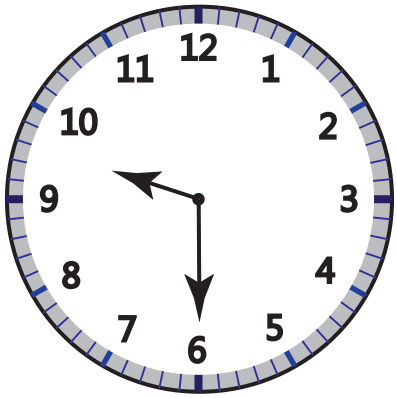

Half past _____

Reading Time: Half Hour

Name _____

Score _____

Answer key

TMS:11

Read the clock and write the time.

1)

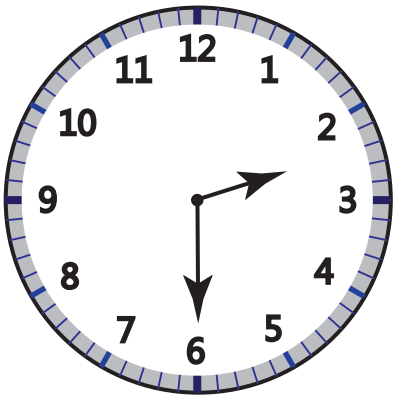

Half past **two**

2)

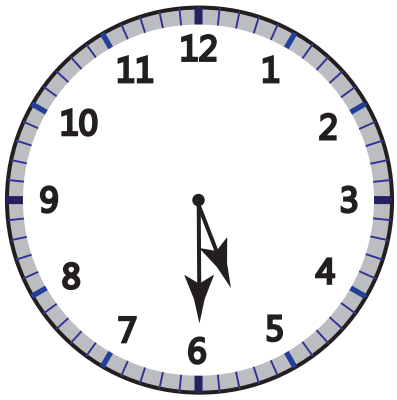

Half past **five**

3)

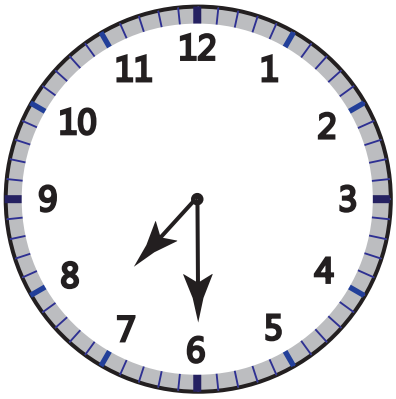

Half past **seven**

4)

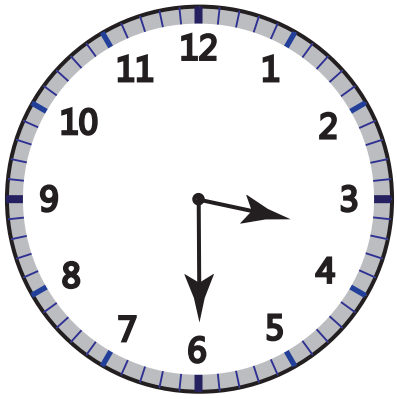

Half past **three**

5)

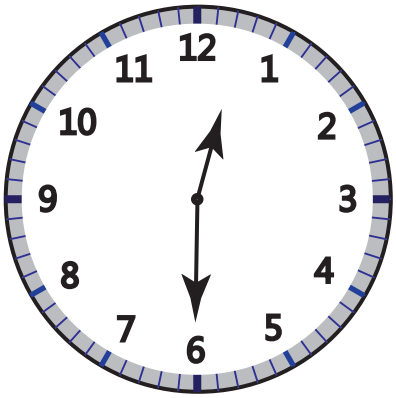

Half past **twelve**

6)

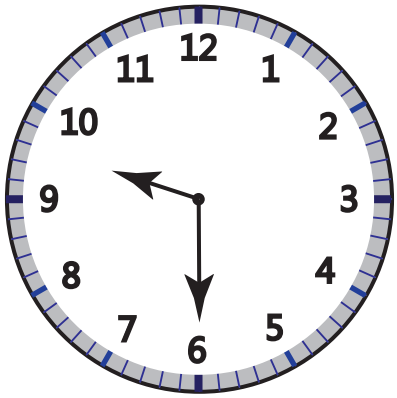

Half past **nine**