Name: _____

Date: _____

Number Chart - 1 to 10

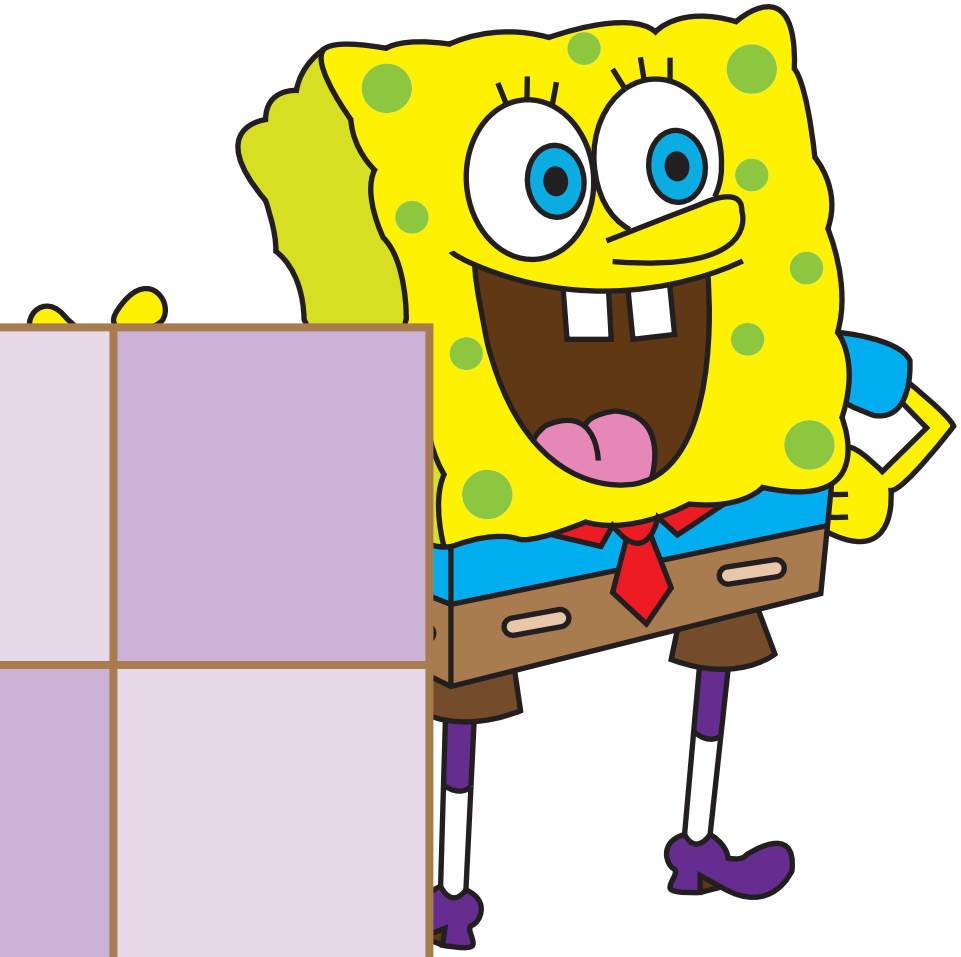

Fill in the number charts.

	2		4	
		8		

Answer key

Name: _____

Date: _____

Number Chart - 1 to 10

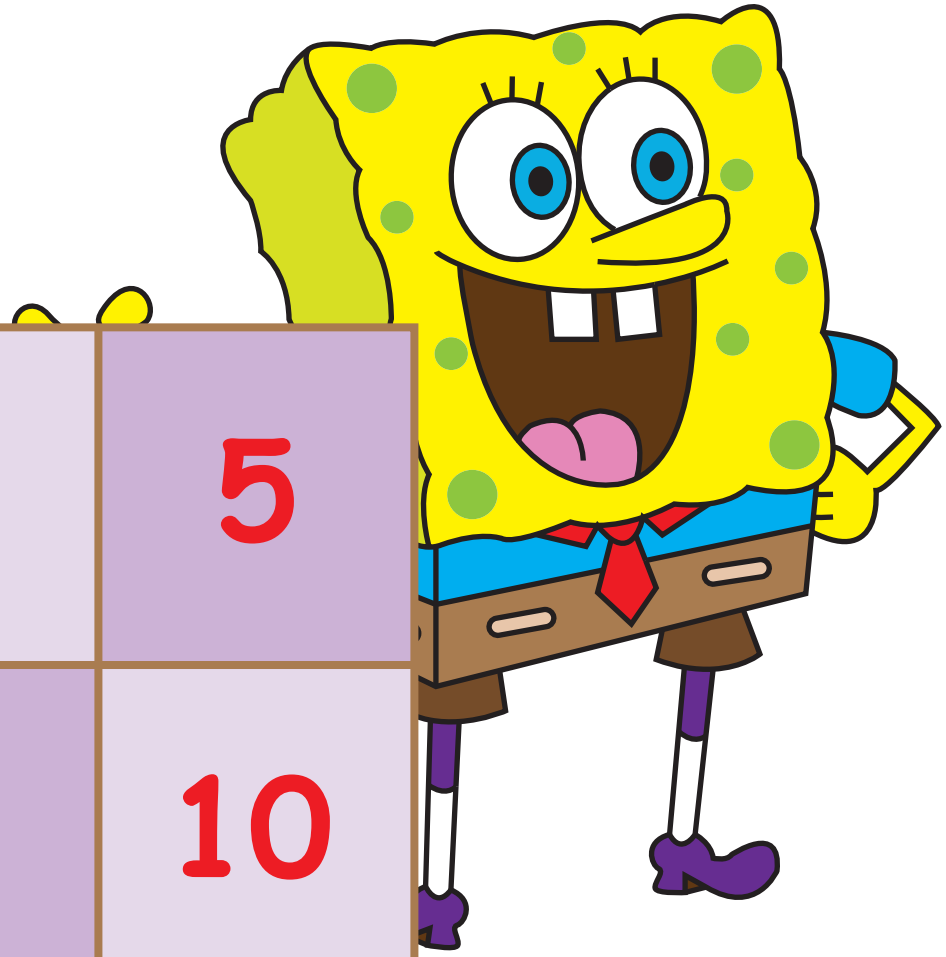

Fill in the number charts.

1	2	3	4	5
6	7	8	9	10