MEASURING WEIGHT

Name _____

Score _____

MW:28

Measure the weight of the objects using the pointer scale.

1)

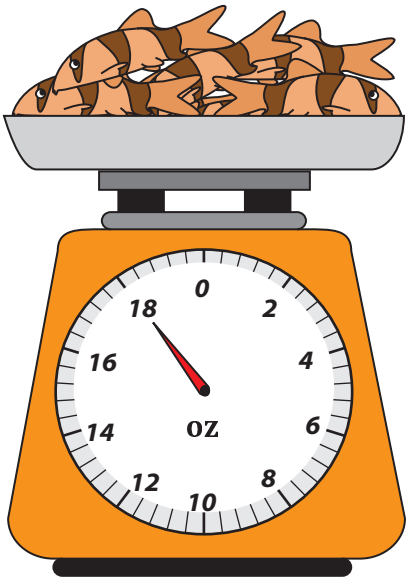

_____ oz

2)

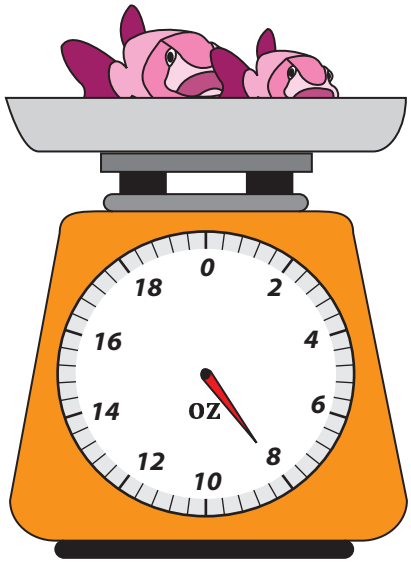

_____ oz

3)

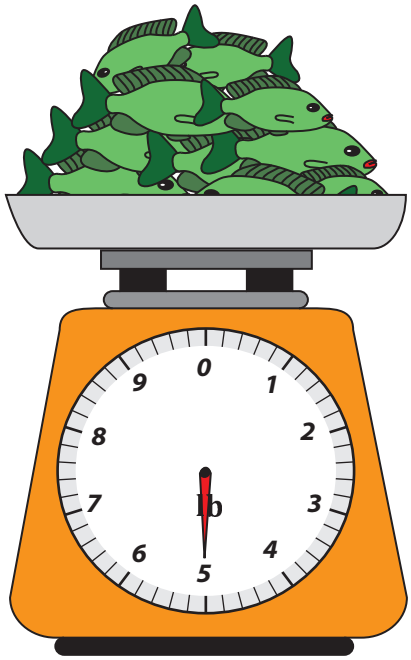

_____ lb

4)

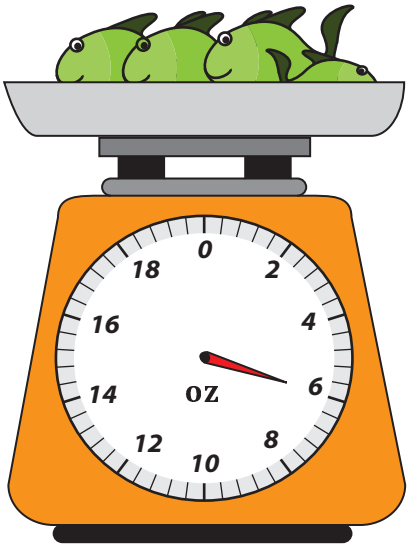

_____ oz

5)

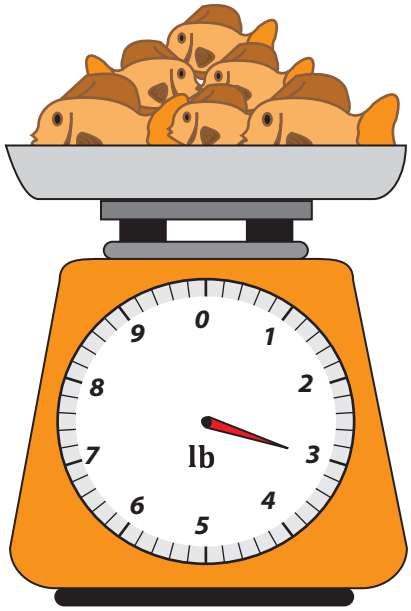

_____ lb

6)

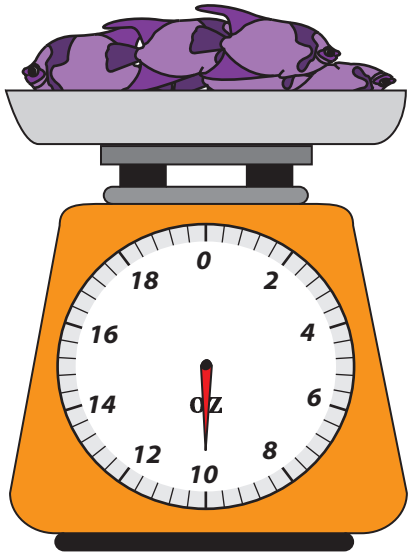

_____ oz

MEASURING WEIGHT

Name _____

Score _____

Answer key

MW:28

Measure the weight of the objects using the pointer scale.

1)

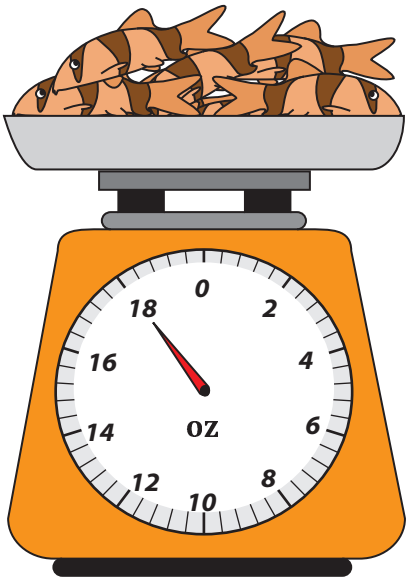

18 oz

2)

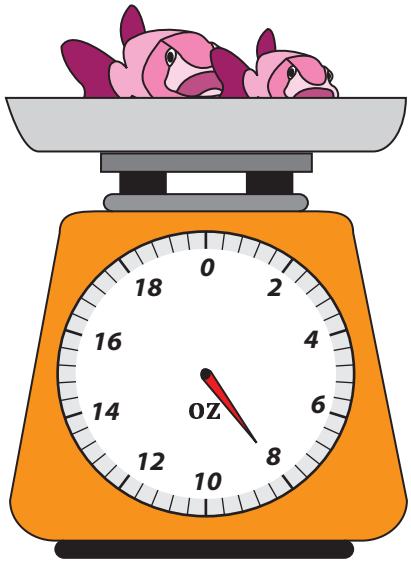

8 oz

3)

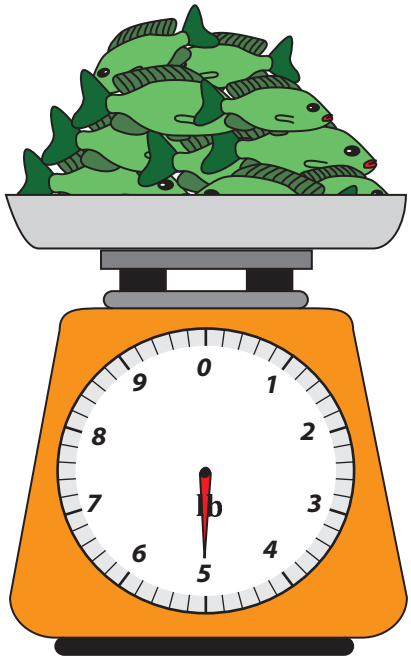

5 lb

4)

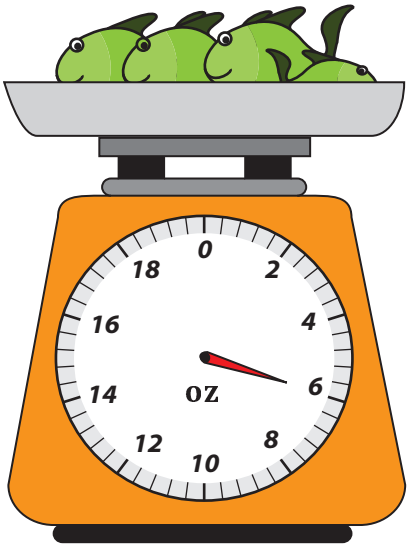

6 oz

5)

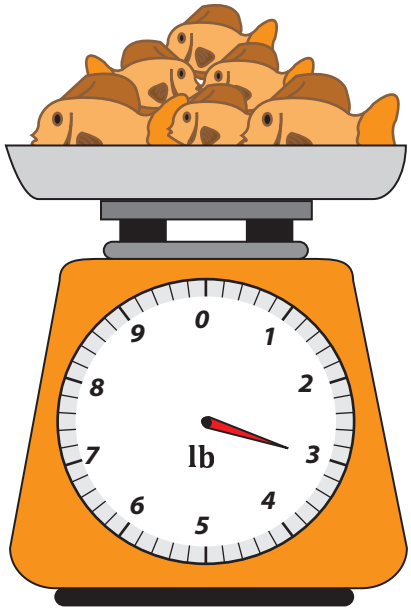

3 lb

6)

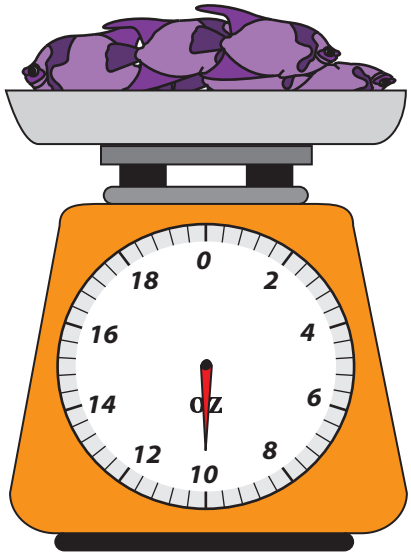

10 oz