MEASURING WEIGHT

Name _____

Score _____

MW:27

Measure the weight of the objects using the pointer scale.

1)

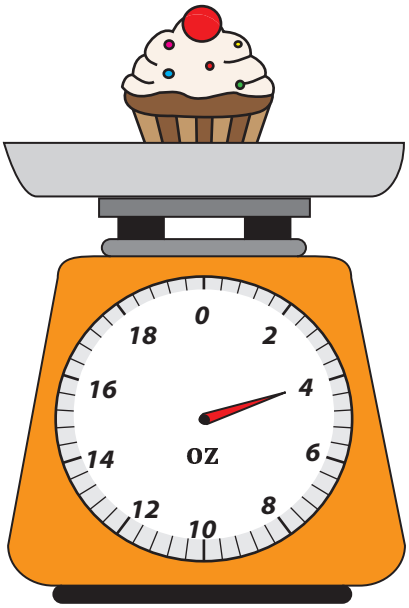

_____ oz

2)

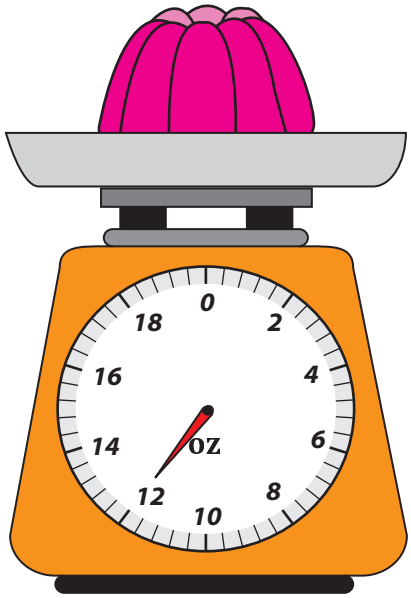

_____ oz

3)

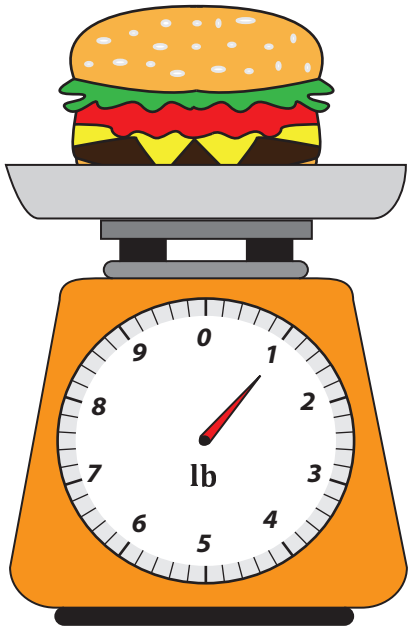

_____ lb

4)

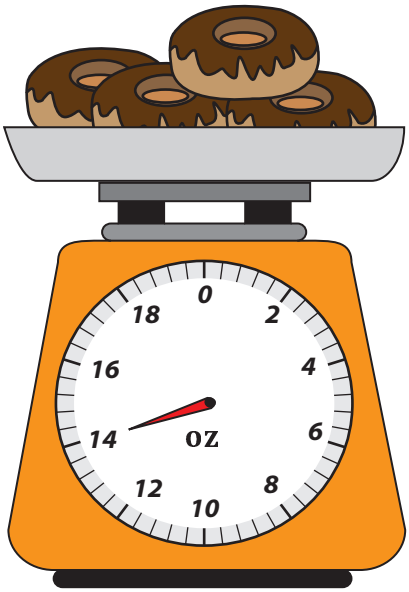

_____ oz

5)

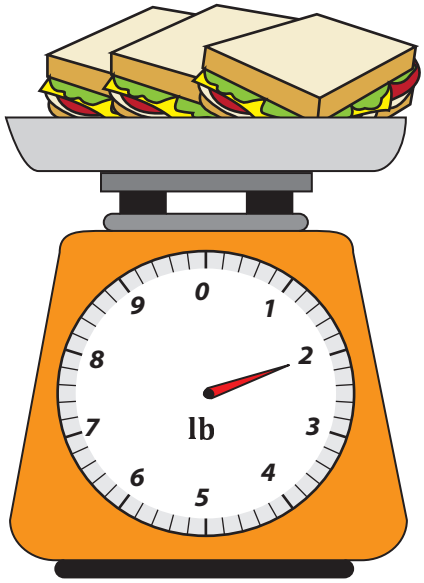

_____ lb

6)

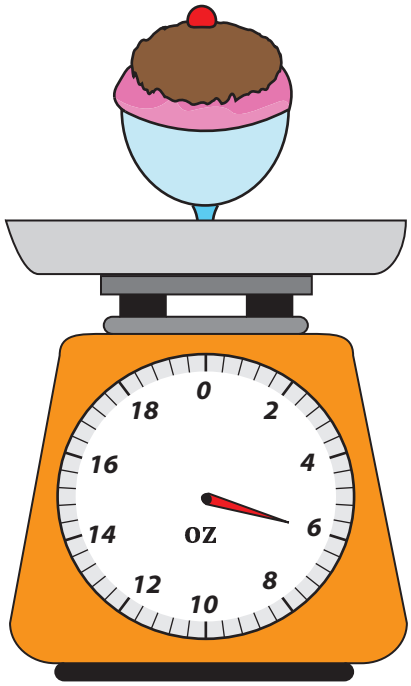

_____ oz

MEASURING WEIGHT

Name _____

Score _____

Answer key

MW:27

Measure the weight of the objects using the pointer scale.

1)

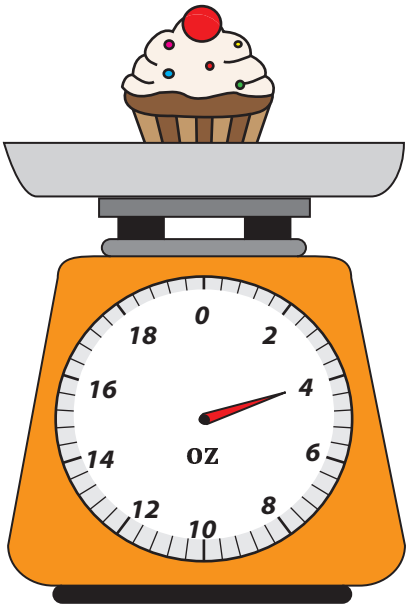

4 oz

2)

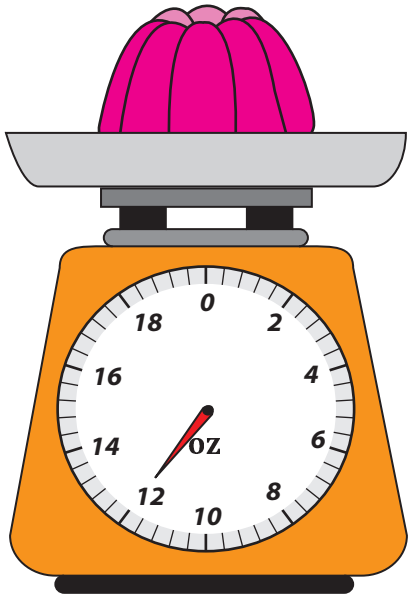

12 oz

3)

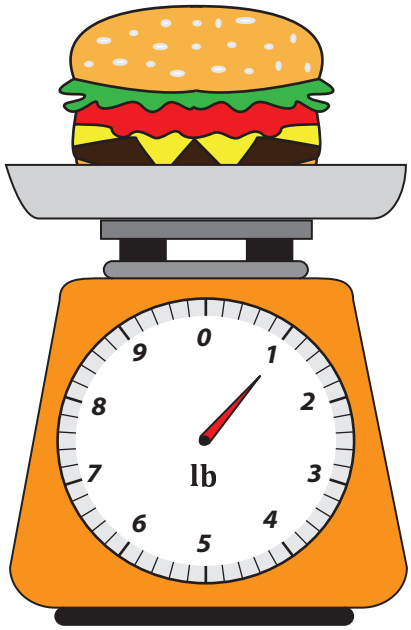

1 lb

4)

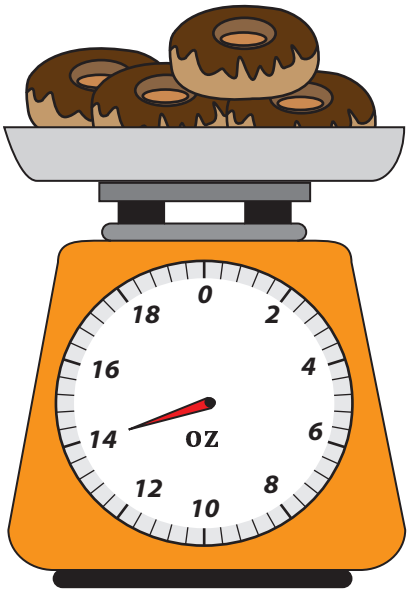

14 oz

5)

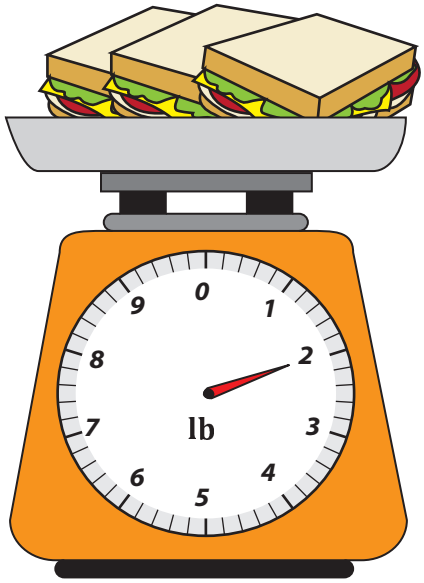

2 lb

6)

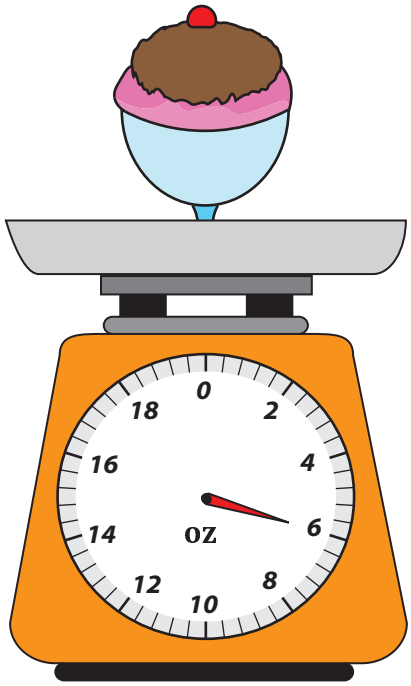

6 oz