MEASURING WEIGHT

Name _____

Score _____

MW:25

Use the pointer scale to weigh each item shown.

1)

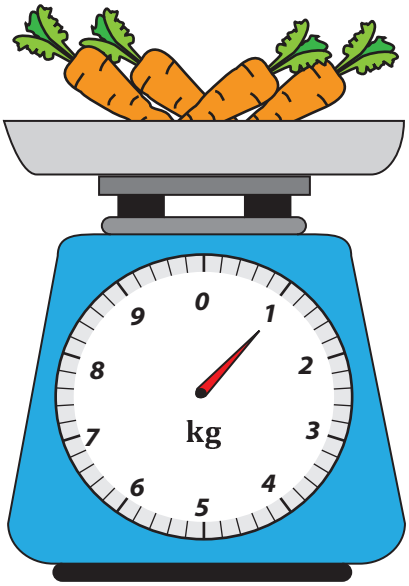

_____ kg

2)

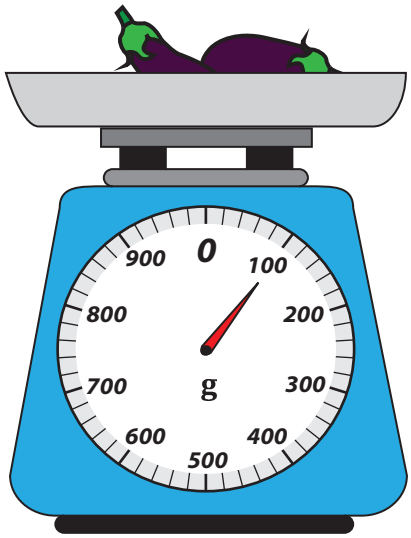

_____ g

3)

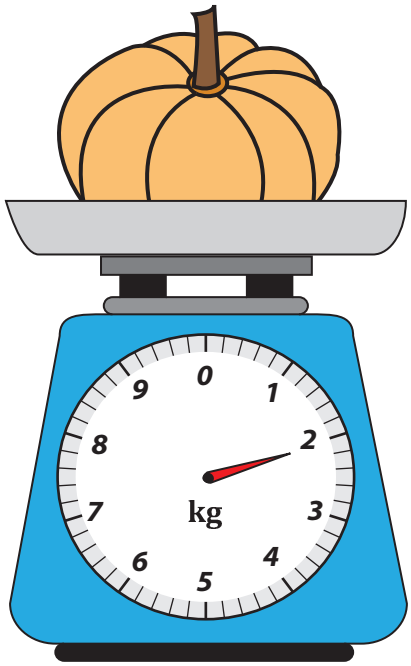

_____ kg

4)

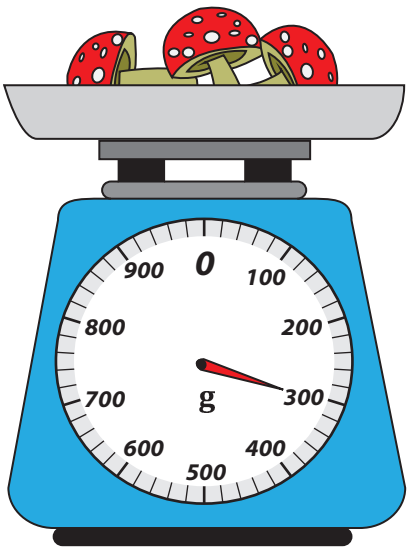

_____ g

5)

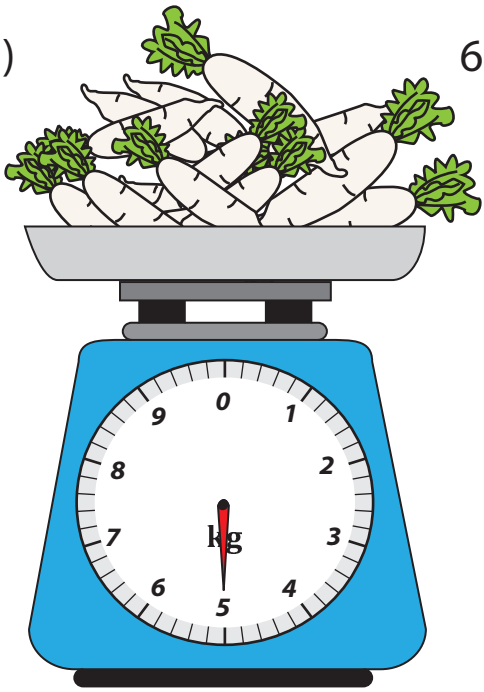

_____ kg

6)

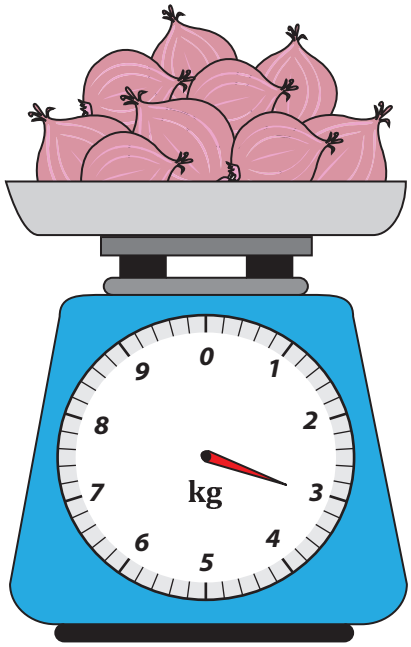

_____ kg

MEASURING WEIGHT

Name _____

Score _____

Answer key

MW:25

Use the pointer scale to weigh each item shown.

1)

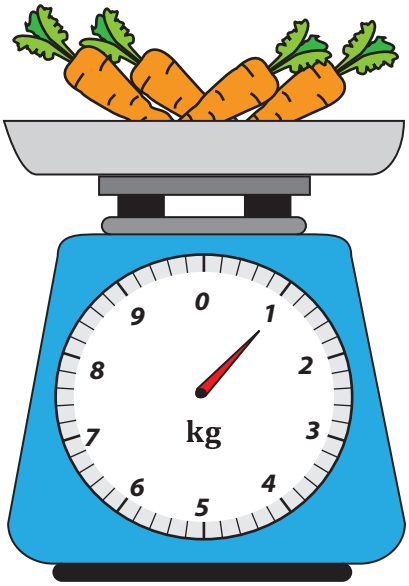

1 kg

2)

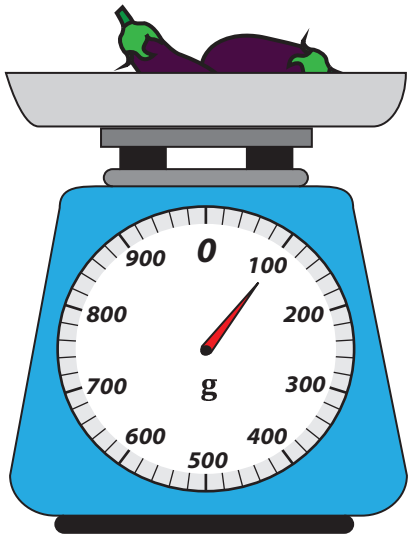

100 g

3)

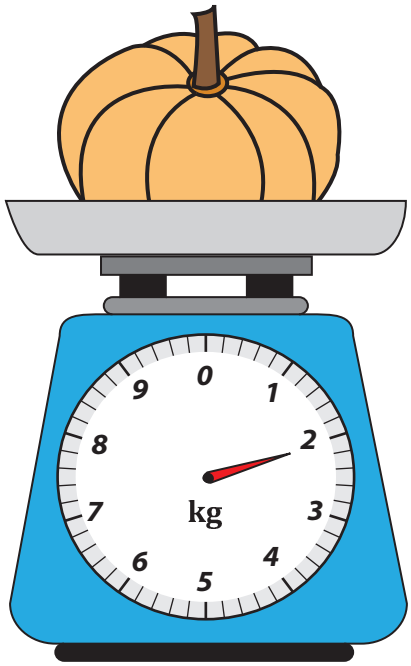

2 kg

4)

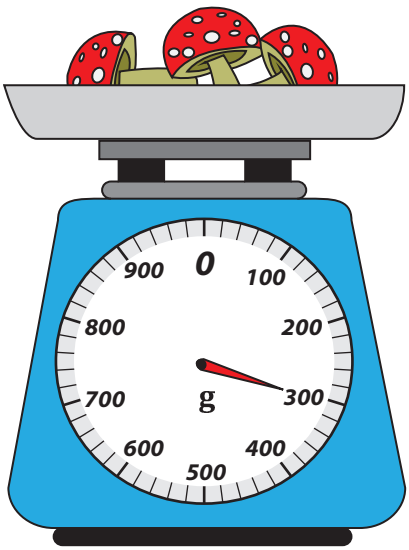

300 g

5)

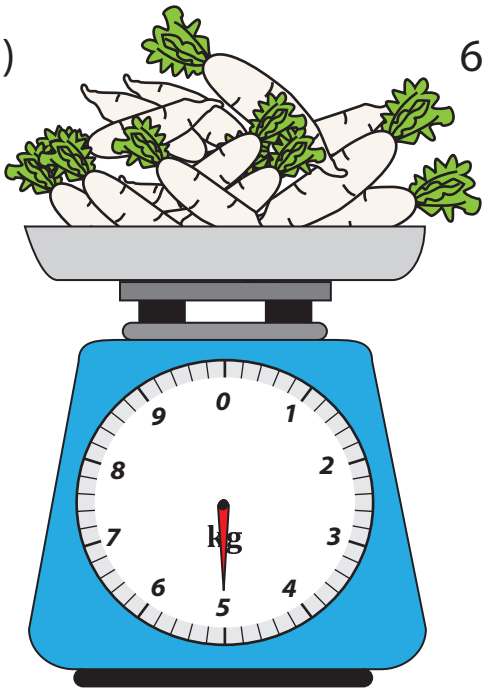

5 kg

6)

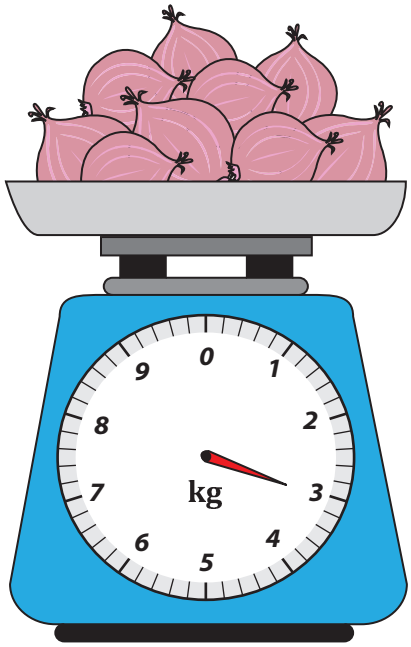

3 kg