MEASURING WEIGHT

Name _____

Score _____

MW:24

Use the pointer scale to weigh each item shown.

1)

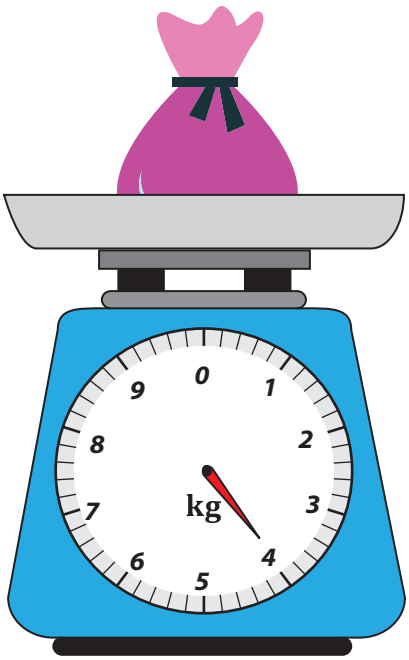

_____ kg

2)

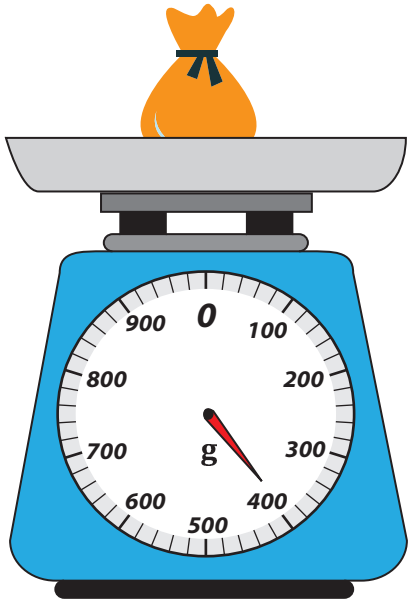

_____ g

3)

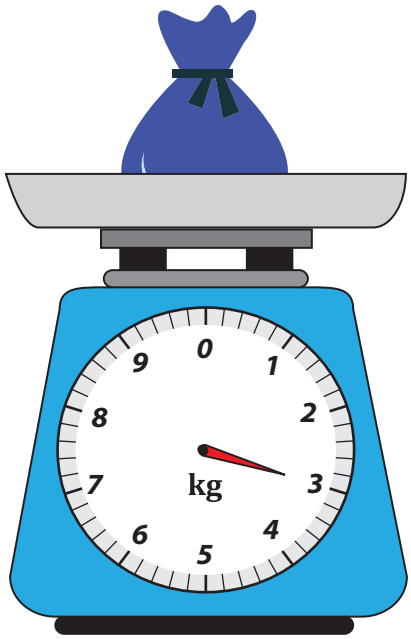

_____ kg

4)

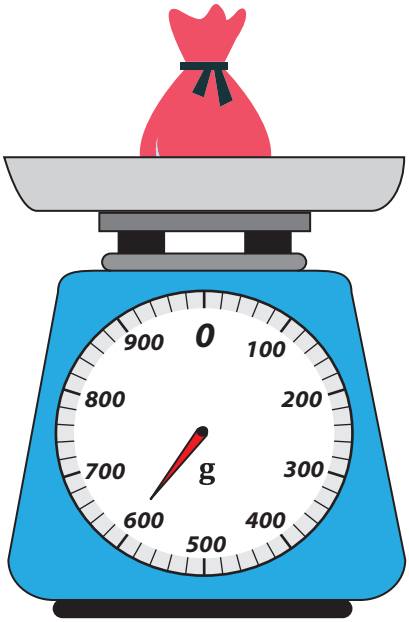

_____ g

5)

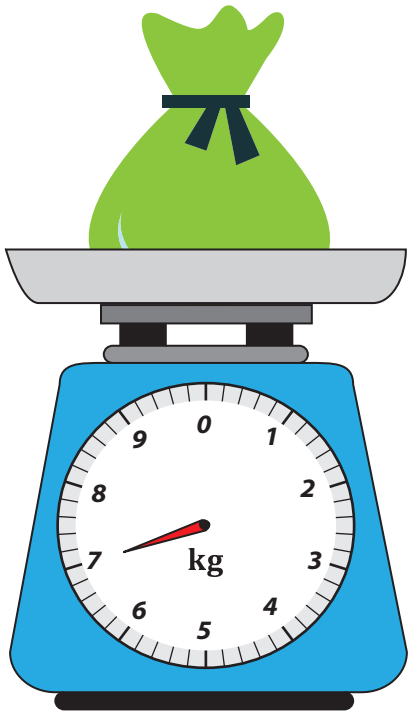

_____ kg

6)

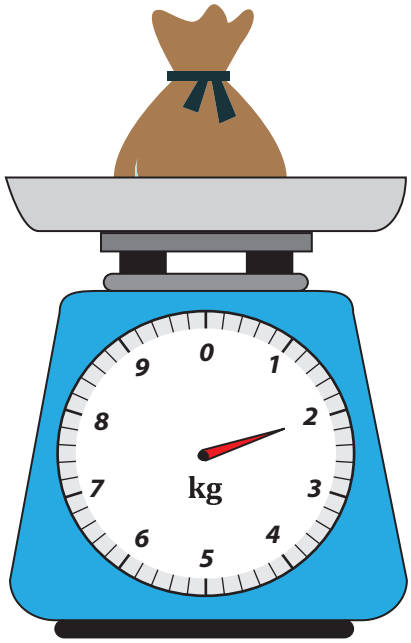

_____ kg

MEASURING WEIGHT

Name _____

Score _____

Answer key

MW:24

Use the pointer scale to weigh each item shown.

1)

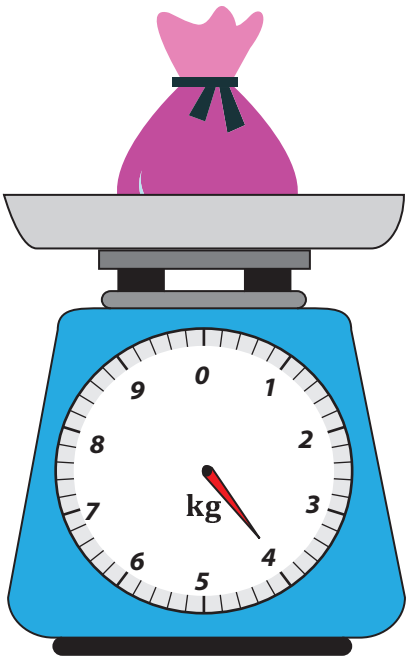

4 kg

2)

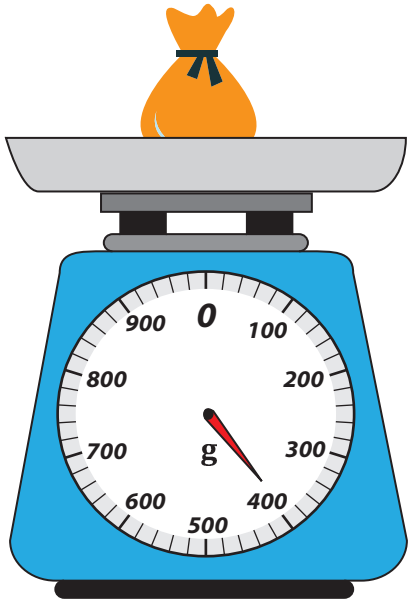

400 g

3)

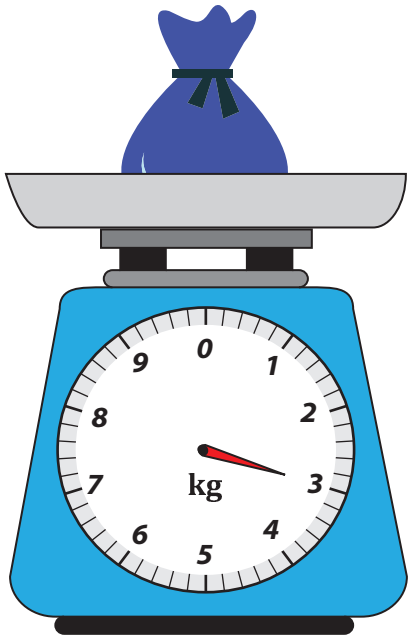

3 kg

4)

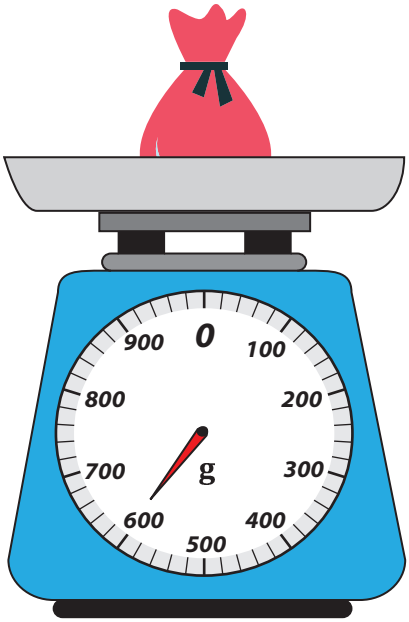

600 g

5)

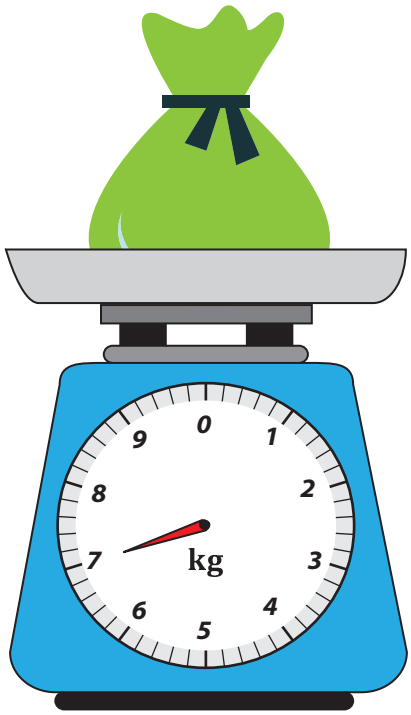

7 kg

6)

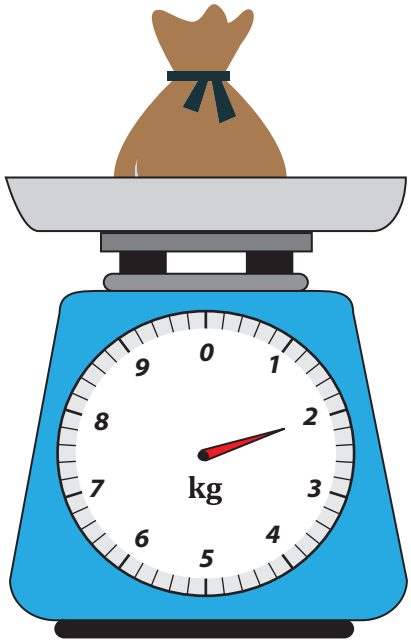

2 kg