MEASURING WEIGHT

Name _____

Score _____

MW:23

Measure the weight of the objects.

1)

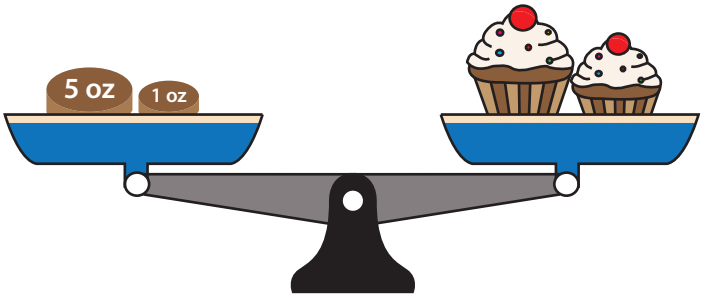

_____ oz

2)

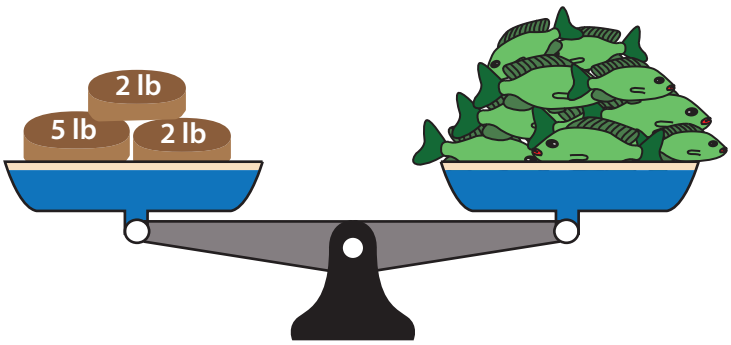

_____ lb

3)

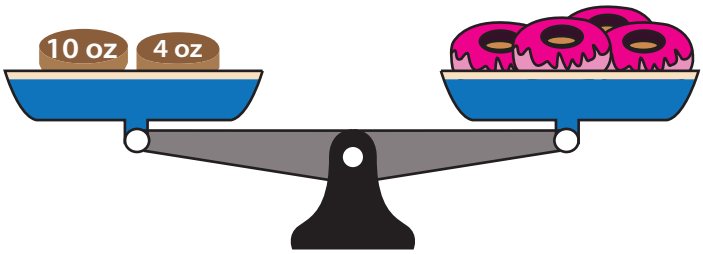

_____ oz

4)

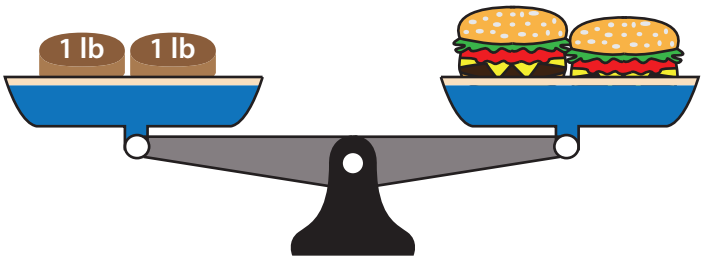

_____ lb

5)

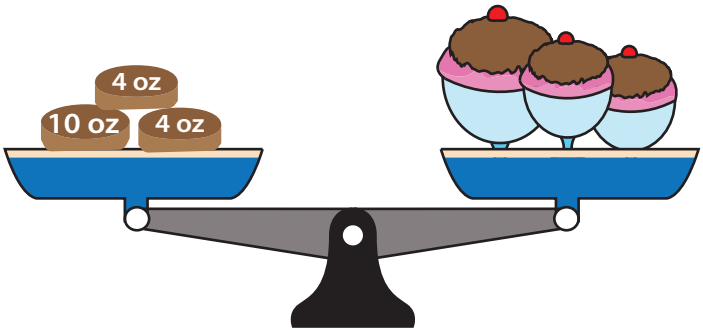

_____ oz

MEASURING WEIGHT

Name _____

Score _____

Answer key

MW:23

Measure the weight of the objects.

1)

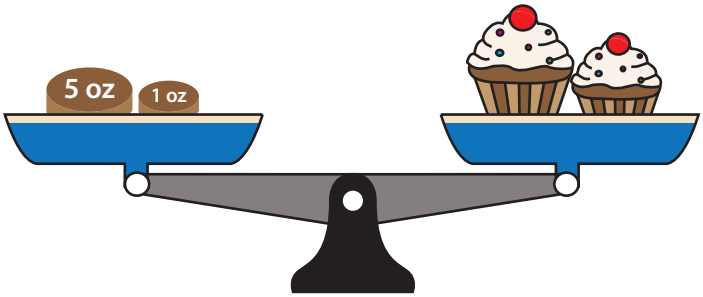

6 oz

2)

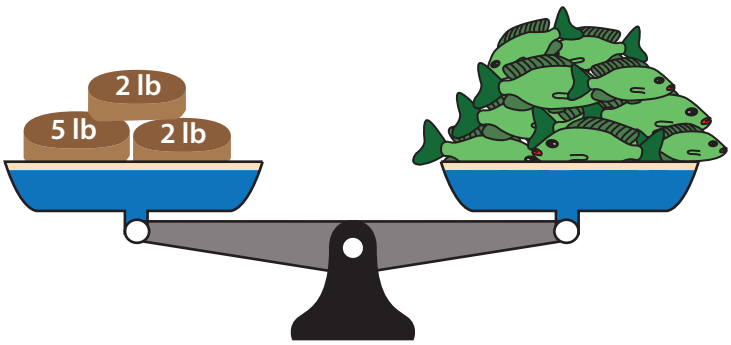

9 lb

3)

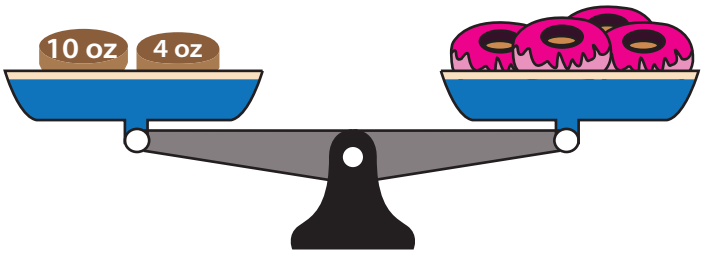

14 oz

4)

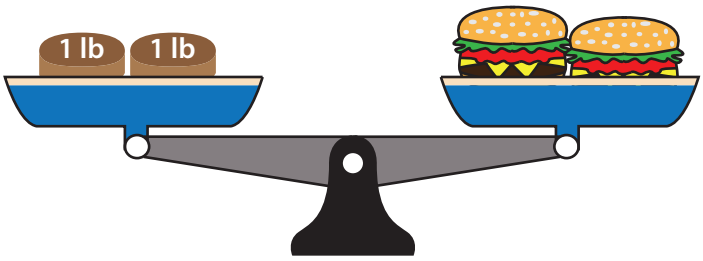

2 lb

5)

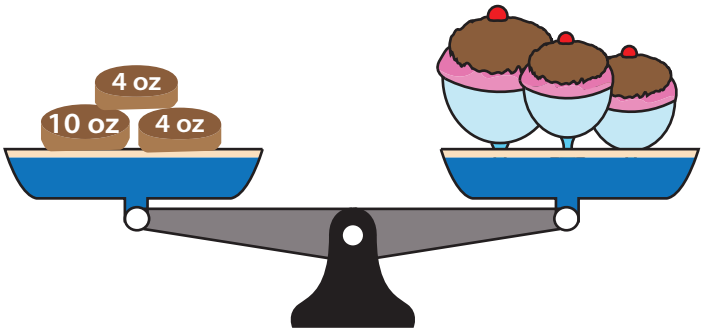

18 oz