



MEASURING WEIGHT

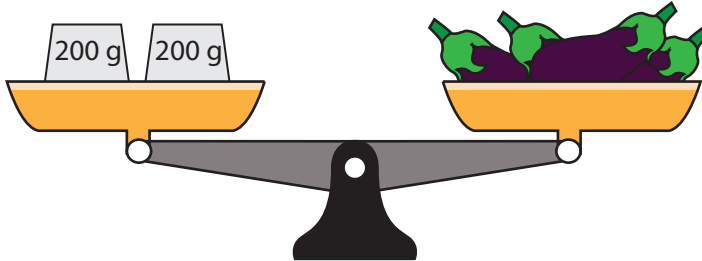
Name _____

Score _____

MW:20


Measure the weight of the objects.

1)



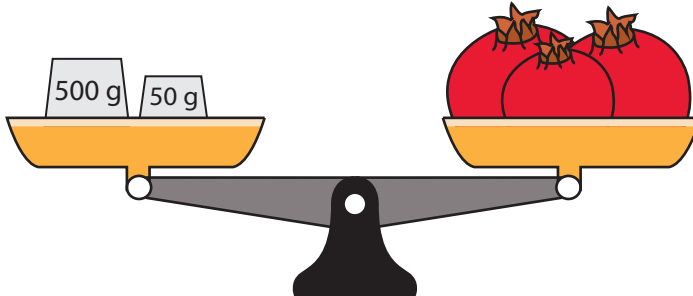
_____ g

2)




_____ kg

3)




_____ g

4)



_____ kg

5)



_____ g



MEASURING WEIGHT

Name _____

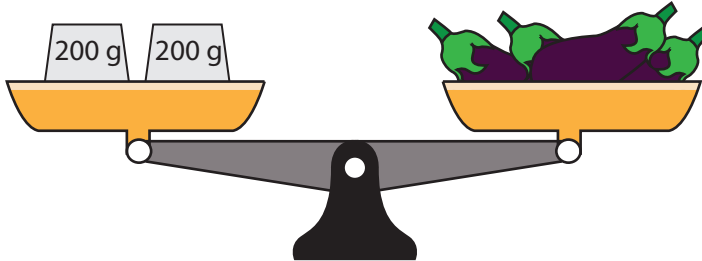
Score _____

Answer key

MW:20


Measure the weight of the objects.

1)



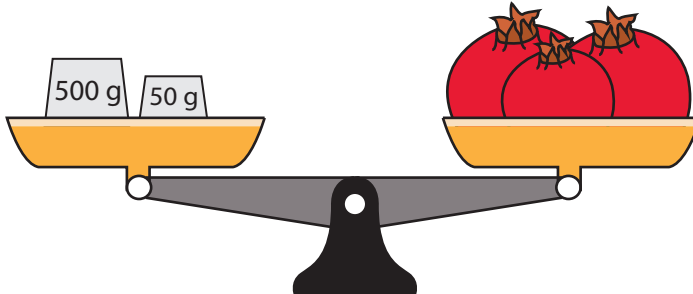
400 g

2)




4 kg

3)




550 g

4)



1 kg

5)



300 g