MEASURING LENGTH

Name _____

Score _____

ML:29

What reading does the arrow pointer indicate?

1)

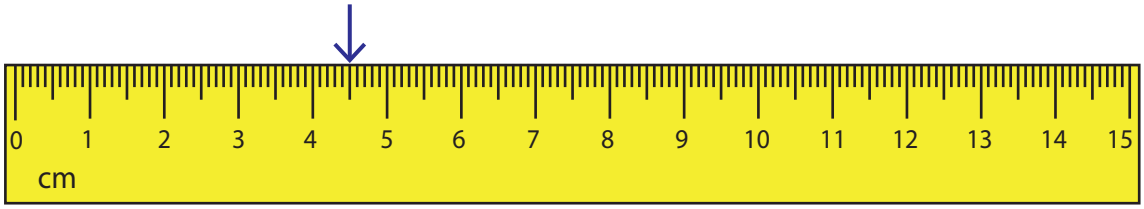

4.5 cm

2)

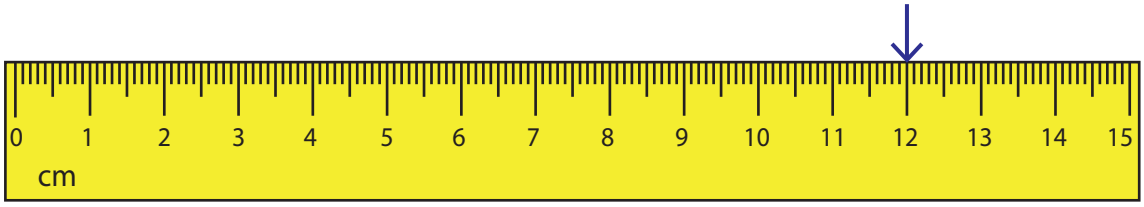

_____

3)

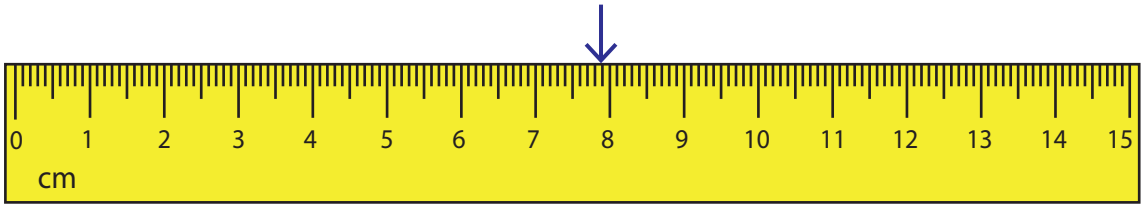

_____

4)

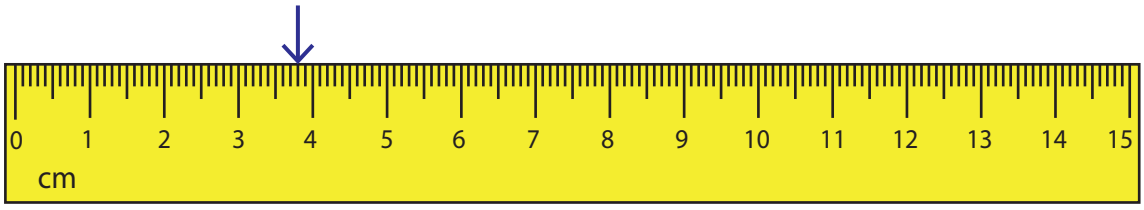

_____

5)

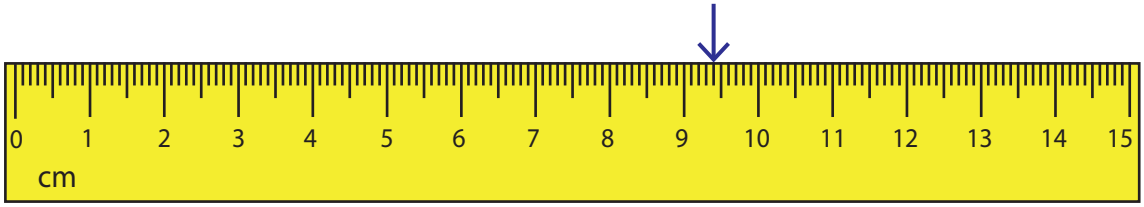

_____

6)

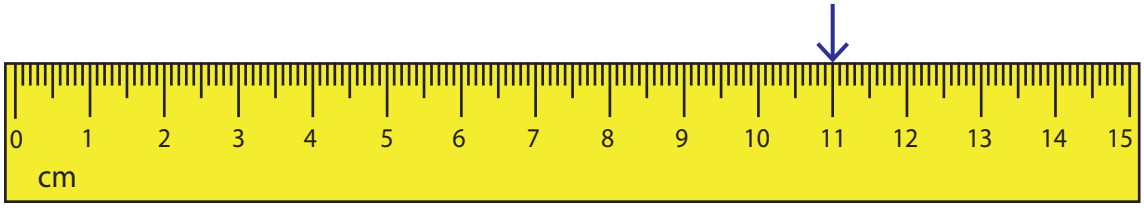

_____

MEASURING LENGTH

Name _____

Score _____

Answer key

ML:29

What reading does the arrow pointer indicate?

1)

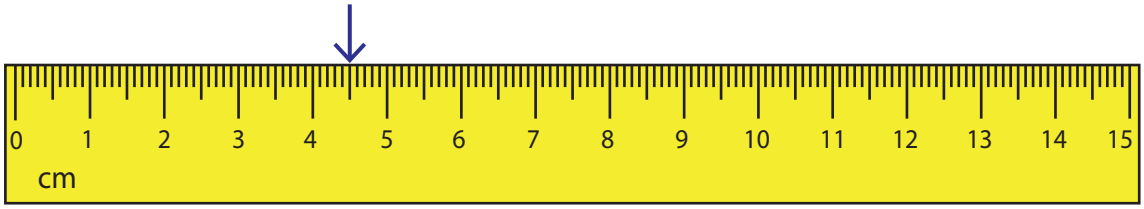

4.5 cm

2)

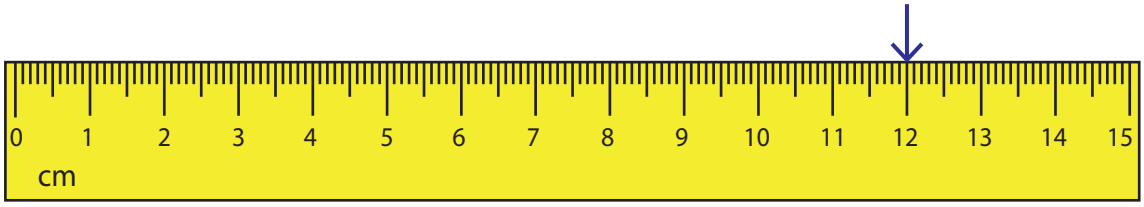

12 cm

3)

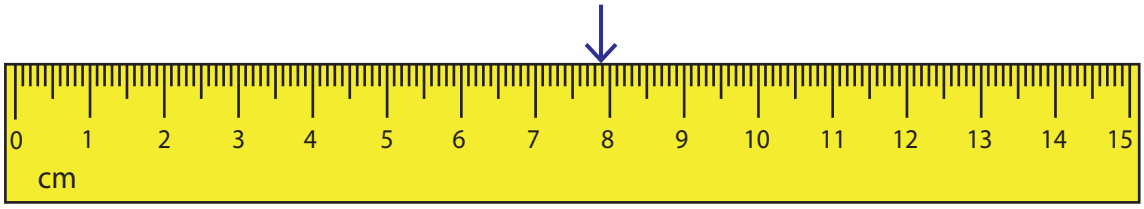

7.9 cm

4)

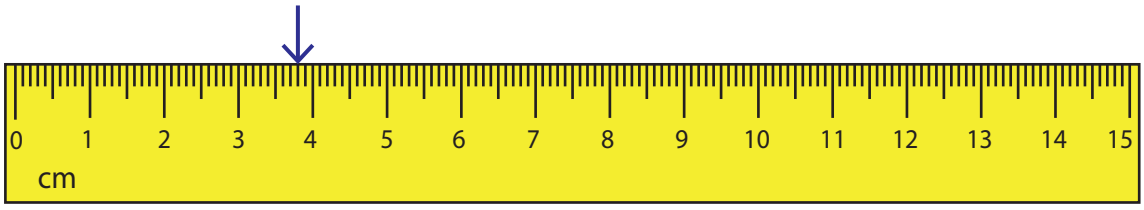

3.8 cm

5)

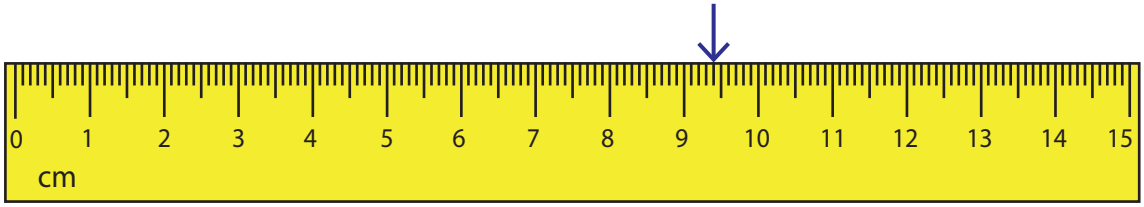

9.4 cm

6)

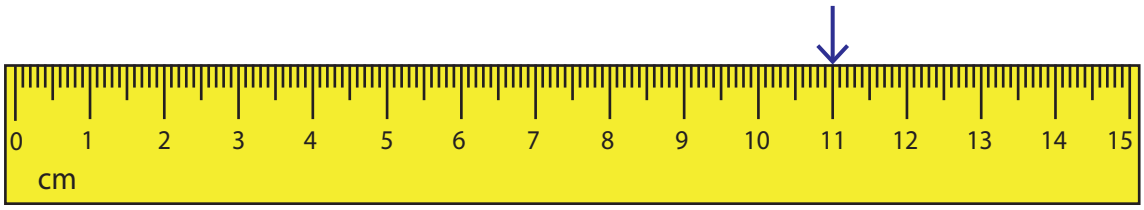

11 cm