MEASURING LENGTH

Name _____

Score _____

ML:13

Measure the length of each ribbon and note down the exact length. (Quarter, Half and Three-fourth).

1)

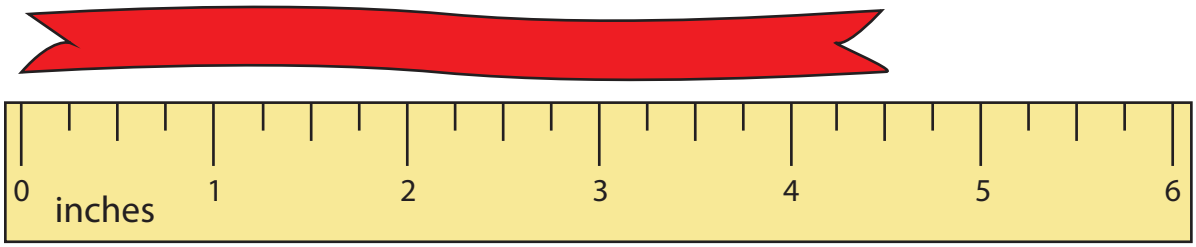

_____

2)

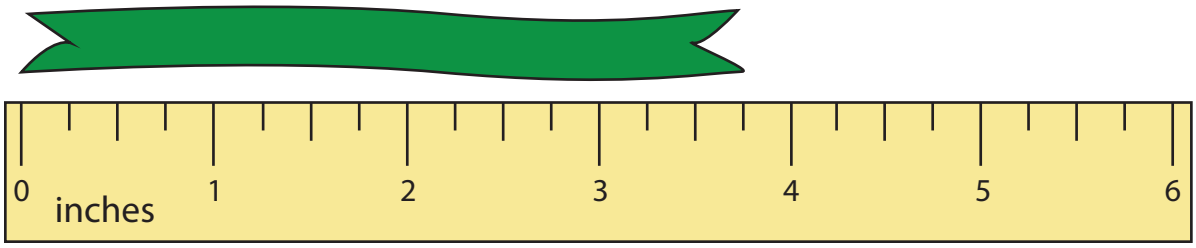

_____

3)

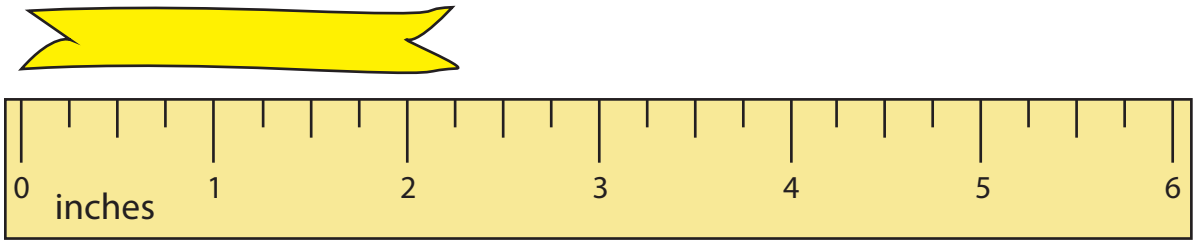

_____

4)

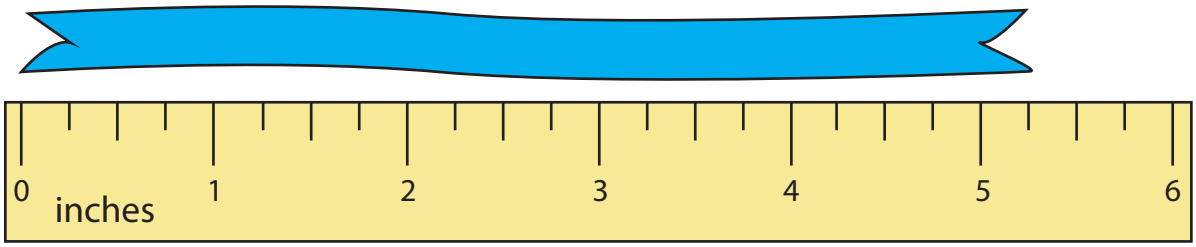

_____

MEASURING LENGTH

Answer key

Name _____

Score _____

ML:13

Measure the length of each ribbon and note down the exact length. (Quarter, Half and Three-fourth).

1)

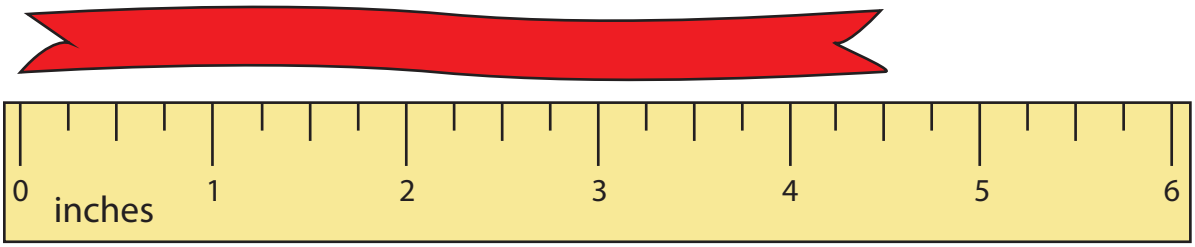

$4\frac{1}{2}$ or 4.5 in

2)

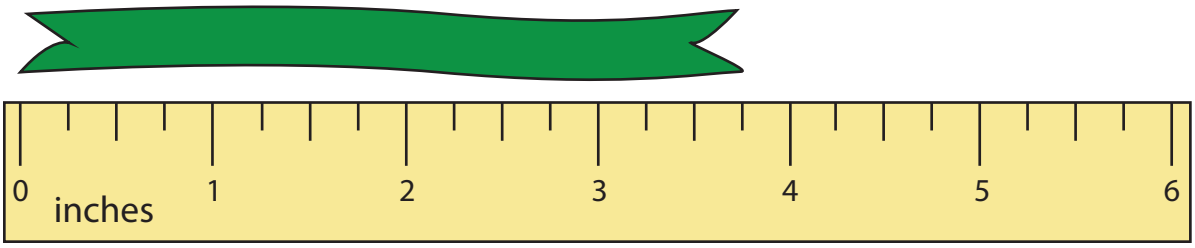

$3\frac{3}{4}$ or 3.75 in

3)

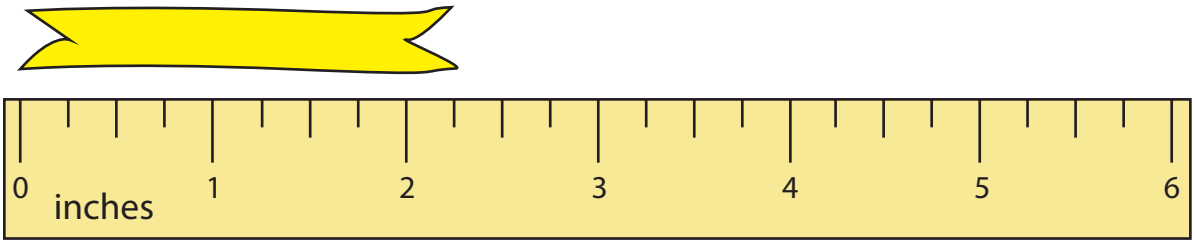

$2\frac{1}{4}$ or 2.25 in

4)

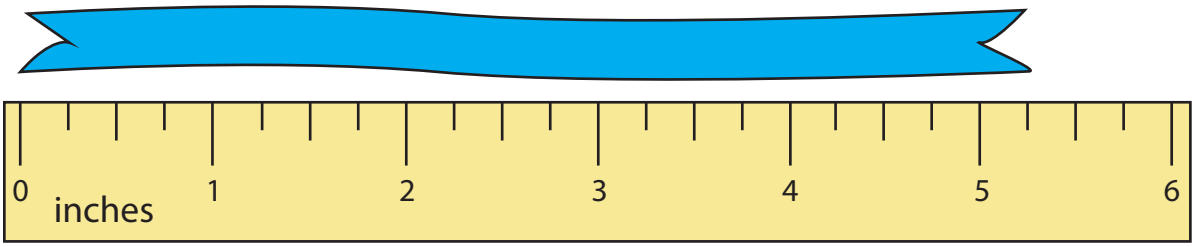

$5\frac{1}{4}$ or 5.25 in