MEASURING LENGTH

Name _____

Score _____

ML:12

Measure the length of the beads laid and write down their exact length.

1)

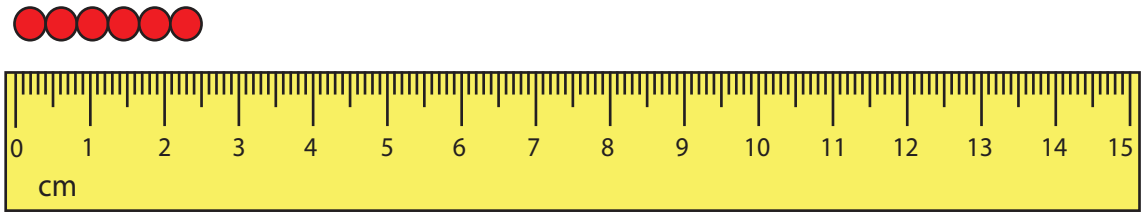

_____

2)

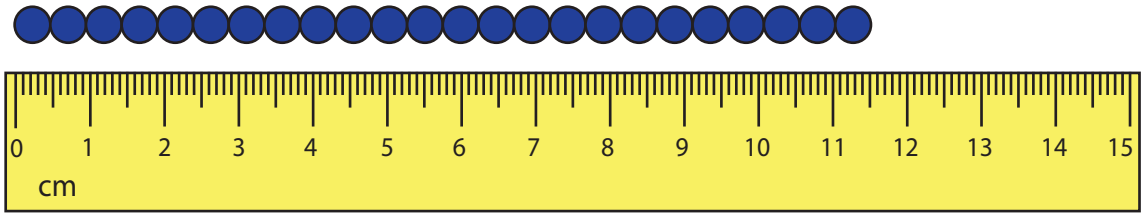

_____

3)

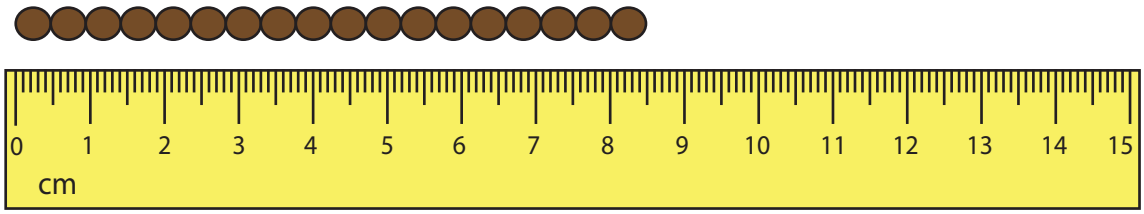

_____

4)

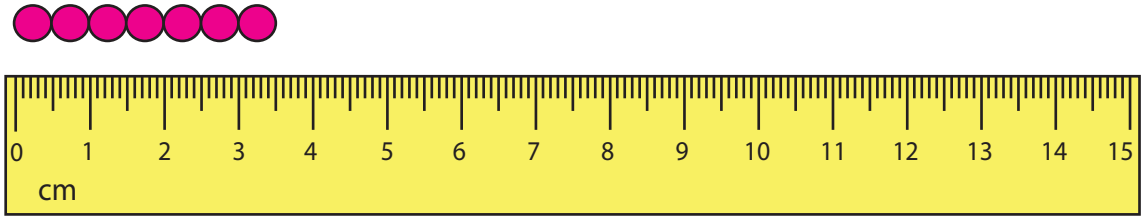

_____

MEASURING LENGTH

Name _____

Score _____

Answer key

ML:12

Measure the length of the beads laid and write down their exact length.

1) 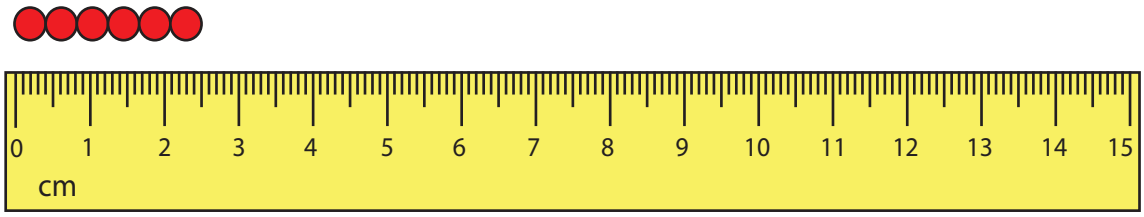

$2\frac{1}{2}$ or 2.5 cm

2) 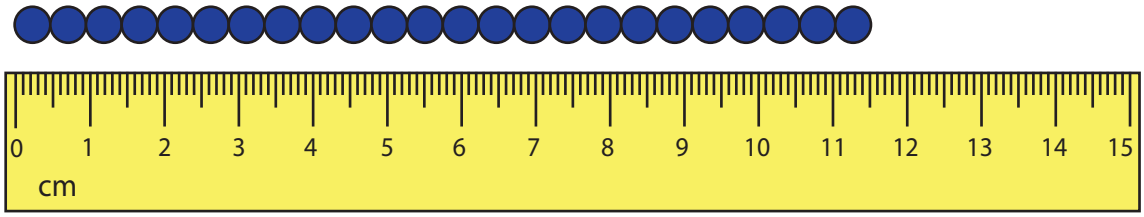

$11\frac{1}{2}$ or 11.5 cm

3) 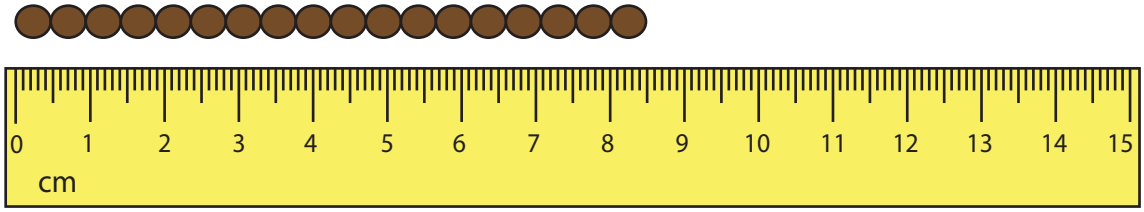

$8\frac{1}{2}$ or 8.5 cm

4) 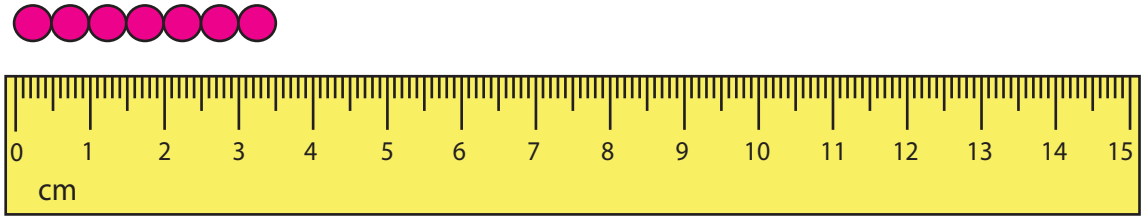

$3\frac{1}{2}$ or 3.5 cm