MEASURING LENGTH

Name _____

Score _____

ML:11

Measure the length of the beads laid and write down their exact length.

1)

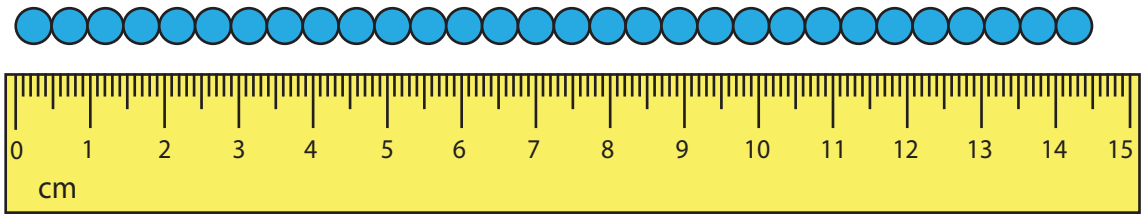

_____

2)

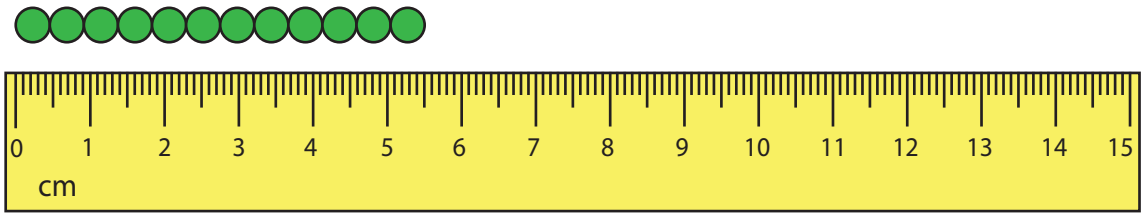

_____

3)

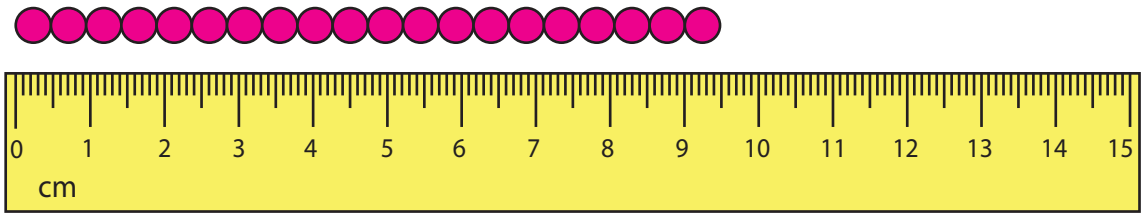

_____

4)

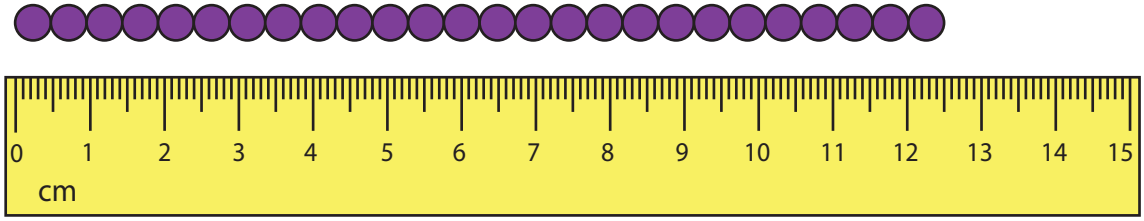

_____

MEASURING LENGTH

Name _____

Score _____

Answer key

ML:11

Measure the length of the beads laid and write down their exact length.

1)

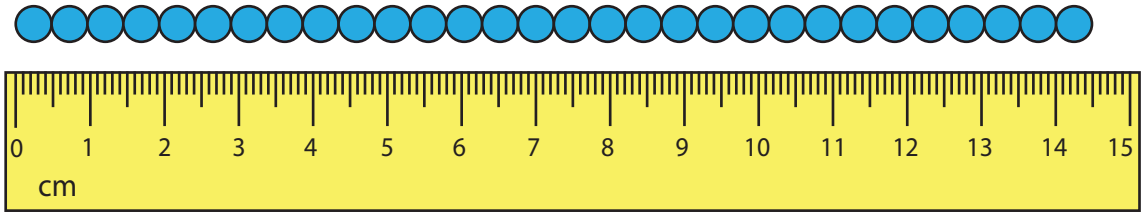

$14\frac{1}{2}$ or 14.5 cm

2)

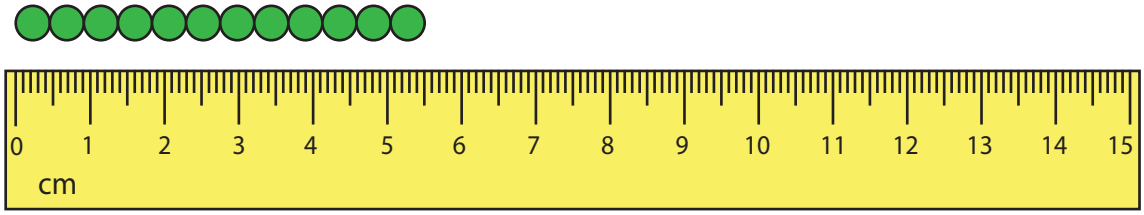

$5\frac{1}{2}$ or 5.5cm

3)

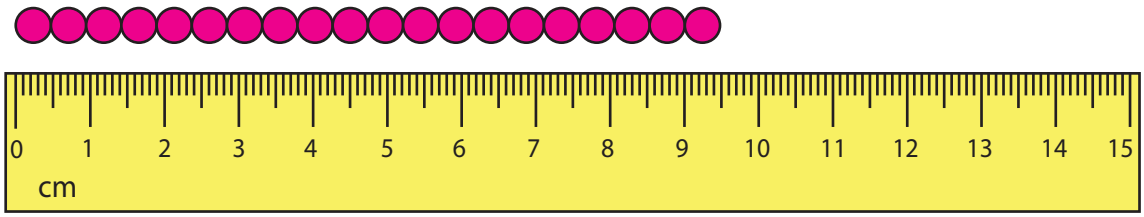

$9\frac{1}{2}$ or 9.5cm

4)

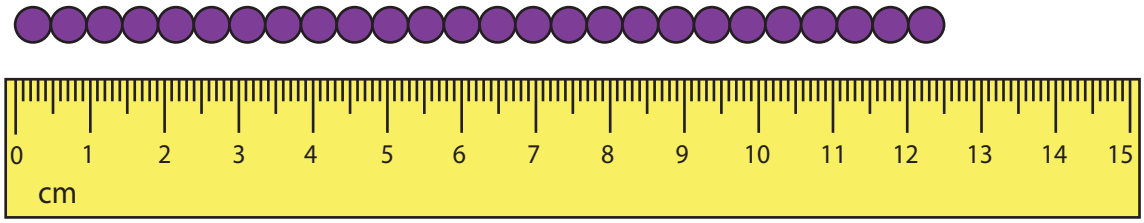

$12\frac{1}{2}$ or 12.5 cm