MEASURING LENGTH

Name _____

Score _____

ML:10

Measure the length of the beads laid and write down their exact length.

1)

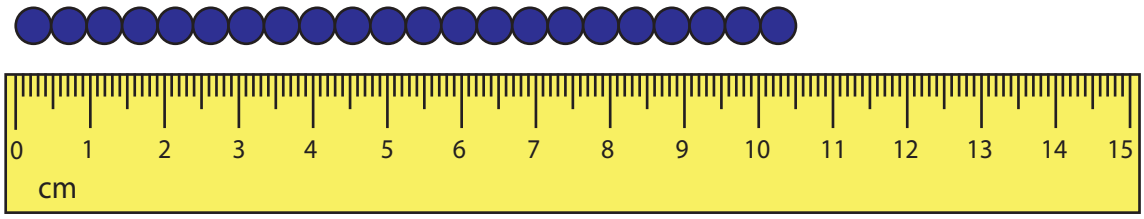

_____

2)

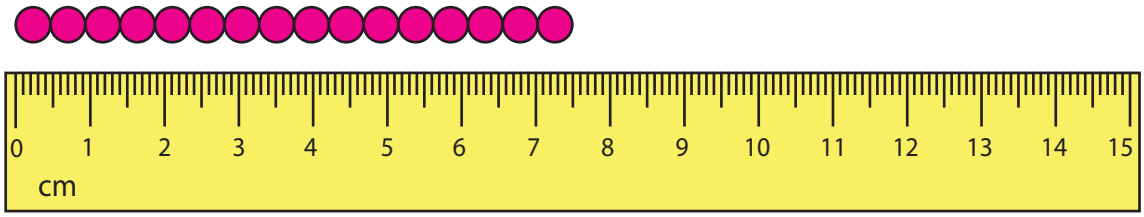

_____

3)

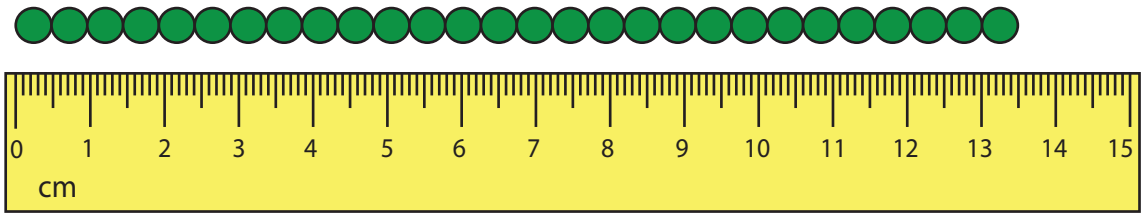

_____

4)

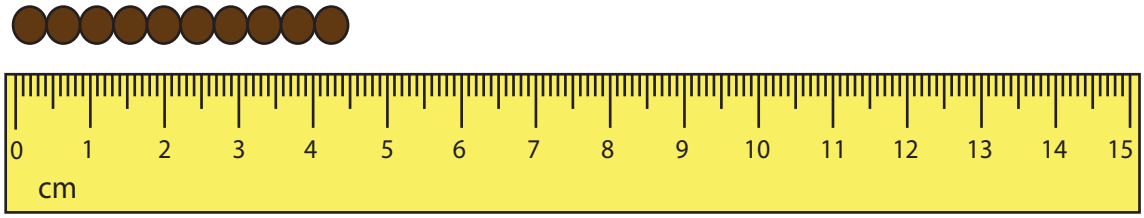

_____

MEASURING LENGTH

Name _____

Score _____

Answer key

ML:10

Measure the length of the beads laid and write down their exact length.

1) 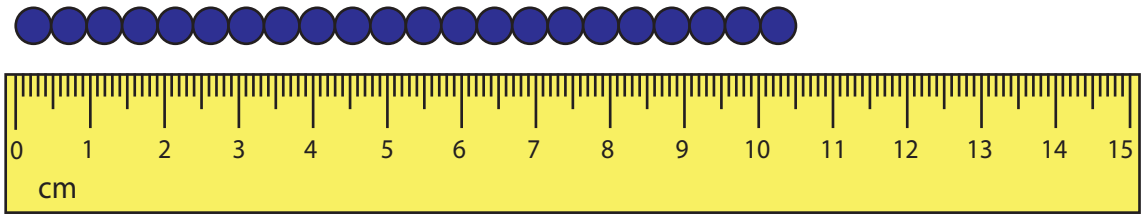

$10\frac{1}{2}$ or 10.5 cm

2) 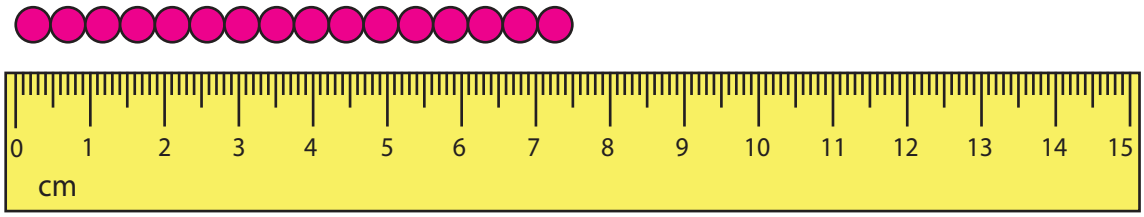

$7\frac{1}{2}$ or 7.5 cm

3) 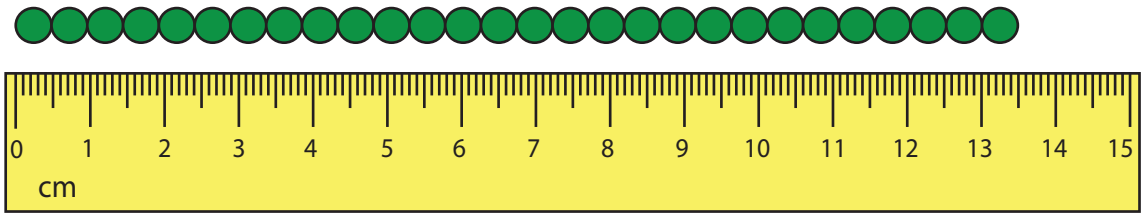

$13\frac{1}{2}$ or 13.5 cm

4) 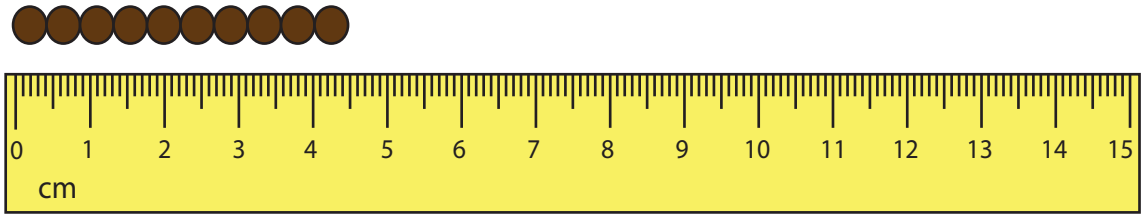

$4\frac{1}{2}$ or 4.5 cm