Measuring Capacity

Name _____

Score _____

MC:44

1) How many more litres of liquid should be added to each cylinder to reach 88 mL?

a)

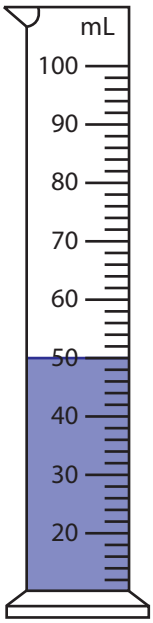

b)

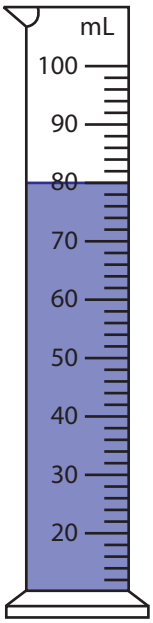

2) How many more litres of liquid should be added to each can to reach 800 mL?

a)

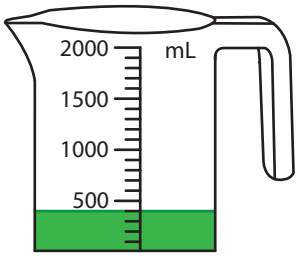

b)

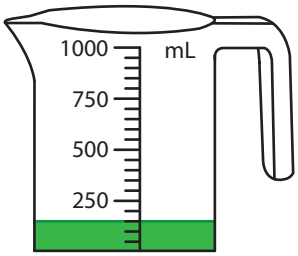

3) Add 1.2 L liquid to each can. Record the new reading.

a)

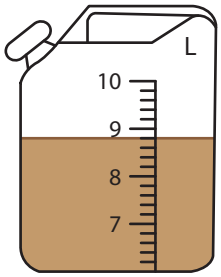

b)

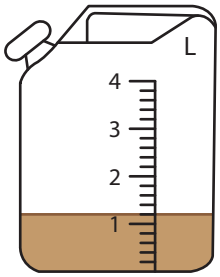

Measuring Capacity

Name _____

Score _____

Answer key

MC:44

1) How many more litres of liquid should be added to each cylinder to reach 88 mL?

a)

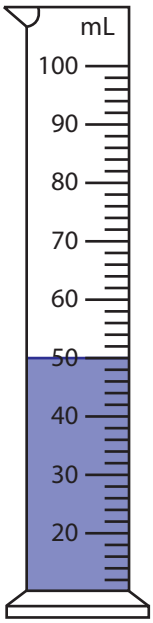

38 mL

b)

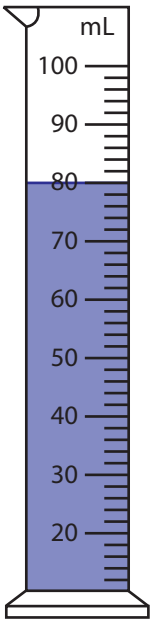

8 mL

2) How many more litres of liquid should be added to each can to reach 800 mL?

a)

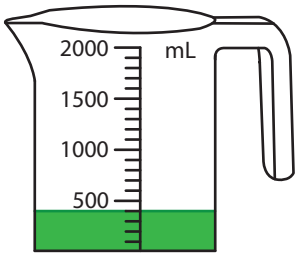

400 mL

b)

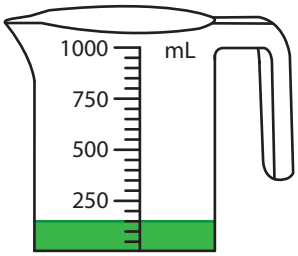

650 mL

3) Add 1.2 L liquid to each can. Record the new reading.

a)

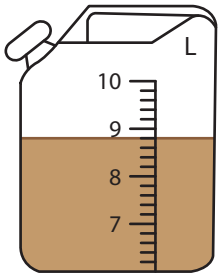

10 L

b)

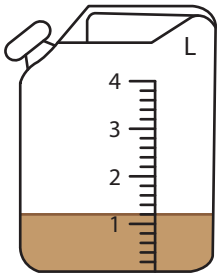

2.4 L