



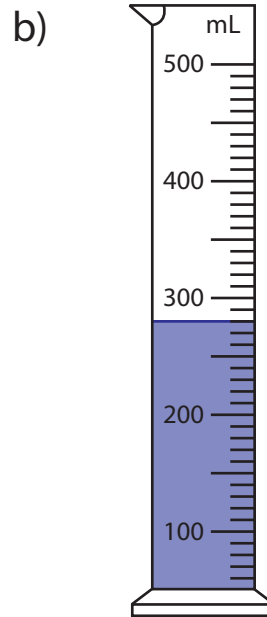
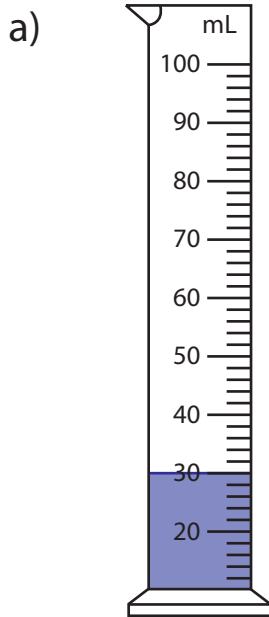
Measuring Capacity

Name _____

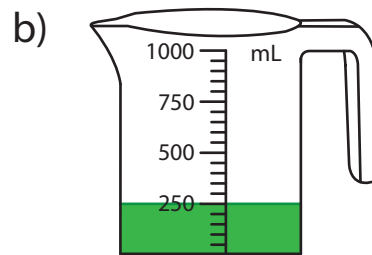
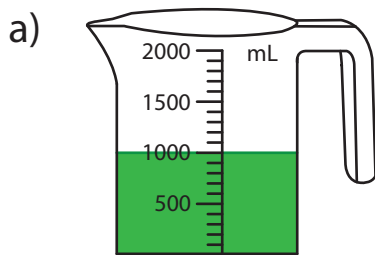
Score _____

MC:43


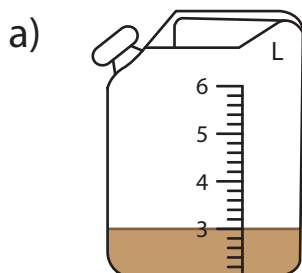
1) Add 50 mL liquid to each cylinder. Record the new reading.



2) Remove 200 mL liquid from each cylinder. Record the new reading.



3) How many more litres of liquid should be added to each can to reach 6L?





Measuring Capacity

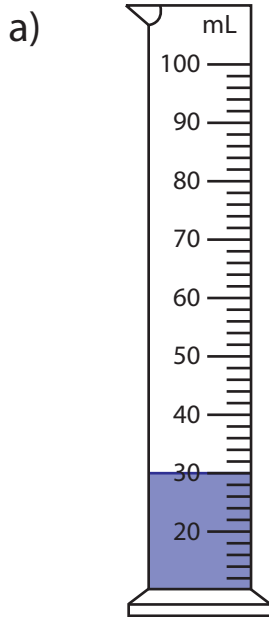
Name _____

Score _____

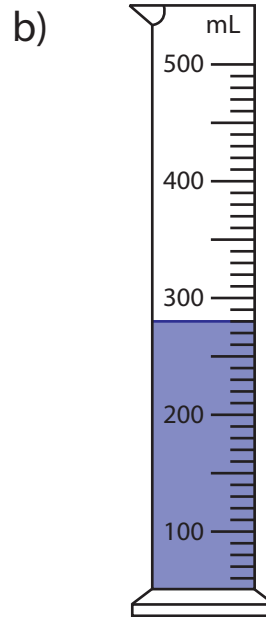
Answer key

MC:43

1) Add 50 mL liquid to each cylinder. Record the new reading.

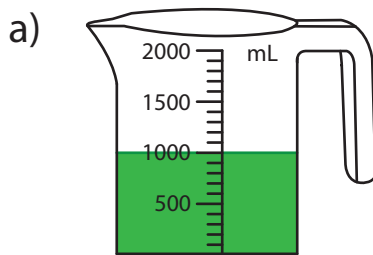


80 mL

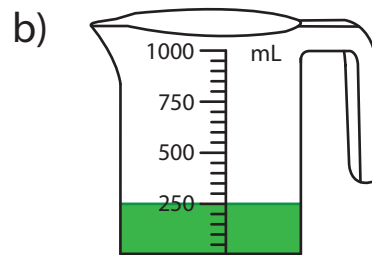


330 mL

2) Remove 200 mL liquid from each cylinder. Record the new reading.




800 mL

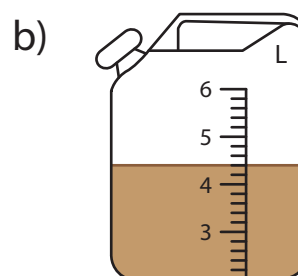


50 mL

3) How many more litres of liquid should be added to each can to reach 6L?



3 L



1.6 L