Measuring Capacity

Name _____

Score _____

MC:24

Calculate the capacity of each item.

1)

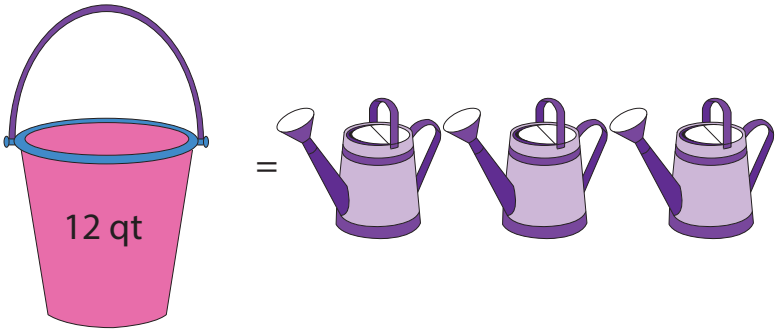

Capacity of 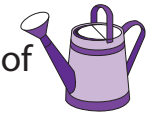 = 4 qt

2)

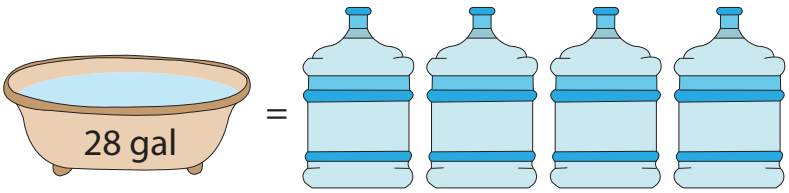

Capacity of 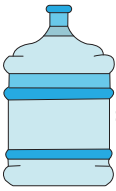 = _____ gal

3)

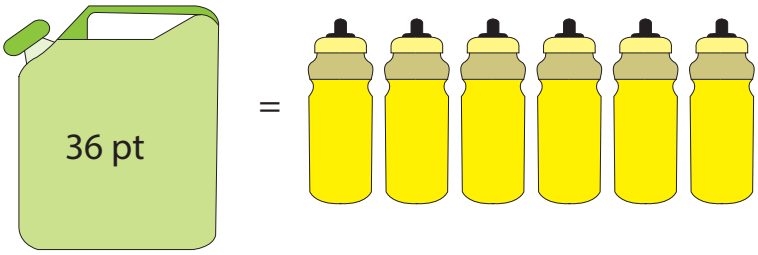

Capacity of 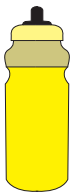 = _____ pt

4)

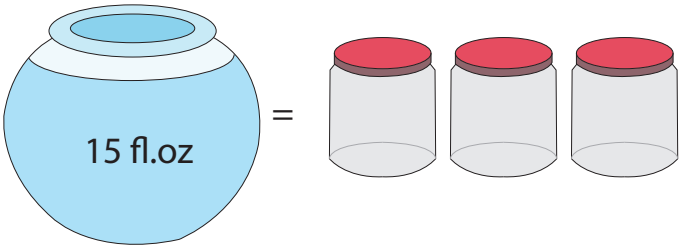

Capacity of 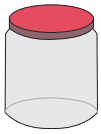 = _____ fl.oz

5)

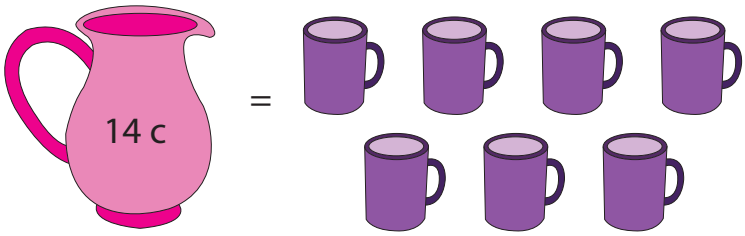

Capacity of 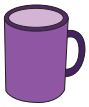 = _____ c

Measuring Capacity

Answer key

Name _____

Score _____

MC:24

Calculate the capacity of each item.

1) 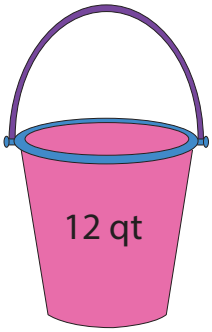

= 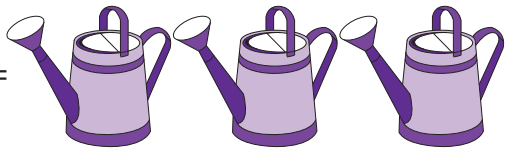

Capacity of 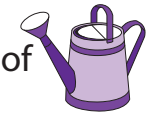 = **4** qt

2) 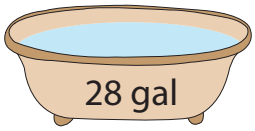

= 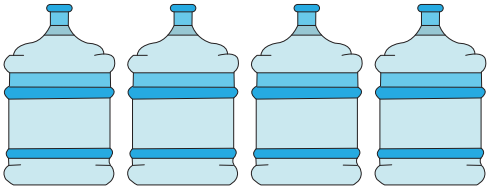

Capacity of 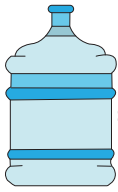 = **7** gal

3) 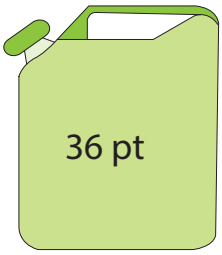

= 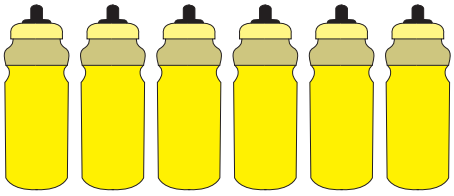

Capacity of 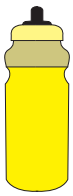 = **6** pt

4) 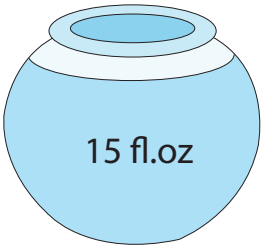

= 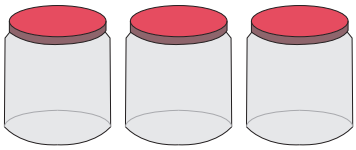

Capacity of 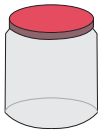 = **5** fl.oz

5) 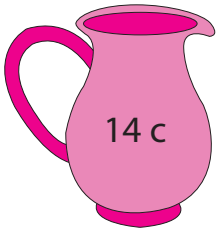

= 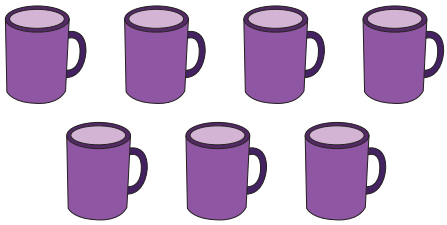

Capacity of 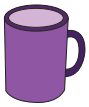 = **2** c