



# Measuring Capacity


Name \_\_\_\_\_

Score \_\_\_\_\_

MC:23

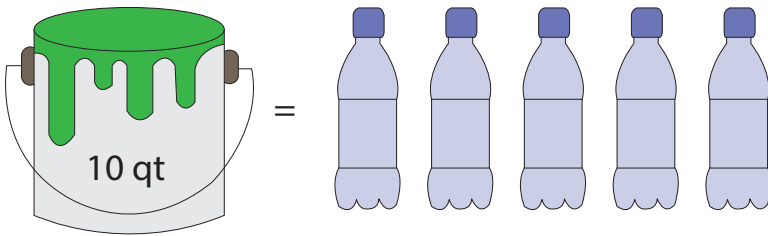
Calculate the capacity of each item.

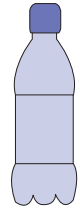
1)



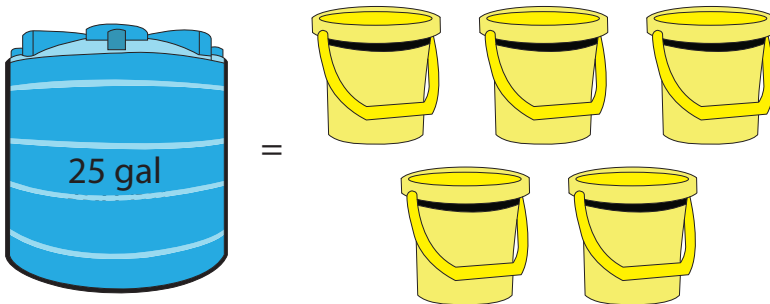
Capacity of  =  c


2)



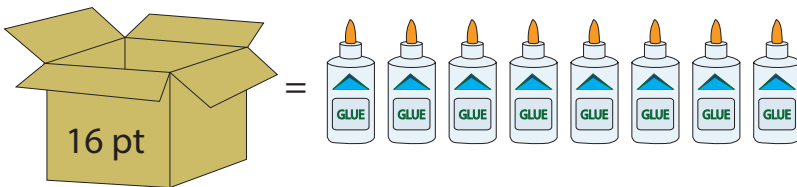
Capacity of  =  qt

3)




Capacity of  =  gal


4)



Capacity of  =  pt

5)



Capacity of  =  fl.oz



# Measuring Capacity

Name \_\_\_\_\_


Score \_\_\_\_\_

## Answer key

MC:23

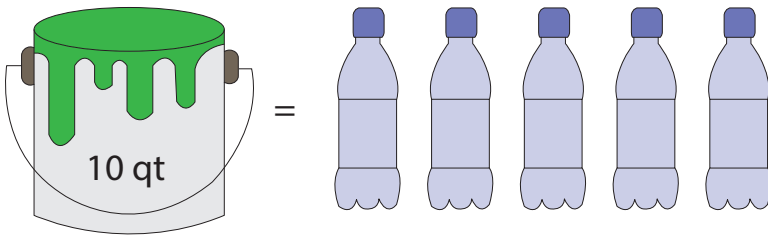
Calculate the capacity of each item.

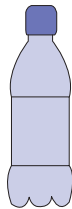
1)



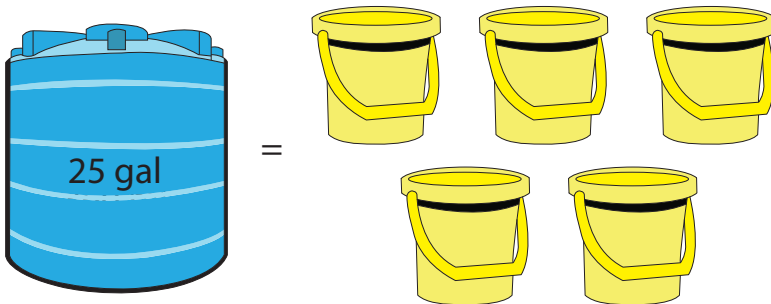
Capacity of  =  c


2)



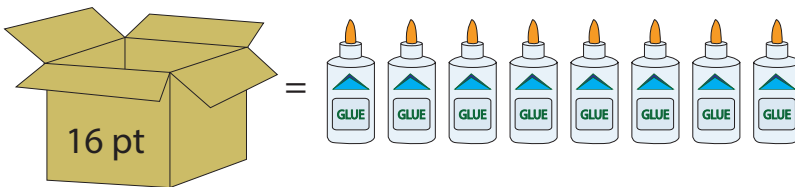
Capacity of  =  qt

3)




Capacity of  =  gal


4)



Capacity of  =  pt

5)



Capacity of  =  fl.oz