Capacity
More than / Less than

Name _____

Score _____

MC:06

Circle the objects whose capacity is less than 500 milliliters.

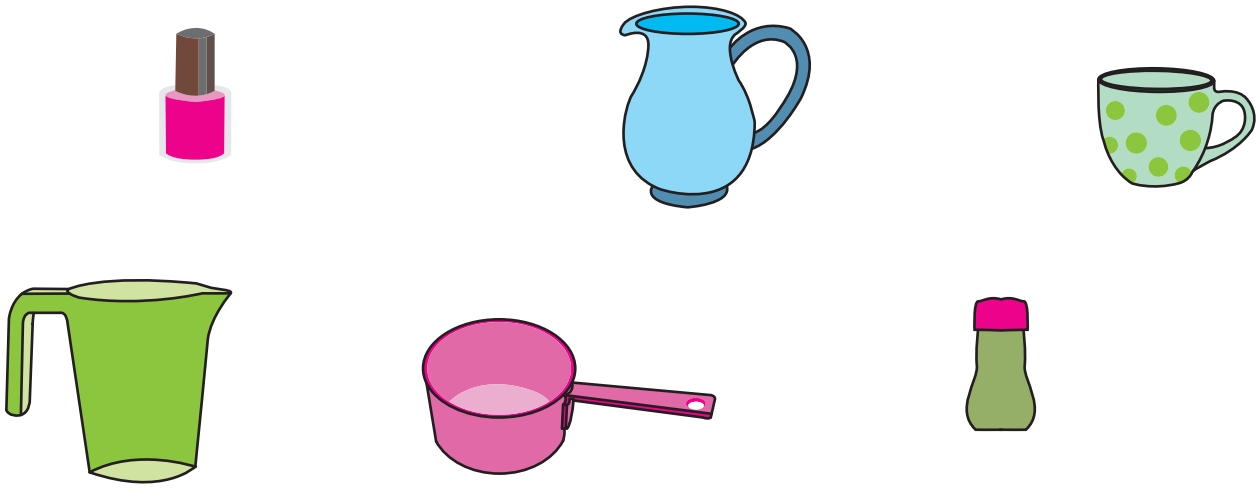

Circle the objects whose capacity is more than 500 milliliters.

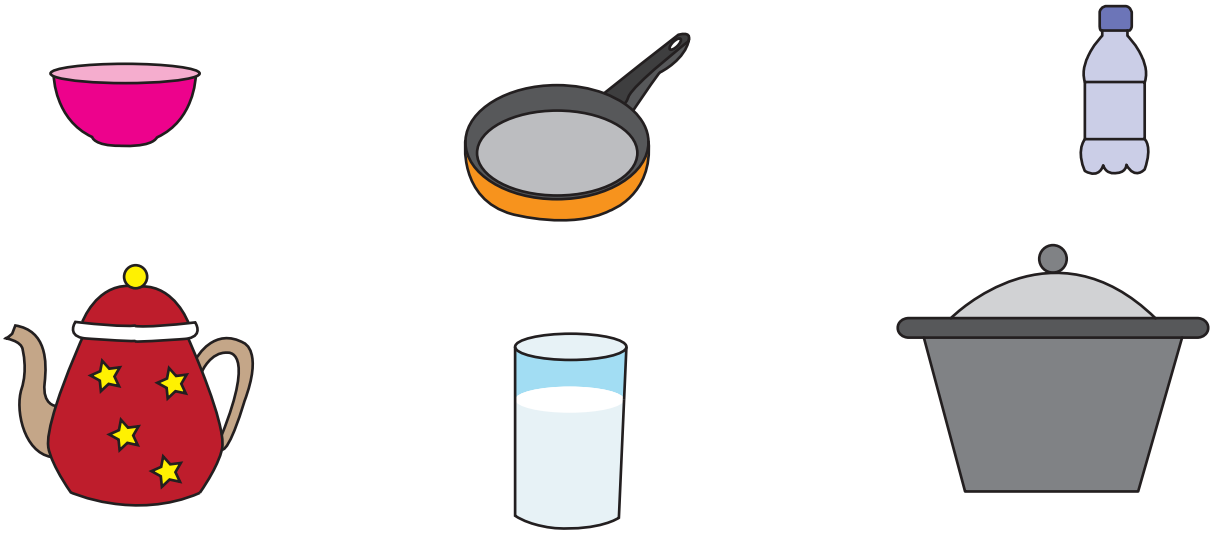

Do the objects shown below hold more than 1 liter.

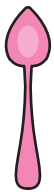	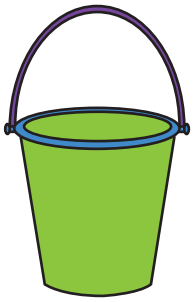	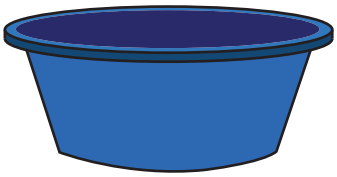
Yes / No	Yes / No	Yes / No

Capacity
More than / Less than

Answer key

Name _____

Score _____

MC:06

Circle the objects whose capacity is less than 500 milliliters.

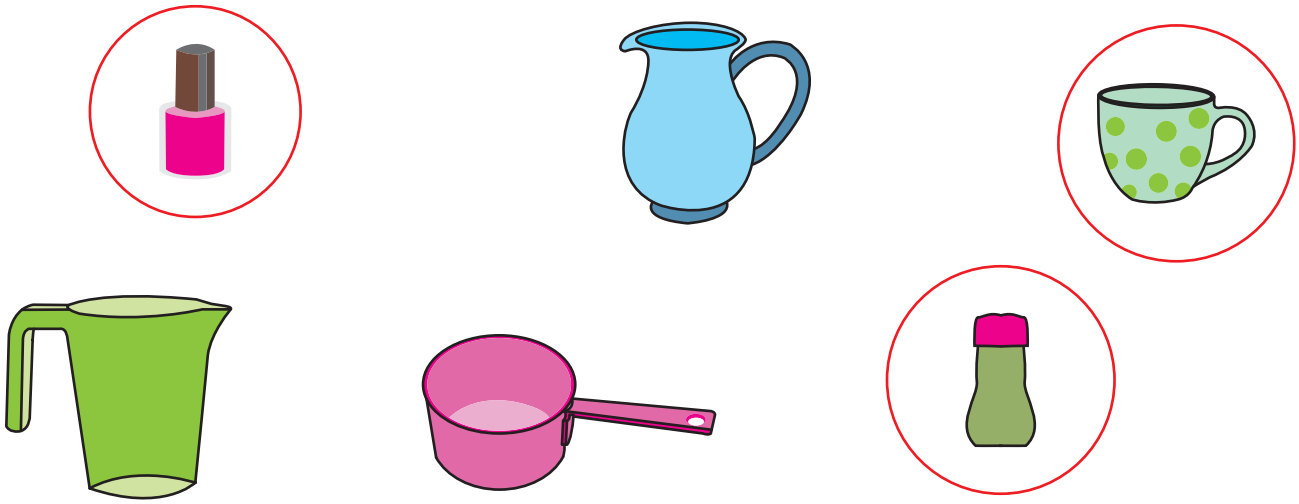

Circle the objects whose capacity is more than 500 milliliters.

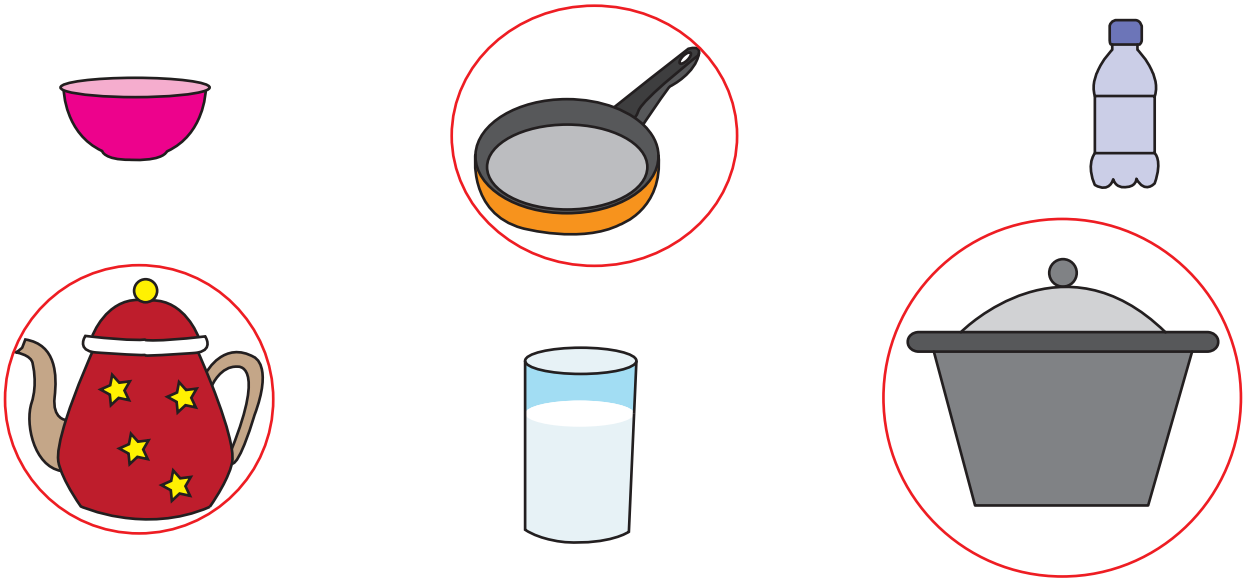

Do the objects shown below hold more than 1 liter.

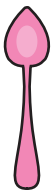

Yes / ~~No~~

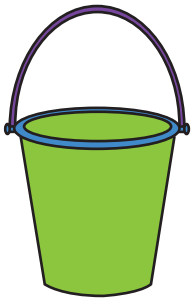

~~Yes~~ / No

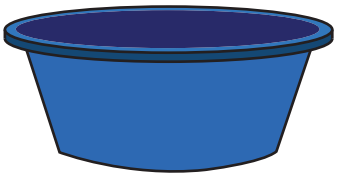

~~Yes~~ / No