More vs Less

Name _____

Score _____

BMS:I:29

Check mark the group which is more in number and cross out the group which is less in number.

1)

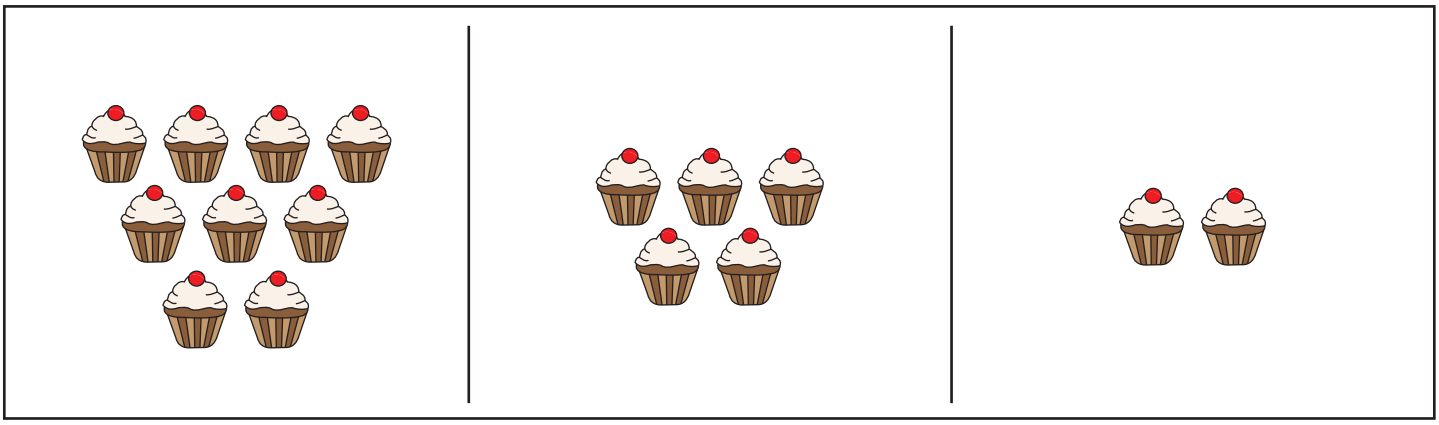

2)

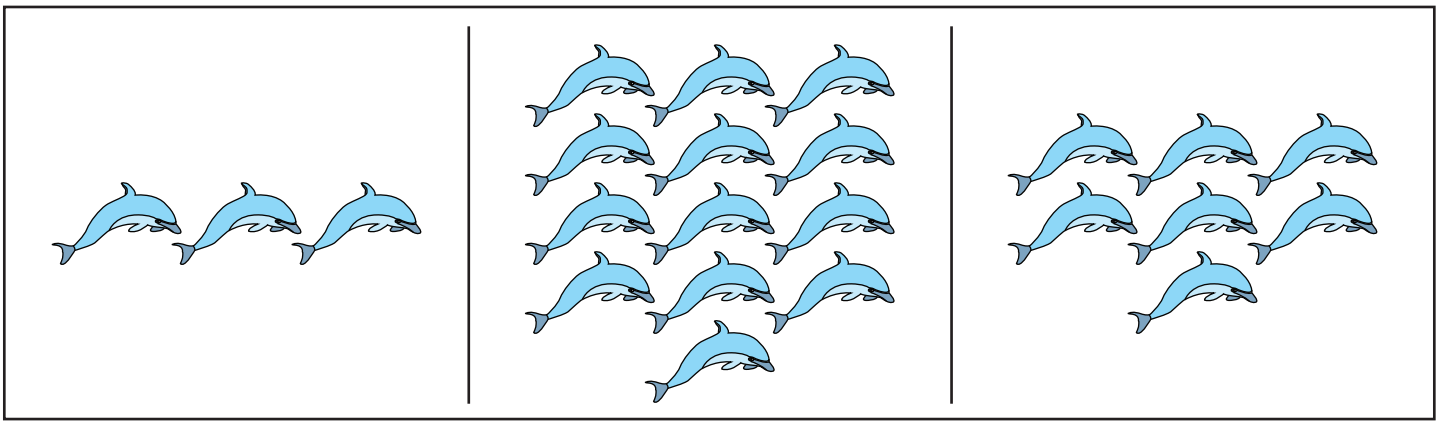

3)

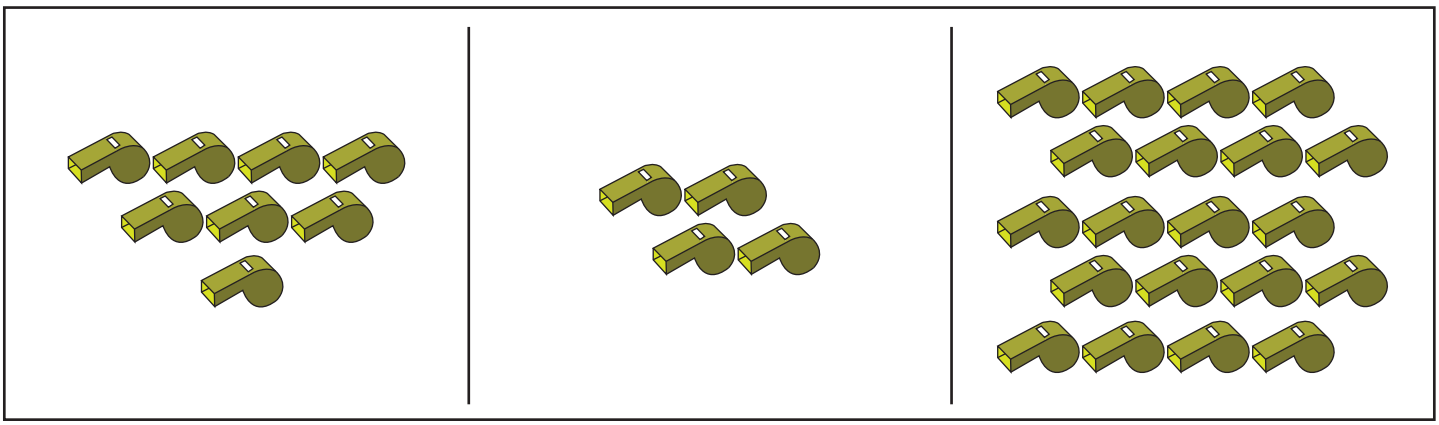

4)

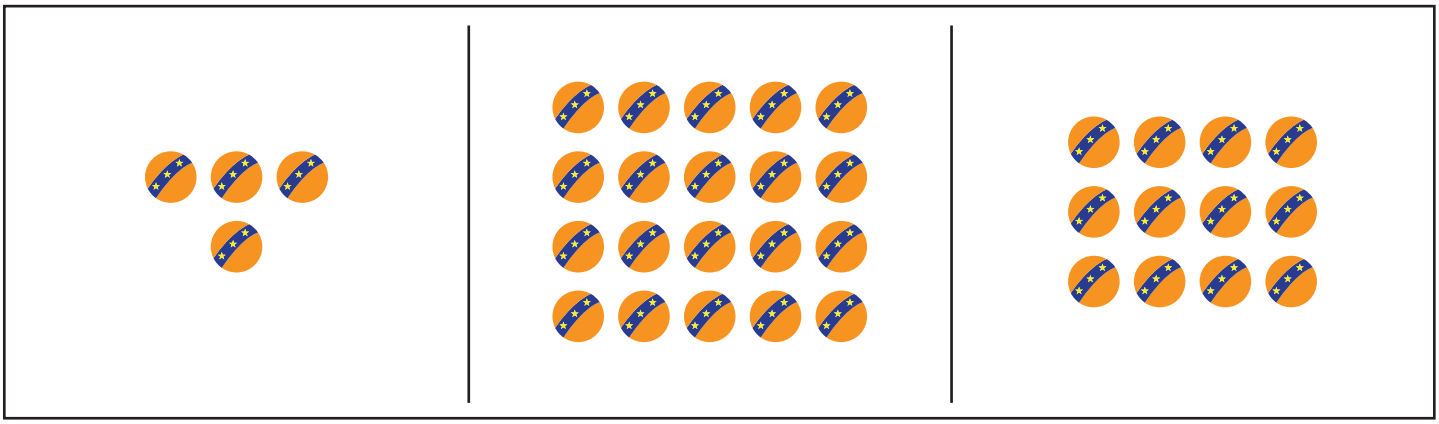

More vs Less

Name _____

Score _____

Answer key

BMS:I:29

Check mark the group which is more in number and cross out the group which is less in number.

1)

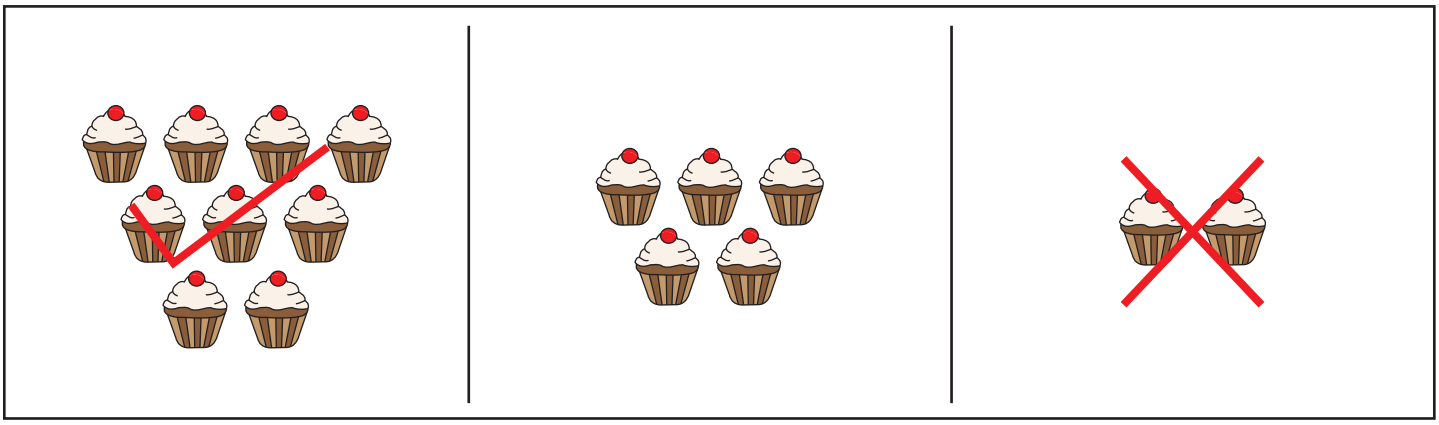

2)

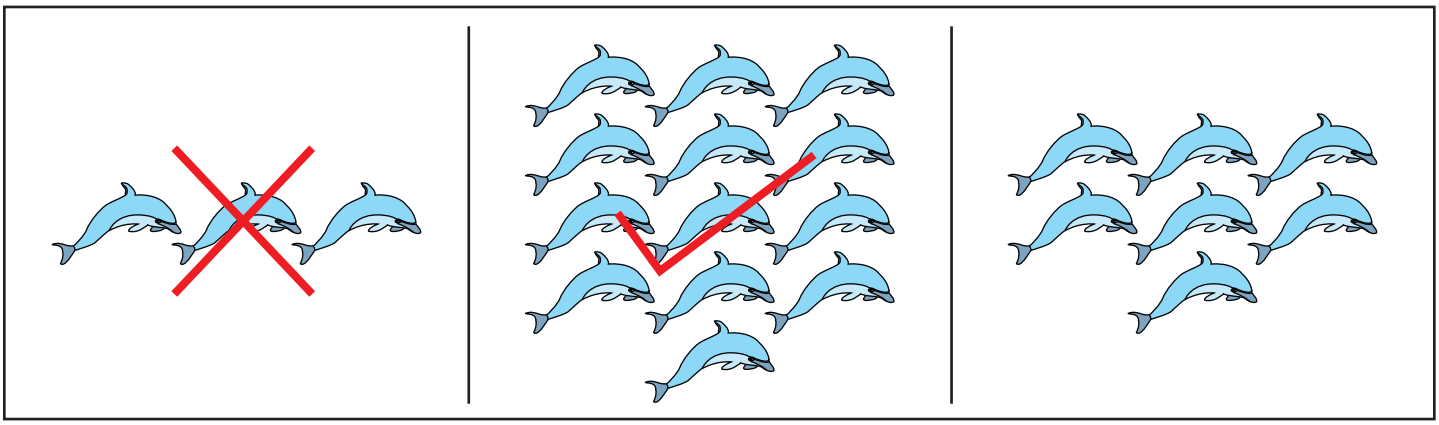

3)

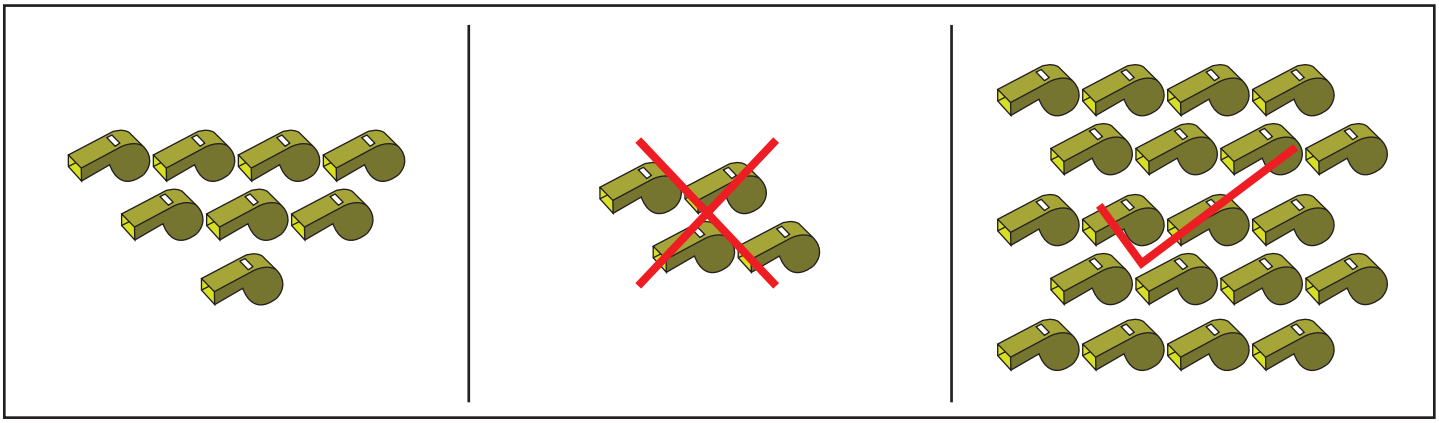

4)

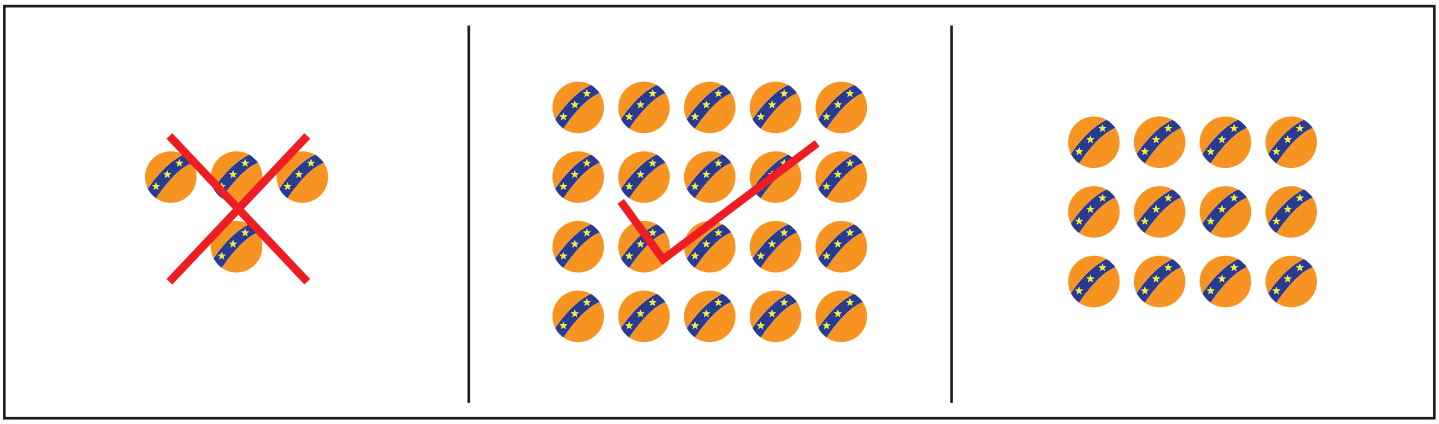