More vs Less

Name _____

Score _____

BMS:I:25

Color the group which is more in number.

1)

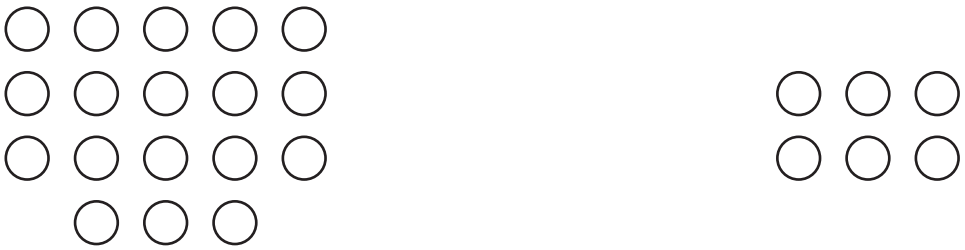

2)

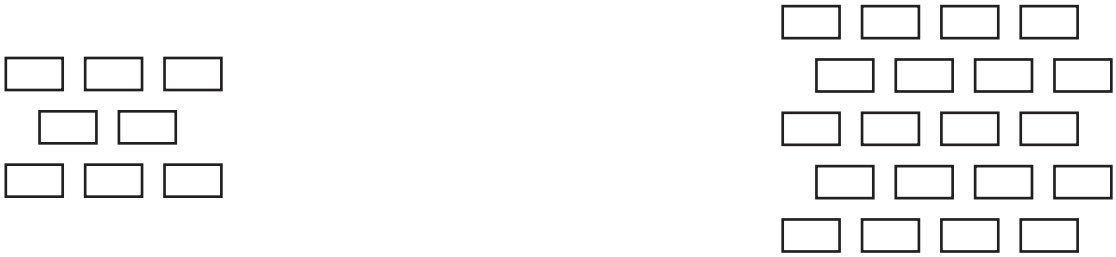

Color the group which is less in number.

1)

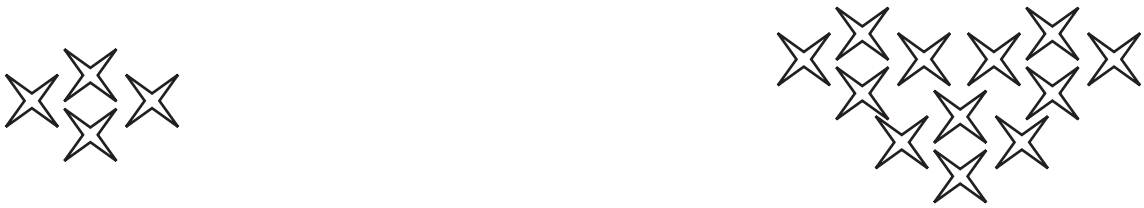

2)

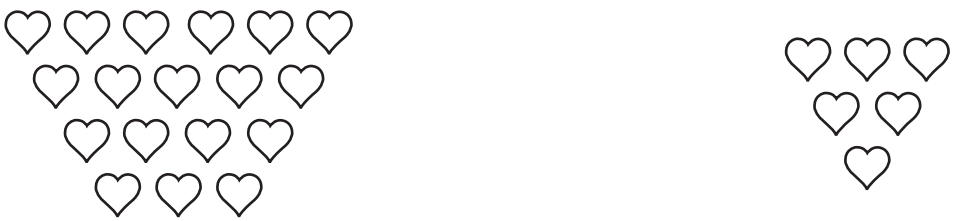

More vs Less

Name _____

Score _____

Answer key

BMS:I:25

Color the group which is more in number.

1)

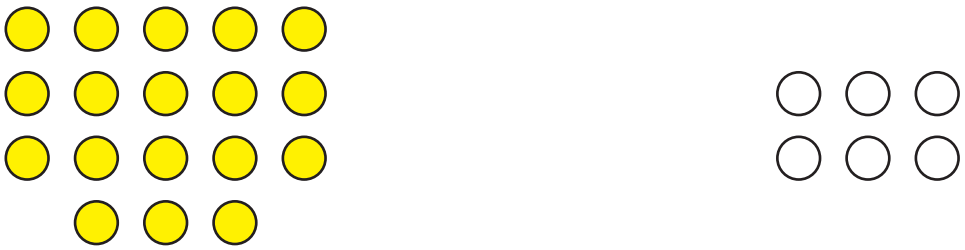

2)

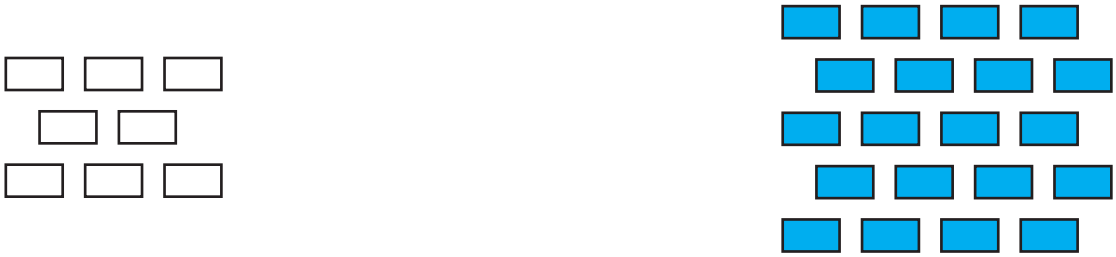

Color the group which is less in number.

1)

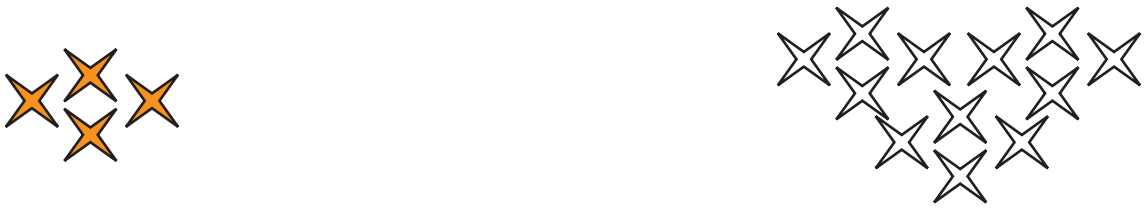

2)

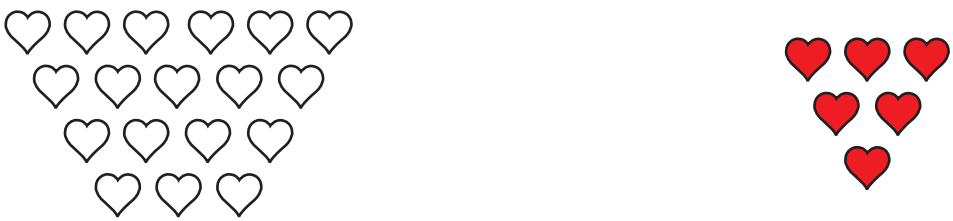