Heavy vs Light

Name _____

Score _____

BMS:I:23

Check mark the heaviest object and cross out the lightest one.

1)

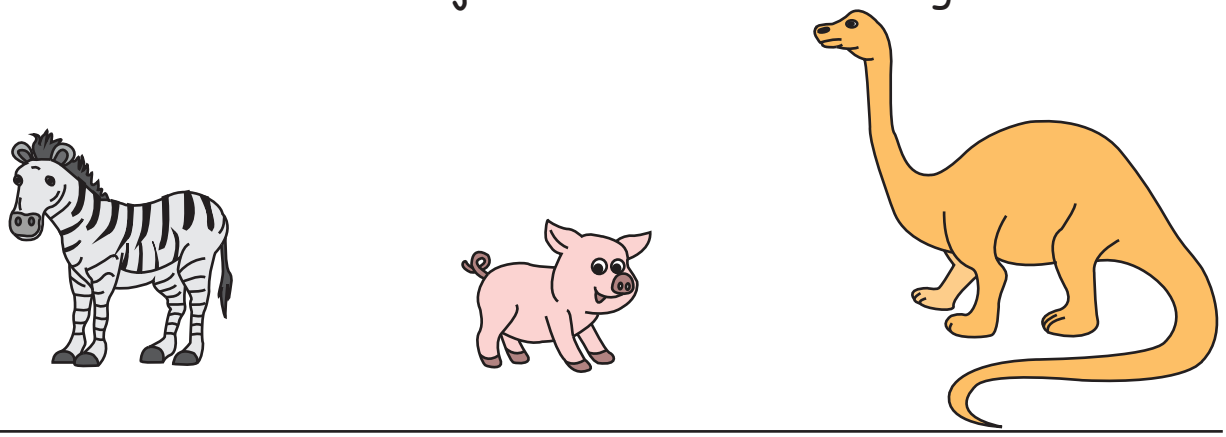

2)

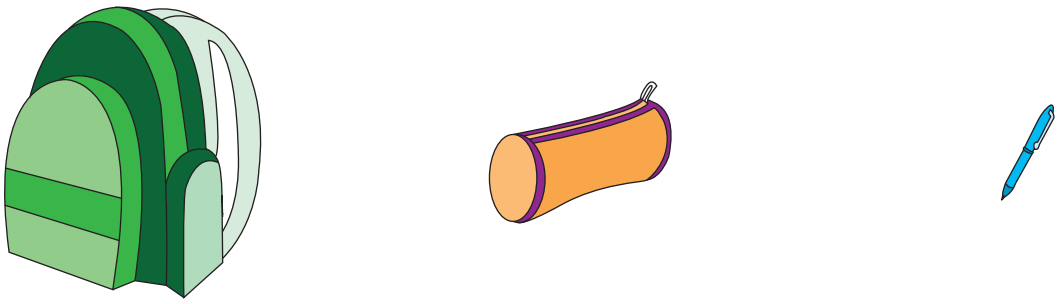

3)

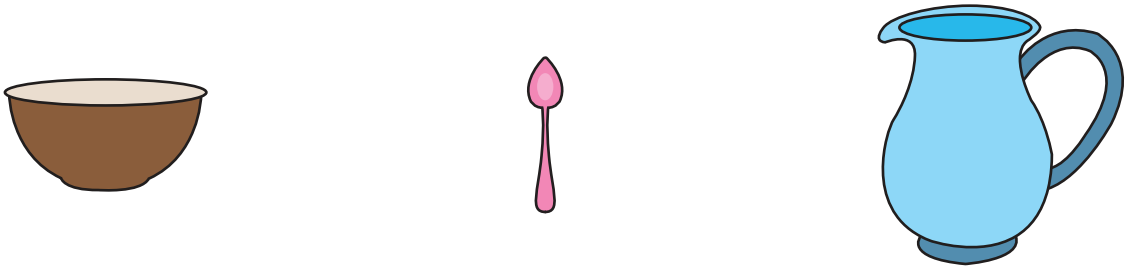

4)

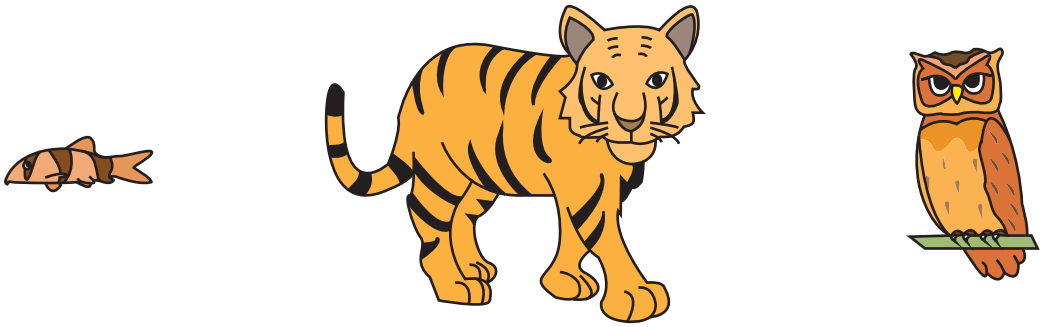

Heavy vs Light

Name _____

Score _____

Answer key

BMS:I:23

Check mark the heaviest object and cross out the lightest one.

1)

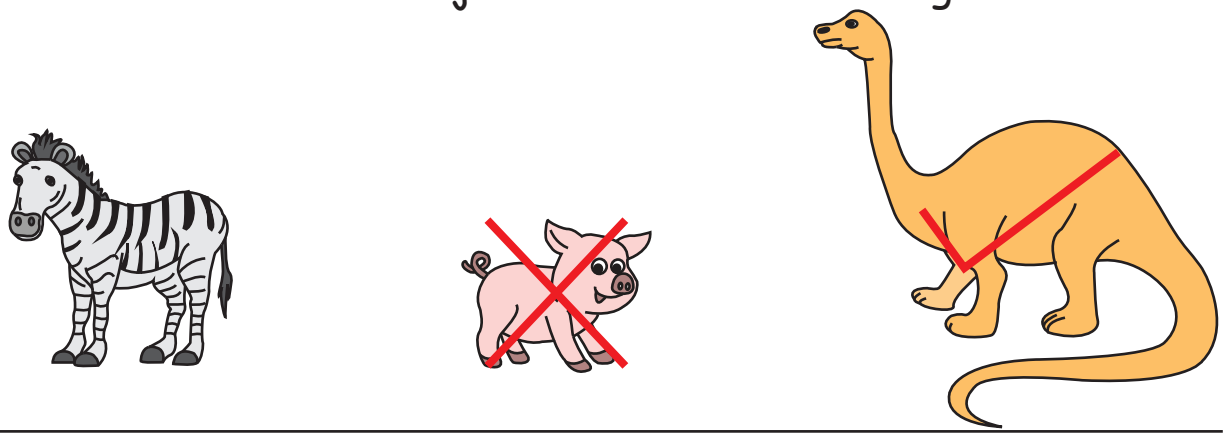

2)

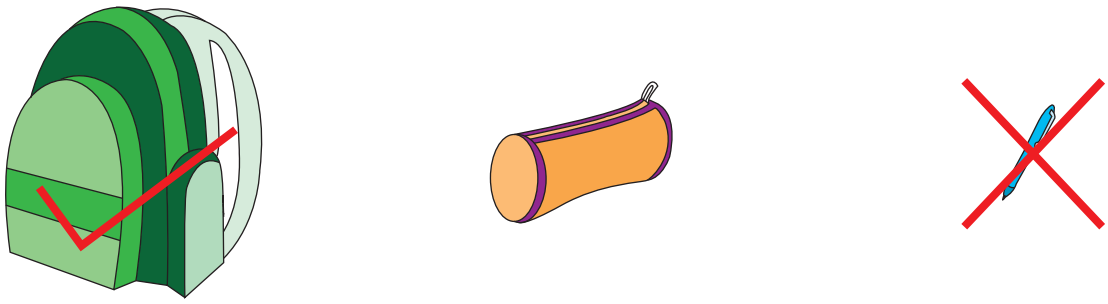

3)

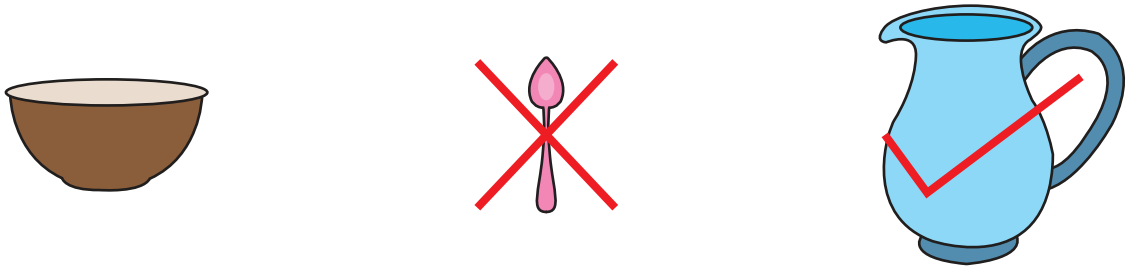

4)

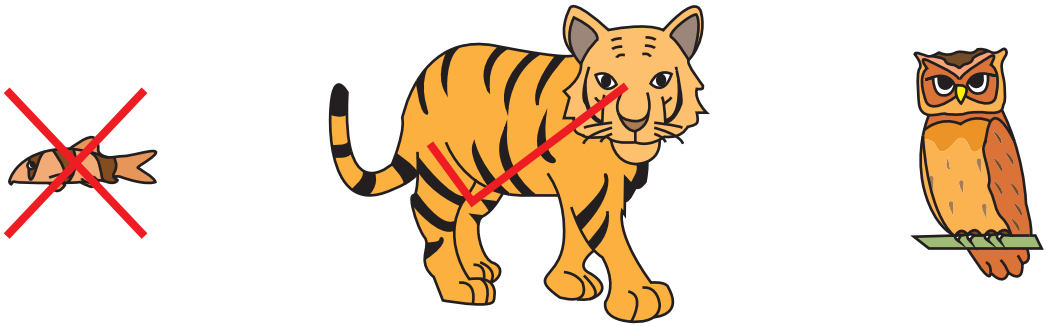